Discrete Structures for Computer Science: Counting, Recursion, and Probability

Michiel Smid

School of Computer Science
Carleton University
Ottawa, Ontario
Canada
michiel@scs.carleton.ca

July 22, 2019

Contents

Preface **vii**

1 Introduction **1**
1.1 Ramsey Theory 1
1.2 Sperner's Theorem 4
1.3 The Quick-Sort Algorithm 5

2 Mathematical Preliminaries **9**
2.1 Basic Concepts 9
2.2 Proof Techniques 11
2.2.1 Direct proofs 13
2.2.2 Constructive proofs 14
2.2.3 Nonconstructive proofs 14
2.2.4 Proofs by contradiction 15
2.2.5 Proofs by induction 16
2.2.6 More examples of proofs 18
2.3 Asymptotic Notation 20
2.4 Logarithms 22
2.5 Exercises 23

3 Counting **25**
3.1 The Product Rule 25
3.1.1 Counting Bitstrings of Length n 26
3.1.2 Counting Functions 26
3.1.3 Placing Books on Shelves 29
3.2 The Bijection Rule 31
3.3 The Complement Rule 33
3.4 The Sum Rule 34

3.5 The Principle of Inclusion and Exclusion . . . 35
3.6 Permutations and Binomial Coefficients . . . 37
3.6.1 Some Examples . . . 39
3.6.2 Newton's Binomial Theorem . . . 40
3.7 Combinatorial Proofs . . . 43
3.8 Pascal's Triangle . . . 46
3.9 More Counting Problems . . . 50
3.9.1 Reordering the Letters of a Word . . . 50
3.9.2 Counting Solutions of Linear Equations . . . 51
3.10 The Pigeonhole Principle . . . 55
3.10.1 India Pale Ale . . . 55
3.10.2 Sequences Containing Divisible Numbers . . . 56
3.10.3 Long Monotone Subsequences . . . 57
3.10.4 There are Infinitely Many Primes . . . 58
3.11 Exercises . . . 59

4 Recursion **83**
4.1 Recursive Functions . . . 83
4.2 Fibonacci Numbers . . . 85
4.2.1 Counting 00-Free Bitstrings . . . 87
4.3 A Recursively Defined Set . . . 88
4.4 A Gossip Problem . . . 91
4.5 Euclid's Algorithm . . . 94
4.5.1 The Modulo Operation . . . 95
4.5.2 The Algorithm . . . 95
4.5.3 The Running Time . . . 97
4.6 The Merge-Sort Algorithm . . . 99
4.6.1 Correctness of Algorithm MergeSort . . . 100
4.6.2 Running Time of Algorithm MergeSort . . . 101
4.7 Computing the Closest Pair . . . 104
4.7.1 The Basic Approach . . . 105
4.7.2 The Recursive Algorithm . . . 111
4.8 Counting Regions when Cutting a Circle . . . 115
4.8.1 A Polynomial Upper Bound on R_n . . . 115
4.8.2 A Recurrence Relation for R_n . . . 118
4.8.3 Simplifying the Recurrence Relation . . . 123
4.8.4 Solving the Recurrence Relation . . . 124
4.9 Exercises . . . 125

5 Discrete Probability **165**
5.1 Anonymous Broadcasting . . . 165
5.2 Probability Spaces . . . 170
5.2.1 Examples . . . 171
5.3 Basic Rules of Probability . . . 174
5.4 Uniform Probability Spaces . . . 179
5.4.1 The Probability of Getting a Full House . . . 180
5.5 The Birthday Paradox . . . 181
5.5.1 Throwing Balls into Boxes . . . 184
5.6 The Big Box Problem . . . 185
5.6.1 The Probability of Finding the Big Box . . . 187
5.7 The Monty Hall Problem . . . 189
5.8 Conditional Probability . . . 190
5.8.1 Anil's Children . . . 191
5.8.2 Rolling a Die . . . 192
5.8.3 Flip and Flip or Roll . . . 195
5.9 The Law of Total Probability . . . 198
5.9.1 Flipping a Coin and Rolling Dice . . . 200
5.10 Please Take a Seat . . . 202
5.10.1 Determining $p_{n,k}$ Using a Recurrence Relation . . . 203
5.10.2 Determining $p_{n,k}$ by Modifying the Algorithm . . . 206
5.11 Independent Events . . . 209
5.11.1 Rolling Two Dice . . . 209
5.11.2 A Basic Property of Independent Events . . . 211
5.11.3 Pairwise and Mutually Independent Events . . . 212
5.12 Describing Events by Logical Propositions . . . 213
5.12.1 Flipping a Coin and Rolling a Die . . . 214
5.12.2 Flipping Coins . . . 215
5.12.3 The Probability of a Circuit Failing . . . 215
5.13 Choosing a Random Element in a Linked List . . . 217
5.14 Long Runs in Random Bitstrings . . . 219
5.15 Infinite Probability Spaces . . . 224
5.15.1 Infinite Series . . . 225
5.15.2 Who Flips the First Heads . . . 227
5.15.3 Who Flips the Second Heads . . . 229
5.16 Exercises . . . 231

6 Random Variables and Expectation **279**
6.1 Random Variables . . . 279
6.1.1 Flipping Three Coins . . . 280
6.1.2 Random Variables and Events . . . 281
6.2 Independent Random Variables . . . 283
6.3 Distribution Functions . . . 286
6.4 Expected Values . . . 287
6.4.1 Some Examples . . . 288
6.4.2 Comparing the Expected Values of Comparable Random Variables . . . 290
6.4.3 An Alternative Expression for the Expected Value . . . 291
6.5 Linearity of Expectation . . . 293
6.6 The Geometric Distribution . . . 296
6.6.1 Determining the Expected Value . . . 297
6.7 The Binomial Distribution . . . 299
6.7.1 Determining the Expected Value . . . 299
6.7.2 Using the Linearity of Expectation . . . 302
6.8 Indicator Random Variables . . . 303
6.8.1 Runs in Random Bitstrings . . . 304
6.8.2 Largest Elements in Prefixes of Random Permutations 306
6.8.3 Estimating the Harmonic Number . . . 309
6.9 The Insertion-Sort Algorithm . . . 311
6.10 The Quick-Sort Algorithm . . . 313
6.11 Skip Lists . . . 316
6.11.1 Algorithm Search . . . 318
6.11.2 Algorithms Insert and Delete . . . 319
6.11.3 Analysis of Skip Lists . . . 321
6.12 Exercises . . . 329

7 The Probabilistic Method **369**
7.1 Large Bipartite Subgraphs . . . 369
7.2 Ramsey Theory . . . 371
7.3 Sperner's Theorem . . . 374
7.4 The Jaccard Distance between Finite Sets . . . 377
7.4.1 The First Proof . . . 378
7.4.2 The Second Proof . . . 380
7.5 Planar Graphs and the Crossing Lemma . . . 381
7.5.1 Planar Graphs . . . 382

7.5.2 The Crossing Number of a Graph 386
7.6 Exercises 391

Preface

This is a free textbook for an undergraduate course on Discrete Structures for Computer Science students, which I have been teaching at Carleton University since the fall term of 2013. The material is offered as the second-year course COMP 2804 (Discrete Structures II). Students are assumed to have taken COMP 1805 (Discrete Structures I), which covers mathematical reasoning, basic proof techniques, sets, functions, relations, basic graph theory, asymptotic notation, and countability.

During a 12-week term with three hours of classes per week, I cover most of the material in this book, except for Chapter 2, which has been included so that students can review the material from COMP 1805.

Chapter 2 is largely taken from the free textbook *Introduction to Theory of Computation* by Anil Maheshwari and Michiel Smid, which is available at http://cg.scs.carleton.ca/~michiel/TheoryOfComputation/

Please let me know if you find errors, typos, simpler proofs, comments, omissions, or if you think that some parts of the book "need improvement".

Chapter 1

Introduction

In this chapter, we introduce some problems that will be solved later in this book. Along the way, we recall some notions from discrete mathematics that you are assumed to be familiar with. These notions are reviewed in more detail in Chapter 2.

1.1 Ramsey Theory

Ramsey Theory studies problems of the following form: How many elements of a given type must there be so that we can guarantee that some property holds? In this section, we consider the case when the elements are people and the property is "there is a large group of friends or there is a large group of strangers".

Theorem 1.1.1 *In any group of six people, there are*

- *three friends, i.e., three people who know each other,*
- *or three strangers, i.e., three people, none of which knows the other two.*

In order to prove this theorem, we denote the six people by $P_1, P_2, \ldots, P_6$. Any two people P_i and P_j are either *friends* or *strangers*. We define the complete graph $G = (V, E)$ with vertex set

$$V = \{P_i : 1 \leq i \leq 6\}$$

and edge set

$$E = \{P_iP_j : 1 \leq i < j \leq 6\}.$$

Observe that $|V| = 6$ and $|E| = 15$. We draw each edge P_iP_j as a straight-line segment according to the following rule:

- If P_i and P_j are friends, then the edge P_iP_j is drawn as a *solid* segment.
- If P_i and P_j are strangers, then the edge P_iP_j is drawn as a *dashed* segment.

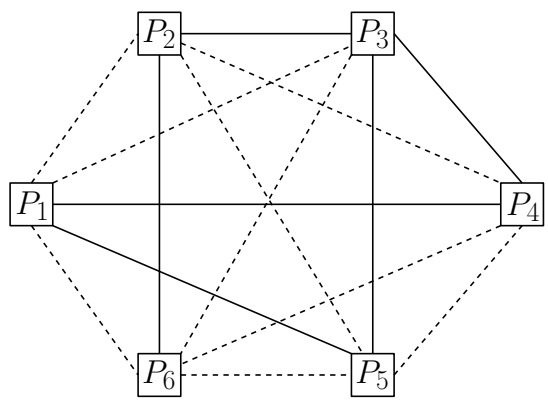

In the example below, P_3 and P_5 are friends, whereas P_1 and P_3 are strangers.

Observe that a group of three friends corresponds to a solid triangle in the graph G, whereas a group of three strangers corresponds to a dashed triangle. In the example above, there is no solid triangle and, thus, there is no group of three friends. Since the triangle $P_2P_4P_5$ is dashed, there is a group of three strangers.

Using this terminology, Theorem 1.1.1 is equivalent to the following:

Theorem 1.1.2 *Consider a complete graph on six vertices, in which each edge is either solid or dashed. Then there is a solid triangle or a dashed triangle.*

Proof. As before, we denote the vertices by $P_1, \ldots, P_6$. Consider the five edges that are incident on P_1. Using a proof by contradiction, it can easily be shown that one of the following two claims must hold:

- At least three of these five edges are solid.
- At least three of these five edges are dashed.

We may assume, without loss of generality, that the first claim holds. (Do you see why?) Consider three edges incident on P_1 that are solid and denote them by P_1A, P_1B, and P_1C.

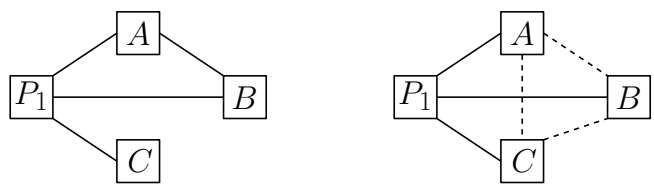

If at least one of the edges AB, AC, and BC is solid, then there is a solid triangle. In the left figure below, AB is solid and we obtain the solid triangle P_1AB.

Otherwise, all edges AB, AC, and BC are dashed, in which case we obtain the dashed triangle ABC; see the right figure above. ∎

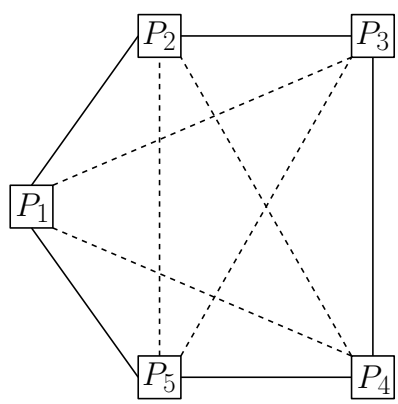

You should convince yourself that Theorem 1.1.2 also holds for complete graphs with more than six vertices. The example below shows an example of a complete graph with five vertices without any solid triangle and without any dashed triangle. Thus, Theorem 1.1.2 does not hold for complete graphs with five vertices. Equivalently, Theorem 1.1.1 does not hold for groups of five people.

What about larger groups of friends/strangers? Let $k \geq 3$ be an integer. The following theorem states that even if we take $\lfloor 2^{k/2} \rfloor$ people, we are not guaranteed that there is a group of k friends or a group of k strangers.

A k-*clique* in a graph is a set of k vertices, any two of which are connected by an edge. For example, a 3-clique is a triangle.

Theorem 1.1.3 *Let $k \geq 3$ and $n \geq 3$ be integers with $n \leq \lfloor 2^{k/2} \rfloor$. There exists a complete graph with n vertices, in which each edge is either solid or dashed, such that this graph does not contain a solid k-clique and does not contain a dashed k-clique.*

We will prove this theorem in Section 7.2, using elementary counting techniques and probability theory. This probably sounds surprising to you, because Theorem 1.1.3 does not have anything to do with probability. In fact, in Section 7.2, we will prove the following claim: Take $k = 20$ and $n = 1024$. If you go to the ByWard Market in downtown Ottawa and take a random group of n people, then with very high probability, this group does not contain a subgroup of k friends *and* does not contain a subgroup of k strangers. In other words, with very high probability, *every* subgroup of k people contains two friends *and* two strangers.

1.2 Sperner's Theorem

Consider a set S with five elements, say, $S = \{1, 2, 3, 4, 5\}$. Let $S_1, S_2, \ldots, S_m$ be a sequence of m subsets of S, such that for all i and j with $i \neq j$,

$$S_i \not\subseteq S_j \text{ and } S_j \not\subseteq S_i,$$

i.e., S_i is not a subset of S_j and S_j is not a subset of S_i. How large can m be? The following example shows that m can be as large as 10:

$$\begin{array}{lllll} S_1 = \{1,2\}, & S_2 = \{1,3\}, & S_3 = \{1,4\}, & S_4 = \{1,5\}, & S_5 = \{2,3\}, \\ S_6 = \{2,4\}, & S_7 = \{2,5\}, & S_8 = \{3,4\}, & S_9 = \{3,5\}, & S_{10} = \{4,5\}. \end{array}$$

Observe that these are all subsets of S having size two. Can there be such a sequence of more than 10 subsets? The following theorem states that the answer is "no".

Theorem 1.2.1 (Sperner) *Let $n \geq 1$ be an integer and let S be a set with n elements. Let $S_1, S_2, \ldots, S_m$ be a sequence of m subsets of S, such that for all i and j with $i \neq j$,*

$$S_i \not\subseteq S_j \text{ and } S_j \not\subseteq S_i.$$

Then

$$m \leq \binom{n}{\lfloor n/2 \rfloor}.$$

The right-hand side of the last line is a binomial coefficient, which we will define in Section 3.6. Its value is equal to the number of subsets of S having size $\lfloor n/2 \rfloor$. Observe that these subsets satisfy the property in Theorem 1.2.1.

We will prove Theorem 1.2.1 in Section 7.3, using elementary counting techniques and probability theory. Again, this probably sounds surprising to you, because Theorem 1.2.1 does not have anything to do with probability.

1.3 The Quick-Sort Algorithm

You are probably familiar with the QuickSort algorithm. This algorithm sorts any sequence S of $n \geq 0$ pairwise distinct numbers in the following way:

- If $n = 0$ or $n = 1$, then there is nothing to do.

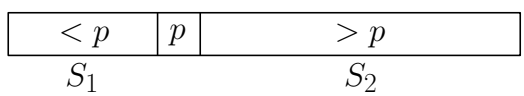

- If $n \geq 2$, then the algorithm picks one of the numbers in S, let us call it p (which stands for *pivot*), scans the sequence S, and splits it into three subsequences: One subsequence S_1 contains all elements in S that are less than p, one subsequence only consists of the element p, and the third subsequence S_2 contains all elements in S that are larger than p; see the figure below.

  The algorithm then *recursively* runs QuickSort on the subsequence S_1. After this recursive call has terminated, the algorithm runs, again *recursively*, QuickSort on the subsequence S_2.

Running QuickSort recursively on the subsequence S_1 means that we first check if S_1 has size at most one; if this is the case, nothing needs to be done, because S_1 is sorted already. If S_1 has size at least two, then we choose a pivot p_1 in S_1, use p_1 to split S_1 into three subsequences, recursively run QuickSort on the subsequence of S_1 consisting of all elements that are less than p_1, and, finally, recursively run QuickSort on the subsequence of S_1 consisting of all elements that are larger than p_1. (We will see recursive algorithms in more detail in Chapter 4.)

Algorithm QuickSort correctly sorts any sequence of numbers, no matter how we choose the pivot element. It turns out, however, that the running

time of the algorithm heavily depends on the pivots that are chosen in the recursive calls.

For example, assume that in each (recursive) call to the algorithm, the pivot happens to be the largest element in the sequence. Then, in each call, the subsequence of elements that are larger than the pivot is empty. Let us see what happens in this case:

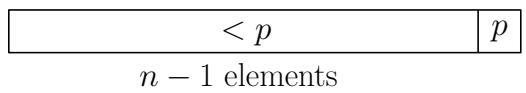

- We start with a sequence S of size n. The first pivot p is the largest element in S. Thus, using the notation given above, the subsequence S_1 contains $n-1$ elements (all elements of S except for p), whereas the subsequence S_2 is empty. Computing these subsequences can be done in n "steps", after which we are in the following situation:

- We now run QuickSort on a sequence of $n-1$ elements. Again, the pivot p_1 is the largest element. In $n-1$ "steps", we obtain a subsequence of $n-2$ elements that are less than p_1, and an empty subsequence of elements that are larger than p_1; see the figure below.

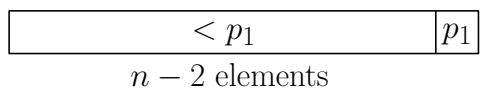

- Next we run QuickSort on a sequence of $n-2$ elements. As before, the pivot p_2 is the largest element. In $n-2$ "steps", we obtain a subsequence of $n-3$ elements that are less than p_2, and an empty subsequence of elements that are larger than p_2; see the figure below.

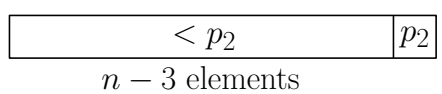

You probably see the pattern. The total running time of the algorithm, i.e., the total number of "steps", is proportional to

$$n + (n-1) + (n-2) + (n-3) + \cdots + 3 + 2 + 1,$$

which, by Theorem 2.2.10, is equal to

$$\frac{1}{2}\,n(n+1) = \frac{1}{2}\,n^2 + \frac{1}{2}\,n,$$

which, using the Big-Theta notation (see Section 2.3) is $\Theta(n^2)$, i.e., quadratic in n. It can be shown that this is, in fact, the worst-case running time of the QuickSort algorithm.

What would be a good choice for the pivot elements? Intuitively, a pivot is good if the sequences S_1 and S_2 have (roughly) the same size. Thus, after the first call, we are in the following situation:

$< p$	p	$> p$
$(n-1)/2$		$(n-1)/2$

In Section 4.6, we will prove that, if this happens in each recursive call, the running time of the QuickSort algorithm is only $O(n \log n)$. Obviously, it is not clear at all how we can guarantee that we always choose a good pivot. It turns out that there is a simple strategy: In each call, choose the pivot *randomly*! That is, among all elements involved in the recursive call, pick one uniformly at random; thus, each element has the same probability of being chosen. In Section 6.10, we will prove that this leads to an *expected* running time of $O(n \log n)$.

Chapter 2

Mathematical Preliminaries

2.1 Basic Concepts

Throughout this book, we will assume that you know the following mathematical concepts:

1. A *set* is a collection of well-defined objects. Examples are (i) the set of all Dutch Olympic Gold Medallists, (ii) the set of all pubs in Ottawa, and (iii) the set of all even natural numbers.

2. The set of *natural numbers* is $\mathbb{N} = \{0, 1, 2, 3, \ldots\}$.

3. The set of *integers* is $\mathbb{Z} = \{\ldots, -3, -2, -1, 0, 1, 2, 3, \ldots\}$.

4. The set of *rational numbers* is $\mathbb{Q} = \{m/n : m \in \mathbb{Z}, n \in \mathbb{Z}, n \neq 0\}$.

5. The set of *real numbers* is denoted by $\mathbb{R}$.

6. The *empty set* is the set that does not contain any element. This set is denoted by $\emptyset$.

7. If A is a finite set, then the *size* (or *cardinality*) of A, denoted by $|A|$, is the number of elements in A. Observe that $|\emptyset| = 0$.

8. If A and B are sets, then A is a *subset* of B, written as $A \subseteq B$, if every element of A is also an element of B. For example, the set of even natural numbers is a subset of the set of all natural numbers. Every set A is a subset of itself, i.e., $A \subseteq A$. The empty set is a subset of

every set A, i.e., $\emptyset \subseteq A$. We say that A is a *proper subset* of B, written as $A \subset B$, if $A \subseteq B$ and $A \neq B$.

9. If B is a set, then the *power set* $\mathcal{P}(B)$ of B is defined to be the set of all subsets of B:
$$\mathcal{P}(B) = \{A : A \subseteq B\}.$$
Observe that $\emptyset \in \mathcal{P}(B)$ and $B \in \mathcal{P}(B)$.

10. If A and B are two sets, then

    (a) their *union* is defined as
    $$A \cup B = \{x : x \in A \text{ or } x \in B\},$$

    (b) their *intersection* is defined as
    $$A \cap B = \{x : x \in A \text{ and } x \in B\},$$

    (c) their *difference* is defined as
    $$A \setminus B = \{x : x \in A \text{ and } x \notin B\},$$

    (d) the *Cartesian product* of A and B is defined as
    $$A \times B = \{(x, y) : x \in A \text{ and } y \in B\},$$

    (e) the *complement* of A is defined as
    $$\overline{A} = \{x : x \notin A\}.$$

11. A *binary relation* on two sets A and B is a subset of $A \times B$.

12. A *function* f from A to B, denoted by $f : A \to B$, is a binary relation R, having the property that for each element a in A, there is exactly one ordered pair in R, whose first component is a. If this unique pair is (a, b), then we will say that $f(a) = b$, or f maps a to b, or the image of a under f is b. The set A is called the *domain* of f, and the set
$$\{b \in B : \text{ there is an } a \in A \text{ with } f(a) = b\}$$
is called the *range* of f.

13. A function $f : A \to B$ is *one-to-one* (or *injective*), if for any two distinct elements a and a' in A, we have $f(a) \neq f(a')$. The function f is *onto* (or *surjective*), if for each element b in B, there exists an element a in A, such that $f(a) = b$; in other words, the range of f is equal to the set B. A function f is a *bijection*, if f is both injective and surjective.

14. A set A is *countable*, if A is finite or there is a bijection $f : \mathbb{N} \to A$. The sets $\mathbb{N}$, $\mathbb{Z}$, and $\mathbb{Q}$ are countable, whereas $\mathbb{R}$ is not.

15. A *graph* $G = (V, E)$ is a pair consisting of a set V, whose elements are called *vertices*, and a set E, where each element of E is a pair of distinct vertices. The elements of E are called *edges*.

16. The *Boolean values* are 1 and 0, that represent *true* and *false*, respectively. The basic Boolean operations include

    (a) negation (or *NOT*), represented by $\neg$,

    (b) conjunction (or *AND*), represented by $\wedge$,

    (c) disjunction (or *OR*), represented by $\vee$,

    (d) exclusive-or (or *XOR*), represented by $\oplus$,

    (e) equivalence, represented by $\leftrightarrow$ or $\Leftrightarrow$,

    (f) implication, represented by $\to$ or $\Rightarrow$.

    The following table explains the meanings of these operations.

NOT	*AND*	*OR*	*XOR*	equivalence	implication
$\neg 0 = 1$	$0 \wedge 0 = 0$	$0 \vee 0 = 0$	$0 \oplus 0 = 0$	$0 \leftrightarrow 0 = 1$	$0 \to 0 = 1$
$\neg 1 = 0$	$0 \wedge 1 = 0$	$0 \vee 1 = 1$	$0 \oplus 1 = 1$	$0 \leftrightarrow 1 = 0$	$0 \to 1 = 1$
	$1 \wedge 0 = 0$	$1 \vee 0 = 1$	$1 \oplus 0 = 1$	$1 \leftrightarrow 0 = 0$	$1 \to 0 = 0$
	$1 \wedge 1 = 1$	$1 \vee 1 = 1$	$1 \oplus 1 = 0$	$1 \leftrightarrow 1 = 1$	$1 \to 1 = 1$

2.2 Proof Techniques

> A proof is a proof. What kind of a proof? It's a proof. A proof is a proof. And when you have a good proof, it's because it's proven.
>
> — Jean Chrétien, Prime Minister of Canada (1993–2003)

In mathematics, a theorem is a statement that is true. A proof is a sequence of mathematical statements that form an argument to show that a theorem is true. The statements in the proof of a theorem include axioms (assumptions about the underlying mathematical structures), hypotheses of the theorem to be proved, and previously proved theorems. The main question is "How do we go about proving theorems?" This question is similar to the question of how to solve a given problem. Of course, the answer is that finding proofs, or solving problems, is not easy; otherwise life would be dull! There is no specified way of coming up with a proof, but there are some generic strategies that could be of help. In this section, we review some of these strategies. The best way to get a feeling of how to come up with a proof is by solving a large number of problems. Here are some useful tips. (You may take a look at the book *How to Solve It*, by George Pólya).

1. Read and completely understand the statement of the theorem to be proved. Most often this is the hardest part.

2. Sometimes, theorems contain theorems inside them. For example, "Property A if and only if property B", requires showing two statements:

   (a) If property A is true, then property B is true ($A \Rightarrow B$).

   (b) If property B is true, then property A is true ($B \Rightarrow A$).

   Another example is the theorem "Set A equals set B." To prove this, we need to prove that $A \subseteq B$ and $B \subseteq A$. That is, we need to show that each element of set A is in set B, and each element of set B is in set A.

3. Try to work out a few simple cases of the theorem just to get a grip on it (i.e., crack a few simple cases first).

4. Try to write down the proof once you think you have it. This is to ensure the correctness of your proof. Often, mistakes are found at the time of writing.

5. Finding proofs takes time, we do not come prewired to produce proofs. Be patient, think, express and write clearly, and try to be precise as much as possible.

In the next sections, we will go through some of the proof strategies.

2.2.1 Direct proofs

As the name suggests, in a direct proof of a theorem, we just approach the theorem directly.

Theorem 2.2.1 *If n is an odd positive integer, then n^2 is odd as well.*

Proof. An odd positive integer n can be written as $n = 2k + 1$, for some integer $k \geq 0$. Then

$$n^2 = (2k + 1)^2 = 4k^2 + 4k + 1 = 2(2k^2 + 2k) + 1.$$

Since $2(2k^2 + 2k)$ is even, and "even plus one is odd", we can conclude that n^2 is odd. ∎

For a graph $G = (V, E)$, the *degree* of a vertex v, denoted by $deg(v)$, is defined to be the number of edges that are incident on v.

Theorem 2.2.2 *Let $G = (V, E)$ be a graph. Then the sum of the degrees of all vertices is an even integer, i.e.,*

$$\sum_{v \in V} deg(v)$$

is even.

Proof. If you do not see the meaning of this statement, then first try it out for a few graphs. The reason why the statement holds is very simple: Each edge contributes 2 to the summation (because an edge is incident on exactly two distinct vertices). ∎

Actually, the proof above proves the following theorem.

Theorem 2.2.3 *Let $G = (V, E)$ be a graph. Then the sum of the degrees of all vertices is equal to twice the number of edges, i.e.,*

$$\sum_{v \in V} deg(v) = 2|E|.$$

2.2.2 Constructive proofs

This technique not only shows the existence of a certain object, it actually gives a method of creating it:

Theorem 2.2.4 *There exists an object with property $\mathcal{P}$.*

Proof. Here is the object: [...]
And here is the proof that the object satisfies property $\mathcal{P}$: [...] ∎

A graph is called 3-*regular*, if each vertex has degree three. We prove the following theorem using a constructive proof.

Theorem 2.2.5 *For every even integer $n \geq 4$, there exists a 3-regular graph with n vertices.*

Proof. Let

$$V = \{0, 1, 2, \ldots, n-1\},$$

and

$$E = \{\{i, i+1\} : 0 \leq i \leq n-2\} \cup \{\{n-1, 0\}\} \cup \{\{i, i+n/2\} : 0 \leq i \leq n/2-1\}.$$

Then the graph $G = (V, E)$ is 3-regular.

Convince yourself that this graph is indeed 3-regular. It may help to draw the graph for, say, $n = 8$. ∎

2.2.3 Nonconstructive proofs

In a nonconstructive proof, we show that a certain object exists, without actually creating it. Here is an example of such a proof:

Theorem 2.2.6 *There exist irrational numbers x and y such that x^y is rational.*

Proof. There are two possible cases.

Case 1: $\sqrt{2}^{\sqrt{2}} \in \mathbb{Q}$.

In this case, we take $x = y = \sqrt{2}$. In Theorem 2.2.9 below, we will prove that $\sqrt{2}$ is irrational.

Case 2: $\sqrt{2}^{\sqrt{2}} \notin \mathbb{Q}$.

In this case, we take $x = \sqrt{2}^{\sqrt{2}}$ and $y = \sqrt{2}$. Since

$$x^y = \left(\sqrt{2}^{\sqrt{2}}\right)^{\sqrt{2}} = \sqrt{2}^2 = 2,$$

the claim in the theorem follows. ∎

Observe that this proof indeed proves the theorem, but it does not give an example of a pair of irrational numbers x and y such that x^y is rational.

2.2.4 Proofs by contradiction

This is how a proof by contradiction looks like:

Theorem 2.2.7 *Statement $\mathcal{S}$ is true.*

Proof. Assume that statement $\mathcal{S}$ is false. Then, derive a contradiction (such as $1 + 1 = 3$).

In other words, we show that the statement "$\neg\mathcal{S} \Rightarrow$ *false*" is true. This is sufficient, because the contrapositive of the statement "$\neg\mathcal{S} \Rightarrow$ *false*" is the statement "*true* $\Rightarrow \mathcal{S}$". The latter logical formula is equivalent to $\mathcal{S}$, and that is what we wanted to show. ∎

Below, we give two examples of proofs by contradiction.

Theorem 2.2.8 *Let n be a positive integer. If n^2 is even, then n is even.*

Proof. We will prove the theorem by contradiction. Thus, we assume that n^2 is even, but n is odd. Since n is odd, we know from Theorem 2.2.1 that n^2 is odd. This is a contradiction, because we assumed that n^2 is even. ∎

Theorem 2.2.9 *$\sqrt{2}$ is irrational, i.e., $\sqrt{2}$ cannot be written as a fraction of two integers.*

Proof. We will prove the theorem by contradiction. Thus, we assume that $\sqrt{2}$ is rational. Then $\sqrt{2}$ can be written as a fraction of two integers $m \geq 1$ and $n \geq 1$, i.e., $\sqrt{2} = m/n$. We may assume that m and n do not share

any common factors, i.e., the greatest common divisor of m and n is equal to one; if this is not the case, then we can get rid of the common factors. By squaring $\sqrt{2} = m/n$, we get $2n^2 = m^2$. This implies that m^2 is even. Then, by Theorem 2.2.8, m is even, which means that we can write m as $m = 2k$, for some positive integer k. It follows that $2n^2 = m^2 = 4k^2$, which implies that $n^2 = 2k^2$. Hence, n^2 is even. Again by Theorem 2.2.8, it follows that n is even.

We have shown that m and n are both even. But we know that m and n are *not* both even. Hence, we have a contradiction. Our assumption that $\sqrt{2}$ is rational is wrong. Thus, we can conclude that $\sqrt{2}$ is irrational. ∎

There is a nice discussion of this proof in the book *My Brain is Open: The Mathematical Journeys of Paul Erdős* by Bruce Schechter.

2.2.5 Proofs by induction

This is a very powerful and important technique for proving theorems.

For each positive integer n, let $P(n)$ be a mathematical statement that depends on n. Assume we wish to prove that $P(n)$ is true for all positive integers n. A proof by induction of such a statement is carried out as follows:

Base Case: Prove that $P(1)$ is true.

Induction Step: Prove that for all $n \geq 1$, the following holds: If $P(n)$ is true, then $P(n+1)$ is also true.

In the induction step, we choose an arbitrary integer $n \geq 1$ and assume that $P(n)$ is true; this is called the *induction hypothesis*. We then prove that $P(n+1)$ is also true.

Theorem 2.2.10 *For all positive integers n, we have*

$$1 + 2 + 3 + \cdots + n = \frac{n(n+1)}{2}.$$

Proof. We start with the base case of the induction. If $n = 1$, then both the left-hand side and the right-hand side are equal to 1. Therefore, the theorem is true for $n = 1$.

For the induction step, let $n \geq 1$ and assume that the theorem is true for n, i.e., assume that

$$1 + 2 + 3 + \cdots + n = \frac{n(n+1)}{2}.$$

We have to prove that the theorem is true for $n+1$, i.e., we have to prove that

$$1 + 2 + 3 + \cdots + (n+1) = \frac{(n+1)(n+2)}{2}.$$

Here is the proof:

$$\begin{aligned} 1 + 2 + 3 + \cdots + (n+1) &= \underbrace{1 + 2 + 3 + \cdots + n}_{=\frac{n(n+1)}{2}} + (n+1) \\ &= \frac{n(n+1)}{2} + (n+1) \\ &= \frac{(n+1)(n+2)}{2}. \end{aligned}$$

∎

By the way, here is an alternative proof of the theorem above: Let $S = 1 + 2 + 3 + \cdots + n$. Then,

$$\begin{array}{ccccccccccccccc} S & = & 1 & + & 2 & + & 3 & + & \cdots & + & (n-2) & + & (n-1) & + & n \\ S & = & n & + & (n-1) & + & (n-2) & + & \cdots & + & 3 & + & 2 & + & 1 \\ \hline 2S & = & (n+1) & + & (n+1) & + & (n+1) & + & \cdots & + & (n+1) & + & (n+1) & + & (n+1) \end{array}$$

Since there are n terms on the right-hand side, we have $2S = n(n+1)$. This implies that $S = n(n+1)/2$.

Theorem 2.2.11 *For every positive integer n, $a - b$ is a factor of $a^n - b^n$.*

Proof. A direct proof can be given by providing a factorization of $a^n - b^n$:

$$a^n - b^n = (a-b)(a^{n-1} + a^{n-2}b + a^{n-3}b^2 + \cdots + ab^{n-2} + b^{n-1}).$$

We now prove the theorem by induction. For the base case, let $n = 1$. The claim in the theorem is "$a - b$ is a factor of $a - b$", which is obviously true.

Let $n \geq 1$ and assume that $a - b$ is a factor of $a^n - b^n$. We have to prove that $a - b$ is a factor of $a^{n+1} - b^{n+1}$. We have

$$a^{n+1} - b^{n+1} = a^{n+1} - a^n b + a^n b - b^{n+1} = a^n(a-b) + (a^n - b^n)b.$$

The first term on the right-hand side is divisible by $a - b$. By the induction hypothesis, the second term on the right-hand side is divisible by $a - b$ as well. Therefore, the entire right-hand side is divisible by $a - b$. Since the right-hand side is equal to $a^{n+1} - b^{n+1}$, it follows that $a - b$ is a factor of $a^{n+1} - b^{n+1}$. ∎

We now give an alternative proof of Theorem 2.2.3:

Theorem 2.2.12 *Let $G = (V, E)$ be a graph with m edges. Then the sum of the degrees of all vertices is equal to twice the number of edges, i.e.,*

$$\sum_{v \in V} deg(v) = 2m.$$

Proof. The proof is by induction on the number m of edges. For the base case of the induction, assume that $m = 0$. Then the graph G does not contain any edges and, therefore, $\sum_{v \in V} deg(v) = 0$. Thus, the theorem is true if $m = 0$.

Let $m \geq 0$ and assume that the theorem is true for every graph with m edges. Let G be an arbitrary graph with $m+1$ edges. We have to prove that $\sum_{v \in V} deg(v) = 2(m + 1)$.

Let $\{a, b\}$ be an arbitrary edge in G, and let G' be the graph obtained from G by removing the edge $\{a, b\}$. Since G' has m edges, we know from the induction hypothesis that the sum of the degrees of all vertices in G' is equal to $2m$. Using this, we obtain

$$\sum_{v \in G} deg(v) = \sum_{v \in G'} deg(v) + 2 = 2m + 2 = 2(m + 1).$$

∎

2.2.6 More examples of proofs

Recall Theorem 2.2.5, which states that for every *even* integer $n \geq 4$, there exists a 3-regular graph with n vertices. The following theorem explains why we stated this theorem for even values of n.

Theorem 2.2.13 *Let $n \geq 5$ be an odd integer. There is no 3-regular graph with n vertices.*

Proof. The proof is by contradiction. Thus, we assume that there exists a graph $G = (V, E)$ with n vertices that is 3-regular. Let m be the number of edges in G. Since $deg(v) = 3$ for every vertex v, we have

$$\sum_{v \in V} deg(v) = 3n.$$

On the other hand, by Theorem 2.2.3, we have

$$\sum_{v \in V} deg(v) = 2m.$$

It follows that

$$3n = 2m.$$

Since n is an odd integer, the left-hand side in this equation is an odd integer as well. The right-hand side, however, is an even integer. This is a contradiction. ∎

Let K_n be the *complete graph* on n vertices. This graph has a vertex set of size n, and every pair of distinct vertices is joined by an edge.

If $G = (V, E)$ is a graph with n vertices, then the *complement* $\overline{G}$ of G is the graph with vertex set V that consists of those edges of K_n that are not present in G.

Theorem 2.2.14 *Let $n \geq 2$ and let G be a graph on n vertices. Then G is connected or $\overline{G}$ is connected.*

Proof. We prove the theorem by induction on the number n of vertices. For the base case, assume that $n = 2$. There are two possibilities for the graph G:

1. G contains one edge. In this case, G is connected.

2. G does not contain an edge. In this case, the complement $\overline{G}$ contains one edge and, therefore, $\overline{G}$ is connected.

Thus, for $n = 2$, the theorem is true.

Let $n \geq 2$ and assume that the theorem is true for every graph with n vertices. Let G be graph with $n + 1$ vertices. We have to prove that G is connected or $\overline{G}$ is connected. We consider three cases.

Case 1: There is a vertex v whose degree in G is equal to n.

Since G has $n+1$ vertices, v is connected by an edge to every other vertex of G. Therefore, G is connected.

Case 2: There is a vertex v whose degree in G is equal to 0.

In this case, the degree of v in the graph $\overline{G}$ is equal to n. Since $\overline{G}$ has $n+1$ vertices, v is connected by an edge to every other vertex of $\overline{G}$. Therefore, $\overline{G}$ is connected.

Case 3: For every vertex v, the degree of v in G is in $\{1, 2, \ldots, n-1\}$.

Let v be an arbitrary vertex of G. Let G' be the graph obtained by deleting from G the vertex v, together with all edges that are incident on v. Since G' has n vertices, we know from the induction hypothesis that G' is connected or $\overline{G'}$ is connected.

Let us first assume that G' is connected. Then the graph G is connected as well, because there is at least one edge in G between v and some vertex of G'.

If G' is not connected, then $\overline{G'}$ must be connected. Since we are in Case 3, we know that the degree of v in G is in the set $\{1, 2, \ldots, n-1\}$. It follows that the degree of v in the graph $\overline{G}$ is in this set as well. Hence, there is at least one edge in $\overline{G}$ between v and some vertex in $\overline{G'}$. This implies that $\overline{G}$ is connected. ∎

The previous theorem can be rephrased as follows:

Theorem 2.2.15 *Let $n \geq 2$ and consider the complete graph K_n on n vertices. Color each edge of this graph as either red or blue. Let R be the graph consisting of all the red edges, and let B be the graph consisting of all the blue edges. Then R is connected or B is connected.*

If you like surprising proofs of various mathematical results, you should read the book *Proofs from THE BOOK* by Martin Aigner and Günter Ziegler.

2.3 Asymptotic Notation

Let $f : \mathbb{N} \to \mathbb{R}$ and $g : \mathbb{N} \to \mathbb{R}$ be functions such that $f(n) > 0$ and $g(n) > 0$ for all $n \in \mathbb{N}$.

- We say that $f(n) = O(g(n))$ if the following is true: There exist constants $c > 0$ and $k > 0$ such that for all $n \geq k$,

$$f(n) \leq c \cdot g(n).$$

- We say that $f(n) = \Omega(g(n))$ if the following is true: There exist constants $c > 0$ and $k > 0$ such that for all $n \geq k$,

$$f(n) \geq c \cdot g(n).$$

- We say that $f(n) = \Theta(g(n))$ if $f(n) = O(g(n))$ and $f(n) = \Omega(g(n))$. Thus, there exist constants $c > 0$, $c' > 0$, and $k > 0$ such that for all $n \geq k$,

$$c \cdot g(n) \leq f(n) \leq c' \cdot g(n).$$

For example, for all $n \geq 1$, we have

$$\begin{aligned} 13 + 7n - 5n^2 + 8n^3 &\leq 13 + 7n + 8n^3 \\ &\leq 13n^3 + 7n^3 + 8n^3 \\ &= 28n^3. \end{aligned}$$

Thus, by taking $c = 28$ and $k = 1$, it follows that

$$13 + 7n - 5n^2 + 8n^3 = O(n^3). \tag{2.1}$$

We also have

$$13 + 7n - 5n^2 + 8n^3 \geq -5n^2 + 8n^3.$$

Since $n^3 \geq 5n^2$ for all $n \geq 5$, it follows that, again for all $n \geq 5$,

$$\begin{aligned} 13 + 7n - 5n^2 + 8n^3 &\geq -5n^2 + 8n^3 \\ &\geq -n^3 + 8n^3 \\ &= 7n^3. \end{aligned}$$

Hence, by taking $c = 7$ and $k = 5$, we have shown that

$$13 + 7n - 5n^2 + 8n^3 = \Omega(n^3). \tag{2.2}$$

It follows from (2.1) and (2.2) that

$$13 + 7n - 5n^2 + 8n^3 = \Theta(n^3).$$

2.4 Logarithms

If b and x are real numbers with $b > 1$ and $x > 0$, then $\log_b x$ denotes the logarithm of x with base b. Note that

$$\log_b x = y \text{ if and only if } b^y = x.$$

If $b = 2$, then we write $\log x$ instead of $\log_2 x$. We write $\ln x$ to refer to the natural logarithm of x with base e.

Lemma 2.4.1 *If $b > 1$ and $x > 0$, then*

$$b^{\log_b x} = x.$$

Proof. We have seen above that $y = \log_b x$ if and only if $b^y = x$. Thus, if we write $y = \log_b x$, then $b^{\log_b x} = b^y = x$. ∎

For example, if $x > 0$, then

$$2^{\log x} = x.$$

Lemma 2.4.2 *If $b > 1$, $x > 0$, and a is a real number, then*

$$\log_b(x^a) = a \log_b x.$$

Proof. Let $y = \log_b x$. Then

$$a \log_b x = ay.$$

Since $y = \log_b x$, we have $b^y = x$ and, thus,

$$x^a = (b^y)^a = b^{ay}.$$

Taking logarithms (with base b) on both sides gives

$$\log_b (x^a) = \log_b (b^{ay}) = ay = a \log_b x.$$

∎

For example, for $x > 1$, we get

$$2 \log \log x = \log \left(\log^2 x\right)$$

and

$$2^{2 \log \log x} = 2^{\log\left(\log^2 x\right)} = \log^2 x.$$

Lemma 2.4.3 *If $b > 1$, $c > 1$, and $x > 0$, then*

$$\log_b x = \frac{\log_c x}{\log_c b}.$$

Proof. Let $y = \log_b x$. Then $b^y = x$, and we get

$$\log_c x = \log_c (b^y) = y \log_c b = \log_b x \log_c b.$$

∎

For example, if $x > 0$, then

$$\log x = \frac{\ln x}{\ln 2}.$$

2.5 Exercises

Proofs that use a big hammer:

Theorem: For any integer $n \geq 3$, $\sqrt[n]{2}$ is irrational.

Proof: Assume $\sqrt[n]{2}$ is rational. Then there exist positive integers a and b such that $\sqrt[n]{2} = a/b$. Thus, we have $2 = (a/b)^n$, which is equivalent to $2 \cdot b^n = a^n$, which is equivalent to

$$b^n + b^n = a^n.$$

This contradicts Fermat's Last Theorem. ∎

2.1 Prove that $\sqrt{p}$ is irrational for every prime number p.

2.2 Let n be a positive integer that is not a perfect square. Prove that $\sqrt{n}$ is irrational.

2.3 Use induction to prove that every integer $n \geq 2$ can be written as a product of prime numbers.

2.4 Prove by induction that $n^4 - 4n^2$ is divisible by 3, for all integers $n \geq 1$.

2.5 Prove that

$$\sum_{i=1}^{n} \frac{1}{i^2} < 2 - 1/n,$$

for all integers $n \geq 2$.

2.6 Prove that 9 divides $n^3 + (n+1)^3 + (n+2)^3$, for all integers $n \geq 0$.

2.7 The Fermat numbers $F_0, F_1, F_2, \ldots$ are defined by $F_n = 2^{2^n} + 1$ for $n \geq 0$.

- Prove by induction that

  $$F_0 F_1 F_2 \cdots F_{n-1} = F_n - 2$$

  for all integers $n \geq 1$.

- Prove that for any two distinct integers $n \geq 0$ and $m \geq 0$, the greatest common divisor of F_n and F_m is equal to 1.

- Conclude that there are infinitely many prime numbers.

2.8 Prove by induction that $n! > 2^{1+n/2}$ for all integers $n \geq 3$.

Chapter 3

Counting

> There are three types of people, those who can count and those who cannot count.

Given a set of 23 elements, how many subsets of size 17 are there? How many solutions are there to the equation

$$x_1 + x_2 + \cdots + x_{12} = 873,$$

where $x_1 \geq 0$, $x_2 \geq 0$, $\ldots$, $x_{12} \geq 0$ are integers? In this chapter, we will introduce some general techniques that can be used to answer questions of these types.

3.1 The Product Rule

How many strings of two characters are there, if the first character must be an uppercase letter and the second character must be a digit? Examples of such strings are $A0$, $K7$, and $Z9$. The answer is obviously $26 \cdot 10 = 260$, because there are 26 choices for the first character and, no matter which letter we choose for being the first character, there are 10 choices for the second character. We can look at this in the following way: Consider the "procedure" of writing a string of two characters, the first one being an uppercase letter, and the second one being a digit. Then our original question becomes "how many ways are there to perform this procedure?" Observe that the procedure consists of two "tasks", the first one being writing the first character, and the

second one being writing the second character. Obviously, there are 26 ways to do the first task. Next, observe that, regardless of how we do the first task, there are 10 ways to do the second task. The Product Rule states that the total number of ways to perform the entire procedure is $26 \cdot 10 = 260$.

Product Rule: Assume a procedure consists of performing a sequence of m tasks in order. Furthermore, assume that for each $i = 1, 2, \ldots, m$, there are N_i ways to do the i-th task, regardless of how the first $i - 1$ tasks were done. Then, there are $N_1 N_2 \cdots N_m$ ways to do the entire procedure.

In the example above, we have $m = 2$, $N_1 = 26$, and $N_2 = 10$.

3.1.1 Counting Bitstrings of Length n

Let $n \geq 1$ be an integer. A *bitstring* of length n is a sequence of 0's and 1's. How many bitstrings of length n are there? To apply the Product Rule, we have to specify the "procedure" and the "tasks":

- The procedure is "write a bitstring of length n".
- For $i = 1, 2, \ldots, n$, the i-th task is "write one bit".

There are two ways to do the i-th task, regardless of how we did the first $i - 1$ tasks. Therefore, we can apply the Product Rule with $N_i = 2$ for $i = 1, 2, \ldots, n$, and conclude that there are $N_1 N_2 \cdots N_n = 2^n$ ways to do the entire procedure. As a result, the number of bitstrings of length n is equal to 2^n.

Theorem 3.1.1 *For any integer $n \geq 1$, the number of bitstrings of length n is equal to 2^n.*

3.1.2 Counting Functions

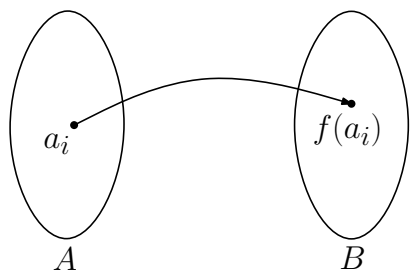

Let $m \geq 1$ and $n \geq 1$ be integers, let A be a set of size m, and let B be a set of size n. How many functions $f : A \to B$ are there?

Write the set A as $A = \{a_1, a_2, \ldots, a_m\}$. Any function $f : A \to B$ is completely specified by the values $f(a_1), f(a_2), \ldots, f(a_m)$, where each such value can be any element of B. Again, we are going to apply the Product Rule. Thus, we have to specify the "procedure" and the "tasks":

- The procedure is "specify the values $f(a_1), f(a_2), \ldots, f(a_m)$".
- For $i = 1, 2, \ldots, m$, the i-th task is "specify the value $f(a_i)$".

For each i, $f(a_i)$ can be any of the n elements of B. As a result, there are $N_i = n$ ways to do the i-th task, regardless of how we did the first $i-1$ tasks. By the Product Rule, there are $N_1 N_2 \cdots N_m = n^m$ ways to do the entire procedure and, hence, this many functions $f : A \to B$. We have proved the following result:

Theorem 3.1.2 *Let $m \geq 1$ and $n \geq 1$ be integers, let A be a set of size m, and let B be a set of size n. The number of functions $f : A \to B$ is equal to n^m.*

Recall that a function $f : A \to B$ is *one-to-one* if for any i and j with $i \neq j$, we have $f(a_i) \neq f(a_j)$. How many one-to-one functions $f : A \to B$ are there?

If $m > n$, then there is no such function. (Do you see why?) Assume that $m \leq n$. To determine the number of one-to-one functions, we use the same procedure and tasks as before.

- Since $f(a_1)$ can be any of the n elements of B, there are $N_1 = n$ ways to do the first task.
- In the second task, we have to specify the value $f(a_2)$. Since the function f is one-to-one and since we have already specified $f(a_1)$, we can choose $f(a_2)$ to be any of the $n-1$ elements in the set $B \setminus \{f(a_1)\}$. As a result, there are $N_2 = n - 1$ ways to do the second task. Note that this is true, regardless of how we did the first task.

- In general, in the i-th task, we have to specify the value $f(a_i)$. Since we have already specified $f(a_1), f(a_2), \ldots, f(a_{i-1})$, we can choose $f(a_i)$ to be any of the $n - i + 1$ elements in the set

  $$B \setminus \{f(a_1), f(a_2), \ldots, f(a_{i-1})\}.$$

  As a result, there are $N_i = n - i + 1$ ways to do the i-th task. Note that this is true, regardless of how we did the first $i - 1$ tasks.

By the Product Rule, there are

$$N_1 N_2 \cdots N_m = n(n-1)(n-2)\cdots(n-m+1)$$

ways to do the entire procedure, which is also the number of one-to-one functions $f : A \to B$.

Recall the *factorial function*

$$k! = \begin{cases} 1 & \text{if } k = 0, \\ 1 \cdot 2 \cdot 3 \cdots k & \text{if } k \geq 1. \end{cases}$$

We can simplify the product

$$n(n-1)(n-2)\cdots(n-m+1)$$

by observing that it is "almost" a factorial:

$$\begin{aligned} & n(n-1)(n-2)\cdots(n-m+1) \\ = \; & n(n-1)(n-2)\cdots(n-m+1) \cdot \frac{(n-m)(n-m-1)\cdots 1}{(n-m)(n-m-1)\cdots 1} \\ = \; & \frac{n(n-1)(n-2)\cdots 1}{(n-m)(n-m-1)\cdots 1} \\ = \; & \frac{n!}{(n-m)!}. \end{aligned}$$

We have proved the following result:

Theorem 3.1.3 *Let $m \geq 1$ and $n \geq 1$ be integers, let A be a set of size m, and let B be a set of size n.*

1. *If $m > n$, then there is no one-to-one function $f : A \to B$.*
2. *If $m \leq n$, then the number of one-to-one functions $f : A \to B$ is equal to*

   $$\frac{n!}{(n-m)!}.$$

3.1.3 Placing Books on Shelves

Let $m \geq 1$ and $n \geq 1$ be integers, and consider m books $B_1, B_2, \ldots, B_m$ and n bookshelves $S_1, S_2, \ldots, S_n$. How many ways are there to place the books on the shelves? Placing the books on the shelves means that

- we specify for each book the shelf at which this book is placed, and
- we specify for each shelf the left-to-right order of the books that are placed on that shelf.

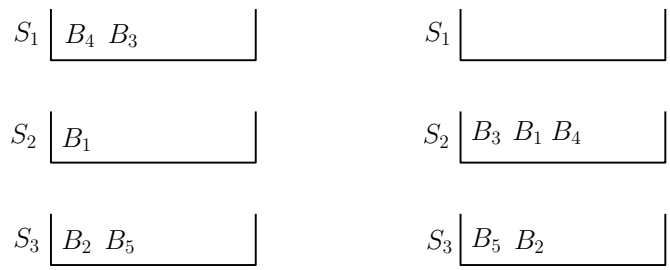

Some bookshelves may be empty. We assume that each shelf is large enough to fit all books. In the figure below, you see two different placements.

We are again going to use the Product Rule to determine the number of placements.

- The procedure is "place the m books on the n shelves".
- For $i = 1, 2, \ldots, m$, the i-th task is "place book B_i on the shelves". When placing book B_i, we can place it on the far left or far right of any shelf or between any two of the books $B_1, \ldots, B_{i-1}$ that have already been placed.

Let us see how many ways there are to do each task.

- Just before we place book B_1, all shelves are empty. Therefore, there are $N_1 = n$ ways to do the first task.
- In the second task, we have to place book B_2. Since B_1 has already been placed, we have the following possibilities for placing B_2:
  - We place B_2 on the far left of any of the n shelves.

- We place B_2 immediately to the right of B_1.

As a result, there are $N_2 = n + 1$ ways to do the second task. Note that this is true, regardless of how we did the first task.

- In general, in the i-th task, we have to place book B_i. Since the books $B_1, B_2, \ldots, B_{i-1}$ have already been placed, we have the following possibilities for placing B_i:

  - We place B_i on the far left of any of the n shelves.
  - We place B_i immediately to the right of one of $B_1, B_2, \ldots, B_{i-1}$.

  As a result, there are $N_i = n + i - 1$ ways to do the i-th task. Note that this is true, regardless of how we did the first $i - 1$ tasks.

Thus, by the Product Rule, there are

$$N_1 N_2 \cdots N_m = n(n+1)(n+2)\cdots(n+m-1)$$

ways to do the entire procedure, which is also the number of placements of the m books on the n shelves. As before, we use factorials to simplify this product:

$$\begin{aligned} & n(n+1)(n+2)\cdots(n+m-1) \\ &= \frac{1\cdot 2\cdot 3\cdots(n-1)}{1\cdot 2\cdot 3\cdots(n-1)}\cdot n(n+1)(n+2)\cdots(n+m-1) \\ &= \frac{(n+m-1)!}{(n-1)!}. \end{aligned}$$

We have proved the following result:

Theorem 3.1.4 *Let $m \geq 1$ and $n \geq 1$ be integers. The number of ways to place m books on n bookshelves is equal to*

$$\frac{(n+m-1)!}{(n-1)!}.$$

3.2 The Bijection Rule

Let $n \geq 0$ be an integer and let S be a set with n elements. How many subsets does S have? If $n = 0$, then $S = \emptyset$ and there is only one subset of S, namely S itself. Assume from now on that $n \geq 1$. As we will see below, asking for the number of subsets of S is exactly the same as asking for the number of bitstrings of length n.

Let A and B be finite sets. Recall that a function $f : A \to B$ is a *bijection* if

- f is one-to-one, i.e., if $a \neq a'$ then $f(a) \neq f(a')$, and
- f is onto, i.e., for each b in B, there is an a in A such that $f(a) = b$.

This means that

- each element of A corresponds to a unique element of B and
- each element of B corresponds to a unique element of A.

It should be clear that this means that A and B contain the same number of elements.

Bijection Rule: Let A and B be finite sets. If there exists a bijection $f : A \to B$, then $|A| = |B|$, i.e., A and B have the same size.

Let us see how we can apply this rule to the subset problem. We define the following two sets A and B:

- $A = \mathcal{P}(S)$, i.e., the power set of S, which is the set of all subsets of S:

$$\mathcal{P}(S) = \{T : T \subseteq S\}.$$

- B is the set of all bitstrings of length n.

We have seen in Theorem 3.1.1 that the set B has size 2^n. Therefore, if we can show that there exists a bijection $f : A \to B$, then, according to the Bijection Rule, we have $|A| = |B|$ and, thus, the number of subsets of S is equal to 2^n.

Write the set S as $S = \{s_1, s_2, \ldots, s_n\}$. We define the function $f : A \to B$ in the following way:

- For any $T \in A$ (i.e., $T \subseteq S$), $f(T)$ is the bitstring $b_1 b_2 \ldots b_n$, where

$$b_i = \begin{cases} 1 & \text{if } s_i \in T, \\ 0 & \text{if } s_i \notin T. \end{cases}$$

For example, assume that $n = 5$.

- If $T = \{s_1, s_3, s_4\}$, then $f(T) = 10110$.

- If $T = S = \{s_1, s_2, s_3, s_4, s_5\}$, then $f(T) = 11111$.

- If $T = \emptyset$, then $f(T) = 00000$.

It is not difficult to see that each subset of S corresponds to a unique bitstring of length n, and each bitstring of length n corresponds to a unique subset of S. Therefore, this function f is a bijection between A and B.

Thus, we have shown that there exists a bijection $f : A \to B$. This, together with Theorem 3.1.1 and the Bijection Rule, implies the following result:

Theorem 3.2.1 *For any integer $n \geq 0$, the number of subsets of a set of size n is equal to 2^n.*

You will probably have noticed that we could have proved this result directly using the Product Rule: The procedure "specify a subset of $S = \{s_1, s_2, \ldots, s_n\}$" can be carried out by specifying, for $i = 1, 2, \ldots, n$, whether or not s_i is contained in the subset. For each i, there are two choices. As a result, there are 2^n ways to do the procedure.

To conclude this section, we remark that we have already been using the Bijection Rule in Section 3.1!

The Product Rule and the Bijection Rule: In order to apply the Product Rule to a counting problem, we need the following:

1. Phrase the counting problem in terms of doing a procedure, consisting of a number of tasks.
2. There must be a one-to-one correspondence between the different ways to do the procedure and the objects we are counting. In other words:
   (a) Each way to do the procedure must correspond to a unique object we are counting.
   (b) Conversely, each object we are counting must correspond to a unique way to do the procedure.
3. Once we have this one-to-one correspondence, the Bijection Rule implies that the number of objects is equal to the number of ways to do the procedure.

3.3 The Complement Rule

Consider strings consisting of 8 characters, each character being a lowercase letter or a digit. Such a string is called a *valid password*, if it contains at least one digit. How many valid passwords are there? One way to answer this question is to first count the valid passwords with exactly one digit, then count the valid passwords with exactly two digits, then count the valid passwords with exactly three digits, etc. As we will see below, it is easier to first count the strings that do *not* contain any digit.

Recall that the *difference* $U \setminus A$ of the two sets U and A is defined as

$$U \setminus A = \{x : x \in U \text{ and } x \notin A\}.$$

Complement Rule: Let U be a finite set and let A be a subset of U. Then

$$|A| = |U| - |U \setminus A|.$$

This rule follows easily from the fact that $|U| = |A| + |U \setminus A|$, which holds because each element in U is either in A or in $U \setminus A$.

To apply the Complement Rule to the password problem, let U be the set of all strings consisting of 8 characters, each character being a lowercase letter or a digit, and let A be the set of all valid passwords, i.e., all strings in U that contain at least one digit. Note that $U \setminus A$ is the set of all strings of 8 characters, each character being a lowercase letter or a digit, that do not contain any digit. In other words, $U \setminus A$ is the set of all strings of 8 characters, where each character is a lowercase letter.

By the Product Rule, the set U has size 36^8, because each string in U has 8 characters, and there are $26 + 10 = 36$ choices for each character. Similarly, the set $U \setminus A$ has size 26^8, because there are 26 choices for each of the 8 characters. Then, by the Complement Rule, the number of valid passwords is equal to

$$|A| = |U| - |U \setminus A| = 36^8 - 26^8 = 2,612,282,842,880.$$

3.4 The Sum Rule

If A and B are two finite sets that are *disjoint*, i.e., $A \cap B = \emptyset$, then it is obvious that the size of $A \cup B$ is equal to the sum of the sizes of A and B.

Sum Rule: Let $A_1, A_2, \ldots, A_m$ be a sequence of finite and pairwise disjoint sets. Then

$$|A_1 \cup A_2 \cup \cdots \cup A_m| = |A_1| + |A_2| + \cdots + |A_m|.$$

Note that we already used this rule in Section 3.3 when we argued why the Complement Rule is correct!

To give an example, consider strings consisting of 6, 7, or 8 characters, each character being a lowercase letter or a digit. Such a string is called a *valid password*, if it contains at least one digit. Let A be the set of all valid passwords. What is the size of A?

For $i = 6, 7, 8$, let A_i be the set of all valid passwords of length i. It is obvious that $A = A_6 \cup A_7 \cup A_8$. Since the three sets A_6, A_7, and A_8 are pairwise disjoint, we have, by the Sum Rule,

$$|A| = |A_6| + |A_7| + |A_8|.$$

We have seen in Section 3.3 that $|A_8| = 36^8 - 26^8$. By the same arguments, we have $|A_6| = 36^6 - 26^6$ and $|A_7| = 36^7 - 26^7$. Thus, the number of valid passwords is equal to

$$|A| = \left(36^6 - 26^6\right) + \left(36^7 - 26^7\right) + \left(36^8 - 26^8\right) = 2,684,483,063,360.$$

3.5 The Principle of Inclusion and Exclusion

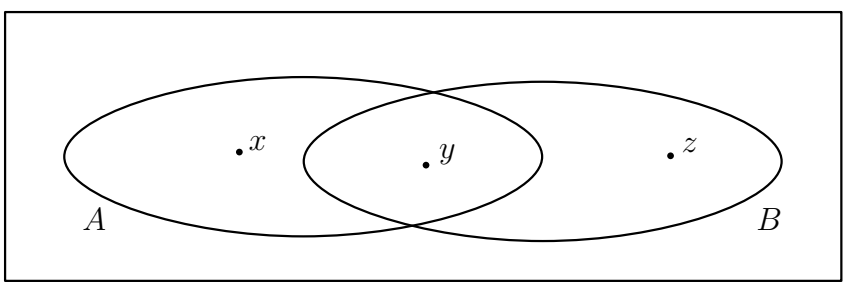

The Sum Rule holds only for sets that are pairwise disjoint. Consider two finite sets A and B that are not necessarily disjoint. How can we determine the size of the union $A \cup B$? We can start with the sum $|A| + |B|$, i.e., we *include* both A and B. In the Venn diagram below,

- x is in A but not in B; it is counted exactly once in $|A| + |B|$,
- z is in B but not in A; it is counted exactly once in $|A| + |B|$,
- y is in A and in B; it is counted exactly twice in $|A| + |B|$.

Based on this, if we subtract the size of the intersection $A \cap B$, i.e., we *exclude* $A \cap B$, then we have counted every element of $A \cup B$ exactly once.

Inclusion-Exclusion: Let A and B be finite sets. Then

$$|A \cup B| = |A| + |B| - |A \cap B|.$$

To give an example, let us count the bitstrings of length 17 that start with 010 or end with 11. Let S be the set of all such bitstrings. Define A to be the set of all bitstrings of length 17 that start with 010, and define B to be the set of all bitstrings of length 17 that end with 11. Then $S = A \cup B$ and, thus, we have to determine the size of $A \cup B$.

- The size of A is equal to the number of bitstrings of length 14, because the first three bits of every string in A are fixed. Therefore, by the Product Rule, we have $|A| = 2^{14}$.
- The size of B is equal to the number of bitstrings of length 15, because the last two bits of every string in B are fixed. Therefore, by the Product Rule, we have $|B| = 2^{15}$.
- Each string in $A \cap B$ starts with 010 *and* ends with 11. Thus, five bits are fixed for every string in $A \cap B$. It follows that the size of $A \cap B$ is equal to the number of bitstrings of length 12. Therefore, by the Product Rule, we have $|A \cap B| = 2^{12}$.

By applying the Inclusion-Exclusion formula, it follows that

$$|S| = |A \cup B| = |A| + |B| - |A \cap B| = 2^{14} + 2^{15} - 2^{12} = 45,056.$$

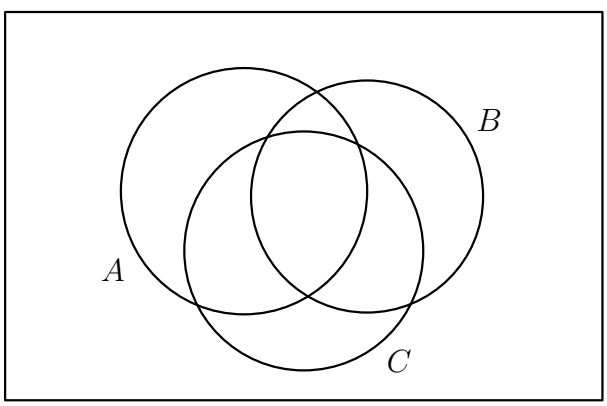

The Inclusion-Exclusion formula can be generalized to more than two sets. You are encouraged to verify, using the Venn diagram below, that the following formula is the correct one for three sets.

Inclusion-Exclusion: Let A, B, and C be finite sets. Then

$$|A \cup B \cup C| = |A| + |B| + |C| - |A \cap B| - |A \cap C| - |B \cap C| + |A \cap B \cap C|.$$

To give an example, how many bitstrings of length 17 are there that start with 010, or end with 11, or have 10 at positions[1] 7 and 8? Let S be the set

[1] The positions are numbered $1, 2, \ldots, 17$.

of all such bitstrings. Define A to be the set of all bitstrings of length 17 that start with 010, define B to be the set of all bitstrings of length 17 that end with 11, and define C to be the set of all bitstrings of length 17 that have 10 at positions 7 and 8. Then $S = A \cup B \cup C$ and, thus, we have to determine the size of $A \cup B \cup C$.

- We have seen before that $|A| = 2^{14}$, $|B| = 2^{15}$, and $|A \cap B| = 2^{12}$.
- We have $|C| = 2^{15}$, because the bits at positions 7 and 8 are fixed for every string in C.
- We have $|A \cap C| = 2^{12}$, because 5 bits are fixed for every string in $A \cap C$.
- We have $|B \cap C| = 2^{13}$, because 4 bits are fixed for every string in $B \cap C$.
- We have $|A \cap B \cap C| = 2^{10}$, because 7 bits are fixed for every string in $A \cap B \cap C$.

By applying the Inclusion-Exclusion formula, it follows that

$$\begin{aligned} |S| &= |A \cup B \cup C| \\ &= |A| + |B| + |C| - |A \cap B| - |A \cap C| - |B \cap C| + |A \cap B \cap C| \\ &= 2^{14} + 2^{15} + 2^{15} - 2^{12} - 2^{12} - 2^{13} + 2^{10} \\ &= 66,560. \end{aligned}$$

3.6 Permutations and Binomial Coefficients

A *permutation* of a finite set S is an *ordered* sequence of the elements of S, in which each element occurs exactly once. For example, the set $S = \{a, b, c\}$ has six permutations:

$$abc, acb, bac, bca, cab, cba$$

Theorem 3.6.1 *Let $n \geq 0$ be an integer and let S be a set with n elements. There are exactly $n!$ many permutations of S.*

Proof. If $n = 0$, then $S = \emptyset$ and the only permutation of S is the empty sequence. Since $0! = 1$, the claim holds for $n = 0$. Assume that $n \geq 1$ and

denote the elements of S by $s_1, s_2, \ldots, s_n$. Consider the procedure "write a permutation of S" and, for $i = 1, 2, \ldots, n$, the task "write the i-th element in the permutation". When we do the i-th task, we have already written $i - 1$ elements of the permutation; we cannot take any of these elements for the i-th task. Therefore, there are $n - (i - 1) = n - i + 1$ ways to do the i-th task. By the Product Rule, there are

$$n \cdot (n-1) \cdot (n-2) \cdots 2 \cdot 1 = n!$$

ways to do the procedure. This number is equal to the number of permutations of S. ∎

Note that we could also have used Theorem 3.1.3 to prove Theorem 3.6.1: A permutation of S can be regarded to be a one-to-one function $f : S \to S$. Therefore, by applying Theorem 3.1.3 with $A = S$, $B = S$ and, thus, $m = n$, we obtain Theorem 3.6.1.

Consider the set $S = \{a, b, c, d, e\}$. How many 3-element subsets does S have? Recall that in a set, the order of the elements does not matter. Here is a list of all 10 subsets of S having size 3:

$$\{a, b, c\}, \{a, b, d\}, \{a, b, e\}, \{a, c, d\}, \{a, c, e\},$$
$$\{a, d, e\}, \{b, c, d\}, \{b, c, e\}, \{b, d, e\}, \{c, d, e\}$$

Definition 3.6.2 Let $n \geq 0$ and $k \geq 0$ be integers. The *binomial coefficient* $\binom{n}{k}$ denotes the number of k-element subsets of an n-element set.

The symbol $\binom{n}{k}$ is pronounced as "n choose k".

The example above shows that $\binom{5}{3} = 10$. Since the empty set has exactly one subset of size zero (the empty set itself), we have $\binom{0}{0} = 1$. Note that $\binom{n}{k} = 0$ if $k > n$. Below, we derive a formula for the value of $\binom{n}{k}$ if $0 \leq k \leq n$.

Let S be a set with n elements and let A be the set of all *ordered* sequences consisting of exactly k pairwise distinct elements of S. We are going to count the elements of A in two different ways.

The first way is by using the Product Rule. This gives

$$|A| = n(n-1)(n-2)\cdots(n-k+1) = \frac{n!}{(n-k)!}. \tag{3.1}$$

Observe that (3.1) also follows from Theorem 3.1.3. (Do you see why?)

In the second way, we do the following:

- Write all $\binom{n}{k}$ subsets of S having size k.
- For each of these subsets, write a list of all $k!$ permutations of this subset.

If we put all these lists together, then we obtain a big list in which each ordered sequence of k pairwise distinct elements of S appears exactly once. In other words, the big list contains each element of A exactly once. Since the big list has size $\binom{n}{k}k!$, it follows that

$$|A| = \binom{n}{k}k!. \tag{3.2}$$

Since the right-hand sides of (3.1) and (3.2) are equal (because they are both equal to $|A|$), we obtain the following result:

Theorem 3.6.3 *Let n and k be integers with $0 \leq k \leq n$. Then*

$$\binom{n}{k} = \frac{n!}{k!(n-k)!}.$$

For example,

$$\binom{5}{3} = \frac{5!}{3!(5-3)!} = \frac{5!}{3!2!} = \frac{1 \cdot 2 \cdot 3 \cdot 4 \cdot 5}{1 \cdot 2 \cdot 3 \cdot 1 \cdot 2} = 10$$

and

$$\binom{0}{0} = \frac{0!}{0!0!} = \frac{1}{1 \cdot 1} = 1;$$

recall that we defined $0!$ to be equal to 1.

3.6.1 Some Examples

First Example: Consider a standard deck of 52 cards. How many hands of 5 cards are there? Any such hand is a 5-element subset of the set of 52 cards and, therefore, the number of hands of 5 cards is equal to

$$\binom{52}{5} = \frac{52!}{5!47!} = \frac{52 \cdot 51 \cdot 50 \cdot 49 \cdot 48}{5 \cdot 4 \cdot 3 \cdot 2 \cdot 1} = 2,598,960.$$

Second Example: Let n and k be integers with $0 \leq k \leq n$. How many bitstrings of length n have exactly k many 1s? We can answer this question using the Product Rule:

- The procedure is "write a bitstring of length n having exactly k many 1s".
- Task 1: Consider the set $\{1, 2, \ldots, n\}$ of positions for the bits of the string. Choose a k-element subset of this set.
- Task 2: Write a 1 in each of the k positions of the chosen subset.
- Task 3: Write a 0 in each of the $n - k$ remaining positions.

There are $\binom{n}{k}$ ways to do the first task, there is one way to do the second task, and there is one way to do the third task. Thus, by the Product Rule, the number of ways to do the procedure and, therefore, the number of bitstrings of length n having exactly k many 1s, is equal to

$$\binom{n}{k} \cdot 1 \cdot 1 = \binom{n}{k}.$$

We can also use the Bijection Rule, by observing, in the same way as we did in Section 3.2, that there is a bijection between

- the set of all bitstrings of length n having exactly k many 1s, and
- the set of all k-element subsets of an n-element set.

Since the latter set has size $\binom{n}{k}$, the former set has size $\binom{n}{k}$ as well.

Theorem 3.6.4 *Let n and k be integers with $0 \leq k \leq n$. The number of bitstrings of length n having exactly k many 1s is equal to $\binom{n}{k}$.*

3.6.2 Newton's Binomial Theorem

You have learned in high school that

$$(x + y)^2 = x^2 + 2xy + y^2.$$

You have probably also seen that

$$(x + y)^3 = x^3 + 3x^2y + 3xy^2 + y^3.$$

What is the expansion of $(x+y)^5$? Observe that

$$(x+y)^5 = (x+y)(x+y)(x+y)(x+y)(x+y).$$

If we expand the expression on the right-hand side, we get terms

$$x^5, x^4y, x^3y^2, x^2y^3, xy^4, y^5,$$

each with some coefficient. What is the coefficient of x^2y^3? We obtain a term x^2y^3, by

- choosing 3 of the 5 terms $x+y$,
- taking y in each of the 3 chosen terms $x+y$, and
- taking x in each of the other 2 terms $x+y$.

Since there are $\binom{5}{3}$ ways to do this, the coefficient of x^2y^3 is equal to $\binom{5}{3} = 10$.

Theorem 3.6.5 (Newton's Binomial Theorem) *For any integer $n \geq 0$, we have*

$$(x+y)^n = \sum_{k=0}^{n} \binom{n}{k} x^{n-k} y^k.$$

Proof. The expression $(x+y)^n$ is the product of n terms $x+y$. By expanding this product, we get a term $x^{n-k}y^k$ for each $k = 0, 1, \ldots, n$, each with some coefficient. We get a term $x^{n-k}y^k$ by

- choosing k of the n terms $x+y$,
- taking y in each of the k chosen terms $x+y$, and
- taking x in each of the other $n-k$ terms $x+y$.

Since there are $\binom{n}{k}$ ways to do this, the coefficient of $x^{n-k}y^k$ is equal to $\binom{n}{k}$. ∎

For example, we have

$$\begin{aligned}(x+y)^3 &= \binom{3}{0}x^3 + \binom{3}{1}x^2y + \binom{3}{2}xy^2 + \binom{3}{3}y^3 \\ &= x^3 + 3x^2y + 3xy^2 + y^3.\end{aligned}$$

To determine the coefficient of $x^{12}y^{13}$ in $(x+y)^{25}$, we take $n = 25$ and $k = 13$ in Newton's Binomial Theorem, and get $\binom{25}{13}$.

What is the coefficient of $x^{12}y^{13}$ in $(2x-5y)^{25}$? Observe that

$$(2x-5y)^{25} = ((2x) + (-5y))^{25}.$$

By replacing x by $2x$, and y by $-5y$ in Newton's Binomial Theorem, we get

$$(2x-5y)^{25} = \sum_{k=0}^{25} \binom{25}{k} (2x)^{25-k}(-5y)^k.$$

By taking $k = 13$, we obtain the coefficient of $x^{12}y^{13}$:

$$\binom{25}{13} \cdot 2^{25-13} \cdot (-5)^{13} = -\binom{25}{13} \cdot 2^{12} \cdot 5^{13}.$$

Newton's Binomial Theorem leads to identities for summations involving binomial coefficients:

Theorem 3.6.6 *For any integer $n \geq 0$, we have*

$$\sum_{k=0}^{n} \binom{n}{k} = 2^n.$$

Proof. Take $x = y = 1$ in Newton's Binomial Theorem. ∎

In Section 3.7, we will see a proof of Theorem 3.6.6 that does not use Newton's Binomial Theorem.

Theorem 3.6.7 *For any integer $n \geq 1$, we have*

$$\sum_{k=0}^{n} (-1)^k \binom{n}{k} = 0.$$

Proof. Take $x = 1$ and $y = -1$ in Newton's Binomial Theorem. ∎

3.7 Combinatorial Proofs

In a combinatorial proof, we show the validity of an identity, such as the one in Theorem 3.6.6, by interpreting it as the answer to a counting problem. The identity is proved by solving this counting problem in two different ways. This gives two answers to the same counting problem. Obviously, these two answers must be equal. Observe that we have already used this approach in Section 3.6: When we determined the formula for $\binom{n}{k}$, we counted, in two different ways, the number of ordered sequences of k pairwise distinct elements from an n-element set. In this section, we will give several other examples of combinatorial proofs.

Theorem 3.7.1 *For any integers n and k with $0 \leq k \leq n$, we have*

$$\binom{n}{k} = \binom{n}{n-k}.$$

Proof. The claim can be proved using Theorem 3.6.3. To obtain a combinatorial proof, let S be a set with n elements. Recall that

- $\binom{n}{k}$ is the number of ways to choose k elements from the set S,

which is the same as

- the number of ways to *not* choose $n-k$ elements from the set S.

The latter number is equal to $\binom{n}{n-k}$.

We can also prove the claim using Theorem 3.6.4:

- The number of bitstrings of length n with exactly k many 1s is equal to $\binom{n}{k}$.
- The number of bitstrings of length n with exactly $n-k$ many 0s is equal to $\binom{n}{n-k}$.

Since these two quantities are equal, the theorem follows. ∎

Theorem 3.7.2 (Pascal's Identity) *For any integers n and k with $1 \leq k \leq n$, we have*

$$\binom{n+1}{k} = \binom{n}{k} + \binom{n}{k-1}.$$

Proof. As in the previous theorem, the claim can be proved using Theorem 3.6.3. To obtain a combinatorial proof, let S be a set with $n+1$ elements. We are going to count the k-element subsets of S in two different ways.

First, by definition, the number of k-element subsets of S is equal to

$$\binom{n+1}{k}. \tag{3.3}$$

For the second way, we choose an element x in S and consider the set $T = S \setminus \{x\}$, i.e., the set obtained by removing x from S. Any k-element subset of S is of exactly one of the following two types:

- The k-element subset of S does not contain x.
  - Any such subset is a k-element subset of T. Since T has size n, there are $\binom{n}{k}$ many k-element subsets of S that do not contain x.
- The k-element subset of S contains x.
  - If A is any such subset, then $B = A \setminus \{x\}$ is a $(k-1)$-element subset of T.
  - Conversely, for any $(k-1)$-element subset B of T, the set $A = B \cup \{x\}$ is a k-element subset of S that contains x.
  - It follows that the number of k-element subsets of S containing x is equal to the number of $(k-1)$-element subsets of T. The latter number is equal to $\binom{n}{k-1}$.

Thus, the second way of counting shows that the number of k-element subsets of S is equal to

$$\binom{n}{k} + \binom{n}{k-1}. \tag{3.4}$$

Since the expressions in (3.3) and (3.4) count the same objects, they must be equal. Therefore, the proof is complete. ∎

Theorem 3.7.3 *For any integer $n \geq 0$, we have*

$$\sum_{k=0}^{n} \binom{n}{k} = 2^n.$$

Proof. We have seen in Theorem 3.6.6 that this identity follows from Newton's Binomial Theorem. Below, we give a combinatorial proof.

Consider a set S with n elements. According to Theorem 3.2.1, this set has 2^n many subsets. A different way to count the subsets of S is by dividing them into (pairwise disjoint) groups according to their sizes. For each k with $0 \leq k \leq n$, consider all k-element subsets of S. The number of such subsets is equal to $\binom{n}{k}$. If we take the sum of all these binomial coefficients, then we have counted each subset of S exactly once. Thus,

$$\sum_{k=0}^{n} \binom{n}{k}$$

is equal to the total number of subsets of S. ∎

Theorem 3.7.4 (Vandermonde's Identity) *For any integers $m \geq 0$, $n \geq 0$, and $r \geq 0$ with $r \leq m$ and $r \leq n$, we have*

$$\sum_{k=0}^{r} \binom{m}{k}\binom{n}{r-k} = \binom{m+n}{r}.$$

Proof. Consider a set S with $m+n$ elements. We are going to count the r-element subsets of S in two different ways.

First, by using the definition of binomial coefficients, the number of r-element subsets of S is equal to $\binom{m+n}{r}$.

For the second way, we partition the set S into two subsets A and B, where A has size m and B has size n. Observe that any r-element subset of S contains

- some elements of A, say k many, and
- $r-k$ elements of B.

The value of k can be any integer in the set $\{0, 1, 2, \ldots, r\}$.

Let k be any integer with $0 \leq k \leq r$, and let N_k be the number of r-element subsets of S that contain exactly k elements of A (and, thus, $r-k$ elements of B). Then, $\sum_{k=0}^{r} N_k$ is equal to the total number of r-element subsets of S and, thus,

$$\sum_{k=0}^{r} N_k = \binom{m+n}{r}.$$

To determine N_k, we use the Product Rule: We obtain any subset that is counted in N_k, by

- choosing k elements in A (there are $\binom{m}{k}$ ways to do this) and
- choosing $r-k$ elements in B (there are $\binom{n}{r-k}$ ways to do this).

It follows that

$$N_k = \binom{m}{k}\binom{n}{r-k}.$$

∎

Corollary 3.7.5 *For any integer $n \geq 0$, we have*

$$\sum_{k=0}^{n} \binom{n}{k}^2 = \binom{2n}{n}.$$

Proof. By taking $m = n = r$ in Vandermonde's Identity, we get

$$\sum_{k=0}^{n} \binom{n}{k}\binom{n}{n-k} = \binom{2n}{n}.$$

Using Theorem 3.7.1, we get

$$\binom{n}{k}\binom{n}{n-k} = \binom{n}{k}\binom{n}{k} = \binom{n}{k}^2.$$

∎

3.8 Pascal's Triangle

> The computational method at the heart of Pascal's work was actually discovered by a Chinese mathematician named Jia Xian around 1050, published by another Chinese mathematician, Zhu Shijie, in 1303, discussed in a work by Cardano in 1570, and plugged into the greater whole of probability theory by Pascal, who ended up getting most of the credit.
>
> — Leonard Mlodinow, *The Drunkard's Walk*, 2008

We have seen that

- $\binom{n}{0} = 1$ for all integers $n \geq 0$,
- $\binom{n}{n} = 1$ for all integers $n \geq 0$,
- $\binom{n}{k} = \binom{n-1}{k-1} + \binom{n-1}{k}$ for all integers $n \geq 2$ and k with $1 \leq k \leq n-1$; see Theorem 3.7.2.

These relations lead to an algorithm for generating binomial coefficients:

Algorithm GENERATEBINOMCOEFF**:**

```
BCoeff(0,0) = 1;
for n = 1,2,3,...
do BCoeff(n,0) = 1;
   for k = 1 to n-1
   do BCoeff(n,k) = BCoeff(n-1,k-1) + BCoeff(n-1,k)
   endfor;
   BCoeff(n,n) = 1
endfor
```

The values $BCoeff(n,k)$ that are computed by this (non-terminating) algorithm satisfy

$$BCoeff(n,k) = \binom{n}{k} \text{ for } 0 \leq k \leq n.$$

The triangle obtained by arranging these binomial coefficients, with the n-th row containing all values $\binom{n}{0}$, $\binom{n}{1}$, ..., $\binom{n}{n}$, is called *Pascal's Triangle*. The figure below shows rows $0, 1, \ldots, 6$:

$$\binom{0}{0}$$

$$\binom{1}{0} \quad \binom{1}{1}$$

$$\binom{2}{0} \quad \binom{2}{1} \quad \binom{2}{2}$$

$$\binom{3}{0} \quad \binom{3}{1} \quad \binom{3}{2} \quad \binom{3}{3}$$

$$\binom{4}{0} \quad \binom{4}{1} \quad \binom{4}{2} \quad \binom{4}{3} \quad \binom{4}{4}$$

$$\binom{5}{0} \quad \binom{5}{1} \quad \binom{5}{2} \quad \binom{5}{3} \quad \binom{5}{4} \quad \binom{5}{5}$$

$$\binom{6}{0} \quad \binom{6}{1} \quad \binom{6}{2} \quad \binom{6}{3} \quad \binom{6}{4} \quad \binom{6}{5} \quad \binom{6}{6}$$

We obtain the values for the binomial coefficients by using the following rules:

- Each value along the boundary is equal to 1.
- Each value in the interior is equal to the sum of the two values above it.

In Figure 3.1, you see rows $0, 1, \ldots, 12$.

Below, we state some of our earlier results using Pascal's Triangle.

- The values in the n-th row are equal to the coefficients in Newton's Binomial Theorem (i.e., Theorem 3.6.5). For example, the coefficients in the expansion of $(x+y)^5$ are given in the 5-th row:

$$(x+y)^5 = x^5 + 5x^4y + 10x^3y^2 + 10x^2y^3 + 5xy^4 + y^5.$$

- Theorem 3.6.6 states that the sum of all values in the n-th row is equal to 2^n.
- Theorem 3.7.1 states that reading the n-th row from left to right gives the same sequence as reading this row from right to left.
- Corollary 3.7.5 states that the sum of the squares of all values in the n-th row is equal to the middle element in the $2n$-th row.

$$
\begin{array}{ccccccccccccc}
 & & & & & & 1 & & & & & & \\
 & & & & & 1 & & 1 & & & & & \\
 & & & & 1 & & 2 & & 1 & & & & \\
 & & & 1 & & 3 & & 3 & & 1 & & & \\
 & & 1 & & 4 & & 6 & & 4 & & 1 & & \\
 & 1 & & 5 & & 10 & & 10 & & 5 & & 1 & \\
1 & & 6 & & 15 & & 20 & & 15 & & 6 & & 1 \\
1 & & 7 & & 21 & & 35 & & 35 & & 21 & & 7 \\
1 & & 8 & & 28 & & 56 & & 70 & & 56 & & 28 \\
1 & & 9 & & 36 & & 84 & & 126 & & 126 & & 84 \\
1 & & 10 & & 45 & & 120 & & 210 & & 252 & & 210 \\
1 & & 11 & & 55 & & 165 & & 330 & & 462 & & 462 \\
1 & & 12 & & 66 & & 220 & & 495 & & 792 & & 924
\end{array}
$$

$$
\begin{array}{ccccccccccccc}
 & & & & & & & & & & & & \\
 & & & & & & & & & & & & \\
 & & & & & & & & & & & & \\
 & & & & & & & & & & & & \\
 & & & & & & & & & & & & \\
 & & & & & & & & & & & & \\
 & & & & & & & & & & & & \\
 & & & & & & & & & & & & \\
 & & & & & & & & & & & & \\
 & & & & & & & & & & & & \\
 & & & & & & & & & & & & \\
 & & & & & & & & & & & & \\
792 & & 495 & & 220 & & 66 & & 12 & & 1 & &
\end{array}
$$

Figure 3.1: Rows $0, 1, \ldots, 12$ of Pascal's Triangle.

3.9 More Counting Problems

3.9.1 Reordering the Letters of a Word

How many different strings can be made by reordering the letters of the 7-letter word

SUCCESS.

It should be clear that the answer is not 7!: If we swap, for example, the two occurrences of C, then we obtain the same string.

The correct answer can be obtained by applying the Product Rule. We start by counting the frequencies of each letter:

- The letter S occurs 3 times.
- The letter C occurs 2 times.
- The letter U occurs 1 time.
- The letter E occurs 1 time.

To apply the Product Rule, we have to specify the procedure and the tasks:

- The procedure is "write the letters occurring in the word SUCCESS".
- The first task is "choose 3 positions out of 7, and write the letter S in each chosen position".
- The second task is "choose 2 positions out of the remaining 4, and write the letter C in each chosen position".
- The third task is "choose 1 position out of the remaining 2, and write the letter U in the chosen position".
- The fourth task is "choose 1 position out of the remaining 1, and write the letter E in the chosen position".

Since there are $\binom{7}{3}$ ways to do the first task, $\binom{4}{2}$ ways to do the second task, $\binom{2}{1}$ ways to do the third task, and $\binom{1}{1}$ way to do the fourth task, it follows that the total number of different strings that can be made by reordering the letters of the word SUCCESS is equal to

$$\binom{7}{3}\binom{4}{2}\binom{2}{1}\binom{1}{1} = 420.$$

In the four tasks above, we first chose the positions for the letter S, then the positions for the letter C, then the position for the letter U, and finally the position for the letter E. If we change the order, then we obtain the same answer. For example, if we choose the positions for the letters in the order C, E, U, S, then we obtain

$$\binom{7}{2}\binom{5}{1}\binom{4}{1}\binom{3}{3},$$

which is indeed equal to 420.

3.9.2 Counting Solutions of Linear Equations

Consider the equation

$$x_1 + x_2 + x_3 = 11.$$

We are interested in the number of solutions (x_1, x_2, x_3), where $x_1 \geq 0$, $x_2 \geq 0$, $x_3 \geq 0$ are integers. Examples of solutions are

$$(2, 3, 6), (3, 2, 6), (0, 11, 0), (2, 0, 9).$$

Observe that we consider $(2, 3, 6)$ and $(3, 2, 6)$ to be different solutions.

We are going to use the Bijection Rule to determine the number of solutions. For this, we define A to be the set of all solutions, i.e.,

$$A = \{(x_1, x_2, x_3) : \ x_1 \geq 0,\ x_2 \geq 0,\ x_3 \geq 0 \text{ are integers, } x_1 + x_2 + x_3 = 11\}.$$

To apply the Bijection Rule, we need a set B and a bijection $f : A \to B$, such that it is easy to determine the size of B. This set B should be chosen such that its elements "encode" the elements of A in a unique way. Consider the following set B:

- B is the set of all bitstrings of length 13 that contain exactly 2 many 1s (and, thus, exactly 11 many 0s).

The function $f : A \to B$ is defined as follows: If (x_1, x_2, x_3) is an element of the set A, then $f(x_1, x_2, x_3)$ is the bitstring

- that starts with x_1 many 0s,
- is followed by one 1,

- is followed by x_2 many 0s,
- is followed by one 1,
- and ends with x_3 many 0s.

For example, we have

$$f(2,3,6) = 0010001000000,$$

$$f(3,2,6) = 0001001000000,$$

$$f(0,11,0) = 1000000000001,$$

and

$$f(2,0,9) = 0011000000000.$$

To show that this function f maps elements of A to elements of B, we have to verify that the string $f(x_1, x_2, x_3)$ belongs to the set B. This follows from the following observations:

- The string $f(x_1, x_2, x_3)$ contains exactly 2 many 1s.
- The number of 0s in the string $f(x_1, x_2, x_3)$ is equal to $x_1 + x_2 + x_3$, which is equal to 11, because (x_1, x_2, x_3) belongs to the set A.
- Thus, $f(x_1, x_2, x_3)$ is a bitstring of length 13 that contains exactly 2 many 1s.

It should be clear that this function f is one-to-one: If we take two different elements (x_1, x_2, x_3) in A, then f gives us two different bitstrings $f(x_1, x_2, x_3)$.

To prove that f is onto, we have to show that for every bitstring b in the set B, there is an element (x_1, x_2, x_3) in A such that $f(x_1, x_2, x_3) = b$. This element of A is obtained by taking

- x_1 to be the number of 0s to the left of the first 1,
- x_2 to be the number of 0s between the two 1s, and
- x_3 to be the number of 0s to the right of the second 1.

For example, if $b = 0000110000000$, then $x_1 = 4$, $x_2 = 0$, and $x_3 = 7$. Note that, since b has length 13 and contains exactly 2 many 1s, we have $x_1 + x_2 + x_3 = 11$ and, therefore, $(x_1, x_2, x_3) \in A$.

Thus, we have shown that $f : A \to B$ is indeed a bijection. We know from Theorem 3.6.4 that B has size $\binom{13}{2}$. Therefore, it follows from the Bijection Rule that

$$|A| = |B| = \binom{13}{2} = 78.$$

The following theorem states this result for general linear equations. You are encouraged to come up with the proof.

Theorem 3.9.1 *Let $k \geq 1$ and $n \geq 0$ be integers. The number of solutions to the equation*

$$x_1 + x_2 + \cdots + x_k = n,$$

where $x_1 \geq 0$, $x_2 \geq 0$, $\ldots$, $x_k \geq 0$ are integers, is equal to

$$\binom{n+k-1}{k-1}.$$

Let us now consider inequalities instead of equations. For example, consider the inequality

$$x_1 + x_2 + x_3 \leq 11.$$

Again, we are interested in the number of solutions (x_1, x_2, x_3), where $x_1 \geq 0$, $x_2 \geq 0$, $x_3 \geq 0$ are integers. This inequality contains the same solutions as before, but it has additional solutions such as

$$(2, 3, 5), (3, 2, 5), (0, 1, 0), (0, 0, 0).$$

As before, we are going to apply the Bijection Rule. We define

$$A = \{(x_1, x_2, x_3) : \ x_1 \geq 0,\ x_2 \geq 0,\ x_3 \geq 0 \text{ are integers, } x_1 + x_2 + x_3 \leq 11\}$$

and B to be the set of all bitstrings of length 14 that contain exactly 3 many 1s (and, thus, exactly 11 many 0s).

The function $f : A \to B$ is defined as follows: If (x_1, x_2, x_3) is an element of A, then $f(x_1, x_2, x_3)$ is the bitstring

- that starts with x_1 many 0s,

- is followed by one 1,
- is followed by x_2 many 0s,
- is followed by one 1,
- is followed by x_3 many 0s,
- is followed by one 1,
- and ends with $14 - (x_1 + x_2 + x_3 + 3)$ many 0s.

For example, we have

$$f(2,3,6) = 00100010000001,$$

$$f(2,3,5) = 00100010000010,$$

$$f(0,1,0) = 10110000000000,$$

and

$$f(0,0,0) = 11100000000000.$$

As before, it can be verified that the string $f(x_1, x_2, x_3)$ belongs to the set B and the function f is a bijection. It then follows from the Bijection Rule that

$$|A| = |B| = \binom{14}{3} = 364.$$

The next theorem gives the answer for the general case. As before, you are encouraged to give a proof.

Theorem 3.9.2 *Let $k \geq 1$ and $n \geq 0$ be integers. The number of solutions to the inequality*

$$x_1 + x_2 + \cdots + x_k \leq n,$$

where $x_1 \geq 0$, $x_2 \geq 0$, $\ldots$, $x_k \geq 0$ are integers, is equal to

$$\binom{n+k}{k}.$$

3.10 The Pigeonhole Principle

In any group of 366 people, there must be two people having the same birthday: Since there are 365 days in a year (ignoring leap years), it is not possible that the birthdays of 366 people are all distinct.

Pigeonhole Principle: Let $k \geq 1$ be an integer. If $k+1$ or more objects are placed into k boxes, then there is at least one box containing two or more objects.
Equivalently, if A and B are two finite sets with $|A| > |B|$, then there is no one-to-one function from A to B.

3.10.1 India Pale Ale

President of the Carleton Computer Science Society	Favorite Drink
Simon Pratt (2013–2014)	India Pale Ale
Lindsay Bangs (2014–2015)	Wheat Beer
Connor Hillen (2015–2016)	Black IPA
Elisa Kazan (2016–2019)	Cider
William So (2019–2020)	Amber Lager

Simon Pratt loves to drink India Pale Ale (IPA). During each day of the month of April (which has 30 days), Simon drinks at least one bottle of IPA. During this entire month, he drinks exactly 45 bottles of IPA. The claim is that there must be a sequence of consecutive days in April, during which Simon drinks exactly 14 bottles of IPA.

To prove this, let b_i be the number of bottles that Simon drinks on April i, for $i = 1, 2, \ldots, 30$. We are given that each b_i is a positive integer (i.e., $b_i \geq 1$) and

$$b_1 + b_2 + \cdots + b_{30} = 45.$$

Define, for $i = 1, 2, \ldots, 30$,

$$a_i = b_1 + b_2 + \cdots + b_i,$$

i.e., a_i is the total number of bottles of IPA that Simon drinks during the first i days of April. Consider the sequence of 60 numbers

$$a_1, a_2, \ldots, a_{30}, a_1 + 14, a_2 + 14, \ldots, a_{30} + 14.$$

Each number in this sequence is an integer that belongs to the set

$$\{1, 2, \ldots, 59\}.$$

Therefore, by the Pigeonhole Principle, these 60 numbers cannot all be distinct. Observe that there are no duplicates in the sequence $a_1, a_2, \ldots, a_{30}$, because all b_i are at least one. Similarly, there are no duplicates in the sequence $a_1 + 14, a_2 + 14, \ldots, a_{30} + 14$. It follows that there are two indices i and j such that

$$a_i = a_j + 14.$$

Observe that j must be less than i and

$$14 = a_i - a_j = b_{j+1} + b_{j+2} + \cdots + b_i.$$

Thus, in the period from April $j + 1$ until April i, Simon drinks exactly 14 bottles of IPA.

3.10.2 Sequences Containing Divisible Numbers

Let $A = \{1, 2, \ldots, 2n\}$ and consider the sequence $n + 1, n + 2, \ldots, 2n$ of elements in A. This sequence has the property that none of its elements divides any other element in the sequence. Note that the sequence has length n. The following theorem states that such a sequence of length $n + 1$ does not exist.

Theorem 3.10.1 *Let $n \geq 1$ and consider a sequence $a_1, a_2, \ldots, a_{n+1}$ of $n+1$ elements from the set $\{1, 2, \ldots, 2n\}$. Then there are two distinct indices i and j such that a_i divides a_j or a_j divides a_i.*

Proof. For each i with $1 \leq i \leq n + 1$, write

$$a_i = 2^{k_i} \cdot q_i,$$

where $k_i \geq 0$ is an integer and q_i is an odd integer. For example,

- if $a_i = 48$, then $k_i = 4$ and $q_i = 3$, because $48 = 2^4 \cdot 3$,
- if $a_i = 1$, then $k_i = 0$ and $q_i = 1$, because $1 = 2^0 \cdot 1$,
- if $a_i = 7$, then $k_i = 0$ and $q_i = 7$, because $7 = 2^0 \cdot 7$.

Consider the sequence $q_1, q_2, \ldots, q_{n+1}$ of $n+1$ integers. Each of these numbers is an odd integer that belongs to the set

$$\{1, 3, 5, \ldots, 2n-1\}.$$

Since this set has size n, the Pigeonhole Principle implies that there must be two numbers in the sequence $q_1, q_2, \ldots, q_{n+1}$ that are equal. In other words, there are two distinct indices i and j such that $q_i = q_j$. It follows that

$$\frac{a_i}{a_j} = \frac{2^{k_i} \cdot q_i}{2^{k_j} \cdot q_j} = 2^{k_i - k_j}.$$

Thus, if $k_i \geq k_j$, then a_j divides a_i. Otherwise, $k_i < k_j$, and a_i divides a_j. ∎

3.10.3 Long Monotone Subsequences

Let $n = 3$, and consider the sequence $20, 10, 9, 7, 11, 2, 21, 1, 20, 31$ of $10 = n^2 + 1$ numbers. This sequence contains an increasing subsequence of length $4 = n + 1$, namely $10, 11, 21, 31$. The following theorem states this result for arbitrary values of n.

Theorem 3.10.2 *Let $n \geq 1$ be an integer. Every sequence of $n^2 + 1$ distinct real numbers contains a subsequence of length $n + 1$ that is either increasing or decreasing.*

Proof. Let $a_1, a_2, \ldots, a_{n^2+1}$ be an arbitrary sequence of $n^2 + 1$ distinct real numbers. For each i with $1 \leq i \leq n^2 + 1$, let inc_i denote the length of the longest increasing subsequence that starts at a_i, and let dec_i denote the length of the longest decreasing subsequence that starts at a_i.

Using this notation, the claim in the theorem can be formulated as follows: There is an index i such that $inc_i \geq n + 1$ or $dec_i \geq n + 1$.

We will prove the claim by contradiction. Thus, we assume that $inc_i \leq n$ and $dec_i \leq n$ for all i with $1 \leq i \leq n^2 + 1$.

Consider the set

$$B = \{(b, c) : 1 \leq b \leq n, 1 \leq c \leq n\},$$

and think of the elements of B as being boxes. For each i with $1 \leq i \leq n^2+1$, the pair (inc_i, dec_i) is an element of B. Thus, we have $n^2 + 1$ elements

(inc_i, dec_i), which are placed in the n^2 boxes of B. By the Pigeonhole Principle, there must be a box that contains two (or more) elements. In other words, there exist two integers i and j such that $i < j$ and

$$(inc_i, dec_i) = (inc_j, dec_j).$$

Recall that the elements in the sequence are distinct. Hence, $a_i \neq a_j$. We consider two cases.

First assume that $a_i < a_j$. Then the length of the longest increasing subsequence starting at a_i must be at least $1+inc_j$, because we can append a_i to the longest increasing subsequence starting at a_j. Therefore, $inc_i \neq inc_j$, which is a contradiction.

The second case is when $a_i > a_j$. Then the length of the longest decreasing subsequence starting at a_i must be at least $1+dec_j$, because we can append a_i to the longest decreasing subsequence starting at a_j. Therefore, $dec_i \neq dec_j$, which is again a contradiction. ∎

3.10.4 There are Infinitely Many Primes

As a final application of the Pigeonhole Principle, we prove the following result:

Theorem 3.10.3 *There are infinitely many prime numbers.*

Proof. The proof is by contradiction. Thus, we assume that there are, say, k prime numbers, and denote them by

$$2 = p_1 < p_2 < \cdots < p_k.$$

Note that k is a fixed integer. Since

$$\lim_{n\to\infty} \frac{2^n}{(n+1)^k} = \infty,$$

we can choose an integer n such that

$$2^n > (n+1)^k.$$

Define the function

$$f : \{1, 2, \ldots, 2^n\} \to \mathbb{N}^k$$

as follows: For any integer x with $1 \leq x \leq 2^n$, consider its prime factorization

$$x = p_1^{m_1} \cdot p_2^{m_2} \cdots p_k^{m_k}.$$

We define

$$f(x) = (m_1, m_2, \ldots, m_k).$$

Since

$$\begin{aligned} m_i &\leq m_1 + m_2 + \cdots + m_k \\ &\leq m_1 \log p_1 + m_2 \log p_2 + \cdots + m_k \log p_k \\ &= \log (p_1^{m_1} \cdot p_2^{m_2} \cdots p_k^{m_k}) \\ &= \log x \\ &\leq n, \end{aligned}$$

it follows that

$$f(x) \in \{0, 1, 2, \ldots, n\}^k.$$

Thus, f is a function

$$f : \{1, 2, \ldots, 2^n\} \to \{0, 1, 2, \ldots, n\}^k.$$

It is easy to see that this function is one-to-one. The set on the left-hand side has size 2^n, whereas the set on the right-hand side has size $(n+1)^k$. It then follows from the Pigeonhole Principle that

$$(n+1)^k \geq 2^n,$$

which contradicts our choice for n. ∎

3.11 Exercises

3.1 A licence plate number consists of a sequence of four uppercase letters followed by three digits. How many licence plate numbers are there?

3.2 A multiple-choice exam consists of 100 questions. Each question has four possible answers a, b, c, and d. How many ways are there to answer the 100 questions (assuming that each question is answered)?

3.3 For each of the following seven cases, determine how many strings of eight uppercase letters there are.

- Letters can be repeated.
- No letter can be repeated.
- The strings start with PQ (in this order) and letters can be repeated.
- The strings start with PQ (in this order) and no letter can be repeated.
- The strings start and end with PQ (in this order) and letters can be repeated.
- The strings start with XYZ (in this order), end with QP (in this order), and letters can be repeated.
- The strings start with XYZ (in this order) or end with QP (in this order), and letters can be repeated.

3.4 If n and d are positive integers, then d is a *divisor* of n, if n/d is an integer.

Determine the number of divisors of the integer

$$1,170,725,783,076,864 = 2^{17} \cdot 3^{12} \cdot 7^5.$$

3.5 Let $k \geq 1$ and $n \geq 1$ be integers. Consider k distinct beer bottles and n distinct students. How many ways are there to hand out the beer bottles to the students, if there is no restriction on how many bottles a student may get?

3.6 The Carleton Computer Science Society has a Board of Directors consisting of one president, one vice-president, one secretary, one treasurer, and a three-person party committee (whose main responsibility is to buy beer for the other four board members). The entire board consists of seven distinct students. If there are $n \geq 7$ students in Carleton's Computer Science program, how many ways are there to choose a Board of Directors?

3.7 The Carleton Computer Science Society has an Academic Events Committee (AEC) consisting of five students and a Beer Committee (BC) consisting of six students (whose responsibility is to buy beer for the AEC).

- Assume there are $n \geq 6$ students in Carleton's Computer Science program. Also, assume that a student can be both on the AEC and on the BC. What is the total number of ways in which these two committees can be chosen?
- Assume there are $n \geq 11$ students in Carleton's Computer Science program. Also, assume that a student cannot be both on the AEC and on the BC. What is the total number of ways in which these two committees can be chosen?

3.8 Let $f \geq 2$, $m \geq 2$, and $k \geq 2$ be integers such that $k \leq f$ and $k \leq m$. The Carleton Computer Science program has f female students and m male students. The Carleton Computer Science Society has a Board of Directors consisting of k students. At least one of the board members is female and at least one of the board members is male. Determine the number of ways in which a Board of Directors can be chosen.

3.9 Let $f \geq 4$ and $m \geq 4$ be integers. The Carleton Computer Science program has f female students and m male students that are eligible to be a TA for COMP 2804. Determine the number of ways to choose eight TAs out of these $f + m$ students, such that the number of female TAs is equal to the number of male TAs

3.10 Let m and n be integers with $0 \leq m \leq n$. There are $n + 1$ students in Carleton's Computer Science program. The Carleton Computer Science Society has a Board of Directors, consisting of one president and m vice-presidents. The president cannot be vice-president. Prove that

$$(n+1)\binom{n}{m} = (n+1-m)\binom{n+1}{m},$$

by determining, in two different ways, the number of ways to choose a Board of Directors.

3.11 In Tic-Tac-Toe, we are given a 3×3 grid, consisting of unmarked cells. Two players, Xavier and Olivia, take turns marking the cells of this grid. When it is Xavier's turn, he chooses an unmarked cell and marks it with the letter X. Similarly, when it is Olivia's turn, she chooses an unmarked cell and marks it with the letter O. The first turn is by Xavier. The players continue making turns until all cells have been marked. Below, you see an example of a completely marked grid.

O	O	X
X	X	O
X	X	O

- What is the number of completely marked grids?
- What is the number of different ways (i.e., ordered sequences) in which the grid can be completely marked, when following the rules given above?

3.12 In how many ways can you paint 200 chairs, if 33 of them must be painted red, 66 of them must be painted blue, and 101 of them must be painted green?

3.13 Let A be the set of all integers $x > 6543$ such that the decimal representation of x has distinct digits, none of which is equal to 7, 8, or 9. (The decimal representation does not have leading zeros.) Determine the size of the set A.

3.14 Let A be the set of all integers $x \in \{1, 2, \ldots, 100\}$ such that the decimal representation of x does not contain the digit 4. (The decimal representation does not have leading zeros.)

- Determine the size of the set A without using the Complement Rule.
- Use the Complement Rule to determine the size of the set A.

3.15 Let A be a set of size m, let B be a set of size n, and assume that $n \geq m \geq 1$. How many functions $f : A \to B$ are there that are *not* one-to-one?

3.16 Consider permutations of the set $\{a, b, c, d, e, f, g\}$ that do not contain bge (in this order) and do not contain eaf (in this order). Prove that the number of such permutations is equal to 4806.

3.17 How many bitstrings of length 8 are there that contain at least 4 consecutive 0s or at least 4 consecutive 1s?

3.18 How many bitstrings of length 77 are there that start with 010 (i.e., have 010 at positions 1, 2, and 3), or have 101 at positions 2, 3, and 4, or have 010 at positions 3, 4, and 5?

3.19 Let $n \geq 12$ be an integer and let $\{B_1, B_2, \ldots, B_n\}$ be a set of n beer bottles. Consider permutations of these bottles such that there are exactly 10 bottles between B_1 and B_n. (B_1 can be to the left or right of B_n.) Prove that the number of such permutations is equal to

$$\binom{n-2}{10} \cdot 10! \cdot 2 \cdot (n-11)!.$$

3.20 Let $n \geq 3$ be an integer. The Gn (or Group of n) is an international forum where the n leaders of the world meet to drink beer together. Two of these leaders are Donald Trump and Justin Trudeau. At the end of their meeting, the n leaders stand on a line and a group photo is taken.

- Determine the number of ways in which the n leaders can be arranged on a line, if Donald Trump and Justin Trudeau are standing next to each other.
- Determine the number of ways in which the n leaders can be arranged on a line, if Donald Trump and Justin Trudeau are not standing next to each other.
- Determine the number of ways in which the n leaders can be arranged on a line, if Donald Trump is to the left of Justin Trudeau. (Donald does not necessarily stand immediately to the left of Justin.)

3.21 A string of letters is called a *palindrome*, if reading the string from left to right gives the same result as reading the string from right to left. For example, *madam* and *racecar* are palindromes. Recall that there are five vowels in the English alphabet: *a*, *e*, *i*, *o*, and *u*.

In this exercise, we consider strings consisting of 28 characters, with each character being a lowercase letter. Determine the number of such strings that start and end with the same letter, or are palindromes, or contain vowels only.

3.22 A *flip* in a bitstring is a pair of adjacent bits that are not equal. For example, the bitstring 010011 has three flips: The first two bits form a flip, the second and third bits form a flip, and the fourth and fifth bits form a flip.

- Determine the number of bitstrings of length 7 that have exactly 3 flips at the following positions: The second and third bits form a flip, the third and fourth bits form a flip, and the fifth and sixth bits form a flip.

- Let $n \geq 2$ and k be integers with $0 \leq k \leq n-1$. Determine the number of bitstrings of length n that have exactly k flips.

3.23 Let m and n be integers with $m \geq n \geq 1$. How many ways are there to place m books on n shelves, if there must be at least one book on each shelf? As in Section 3.1.3, the order on each shelf matters.

3.24 You are given m distinct books $B_1, B_2, \ldots, B_m$ and n *identical* blocks of wood. How many ways are there to arrange these books and blocks in a straight line?

For example, if $m = 5$ and $n = 3$, then three possible arrangements are (W stands for a block of wood)

$$WB_3B_1WB_5B_4WB_2,$$

$$WB_1B_3WB_5B_4WB_2,$$

and

$$B_5WB_3B_1WWB_2B_4.$$

3.25 Let $n \geq 1$ be an integer and consider n boys and n girls. For each of the following three cases, determine how many ways there are to arrange these $2n$ people on a straight line (the order on the line matters):

- All boys stand next to each other and all girls stand next to each other.
- All girls stand next to each other.
- Boys and girls alternate.

3.26 Elisa Kazan has a set $\{C_1, C_2, \ldots, C_{50}\}$ consisting of 50 cider bottles. She divides these bottles among 5 friends, so that each friend receives a subset consisting of 10 bottles. Determine the number of ways in which Elisa can divide the bottles.

3.27 Let $n \geq 1$ be an integer. Consider a tennis tournament with $2n$ participants. In the first round of this tournament, n games will be played and, thus, the $2n$ people have to be divided into n pairs. What is the number of ways in which this can be done?

3.28 The Ottawa Senators and the Toronto Maple Leafs play a best-of-7 series: These two hockey teams play games against each other, and the first team to win 4 games wins the series. Each game has a winner (thus, no game ends in a tie).

A sequence of games can be described by a string consisting of the characters S (indicating that the Senators win the game) and L (indicating that the Leafs win the game). Two possible ways for the Senators to win the series are (L, S, S, S, S) and (S, L, S, L, S, S).

Determine the number of ways in which the Senators can win the series.

3.29 The Beer Committee of the Carleton Computer Science Society has bought large quantities of 10 different types of beer. In order to test which beer students prefer, the committee does the following experiment:

- Out of the $n \geq 10$ students in Carleton's Computer Science program, 10 students are chosen.
- Each of the 10 students chosen drinks one of the 10 beers; no two students drink the same beer.

What is the number of ways in which this experiment can be done?

3.30 Let m, n, k, and ℓ be integers such that $m \geq 1$, $n \geq 1$, $1 \leq \ell \leq k \leq \ell+m$ and $\ell \leq n$.

After a week of hard work, Elisa Kazan goes to her neighborhood pub. This pub has m different types of beer and n different types of cider on tap. Elisa decides to order k pints: At most one pint of each type, and exactly ℓ pints of cider. Determine the number of ways in which Elisa can order these k pints. The order in which Elisa orders matters.

3.31 Let $m \geq 2$ and $n \geq 2$ be even integers. You are given m beer bottles $B_1, B_2, \ldots, B_m$ and n cider bottles $C_1, C_2, \ldots, C_n$. Assume you arrange these $m + n$ bottles on a horizontal line such that

- the leftmost $m/2$ bottles are all beer bottles, and
- the rightmost $n/2$ bottles are all cider bottles.

How many such arrangements are there?

3.32 Consider 10 male students $M_1, M_2, \ldots, M_{10}$ and 7 female students F_1, $F_2, \ldots, F_7$. Assume these 17 students are arranged on a horizontal line such that no two female students are standing next to each other. We are interested in the number of such arrangements, where the order of the students matters.

- Explain what is wrong with the following argument:

  We are going to use the Product Rule:

  - Task 1: Arrange the 7 females on a line. There are 7! ways to do this.
  - Task 2: Choose 6 males. There are $\binom{10}{6}$ ways to do this.
  - Task 3: Place the 6 males chosen in Task 2 in the 6 "gaps" between the females. There are 6! ways to do this.
  - Task 4: At this moment, we have arranged 13 students on a line. We are left with 4 males that have to be placed.
    - Task 4.1: Place one male. There are 14 ways to do this.
    - Task 4.2: Place one male. There are 15 ways to do this.
    - Task 4.3: Place one male. There are 16 ways to do this.
    - Task 4.4: Place one male. There are 17 ways to do this.

  By the Product Rule, the total number of ways to arrange the 17 students is equal to

  $$7! \cdot \binom{10}{6} \cdot 6! \cdot 14 \cdot 15 \cdot 16 \cdot 17 = 43,528,181,760,000.$$

- Determine the number of ways to arrange the 17 students.

  Hint: Use the Product Rule. What is easier to count: Placing the

female students first and then the male students, or placing the male students first and then the female students?

3.33 Let $n \geq 1$ be an integer. A function $f : \{1, 2, \ldots, n\} \to \{1, 2, \ldots, n\}$ is called *awesome*, if there is at least one integer i in $\{1, 2, \ldots, n\}$ for which $f(i) = i$. Determine the number of awesome functions.

3.34 Let $n \geq 2$ be an integer. Consider strings consisting of n digits.

- Determine the number of such strings, in which no two consecutive digits are equal.
- Determine the number of such strings, in which there is at least one pair of consecutive digits that are equal.

3.35 Consider strings consisting of 12 characters, each character being a, b, or c. Such a string is called *valid*, if at least one of the characters is missing. For example, *abababababab* is a valid string, whereas *abababacabab* is not a valid string. How many valid strings are there?

3.36 Consider strings consisting of 40 characters, where each character is an element of $\{a, b, c\}$. Such a string is called *cool*, if it contains exactly 8 many a's or exactly 7 many b's. Determine the number of cool strings.

3.37 A password consists of 100 characters, each character being a digit or a lowercase letter. A password must contain at least two digits. How many passwords are there?

3.38 A password is a string of ten characters, where each character is a lowercase letter, a digit, or one of the eight special characters !, @, #, $, %, &, (, and).

A password is called *awesome*, if it contains at least one digit or at least one special character. Determine the number of awesome passwords.

3.39 A password consists of 100 characters, each character being a digit, a lowercase letter, or an uppercase letter. A password must contain at least one digit, at least one lowercase letter, and at least one uppercase letter. How many passwords are there?
Hint: Recall De Morgan's Law

$$A \cap B \cap C = \overline{\overline{A} \cup \overline{B} \cup \overline{C}}.$$

3.40 A password is a string of 100 characters, where each character is a digit or a lowercase letter. A password is called *valid*, if

- it does not start with *abc*, and
- it does not end with *xyz*, and
- it does not start with 3456.

Determine the number of valid passwords.

3.41 A password is a string of 8 characters, where each character is a lowercase letter or a digit. A password is called *valid*, if it contains at least one digit. In Section 3.3, we have seen that the number of valid passwords is equal to

$$36^8 - 26^8 = 2,612,282,842,880.$$

Explain what is wrong with the following method to count the valid passwords.

> We are going to use the Product Rule.
>
> - The procedure is "write a valid password".
> - Since a valid password contains at least one digit, we choose, in the first task, a position for the digit.
> - The second task is to write a digit at the chosen position.
> - The third task is to write a character (lowercase letter or digit) at each of the remaining 7 positions.
>
> There are 8 ways to do the first task, 10 ways to do the second task, and 36^7 ways to do the third task. Therefore, by the Product Rule, the number of valid passwords is equal to
>
> $$8 \cdot 10 \cdot 36^7 = 6,269,133,127,680.$$

3.42 Consider permutations of the 26 lowercase letters a, b, c, $\ldots$, z.

- How many such permutations contain the string *wine*?

- How many such permutations do not contain any of the strings *wine*, *vodka*, or *coke*?

3.43 Determine the number of integers in the set $\{1, 2, \ldots, 1000\}$ that are not divisible by any of 5, 7, and 11.

3.44 Let $n \geq 4$ be an integer. Determine the number of permutations of $\{1, 2, \ldots, n\}$, in which

- 1 and 2 are next to each other, with 1 to the left of 2, or
- 4 and 3 are next to each other, with 4 to the left of 3.

3.45 Determine the number of functions

$$f : \{1, 2, 3, 4\} \to \{a, b, c, \ldots, z\},$$

such that $f(1) = f(2)$, or $f(3) = f(4)$, or $f(1) \neq f(3)$.

3.46 Let $n \geq 3$ be an integer. Determine the number of permutations of $\{1, 2, \ldots, n\}$, in which

- 1 and 2 are next to each other, with 1 to the left of 2, or
- 2 and 3 are next to each other, with 2 to the left of 3.

Compare your answer with the answer to Exercise 3.44.

3.47 Let n and k be integers with $2 \leq k \leq n$, and consider the set $S = \{1, 2, 3, \ldots, 2n\}$. An ordered sequence of k elements of S is called *valid*, if

- this sequence is strictly increasing, or
- this sequence is strictly decreasing, or
- this sequence contains only even numbers (and duplicate elements are allowed).

Determine the number of valid sequences.

3.48 Let $n \geq 2$ be an integer.

- Determine the number of strings consisting of n characters, where each character is an element of the set $\{a, b, 0\}$.
- Let S be a set consisting of n elements. Determine the number of ordered pairs (A, B), where $A \subseteq S$, $B \subseteq S$, and $A \cap B = \emptyset$.
- Let S be a set consisting of n elements. Consider ordered pairs (A, B), where $A \subseteq S$, $B \subseteq S$, and $|A \cap B| = 1$. Prove that the number of such pairs is equal to $n \cdot 3^{n-1}$.

3.49 In a group of 20 people,

- 6 are blond,
- 7 have green eyes,
- 11 are not blond and do not have green eyes.

How many people in this group are blond and have green eyes?

3.50 Let $n \geq 1$ be an integer.

- Assume that n is odd. Determine the number of bitstrings of length n that contain more 0's than 1's. Justify your answer in plain English.
- Assume that n is even.
  - Determine the number of bitstrings of length n in which the number of 0's is equal to the number of 1's.
  - Determine the number of bitstrings of length n that contain strictly more 0's than 1's.
  - Argue that the binomial coefficient

    $$\binom{n}{n/2}$$

    is an even integer.

3.51 Use Pascal's Identity (Theorem 3.7.2) to prove Newton's Binomial Theorem (i.e., Theorem 3.6.5) by induction.

3.52 Determine the coefficient of $x^{111}y^{444}$ in the expansion of

$$(-17x + 71y)^{555}.$$

3.53 Nick is not only your friendly TA[2], he also has a part-time job in a grocery store. This store sells n different types of India Pale Ale (IPA) and n different types of wheat beer, where $n \geq 2$ is an integer. Prove that

$$\binom{2n}{2} = 2\binom{n}{2} + n^2,$$

by counting, in two different ways, the number of ways to choose two different types of beer.

3.54 You have won the first prize in the *Louis van Gaal Impersonation Contest*[3]. When you arrive at Louis' home to collect your prize, you see n beer bottles $B_1, B_2, \ldots, B_n$, n cider bottles $C_1, C_2, \ldots, C_n$, and n wine bottles $W_1, W_2, \ldots, W_n$. Here, n is an integer with $n \geq 2$. Louis tells you that your prize consists of one beer bottle of your choice, one cider bottle of your choice, and one wine bottle of your choice.

Prove that

$$n^3 = (n-1)^3 + 3(n-1)^2 + 3(n-1) + 1,$$

by counting, in two different ways, the number of ways in which you can choose your prize.

3.55 Let $n \geq 4$ be an integer and consider the set $S = \{1, 2, \ldots, n\}$. Let k be an integer with $2 \leq k \leq n-2$. In this exercise, we consider subsets A of S for which $|A| = k$ and $\{1, 2\} \not\subseteq A$. Let N denote the number of such subsets.

- Use the Sum Rule to determine N.
- Use the Complement Rule to determine N.
- Use the above two results to prove that

$$\binom{n}{k} = \binom{n-2}{k} + 2\binom{n-2}{k-1} + \binom{n-2}{k-2}.$$

[2] Winter term 2017

[3] Louis van Gaal has been coach of AZ, Ajax, Barcelona, Bayern München, Manchester United, and the Netherlands.

3.56 Let $k \geq 1$ be an integer and consider a sequence $n_1, n_2, \ldots, n_k$ of positive integers. Use a combinatorial proof to show that

$$\binom{n_1}{2} + \binom{n_2}{2} + \cdots + \binom{n_k}{2} \leq \binom{n_1 + n_2 + \cdots + n_k}{2}.$$

Hint: For each i with $1 \leq i \leq k$, consider the complete graph on n_i vertices. How many edges does this graph have?

3.57 Let $n \geq 1$ be an integer. Prove that

$$\sum_{k=1}^{n} \binom{n}{k}\binom{n}{k-1} = \binom{2n}{n+1},$$

by determining, in two different ways, the number of ways to choose $n+1$ people from a group consisting of n men and n women.

3.58 Let $n \geq 1$ be an integer. Use Newton's Binomial Theorem (i.e., Theorem 3.6.5) to prove that

$$\sum_{k=1}^{n} \binom{n}{k} 10^k \cdot 26^{n-k} = 36^n - 26^n. \tag{3.5}$$

In the rest of this exercise, you will give a combinatorial proof of this identity.

Consider passwords consisting of n characters, each character being a digit or a lowercase letter. A password must contain at least one digit.

- Use the Complement Rule of Section 3.3 to show that the number of passwords is equal to $36^n - 26^n$.
- Let k be an integer with $1 \leq k \leq n$. Prove that the number of passwords with exactly k digits is equal to $\binom{n}{k}10^k \cdot 26^{n-k}$.
- Explain why the above two parts imply the identity in (3.5).

3.59 Use Newton's Binomial Theorem (i.e., Theorem 3.6.5) to prove that for every integer $n \geq 1$,

$$\sum_{k=0}^{n} \binom{n}{k} 2^k = 3^n. \tag{3.6}$$

In the rest of this exercise, you will give a combinatorial proof of this identity.

Let $A = \{1, 2, 3, \ldots, n\}$ and $B = \{a, b, c\}$. According to Theorem 3.1.2, the number of functions $f : A \to B$ is equal to 3^n.

- Consider a fixed integer k with $0 \leq k \leq n$ and a fixed subset S of A having size k. Determine the number of functions $f : A \to B$ having the property that
  - for all $x \in S$, $f(x) \in \{a, b\}$, and
  - for all $x \in A \setminus S$, $f(x) = c$.
- Explain why this implies the identity in (3.6).

3.60 Use Newton's Binomial Theorem (i.e., Theorem 3.6.5) to prove that for every integer $n \geq 2$,

$$\sum_{k=0}^{n} \binom{n}{k} (n-1)^{n-k} = n^n. \tag{3.7}$$

In the rest of this exercise, you will give a combinatorial proof of this identity.

Consider the set $A = \{1, 2, \ldots, n\}$. According to Theorem 3.1.2, the number of functions $f : A \to A$ is equal to n^n.

- Consider a fixed integer k with $0 \leq k \leq n$ and a fixed subset S of A having size k. Determine the number of functions $f : A \to A$ having the property that
  - for all $x \in S$, $f(x) = x$, and
  - for all $x \in A \setminus S$, $f(x) \neq x$.
- Explain why this implies the identity in (3.7).

3.61 Let $n \geq 66$ be an integer and consider the set $S = \{1, 2, \ldots, n\}$.

- Let k be an integer with $66 \leq k \leq n$. How many 66-element subsets of S are there whose largest element is equal to k?
- Use the result in the first part to prove that

$$\sum_{k=66}^{n} \binom{k-1}{65} = \binom{n}{66}.$$

3.62 Let $a \geq 0$, $b \geq 0$, and $n \geq 0$ be integers, and consider the set $S = \{1, 2, 3, \ldots, a + b + n + 1\}$.

- How many subsets of size $a+b+1$ does S have?
- Let k be an integer with $0 \le k \le n$. Consider subsets T of S such that $|T| = a+b+1$ and the $(a+1)$-st smallest element in T is equal to $a+k+1$. How many such subsets T are there?
- Use the above results to prove that

$$\sum_{k=0}^{n} \binom{a+k}{k}\binom{b+n-k}{n-k} = \binom{a+b+n+1}{n}.$$

3.63 Let $n \ge 0$ and $k \ge 0$ be integers.

- How many bitstrings of length $n+1$ have exactly $k+1$ many 1s?
- Let i be an integer with $k \le i \le n$. What is the number of bitstrings of length $n+1$ that have exactly $k+1$ many 1s and in which the rightmost 1 is at position $i+1$?
- Use the above two results to prove that

$$\sum_{i=k}^{n} \binom{i}{k} = \binom{n+1}{k+1}.$$

3.64 Let k, m, and n be integers with $0 \le k \le m \le n$, and let S be a set of size n. Prove that

$$\binom{n}{k}\binom{n-k}{m-k} = \binom{n}{m}\binom{m}{k},$$

by determining, in two different ways, the number of ordered pairs (A, B) with $A \subseteq S$, $B \subseteq S$, $A \subseteq B$, $|A| = k$, and $|B| = m$.

3.65 Let m and n be integers with $0 \le m \le n$, and let S be a set of size n. Prove that

$$\sum_{k=m}^{n} \binom{n}{k}\binom{k}{m} = 2^{n-m}\binom{n}{m},$$

by determining, in two different ways, the number of ordered pairs (A, B) with $A \subseteq S$, $|A| = m$, $B \subseteq S$, and $A \cap B = \emptyset$.
Hint: The size of B can be any of the values $n-m, n-(m+1), n-(m+2), \ldots, n-n$. What is the number of pairs (A, B) having the properties above and for which $|B| = n-k$?

3.66 Let m and n be integers with $0 \leq m \leq n$.

- How many bitstrings of length $n+1$ have exactly m many 1s?
- Let k be an integer with $0 \leq k \leq m$. What is the number of bitstrings of length $n+1$ that have exactly m many 1s and that start with $\underbrace{1 \cdots 1}_{k}0$?
- Use the above two results to prove that

$$\sum_{k=0}^{m} \binom{n-k}{m-k} = \binom{n+1}{m}.$$

3.67 Let m and n be integers with $0 \leq m \leq n$. Use Exercises 3.10, 3.64, and 3.66 to prove that

$$\sum_{k=0}^{m} \frac{\binom{m}{k}}{\binom{n}{k}} = \frac{n+1}{n+1-m}.$$

3.68 Let $n \geq 1$ be an integer. Prove that

$$\sum_{k=1}^{n} k \binom{n}{k}^2 = n \binom{2n-1}{n-1},$$

by determining, in two different ways, the number of ways a committee can be chosen from a group of n men and n women. Such a committee has a woman as the chair and $n-1$ other members.

3.69 Let $n \geq 2$ be an integer and consider the set $S = \{1, 2, \ldots, n\}$. An ordered triple (A, x, y) is called *awesome*, if (i) $A \subseteq S$, (ii) $x \in A$, and (iii) $y \in A$.

- Let k be an integer with $1 \leq k \leq n$. Determine the number of awesome triples (A, x, y) with $|A| = k$.
- Prove that the number of awesome triples (A, x, y) with $x = y$ is equal to

$$n \cdot 2^{n-1}.$$

- Determine the number of awesome triples (A, x, y) with $x \neq y$.

- Use the above results to prove that

$$\sum_{k=1}^{n} k^2 \binom{n}{k} = n(n-1) \cdot 2^{n-2} + n \cdot 2^{n-1}.$$

3.70 Let $n \geq 1$ be an integer, and let X and Y be two disjoint sets, each consisting of n elements. An ordered triple (A, B, C) of sets is called *cool*, if

$$A \subseteq X, B \subseteq Y, C \subseteq B, \text{ and } |A| + |B| = n.$$

- Let k be an integer with $0 \leq k \leq n$. Determine the number of cool triples (A, B, C) for which $|A| = k$.

- Let k be an integer with $0 \leq k \leq n$. Determine the number of cool triples (A, B, C) for which $|C| = k$.

- Use the above two results to prove that

$$\sum_{k=0}^{n} \binom{n}{k}^2 \cdot 2^{n-k} = \sum_{k=0}^{n} \binom{n}{k} \binom{2n-k}{n}.$$

3.71

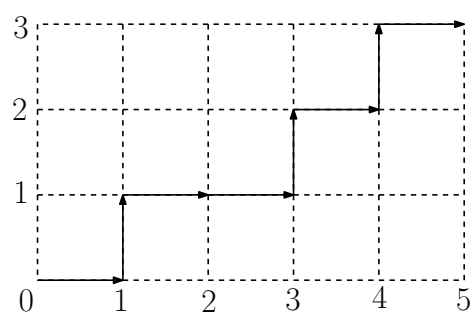

Let $m \geq 1$ and $n \geq 1$ be integers. Consider a rectangle whose horizontal side has length m and whose vertical side has length n. A path from the bottom-left corner to the top-right corner is called *valid*, if in each step, it either goes one unit to the right or one unit upwards. In the example below, you see a valid path for the case when $m = 5$ and $n = 3$.

How many valid paths are there?

3.72 Let $n \geq 1$ be an integer. Prove that

$$\sum_{k=1}^{n} k \binom{n}{k} = n \cdot 2^{n-1}.$$

Hint: Take the derivative of $(1+x)^n$.

3.73 A string consisting of characters is called *cool*, if exactly one character in the string is equal to the letter x and each other character is a digit. Let $n \geq 1$ be an integer.

- Determine the number of cool strings of length n.
- Let k be an integer with $1 \leq k \leq n$. Determine the number of cool strings of length n that contain exactly $n-k$ many 0's.
- Use the above two results to prove that

$$\sum_{k=1}^{n} k \binom{n}{k} 9^{k-1} = n \cdot 10^{n-1}.$$

3.74 Let $n \geq 1$ be an integer. We consider binary $2 \times n$ matrices, i.e., matrices with 2 rows and n columns, in which each entry is 0 or 1. Any column in such a matrix is of one of four types, based on the bits that occur in this column. We will refer to these types as $\binom{0}{0}$-columns, $\binom{0}{1}$-columns, $\binom{1}{0}$-columns, and $\binom{1}{1}$-columns. For example, in the 2×7 matrix below, the first, second, and fifth columns are $\binom{0}{1}$-columns, the third and seventh columns are $\binom{1}{1}$-columns, the fourth column is a $\binom{0}{0}$-column, and the sixth column is a $\binom{1}{0}$-column.

0	0	1	0	0	1	1
1	1	1	0	1	0	1

For the rest of this exercise, let k be an integer with $0 \leq k \leq 2n$. A binary $2 \times n$ matrix is called *awesome*, if it contains exactly k many 0's.

- How many 1's are there in an awesome $2 \times n$ matrix?
- How many awesome $2 \times n$ matrices are there?
- Let i be an integer and consider an arbitrary awesome $2 \times n$ matrix M with exactly $n-i$ many $\binom{1}{1}$-columns.

  - Prove that $\lceil k/2 \rceil \leq i \leq k$.
  - Determine the number of $\binom{0}{1}$-columns plus the number of $\binom{1}{0}$-columns in M.

- Let i be an integer. Prove that the number of awesome $2 \times n$ matrices with exactly $n - i$ many $\binom{1}{1}$-columns is equal to

$$2^{2i-k}\binom{n}{n-i}\binom{i}{2i-k}.$$

- Use the above results to prove that

$$\sum_{i=\lceil k/2 \rceil}^{k} 2^{2i}\binom{n}{i}\binom{i}{k-i} = 2^k\binom{2n}{k}.$$

3.75 How many different strings can be obtained by reordering the letters of the word MississippiMills. (This is a town close to Ottawa. James Naismith, the inventor of basketball, was born there.)

3.76 In this exercise, we consider strings that can be obtained by reordering the letters of the word ENGINE.

- Determine the number of strings that can be obtained.
- Determine the number of strings in which the two letters E are next to each other.
- Determine the number of strings in which the two letters E are not next to each other and the two letters N are not next to each other.

3.77 Determine the number of elements x in the set $\{1, 2, 3, \ldots, 99999\}$ for which the sum of the digits in the decimal representation of x is equal to 8. An example of such an element x is 3041.

3.78 In Theorems 3.9.1 and 3.9.2, we have seen how many solutions (in non-negative integers) there are for equations of the type

$$x_1 + x_2 + \cdots + x_k = n$$

and inequalities of the type

$$x_1 + x_2 + \cdots + x_k \leq n.$$

Use this to prove the following identity:

$$\sum_{i=0}^{n} \binom{i+k-1}{k-1} = \binom{n+k}{k}.$$

3.79 Let n and k be integers with $n \geq k \geq 1$. How many solutions are there to the equation

$$x_1 + x_2 + \cdots + x_k = n,$$

where $x_1 \geq 1$, $x_2 \geq 1$, $\ldots$, $x_k \geq 1$ are integers?
Hint: In Theorem 3.9.1, we have seen the answer if $x_1 \geq 0$, $x_2 \geq 0$, $\ldots$, $x_k \geq 0$.

3.80 In this exercise, we consider sequences consisting of five digits.

- Determine the number of 5-digit sequences $d_1d_2d_3d_4d_5$, whose digits are decreasing, i.e., $d_1 > d_2 > d_3 > d_4 > d_5$.
- Determine the number of 5-digit sequences $d_1d_2d_3d_4d_5$, whose digits are non-increasing, i.e., $d_1 \geq d_2 \geq d_3 \geq d_4 \geq d_5$.

  Hint: Consider the numbers $x_1 = d_1 - d_2, x_2 = d_2 - d_3, x_3 = d_3 - d_4, x_4 = d_4 - d_5, x_5 = d_5$. What do you know about $x_1 + x_2 + x_3 + x_4 + x_5$?

3.81 The square in the left figure below is divided into nine cells. In each cell, we write one of the numbers -1, 0, and 1.

0	1	0
1	1	-1
-1	0	-1

Use the Pigeonhole Principle to prove that, among the rows, columns, and main diagonals, there exist two that have the same sum. For example, in the right figure above, both main diagonals have sum 0. (Also, the two topmost rows both have sum 1, whereas the bottom row and the right column both have sum -2.)

3.82 Let S be a set consisting of 19 two-digit integers. Thus, each element of S belongs to the set $\{10, 11, \ldots, 99\}$.

Use the Pigeonhole Principle to prove that this set S contains two distinct elements x and y, such that the sum of the two digits of x is equal to the sum of the two digits of y.

3.83 Let S be a set consisting of 9 people. Every person x in S has an age $age(x)$, which is an integer with $1 \leq age(x) \leq 60$.

- Assume that there are two people in S having the same age. Prove that there exist two distinct subsets A and B of S such that (i) both A and B are non-empty, (ii) $A \cap B = \emptyset$, and (iii) $\sum_{x \in A} age(x) = \sum_{x \in B} age(x)$.
- Assume that all people in S having different ages. Use the Pigeonhole Principle to prove that there exist two distinct subsets A and B of S such that (i) both A and B are non-empty, and (ii) $\sum_{x \in A} age(x) = \sum_{x \in B} age(x)$.
- Assume that all people in S having different ages. Prove that there exist two distinct subsets A and B of S such that (i) both A and B are non-empty, (ii) $A \cap B = \emptyset$, and (iii) $\sum_{x \in A} age(x) = \sum_{x \in B} age(x)$.

3.84 Let $n \geq 1$ be an integer. Use the Pigeonhole Principle to prove that in any set of $n+1$ integers from $\{1, 2, \ldots, 2n\}$, there are two elements that are consecutive (i.e., differ by one).

3.85 Let $n \geq 1$ be an integer. Use the Pigeonhole Principle to prove that in any set of $n+1$ integers from $\{1, 2, \ldots, 2n\}$, there are two elements whose sum is equal to $2n+1$.

3.86 Let $S_1, S_2, \ldots, S_{50}$ be a sequence consisting of 50 subsets of the set $\{1, 2, \ldots, 55\}$. Assume that each of these 50 subsets consists of at least seven elements.

Use the Pigeonhole Principle to prove that there exist two distinct indices i and j, such that the largest element in S_i is equal to the largest element in S_j.

3.87 Consider five points in a square with sides of length one. Use the Pigeonhole Principle to prove that there are two of these points having distance at most $1/\sqrt{2}$.

3.88 Let $S_1, S_2, \ldots, S_{26}$ be a sequence consisting of 26 subsets of the set $\{1, 2, \ldots, 9\}$. Assume that each of these 26 subsets consists of at most three elements. Use the Pigeonhole Principle to prove that there exist two distinct indices i and j, such that

$$\sum_{x \in S_i} x = \sum_{x \in S_j} x,$$

i.e., the sum of the elements in S_i is equal to the sum of the elements in S_j. *Hint:* What are the possible values for $\sum_{x \in S_i} x$?

3.89 Let S be a set of 90 positive integers, each one having at most 25 digits in decimal notation. Use the Pigeonhole Principle to prove that there are two distinct subsets A and B of S that have the same sum, i.e.,

$$\sum_{x \in A} x = \sum_{x \in B} x.$$

3.90 Let $n \geq 2$ be an integer.

- Let S be a set of $n + 1$ integers. Prove that S contains two elements whose difference is divisible by n.

  Hint: Use the Pigeonhole Principle.

- Prove that there is an integer that is divisible by n and whose decimal representation only contains the digits 0 and 5.

  Hint: Consider the integers 5, 55, 555, 5555, ...

3.91 In this exercise, we consider the sequence

$$3^0, 3^1, 3^2, \ldots, 3^{1000}$$

of integers.

- Prove that this sequence contains two distinct elements whose difference is divisible by 1000. That is, prove that there exist two integers m and n with $0 \leq m < n \leq 1000$, such that $3^n - 3^m$ is divisible by 1000.

  Hint: Consider each element in the sequence modulo 1000 and use the Pigeonhole Principle.

- Use the first part to prove that the sequence

$$3^1, 3^2, \ldots, 3^{1000}$$

contains an element whose decimal representation ends with 001. In other words, the last three digits in the decimal representation are 001.

3.92 Let $n \geq 2$ be an integer and let $G = (V, E)$ be a graph whose vertex set V has size n and whose edge set E is non-empty. The degree of any vertex u is defined to be the number of edges in E that contain u as a vertex. Prove that there exist at least two vertices in G that have the same degree.
Hint: Consider the cases when G is connected and G is not connected separately. In each case, apply the Pigeonhole Principle. Alternatively, consider a vertex of maximum degree together with its adjacent vertices and, again, apply the Pigeonhole Principle.

3.93 Let $d \geq 1$ be an integer. A point p in $\mathbb{R}^d$ is represented by its d real coordinates as $p = (p_1, p_2, \ldots, p_d)$. The *midpoint* of two points $p = (p_1, p_2, \ldots, p_d)$ and $q = (q_1, q_2, \ldots, q_d)$ is the point

$$\left(\frac{p_1 + q_1}{2}, \frac{p_2 + q_2}{2}, \ldots, \frac{p_d + q_d}{2}\right).$$

Let P be a set of $2^d + 1$ points in $\mathbb{R}^d$, all of which have integer coordinates.

Use the Pigeonhole Principle to prove that this set P contains two distinct elements whose midpoint has integer coordinates.
Hint: The sum of two even integers is even, and the sum of two odd integers is even.

Chapter 4

Recursion

> In order to understand recursion, you must first understand recursion.

Recursion is the concept where an object (such as a function, a set, or an algorithm) is defined in the following way:

- There are one or more base cases.
- There are one or more rules that define an object in terms of "smaller" objects that have already been defined.

In this chapter, we will see several examples of such recursive definitions and how to use them to solve counting problems.

4.1 Recursive Functions

Recall that $\mathbb{N} = \{0, 1, 2, \ldots\}$ denotes the set of natural numbers. Consider the following recursive definition of a function $f : \mathbb{N} \to \mathbb{N}$:

$$\begin{aligned} f(0) &= 3, \\ f(n) &= 2 \cdot f(n-1) + 3, \text{ if } n \geq 1. \end{aligned}$$

These two rules indeed *define* a function, because $f(0)$ is uniquely defined and for any integer $n \geq 1$, if $f(n-1)$ is uniquely defined, then $f(n)$ is also uniquely defined, because it is equal to $2 \cdot f(n-1)+3$. Therefore, by induction, for any natural number n, the function value $f(n)$ is uniquely defined. We can obtain the values $f(n)$ in the following way:

- We are given that $f(0) = 3$.
- If we apply the recursive rule with $n = 1$, then we get

$$f(1) = 2 \cdot f(0) + 3 = 2 \cdot 3 + 3 = 9.$$

- If we apply the recursive rule with $n = 2$, then we get

$$f(2) = 2 \cdot f(1) + 3 = 2 \cdot 9 + 3 = 21.$$

- If we apply the recursive rule with $n = 3$, then we get

$$f(3) = 2 \cdot f(2) + 3 = 2 \cdot 21 + 3 = 45.$$

- If we apply the recursive rule with $n = 4$, then we get

$$f(4) = 2 \cdot f(3) + 3 = 2 \cdot 45 + 3 = 93.$$

Can we "solve" this recurrence relation? That is, can we express $f(n)$ in terms of n only? By looking at these values, you may see a pattern, i.e., you may guess that for each $n \geq 0$,

$$f(n) = 3 \cdot 2^{n+1} - 3. \tag{4.1}$$

We prove by induction that this is correct: If $n = 0$, then $f(n) = f(0) = 3$ and $3 \cdot 2^{n+1} - 3 = 3 \cdot 2^{0+1} - 3 = 3$. Thus, (4.1) is true for $n = 0$. Let $n \geq 1$ and assume that (4.1) is true for $n - 1$, i.e., assume that

$$f(n-1) = 3 \cdot 2^n - 3.$$

Then

$$\begin{aligned} f(n) &= 2 \cdot f(n-1) + 3 \\ &= 2\left(3 \cdot 2^n - 3\right) + 3 \\ &= 3 \cdot 2^{n+1} - 3. \end{aligned}$$

Thus, we have proved by induction that (4.1) holds for all integers $n \geq 0$.

A recursive definition of factorials: Consider the following recursive definition of a function $g : \mathbb{N} \to \mathbb{N}$:

$$\begin{aligned} g(0) &= 1, \\ g(n) &= n \cdot g(n-1), \text{ if } n \geq 1. \end{aligned}$$

As in the previous example, a simple induction proof shows that these rules uniquely define the value $g(n)$ for each $n \geq 0$. We leave it to the reader to verify that g is the factorial function, i.e., $g(n) = n!$ for each $n \geq 0$.

A recursive definition of binomial coefficients: Consider the following recursive definition of a function $B : \mathbb{N} \times \mathbb{N} \to \mathbb{N}$ with two variables:

$$\begin{aligned} B(n,0) &= 1, \text{ if } n \geq 0, \\ B(n,n) &= 1, \text{ if } n \geq 0, \\ B(n,k) &= B(n-1,k-1) + B(n-1,k), \text{ if } n \geq 2 \text{ and } 1 \leq k \leq n-1. \end{aligned}$$

The recursive rule has the same form as Pascal's Identity in Theorem 3.7.2. The first base case shows that $B(n,0) = 1 = \binom{n}{0}$, whereas the second base case shows that $B(n,n) = 1 = \binom{n}{n}$. From this, it can be shown by induction that $B(n,k) = \binom{n}{k}$ for all n and k with $0 \leq k \leq n$.

4.2 Fibonacci Numbers

I'll have an order of the Fibonachos.

The *Fibonacci numbers* are defined using the following rules:

$$\begin{aligned} f_0 &= 0, \\ f_1 &= 1, \\ f_n &= f_{n-1} + f_{n-2}, \text{ if } n \geq 2. \end{aligned}$$

In words, there are two base cases (i.e., 0 and 1) and each next element in the sequence is the sum of the previous two elements. This gives the sequence

$$0, 1, 1, 2, 3, 5, 8, 13, 21, 34, 55, 89, 144, \ldots$$

The following theorem states that we can "solve" this recurrence relation. That is, we can express the n-th Fibonacci number f_n in a non-recursive way, i.e., without using any other Fibonacci numbers.

Theorem 4.2.1 *Let* $\varphi = \frac{1+\sqrt{5}}{2}$ *and* $\psi = \frac{1-\sqrt{5}}{2}$ *be the two solutions of the quadratic equation* $x^2 = x + 1$*. Then, for all* $n \geq 0$*, we have*

$$f_n = \frac{\varphi^n - \psi^n}{\sqrt{5}}.$$

Proof. We prove the claim by induction on n. There are two base cases[1]:

- Both f_0 and $\frac{\varphi^0 - \psi^0}{\sqrt{5}}$ are equal to 0.
- Both f_1 and $\frac{\varphi^1 - \psi^1}{\sqrt{5}}$ are equal to 1.

Let $n \geq 2$ and assume that the claim is true for $n-2$ and $n-1$. In other words, assume that

$$f_{n-2} = \frac{\varphi^{n-2} - \psi^{n-2}}{\sqrt{5}}$$

and

$$f_{n-1} = \frac{\varphi^{n-1} - \psi^{n-1}}{\sqrt{5}}.$$

We have to prove that the claim is true for n as well. Using the definition of f_n, the two assumptions, and the identities $\varphi^2 = \varphi + 1$ and $\psi^2 = \psi + 1$, we get

$$\begin{aligned} f_n &= f_{n-1} + f_{n-2} \\ &= \frac{\varphi^{n-1} - \psi^{n-1}}{\sqrt{5}} + \frac{\varphi^{n-2} - \psi^{n-2}}{\sqrt{5}} \\ &= \frac{\varphi^{n-2}(\varphi + 1)}{\sqrt{5}} - \frac{\psi^{n-2}(\psi + 1)}{\sqrt{5}} \\ &= \frac{\varphi^{n-2} \cdot \varphi^2}{\sqrt{5}} - \frac{\psi^{n-2} \cdot \psi^2}{\sqrt{5}} \\ &= \frac{\varphi^n - \psi^n}{\sqrt{5}}. \end{aligned}$$

∎

[1] Do you see why there are two base cases?

4.2.1 Counting 00-Free Bitstrings

A bitstring is called 00-*free*, if it does not contain two 0's next to each other. Examples of 00-free bitstrings are 10, 010, 0101010101, and 1111111. On the other hand, neither of the two bitstrings 101001 and 0100011 is 00-free.

For any integer $n \geq 1$, what is the number of 00-free bitstrings having length n? Since we do not know the answer yet, we introduce a variable B_n, one for each $n \geq 1$, for the number of such strings. Thus,

- B_n denotes the number of 00-free bitstrings of length n.

Let us start by determining B_n for some small values of n. There are two bitstrings of length 1:

$$0, 1.$$

Since neither of them contains 00, we have $B_1 = 2$. There are four bitstrings of length 2:

$$00, 10, 01, 11.$$

Since three of them do not contain 00, we have $B_2 = 3$. Similarly, there are eight bitstrings of length 3:

$$000, 001, 010, 100, 011, 101, 110, 111.$$

Since five of them do not contain 00, we have $B_3 = 5$.

Let $n \geq 3$. We are going to express B_n in terms of the previous two values B_{n-1} and B_{n-2}. This, together with the two base cases $B_1 = 2$ and $B_2 = 3$, will give a recurrence relation for the entire sequence.

Consider a matrix that contains all 00-free bitstrings of length n, one string per row. Since the number of such strings is equal to B_n, the matrix has B_n rows. Also, the matrix has n columns, because the strings have length n.

We rearrange the rows of the matrix such that all strings in the *top part* start with 1 and all strings in the *bottom part* start with 0.

- How many rows are there in the top part? Any string in the top part starts with 1 and is followed by a bitstring of length $n-1$ that does not contain 00. Thus, if we take the rows in the top part and delete the first bit from each row, then we obtain all 00-free bitstrings of length $n-1$. Since the number of 00-free bitstrings of length $n-1$ is equal to B_{n-1}, it follows that the top part of the matrix consists of B_{n-1} rows.

- How many rows are there in the bottom part? Any string in the bottom part starts with 0. Since the string does not contain 00, the second bit must be 1. After these first two bits, we have a bitstring of length $n-2$ that does not contain 00. Thus, if we take the rows in the bottom part and delete the first two bits from each row, then we obtain all 00-free bitstrings of length $n-2$. Since the number of 00-free bitstrings of length $n-2$ is equal to B_{n-2}, it follows that the bottom part of the matrix consists of B_{n-2} rows.

Thus, on the one hand, the matrix has B_n rows. On the other hand, this matrix has $B_{n-1} + B_{n-2}$ rows. Therefore, we have $B_n = B_{n-1} + B_{n-2}$.

To summarize, we have proved that the values B_n, for $n \geq 1$, satisfy the following recurrence relation:

$$\begin{aligned} B_1 &= 2, \\ B_2 &= 3, \\ B_n &= B_{n-1} + B_{n-2}, \text{ if } n \geq 3. \end{aligned}$$

This recurrence relation is the same as the one for the Fibonacci numbers, except that the two base cases are different. The sequence B_n, $n \geq 1$, consists of the integers

$$2, 3, 5, 8, 13, 21, 34, 55, 89, 144, \ldots$$

We obtain this sequence by removing the first three elements (i.e., f_0, f_1, and f_2) from the Fibonacci sequence. We leave it to the reader to verify (using induction) that for all $n \geq 1$,

$$B_n = f_{n+2}.$$

4.3 A Recursively Defined Set

Consider the set S that is defined by the following two rules:

- 5 is an element of the set S.
- If x and y are elements of the set S, then $x - y$ is also an element of the set S.

Thus, if we already know that x and y belong to the set S, then the second rule gives us a new element, i.e., $x - y$, that also belongs to S.

Can we give a simple description of the set S? We are going to use the rules to obtain some elements of S. From these examples, we then hope to see a pattern from which we guess the simple description of S. The final step consists of proving that our guess is correct.

- We are given that 5 is an element of S.
- Applying the rule with $x = 5$ and $y = 5$ implies that $x - y = 0$ is also an element of S.
- Applying the rule with $x = 0$ and $y = 5$ implies that $x - y = -5$ is also an element of S.
- Applying the rule with $x = 5$ and $y = -5$ implies that $x - y = 10$ is also an element of S.
- Applying the rule with $x = 0$ and $y = 10$ implies that $x - y = -10$ is also an element of S.
- Applying the rule with $x = 5$ and $y = -10$ implies that $x - y = 15$ is also an element of S.
- Applying the rule with $x = 0$ and $y = 15$ implies that $x - y = -15$ is also an element of S.

Thus, we have obtained the following elements of S:

$$-15, -10, -5, 0, 5, 10, 15$$

Since there is clearly a pattern, it is natural to guess that

$$S = \{5n : n \in \mathbb{Z}\}, \tag{4.2}$$

where $\mathbb{Z}$ is the set of all (positive and negative) integers, including 0. To prove that this is correct, we will first prove that the set on the left-hand side is a subset of the set on the right-hand side. Then we prove that the set on the right-hand side is a subset of the set on the left-hand side.

We start by proving that

$$S \subseteq \{5n : n \in \mathbb{Z}\},$$

which is equivalent to proving that

$$\text{every element of } S \text{ is a multiple of } 5. \tag{4.3}$$

How do we prove this? The set S is defined using a base case and a recursive rule. The only way to obtain an element of S is by starting with the base case and then applying the recursive rule a finite number of times. Therefore, the following will prove that (4.3) holds:

- The element in the base case, i.e., 5, is a multiple of 5.
- Let x and y be two elements of S and assume that they are both multiples of 5. Then $x - y$ (which is the "next" element of S) is also a multiple of 5.

Next we prove that

$$\{5n : n \in \mathbb{Z}\} \subseteq S.$$

We will do this by proving that for all $n \geq 0$,

$$5n \in S \text{ and } -5n \in S. \tag{4.4}$$

The proof is by induction on n. For the base case, i.e., when $n = 0$, we observe that, from the definition of S, $x = 5$ and $y = 5$ are in S and, therefore, $x - y = 0$ is also in S. Therefore, (4.4) is true for $n = 0$.

Let $n \geq 0$ and assume that (4.4) is true for n, i.e., assume that

$$5n \in S \text{ and } -5n \in S.$$

We have to show that (4.4) is also true for $n + 1$, i.e.,

$$5(n+1) \in S \text{ and } -5(n+1) \in S.$$

- It follows from the definition of S and our assumption that both $x = 5$ and $y = -5n$ are in S. Therefore, $x - y = 5(n+1)$ is also in S.
- It follows from the definition of S and our assumption that both $x = -5n$ and $y = 5$ are in S. Therefore, $x - y = -5(n+1)$ is also in S.

Thus, we have shown by induction that (4.4) holds for all $n \geq 0$.

Since we have shown that both (4.3) and (4.4) hold, we conclude that (4.2) holds as well. In other words, we have indeed obtained a simple description of the set S: It is the set of all multiples of 5.

4.4 A Gossip Problem

Let $n \geq 4$ be an integer and consider a group $P_1, P_2, \ldots, P_n$ of n people. Assume that each person P_i knows some scandal S_i that nobody else knows. For any i and j, if person P_i makes a phone call with person P_j, they exchange the scandals they know at that moment, i.e., P_i tells all scandals she knows to P_j, and P_j tells all scandals he knows to P_i. How many phone calls are needed until each of the n people knows all n scandals?

An obvious solution is that each pair of people in the group makes one phone call. At the end, each person knows all scandals. The number of phone calls is

$$\binom{n}{2} = \frac{n(n-1)}{2},$$

which is quadratic in the number n of people. We will see below that only a linear number of phone calls are needed.

Let us first consider the case when $n = 4$. At the start, each person P_i only knows the scandal S_i, which we visualize in the following table:

P_1	P_2	P_3	P_4
S_1	S_2	S_3	S_4

Consider the following sequence of phone calls:

1. P_1 calls P_2. After this phone call, the table looks as follows:

P_1	P_2	P_3	P_4
S_1S_2	S_1S_2	S_3	S_4

2. P_3 calls P_4. After this phone call, the table looks as follows:

P_1	P_2	P_3	P_4
S_1S_2	S_1S_2	S_3S_4	S_3S_4

3. P_1 calls P_3. After this phone call, the table looks as follows:

P_1	P_2	P_3	P_4
$S_1S_2S_3S_4$	S_1S_2	$S_1S_2S_3S_4$	S_3S_4

4. P_2 calls P_4. After this phone call, the table looks as follows:

P_1	P_2	P_3	P_4
$S_1S_2S_3S_4$	$S_1S_2S_3S_4$	$S_1S_2S_3S_4$	$S_1S_2S_3S_4$

We see that after four phone calls, each person knows all four scandals. Observe that the number of phone calls is $\binom{4}{2} = 6$ if we would have used the obvious solution mentioned above.

We now have an algorithm that schedules the phone calls for groups of four people. Below, we will extend this "base case" to a recursive algorithm that schedules the phone calls for any group of $n \geq 4$ people. The approach is as follows:

- We assume that we know how to schedule the phone calls for groups of $n-1$ people.
- We use this assumption to schedule the phone calls for groups of n people.

Let us see how this is done.

- At the start, P_1 knows S_1, P_2 knows S_2, ..., P_n knows S_n.
- P_{n-1} calls P_n. After this phone call, P_1 knows S_1, P_2 knows S_2, ..., P_{n-2} knows S_{n-2}, and both P_{n-1} and P_n know S_{n-1} and S_n.
- Consider S_{n-1} and S_n to be one scandal S'_{n-1}.
- Schedule the phone calls for the group $P_1, P_2, \ldots, P_{n-1}$ of $n-1$ people, using the scandals $S_1, S_2, \ldots, S_{n-2}, S'_{n-1}$. (We have assumed that we know how to do this!) At the end, each of $P_1, P_2, \ldots, P_{n-1}$ knows all scandals $S_1, S_2, \ldots, S_n$.
- At this moment, P_n only knows S_{n-1} and S_n. Therefore, P_{n-1} again calls P_n and tells her all scandals $S_1, S_2, \ldots, S_n$; the first $n-2$ of these are new to P_n.

Below, you see this recursive algorithm in pseudocode.

Algorithm GOSSIP(n)**:**

```
// n ≥ 4, this algorithm schedules phone calls for P_1, P_2, ..., P_n
if n = 4
then P_1 calls P_2;
     P_3 calls P_4;
     P_1 calls P_3;
     P_2 calls P_4
else P_{n-1} calls P_n;
     GOSSIP(n − 1);
     P_{n-1} calls P_n
endif
```

We are now going to determine the number of phone calls made when running algorithm GOSSIP(n). Since we do not know the answer yet, we introduce a variable $C(n)$ to denote this number. It follows from the pseudocode that

$$C(4) = 4.$$

Let $n \geq 5$. Algorithm GOSSIP(n) starts and ends with the same phone call: P_{n-1} calls P_n. In between, it runs algorithm GOSSIP($n-1$), during which, by definition, $C(n-1)$ phone calls are made. It follows that

$$C(n) = 2 + C(n-1) \text{ for } n \geq 5.$$

Thus, we have obtained a recurrence relation for the numbers $C(n)$. The first few numbers in the sequence are

$$\begin{array}{lclclcl} C(4) & = & 4, & & & & \\ C(5) & = & 2 + C(4) & = & 2+4 & = & 6, \\ C(6) & = & 2 + C(5) & = & 2+6 & = & 8, \\ C(7) & = & 2 + C(6) & = & 2+8 & = & 10. \end{array}$$

From this, we guess that

$$C(n) = 2n - 4 \text{ for } n \geq 4.$$

We can easily prove by induction that our guess is correct. Indeed, since both $C(4)$ and $2 \cdot 4 - 4$ are equal to 4, the claim is true for $n = 4$. If $n \geq 5$ and $C(n-1) = 2(n-1) - 4$, then

$$C(n) = 2 + C(n-1) = 2 + (2(n-1) - 4) = 2n - 4.$$

This shows that $C(n) = 2n - 4$ for all $n \geq 4$.

It can be shown that algorithm GOSSIP is optimal: Any algorithm that schedules phone calls for $n \geq 4$ people must make at least $2n - 4$ phone calls.

You may wonder why the base case for algorithm GOSSIP(n) is when $n = 4$. You will find the reason in Exercise 4.52.

4.5 Euclid's Algorithm

> We might call Euclid's method the granddaddy of all algorithms, because it is the oldest nontrivial algorithm that has survived to the present day.
>
> — Donald E. Knuth, *The Art of Computer Programming, Vol. 2*, 1997

The *greatest common divisor* of two integers $a \geq 1$ and $b \geq 1$ is the largest integer that divides both a and b. We denote this largest integer by $gcd(a, b)$. For example, the common divisors of 75 and 45 are 1, 3, 5, and 15. Since 15 is the largest among them, $gcd(75, 45) = 15$. Observe that for any integer $a \geq 1$, $gcd(a, a) = a$.

Assume we are given two large integers a and b, say $a = 371,435,805$ and $b = 137,916,675$. How can we compute their greatest common divisor? One approach is to determine the prime factorizations of a and b:

$$a = 371,435,805 = 3^2 \cdot 5 \cdot 13^4 \cdot 17^2$$

and

$$b = 137,916,675 = 3^4 \cdot 5^2 \cdot 13^3 \cdot 31.$$

From this, we see that

$$gcd(a, b) = 3^2 \cdot 5 \cdot 13^3 = 98,865.$$

Unfortunately, it is not known how to obtain, by an efficient algorithm, the prime factorization of a very large integer. As a result, this approach to compute the greatest common divisor of two large integers is not good.

Around 300 BC, Euclid published an algorithm that is both very simple and efficient. This algorithm is based on the *modulo operation*, which we introduce first.

4.5.1 The Modulo Operation

Let $a \geq 1$ and $b \geq 1$ be integers. If we divide a by b, then we obtain a *quotient* q and a *remainder* r, which are the unique integers that satisfy

$$a = qb + r, q \geq 0, \text{ and } 0 \leq r \leq b - 1.$$

The modulo operation, denoted by $a \bmod b$, is the function that maps the pair (a, b) to the remainder r. Thus, we will write

$$a \bmod b = r.$$

For example,

- $17 \bmod 5 = 2$, because $17 = 3 \cdot 5 + 2$,
- $17 \bmod 17 = 0$, because $17 = 1 \cdot 17 + 0$,
- $17 \bmod 1 = 0$, because $17 = 17 \cdot 1 + 0$,
- $17 \bmod 19 = 17$, because $17 = 0 \cdot 19 + 17$.

4.5.2 The Algorithm

Euclid's algorithm takes as input two positive integers a and b, where $a \geq b$, and returns $gcd(a, b)$.

The algorithm starts by computing $a \bmod b$ and stores the result in a variable r. If $r = 0$, then the algorithm returns the value b. Otherwise, we have $r \geq 1$, in which case the algorithm recursively computes the greatest common divisor of b and r. The algorithm is presented in pseudocode below.

```
Algorithm EUCLID(a, b):

    // a and b are integers with a ≥ b ≥ 1
    r = a mod b;
    if r = 0
    then return b
    else EUCLID(b, r)
        // observe that b > r ≥ 1
    endif
```

Let us look at an example. If we run EUCLID$(75, 45)$, then the algorithm computes 75 mod 45, which is 30. Then, it runs EUCLID$(45, 30)$, during which the algorithm computes 45 mod 30, which is 15. Next, it runs EUCLID$(30, 15)$, during which the algorithm computes 30 mod 15, which is 0. At this moment, the algorithm returns 15, which is indeed the greatest common divisor of the input values 75 and 45.

The following lemma is the basis for a proof that algorithm EUCLID(a, b) correctly returns $gcd(a, b)$ for any input values $a \geq b \geq 1$.

Lemma 4.5.1 *Let a and b be integers with $a \geq b \geq 1$, and let $r = a \bmod b$.*

1. *If $r = 0$, then $gcd(a, b) = b$.*
2. *If $r \geq 1$, then $gcd(a, b) = gcd(b, r)$.*

Proof. Let q and r be the integers that satisfy $a = qb + r$, $q \geq 1$, and $0 \leq r \leq b - 1$. (Observe that q cannot be equal to 0, because $a \geq b$.)

If $r = 0$, then $a = qb$. In this case, it is clear that $gcd(a, b) = b$. Assume that $r \geq 1$. We claim that the common divisors of a and b are the same as the common divisors of b and r:

- Let $d \geq 1$ be an integer that divides both a and b. Since $r = a - qb$, it follows that d divides r. Thus, d divides both b and r.
- Let $d \geq 1$ be an integer that divides both b and r. Since $a = qb + r$, it follows that d divides a. Thus, d divides both a and b.

Since the two pairs a, b and b, r have the same common divisors, their greatest common divisors are equal as well. ∎

Theorem 4.5.2 *For any two integers a and b with $a \geq b \geq 1$, algorithm* EUCLID(a, b) *returns $gcd(a, b)$.*

Proof. If algorithm EUCLID(a, b) generates the recursive call EUCLID(b, r), then $r < b$. Thus, in each recursive call to EUCLID, the second argument decreases. Since this second argument is a positive integer, the algorithm terminates.

We leave it to the reader to use Lemma 4.5.1 to prove that the output of algorithm EUCLID(a, b) is $gcd(a, b)$. ∎

4.5.3 The Running Time

In the beginning of Section 4.5, we mentioned that Euclid's algorithm is efficient. In this section, we will formalize this.

We are going to bound the total number of modulo operations that are performed when running algorithm EUCLID(a, b). This number will be denoted by $M(a, b)$.

For example, when running EUCLID$(75, 45)$, the modulo operation is performed three times: The algorithm computes $75 \bmod 45$, $45 \bmod 30$, and $30 \bmod 15$. Therefore, $M(75, 45) = 3$.

Our goal is to prove an upper bound on $M(a, b)$ in terms of a and b. In fact, as we will see, we will obtain an upper bound in terms of b only, i.e., the upper bound only depends on the *smaller* of the two input values a and b.

As a first upper bound, we have seen in the proof of Theorem 4.5.2 that in each recursive call to algorithm EUCLID, the second argument decreases. Since in the initial call EUCLID(a, b), this second argument is equal to b, the number of modulo operations cannot be larger than b. It follows that, for all integers a and b with $a \geq b \geq 1$,

$$M(a, b) \leq b.$$

This gives an upper bound that is *linear* in b. Below, we will prove a much better upper bound: The value of $M(a, b)$ is at most *logarithmic* in b. We will use the Fibonacci numbers of Section 4.2 to obtain this result. Recall that these numbers are defined by

$$\begin{aligned} f_0 &= 0, \\ f_1 &= 1, \\ f_n &= f_{n-1} + f_{n-2}, \text{ if } n \geq 2. \end{aligned}$$

As mentioned above, we are going to prove an upper bound on $M(a, b)$ in terms of the logarithm of b. Usually, when analyzing the running time of an algorithm, we consider a given input and derive an *upper bound* on the running time in terms of the input. For algorithm EUCLID(a, b), we use the opposite approach: We fix a value m for the running time $M(a, b)$, and then prove a *lower bound* on both a and b in terms of m. The following lemma makes this precise.

Lemma 4.5.3 *Let a and b be integers with $a > b \geq 1$, and let $m = M(a, b)$. Then $a \geq f_{m+2}$ and $b \geq f_{m+1}$.*

Proof. The proof is by induction on m. The base case is when $m = 1$. Since $a \geq b + 1 \geq 2 = f_3$ and $b \geq 1 = f_2$, the claim in the lemma holds.

For the induction step, assume that $m \geq 2$. Consider the integers q and r that satisfy $a = qb + r$, $q \geq 1$, and $0 \leq r \leq b - 1$. Observe that algorithm EUCLID(a, b) computes the value $a \bmod b$, which is equal to r. Since $m \geq 2$, we have $r \geq 1$ and the total number of modulo operations performed during the recursive call EUCLID(b, r) is equal to $m - 1$. In other words, $M(b, r) = m - 1$. Thus, by induction, we have $b \geq f_{m+1}$ and $r \geq f_m$. We observe that

$$a = qb + r \geq b + r \geq f_{m+1} + f_m = f_{m+2}.$$

This completes the induction step. ∎

In Theorem 4.2.1, we have seen that the Fibonacci numbers can be expressed in terms of the numbers $\varphi = \frac{1+\sqrt{5}}{2}$ and $\psi = \frac{1-\sqrt{5}}{2}$. You are encouraged to prove, by induction and using the fact that $\varphi^2 = \varphi + 1$, that for any integer $n \geq 2$,

$$f_n \geq \varphi^{n-2}. \tag{4.5}$$

Theorem 4.5.4 *Let a and b be integers with $a \geq b \geq 1$. Then*

$$M(a, b) \leq 1 + \log_\varphi b,$$

i.e., the total number of modulo operations performed by algorithm EUCLID(a, b) *is $O(\log b)$.*

Proof. If $a = b$, then $M(a, b) = 1$ and the claim obviously holds. Assume that $a > b$. Let $m = M(a, b)$. By Lemma 4.5.3 and (4.5), we have

$$b \geq f_{m+1} \geq \varphi^{m-1}.$$

By taking logarithms with base φ, we conclude that

$$m - 1 \leq \log_\varphi b,$$

i.e.,

$$M(a, b) = m \leq 1 + \log_\varphi b = O(\log b).$$

∎

4.6 The Merge-Sort Algorithm

MergeSort is a recursive sorting algorithm that works as follows. To sort the sequence $a_1, a_2, \ldots, a_n$ of numbers,

- it recursively sorts the sequence $a_1, a_2, \ldots, a_m$, where $m = \lfloor n/2 \rfloor$, and stores the sorted sequence in a list L_1,
- it recursively sorts the sequence $a_{m+1}, a_{m+2}, \ldots, a_n$ and stores the sorted sequence in a list L_2,
- it merges the two sorted lists L_1 and L_2 into one sorted list.

Below, you see this recursive algorithm in pseudocode.

Algorithm MergeSort(L, n)**:**

```
// L is a list of n ≥ 0 numbers
if n ≥ 2
then m = ⌊n/2⌋;
      L1 = list consisting of the first m elements of L;
      L2 = list consisting of the last n − m elements of L;
      L1 = MergeSort(L1, m);
      L2 = MergeSort(L2, n − m);
      L = Merge(L1, L2)
endif;
return L
```

We still have to specify algorithm Merge(L_1, L_2). Of course, this algorithm uses the fact that both L_1 and L_2 are sorted lists. The task is to merge them into one sorted list. This is done in the following way. Initialize an empty list L. (At the end, this list will contain the final sorted sequence.)

- Let x be the first element of L_1 and let y be the first element of L_2.
- If $x \leq y$, then remove x from L_1 and append it to L (i.e., add x at the end of L).
- Otherwise (i.e., if $x > y$), remove y from L_2 and append it to L.

Repeat these steps until one of L_1 and L_2 is empty. If L_1 is empty, then append L_2 to L. Otherwise, append L_1 to L. Here is the algorithm in pseudocode:

```
Algorithm MERGE(L1, L2):

    // L1 and L2 are sorted lists
    L = empty list;
    while L1 is not empty and L2 is not empty
    do x = first element of L1;
        y = first element of L2;
        if x ≤ y
        then remove x from L1;
              append x to L
        else remove y from L2;
             append y to L
        endif
    endwhile;
    if L1 is empty
    then append L2 to L
    else append L1 to L
    endif;
    return L
```

4.6.1 Correctness of Algorithm MergeSort

I hope you are convinced that the output L of algorithm MERGE(L_1, L_2) is a sorted list that contains all elements of L_1 and L_2 (and no other elements). How do we prove that algorithm MERGESORT(L, n) is correct, i.e., correctly sorts the elements in any list L of n numbers? Since the algorithm is recursive, we prove this by induction.

The two base cases are when $n = 0$ or $n = 1$. It follows from the pseudocode for MERGESORT(L, n) that it simply returns the input list L, which is obviously sorted.

Let $n \geq 2$ and assume that for any integer k with $0 \leq k < n$ and for any list L' of k numbers, algorithm MERGESORT(L', k) returns a list containing the elements of L' in sorted order. Let L be a list of n numbers. By going

through the pseudocode for MergeSort(L, n), we observe the following:

- The recursive call MergeSort(L_1, m) is on a list with less than n numbers. Therefore, by the induction hypothesis, its output, which is the list L_1, is sorted.

- The recursive call MergeSort$(L_2, n-m)$ is on a list with less than n numbers. Again by the induction hypothesis, its output, which is the list L_2, is sorted.

- Algorithm Merge$(L_1, L_2,)$ gets as input the two sorted lists L_1 and L_2, and returns a list L. Since algorithm Merge is correct, it then follows that L is a sorted list.

It follows that the final list L, which is returned by algorithm MergeSort, is sorted.

This proves the correctness of algorithm MergeSort(L, n) for any integer $n \geq 0$ and any list L of n numbers.

4.6.2 Running Time of Algorithm MergeSort

We now analyze the running time of algorithm MergeSort. It follows from the pseudocode that, when running this algorithm together with its recursive calls, several calls are made to algorithm Merge. We are going to count the total number of *comparisons* that are made. That is, we will determine the total number of times that the line "**if** $x \leq y$" in algorithm Merge is executed when running algorithm MergeSort(L, n).

We first observe that the number of comparisons made by algorithm Merge(L_1, L_2) is at most $|L_1| + |L_2|$.

Let n be an integer and assume for simplicity that n is a power of two, i.e., $n = 2^k$ for some integer $k \geq 0$. We define $T(n)$ to be the maximum number of comparisons made when running algorithm MergeSort(L, n) on any input list L of n numbers. Note that we include in $T(n)$ all comparisons that are made during all calls to Merge that are part of all recursive calls that are generated when running MergeSort(L, n).

Consider a list L of n numbers, where n is a power of two. For $n = 1$, it follows from the pseudocode for MergeSort(L, n) that

$$T(1) = 0.$$

Assume that $n \geq 2$ and consider again the pseudocode for $\textsc{MergeSort}(L, n)$. Which parts of the algorithm make comparisons between input elements?

- The call $\textsc{MergeSort}(L_1, m)$ is a recursive call on a list of $m = n/2$ numbers. By definition, the total number of comparisons made in this call (together with all its recursive subcalls) is at most $T(n/2)$.
- The call $\textsc{MergeSort}(L_2, n-m)$ is a recursive call on a list of $n-m = n/2$ numbers. By definition, the total number of comparisons made in this call (together with all its recursive subcalls) is at most $T(n/2)$.
- Finally, algorithm $\textsc{MergeSort}(L, n)$ calls the non-recursive algorithm $\textsc{Merge}(L_1, L_2)$. We have seen above that the number of comparisons made in this call is at most $|L_1| + |L_2| = n$.

By adding the number of comparisons, we get

$$T(n) \leq T(n/2) + T(n/2) + n = 2 \cdot T(n/2) + n.$$

Thus, we obtain the following recurrence relation:

$$\begin{aligned} T(1) &= 0, \\ T(n) &\leq 2 \cdot T(n/2) + n, \text{ if } n \geq 2 \text{ and } n \text{ is a power of 2.} \end{aligned} \tag{4.6}$$

Our goal was to determine $T(n)$, but at this moment, we only have a recurrence relation for this function. We will solve this recurrence relation using a technique called *unfolding*:

Recall that we assume that $n = 2^k$ for some integer $k \geq 0$. We furthermore assume that n is a large integer. We know from (4.6) that

$$T(n) \leq 2 \cdot T(n/2) + n.$$

If we replace n by $n/2$ in (4.6), which is a valid thing to do, we get

$$T(n/2) \leq 2 \cdot T(n/2^2) + n/2.$$

By combining these two inequalities, we get

$$\begin{aligned} T(n) &\leq 2 \cdot T(n/2) + n \\ &\leq 2\left(2 \cdot T(n/2^2) + n/2\right) + n \\ &= 2^2 \cdot T(n/2^2) + 2n. \end{aligned}$$

Let us repeat this: Replacing n by $n/2^2$ in (4.6) gives

$$T(n/2^2) \leq 2 \cdot T(n/2^3) + n/2^2.$$

By substituting this into the inequality for $T(n)$, we get

$$\begin{aligned} T(n) &\leq 2^2 \cdot T(n/2^2) + 2n \\ &\leq 2^2 \left(2 \cdot T(n/2^3) + n/2^2\right) + 2n \\ &= 2^3 \cdot T(n/2^3) + 3n. \end{aligned}$$

In the next step, we replace n by $n/2^3$ in (4.6), which gives

$$T(n/2^3) \leq 2 \cdot T(n/2^4) + n/2^3.$$

By substituting this into the inequality for $T(n)$, we get

$$\begin{aligned} T(n) &\leq 2^3 \cdot T(n/2^3) + 3n \\ &\leq 2^3 \left(2 \cdot T(n/2^4) + n/2^3\right) + 3n \\ &= 2^4 \cdot T(n/2^4) + 4n. \end{aligned}$$

At this moment, you will see the pattern and, at the end, we get the inequality

$$T(n) \leq 2^k \cdot T(n/2^k) + kn.$$

Since $n = 2^k$, we have $T(n/2^k) = T(1)$, which is 0 from the base case of the recurrence relation. Also, $n = 2^k$ implies that $k = \log n$. We conclude that

$$T(n) \leq n \cdot T(1) + n \log n = n \log n.$$

We thus have solved the recurrence relation. In case you have doubts about the validity of the unfolding method, we verify by induction that indeed

$$T(n) \leq n \log n, \text{ for any integer } n \text{ that is a power of 2.}$$

The base case is when $n = 1$. In this case, we have $T(1) = 0$ and $1 \log 1 = 1 \cdot 0 = 0$. Let $n \geq 2$ be a power of 2 and assume that

$$T(n/2) \leq (n/2) \log(n/2).$$

From the recurrence relation, we get

$$T(n) \leq 2 \cdot T(n/2) + n.$$

By substituting the induction hypothesis into this inequality, we get

$$\begin{aligned} T(n) &\leq 2 \cdot (n/2)\log(n/2) + n \\ &= n\log(n/2) + n \\ &= n\,(\log n - \log 2) + n \\ &= n\,(\log n - 1) + n \\ &= n \log n. \end{aligned}$$

Thus, by induction, $T(n) \leq n \log n$ for any integer n that is a power of 2.

Until now, we have only counted the number of comparisons made by algorithm MergeSort. It follows from the pseudocode that the total running time, i.e., the total number of "elementary" steps, is within a constant factor of the total number of comparisons. Therefore, if n is a power of 2, the running time of algorithm MergeSort(L, n) is $O(n \log n)$.

For general values of n, the recurrence relation for the number of comparisons becomes the following:

$$\begin{aligned} T(n) &= 0, \text{ if } n = 0 \text{ or } n = 1, \\ T(n) &\leq T(\lfloor n/2 \rfloor) + T(\lceil n/2 \rceil) + n, \text{ if } n \geq 2. \end{aligned}$$

It can be shown by induction that this recurrence relation solves to $T(n) = O(n \log n)$. We have proved the following result:

Theorem 4.6.1 *For any list L of n numbers, the running time of algorithm* MergeSort(L, n) *is $O(n \log n)$.*

4.7 Computing the Closest Pair

> For a long time researchers felt that there might be a quadratic lower bound on the complexity of the closest-pair problem.
>
> — Jon Louis Bentley,
> — *Communications of the ACM*, volume 23, page 226, 1980

If $p = (p_1, p_2)$ and $q = (q_1, q_2)$ are two points in $\mathbb{R}^2$, then their *distance* $d(p, q)$ is given by

$$d(p, q) = \sqrt{(p_1 - q_1)^2 + (p_2 - q_2)^2}.$$

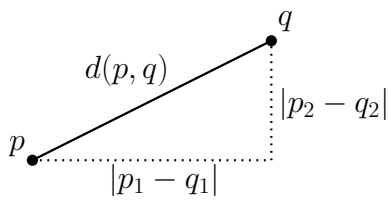

This follows by applying Pythagoras' Theorem to the right triangle in the following figure.

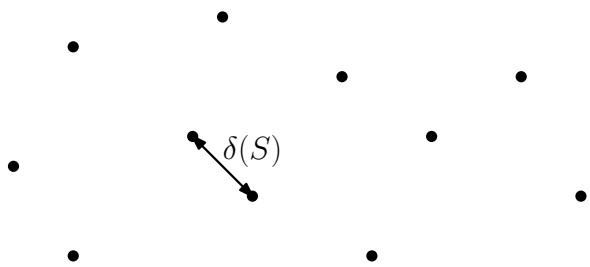

Let S be a set of n points in $\mathbb{R}^2$, where $n \geq 2$ is an integer. The *closest-pair distance* in S, denoted by $\delta(S)$, is the minimum distance between any two distinct points of S, i.e.,

$$\delta(S) = \min\{d(p,q) : p \in S, q \in S, p \neq q\}.$$

In this section, we consider the problem of designing an efficient algorithm that, when given an arbitrary set S of n points in $\mathbb{R}^2$, with $n \geq 2$, returns the closest-pair distance $\delta(S)$.

A trivial algorithm considers all 2-element subsets of S. For each such subset $\{p, q\}$, the algorithm computes the distance $d(p, q)$. After all these subsets have been considered, the algorithm returns the smallest distance found. Obviously, the running time of this algorithm is proportional to the number of 2-element subsets of S, which is

$$\binom{n}{2} = \frac{n(n-1)}{2} = \Theta\left(n^2\right).$$

In this section, we will show that the closest pair problem can be solved, by a recursive algorithm, in $O(n \log n)$ time. In Section 4.7.1, we start by presenting a high-level overview of the basic approach. Then, in Section 4.7.2, we present the details of the recursive algorithm.

4.7.1 The Basic Approach

We are given a set S of n points in $\mathbb{R}^2$, where $n \geq 2$. We assume that

- n is a power of two,
- no two points of S have the same x-coordinate,
- no two points of S have the same y-coordinate.

We remark that neither of these assumptions is necessary. We only make them to simplify the presentation.

As mentioned above, our algorithm will be recursive. The base case is when $n = 2$, i.e., the set S consists of exactly two points, say p and q. In this case, the algorithm simply returns the distance $d(p, q)$.

From now on, we assume that $n \geq 4$. The algorithm performs the following four steps:

Step 1: Let ℓ be a vertical line that splits the set S into two subsets of equal size. The algorithm computes the set S_1 consisting of all points of S that are to the left of ℓ, and the set S_2 consisting of all points of S that are to the right of ℓ. Observe that $|S_1| = |S_2| = n/2$.

Step 2: The algorithm recursively computes the closest-pair distance δ_1 in the set S_1.

Step 3: The algorithm recursively computes the closest-pair distance δ_2 in the set S_2.

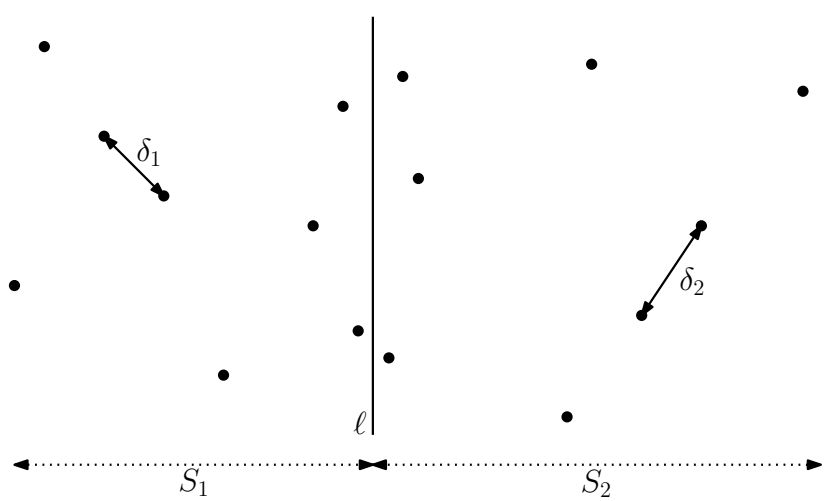

Step 4: Let $\delta = \min(\delta_1, \delta_2)$. Consider the set

$$A = \{\{p, q\} : p \in S_1, q \in S_2, d(p, q) < \delta\}.$$

- If $A = \emptyset$, then the algorithm returns the value of δ.
- Assume that $A \neq \emptyset$. The algorithm considers all pairs $\{p, q\} \in A$ and computes the distances $d(p, q)$. Let $\delta_{1,2}$ be the smallest distance found after all these pairs have been considered. Then, the algorithm returns the value of $\delta_{1,2}$.

It should be clear that this algorithm correctly returns the closest-pair distance $\delta(S)$ in the point set S. What is not clear, however, is how to efficiently perform the last step that involves the set A. For this, we have to answer two questions: First, how do we efficiently obtain all pairs $\{p, q\}$ that belong to the set A? Second, is there a "small" upper bound on the size of this set A?

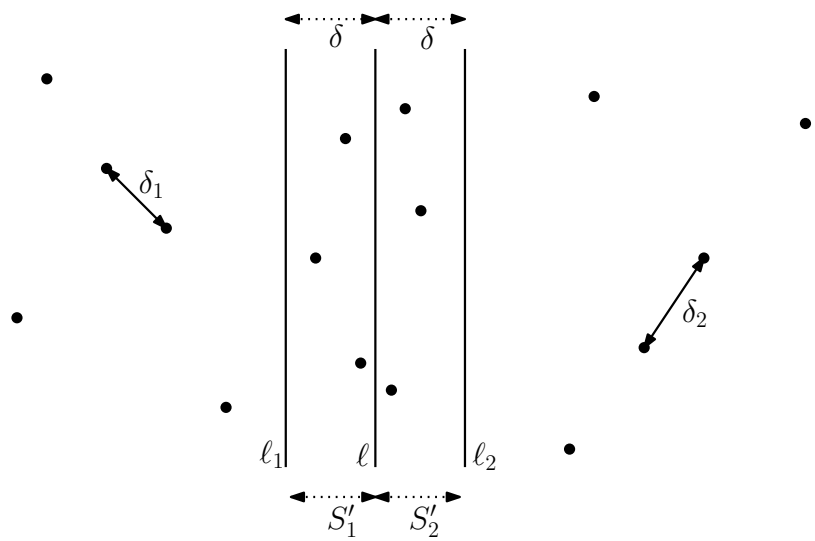

Let ℓ_1 be the vertical line that is at distance δ to the left of ℓ, and let S'_1 be the set of all points in S_1 that are between ℓ_1 and ℓ. Similarly, let ℓ_2 be the vertical line that is at distance δ to the right of ℓ, and let S'_2 be the set of all points in S_2 that are between ℓ and ℓ_2. Refer to the figure below for an illustration.

Any point that is on or to the left of ℓ_1 has distance at least δ to any point that is on or to the right of ℓ. Similarly, any point that is on or to the left of ℓ has distance at least δ to any point that is on or to the right of ℓ_2. This implies that the set A in Step 4 of the algorithm satisfies

$$A = \{\{p, q\} : p \in S'_1, q \in S'_2, d(p, q) < \delta\}. \tag{4.7}$$

Unfortunately, even using this alternative characterization of the set A, it is not clear how to obtain all elements of this set in an efficient way. Below, we will define a superset of A, i.e., a set C of ordered pairs (r, s), with $r \in S'_1 \cup S'_2$ and $s \in S'_1 \cup S'_2$, that contains[2] all elements of A. As we will see, the size of this new set C is $O(n)$ and its elements can be obtained in an efficient way. As a result, the algorithm will use this new set C in Step 4, instead of A. If $C \neq \emptyset$, let $\delta'_{1,2}$ be the smallest distance of any pair (r, s) in C. The algorithm will return the value

$$\min\left(\delta, \delta'_{1,2}\right).$$

Note that, since $A \subseteq C$, the algorithm, with the revised Step 4, still correctly returns the closest-pair distance in the set S.

Before we define the new set C, we introduce a preliminary set B that is a superset of A, i.e., $A \subseteq B$. We will use this set B to define the set C that we are looking for. This set C will satisfy $B \subseteq C$ and, thus, $A \subseteq C$.

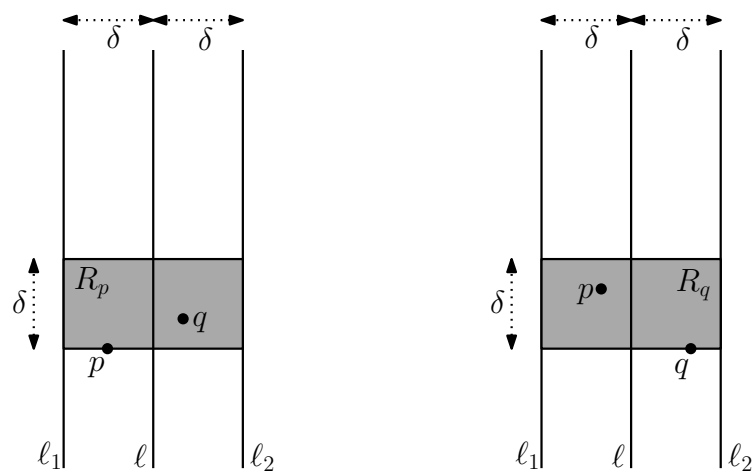

We introduce the following notation, which is illustrated in the figure below. Let r be any point that is between the two lines ℓ_1 and ℓ_2. We denote by R_r the rectangle that has r on its bottom side, whose left side is on ℓ_1, whose right side is on ℓ_2, and whose height is equal to δ. Observe that the width of R_r is equal to 2δ.

Consider the set

$$B = B_1 \cup B_2,$$

[2]Even though A consists of unordered pairs and C consists of ordered pairs, we will cheat a bit and say that C contains A.

where

$$B_1 = \{(p, q) : p \in S'_1, q \in S'_2, q \in R_p\}$$

and

$$B_2 = \{(q, p) : p \in S'_1, q \in S'_2, p \in R_q\}.$$

Lemma 4.7.1 *The set B is a superset of the set A, i.e., $A \subseteq B$.*

Proof. We have to show that every element of the set A belongs (as an ordered pair) to the set B. To prove this, consider an arbitrary element $\{p, q\}$ of A. We will show that one of the ordered pairs (p, q) and (q, p) is an element of the set B.

It follows from (4.7) that $p \in S'_1$ and $q \in S'_2$. Thus, to prove that one of (p, q) and (q, p) is an element of B, it remains to be shown that

$$q \in R_p \text{ or } p \in R_q. \tag{4.8}$$

Since $\{p, q\} \in A$, we have $d(p, q) < \delta$. This implies that the vertical distance between p and q is less than δ. That is, if $p = (p_1, p_2)$ and $q = (q_1, q_2)$, then $|p_2 - q_2| < \delta$.

If $p_2 < q_2$, then the point q is contained in the rectangle R_p and, therefore, (4.8) holds. Otherwise, $p_2 > q_2$, in which case the point p is contained in the rectangle R_q and, thus, (4.8) also holds. ∎

Is there a non-trivial upper bound on the size of the set B? Since each of the two sets S'_1 and S'_2 can have $n/2$ elements, it is clear that $|B| \leq n/2 \cdot n/2 = n^2/4$. In words, the size of B is *at most* quadratic in n. The following lemma states that the size of B is, in fact, at most linear in n:

Lemma 4.7.2 *The size of the set B is at most $4n$.*

Proof. Let p be an arbitrary point in S'_1. We claim that there are at most four points q such that $(p, q) \in B_1$. We will prove this claim by contradiction. Thus, assume that there are at least five such points q. Observe that for any such point q, we have $q \in S'_2$ and $q \in R_p$. Therefore, all these points q are contained in the part of R_p that is to the right of the line ℓ. This part is a square with sides of length δ. By Exercise 3.87, there are two of these points that have distance at most

$$\delta/\sqrt{2} < \delta.$$

Thus, the set S_2' contains two points having distance less than δ. That is, the closest-pair distance in the set S_2 is less than δ.

On the other hand, recall that $\delta = \min(\delta_1, \delta_2)$ and δ_2 is the closest-pair distance of the set S_2. It follows that all distances in the set S_2 are at least equal to δ. This is a contradiction.

Thus, we have shown that, for this fixed point p in S_1', there are at most four points q such that $(p, q) \in B_1$. Therefore,

$$|B_1| \leq 4|S_1'| \leq 4|S_1| = 4 \cdot n/2 = 2n.$$

By a symmetric argument, for any fixed point q in S_2', there are at most four points p such that $(q, p) \in B_2$. This implies that the set B_2 contains at most $2n$ elements. We conclude that

$$|B| = |B_1| + |B_2| \leq 2n + 2n = 4n.$$

∎

We are now ready to define the set C that we are looking for. Let

$$S_{1,2}' = S_1' \cup S_2'.$$

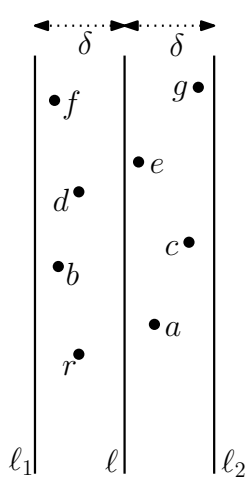

Imagine that we have the points of this set $S_{1,2}'$ in increasing order of their y-coordinates. Consider an arbitrary point r of $S_{1,2}'$. The seven *y-successors* of r are the seven points of $S_{1,2}'$ that immediately follow r in this increasing order. In the figure below, these are the points $a, b, \ldots, g$.

Observe that the number of points that follow r may be less than seven. In this case, we abuse our terminology a bit and still talk about the seven y-successors of r, even though there are fewer of them.

Our final set C is defined as follows:

$$C = \{(r, s) : r, s \in S'_1 \cup S'_2,\ s \text{ is one of the seven } y\text{-successors of } r\}. \quad (4.9)$$

Lemma 4.7.3 *The set C is a superset of the set A, i.e., $A \subseteq C$.*

Proof. We will prove that $B \subseteq C$. It will then follow from Lemma 4.7.1 that $A \subseteq C$.

Let (p, q) be an arbitrary element in the set B_1. It follows from the definition of B_1 that $p \in S'_1$, $q \in S'_2$, and $q \in R_p$. To prove that (p, q) is an element of the set C, we have to argue that q is one of the seven y-successors of p.

As in the proof of Lemma 4.7.2, (i) the part of R_p that is to the left of the line ℓ contains at most four points of S'_1 and (ii) the part of R_p that is to the right of ℓ contains at most four points of S'_2. Thus, the rectangle R_p contains at most eight points of $S'_1 \cup S'_2$. Since p is one of them and p is on the bottom side of R_p, the point q must be one of the seven y-successors of p.

Thus, we have shown that $B_1 \subseteq C$. By a symmetric argument, $B_2 \subseteq C$. ∎

Consider the elements (r, s) of the set C. There are at most n choices for the point r. For each choice of r, there are at most seven choices for the point s. This proves the following lemma:

Lemma 4.7.4 *The size of the set C is at most $7n$.*

4.7.2 The Recursive Algorithm

Consider a set of n points in $\mathbb{R}^2$. We make the same assumptions as in Section 4.7.1. Thus, $n \geq 2$, n is a power of two, no two points have the same x-coordinate, and no two points have the same y-coordinate. Our goal is to compute the closest-pair distance in this point set. The base case, i.e., when $n = 2$, is easy. Assume that $n \geq 4$. In Section 4.7.1, we have seen that the algorithm will make the following steps:

Step 1: Determine a vertical line ℓ that splits the point set into two subsets, each having size $n/2$. This step is easy to perform if we have the points in sorted order of their x-coordinates.

Steps 2 and 3: Run the algorithm recursively, once for all points to the left of ℓ, and once for all points to the right of ℓ.

Step 4: Compute and traverse the set C that is defined in (4.9). This step is easy to perform if we have the points in sorted order of their y-coordinates.

We assume that the set of input points is stored in a list L. The entire algorithm, which we denote by $\textsc{ClosestPair}(L, n)$, is given in Figure 4.1. In the pseudocode, $\textsc{Merge}(\cdot, \cdot, y)$ refers to the merge algorithm of Section 4.6 that merges two lists, based on the y-coordinates of the points.

- The input to the call $\textsc{ClosestPair}(L, n)$ is a list L that stores n points in $\mathbb{R}^2$, where $n \geq 2$ and n is a power of two. This list stores the points in increasing order of their x-coordinates.

- The call $\textsc{ClosestPair}(L, n)$ returns the closest-pair distance between any two distinct points that are stored in L.

- At termination, the list L stores the same points, but in sorted order of their y-coordinates.

The algorithm starts by checking if it is in the base case. Clearly, this base case is easy to handle. Assume that the algorithm is not in the base case, i.e., $n \geq 4$.

- Since L stores the input points in sorted order of their x-coordinates, the algorithm obtains the lists L_1 and L_2 by a simple traversal of L. Observe that, at this moment, the points in both lists L_1 and L_2 are sorted by their x-coordinates. The value z that is chosen by the algorithm is the x-coordinate of the vertical line ℓ.

- In the first recursive call $\textsc{ClosestPair}(L_1, n/2)$, the algorithm recursively computes the closest-pair distance δ_1 in L_1, whereas in the second recursive call $\textsc{ClosestPair}(L_2, n/2)$, it computes the closest-pair distance δ_2 in L_2. After these two recursive calls have terminated, the points in both lists L_1 and L_2 are sorted by their y-coordinates.

```
Algorithm ClosestPair(L, n):

    if n = 2
    then δ = the distance between the two points in L;
          sort the points in L by their y-coordinates;
          return δ
    else L_1 = list consisting of the first n/2 points in L;
         L_2 = list consisting of the last n/2 points in L;
         z = any value between the x-coordinates of the last point
              of L_1 and the first point of L_2;
         // both L_1 and L_2 are sorted by x-coordinate
         δ_1 = ClosestPair(L_1, n/2);
         δ_2 = ClosestPair(L_2, n/2);
         // both L_1 and L_2 are sorted by y-coordinate
         δ = min(δ_1, δ_2);
         L'_1 = list consisting of all points p of L_1 with p_1 > z − δ;
         L'_2 = list consisting of all points q of L_2 with q_1 < z + δ;
         // both L'_1 and L'_2 are sorted by y-coordinate
         L'_{1,2} = Merge (L'_1, L'_2, y);
         L = Merge (L_1, L_2, y);
         // both L'_{1,2} and L are sorted by y-coordinate
         if L'_{1,2} is empty
         then return δ
         else δ'_{1,2} = min{d(r, s) : r, s ∈ L'_{1,2},  s is one of the seven
                                  y-successors of r};
              return min(δ, δ'_{1,2})
         endif
    endif;
```

Figure 4.1: The recursive closest pair algorithm.

- By simple traversals of the lists L_1 and L_2, the algorithm computes the lists L'_1 and L'_2. Observe that L'_1 stores all points of L_1 that are to the right of the vertical line ℓ_1 that is at distance δ to the left of ℓ. Similarly, L'_2 stores all points of L_2 that are to the left of the vertical line ℓ_2 that is at distance δ to the right of ℓ.

  Since both lists L'_1 and L'_2 are in sorted y-order, the algorithm can use algorithm $\textsc{Merge}\,(L'_1, L'_2, y)$ to merge these two lists into one list $L'_{1,2}$ that is also in sorted y-order. Similarly, the algorithm can run $\textsc{Merge}\,(L_1, L_2, y)$ to merge the two lists L_1 and L_2 into one list L that is in sorted y-order.

  In the final step, if the list $L'_{1,2}$ is non-empty, the algorithm computes the value of $\delta'_{1,2}$ using a nested for-loop: The outer-loop iterates over all points r of $L'_{1,2}$. For each such point r, the inner-loop iterates over the seven successors of r in the list $L'_{1,2}$.

Note that the input list L must contain the points in sorted order of their x-coordinates. Therefore, before the first call to $\textsc{ClosestPair}$, we run algorithm $\textsc{MergeSort}(L, n)$ of Section 4.6 to sort the input points by their x-coordinates. By Theorem 4.6.1, this takes $O(n \log n)$ time.

We now analyze the running time of algorithm $\textsc{ClosestPair}(L, n)$. Let $T(n)$ denote the worst-case running time of this algorithm, when given as input a list of size n whose points are in sorted x-order. If $n = 2$, then the running time is bounded by some constant, say c. If $n \geq 2$, then the algorithm spends $2 \cdot T(n/2)$ time for the two recursive calls, whereas the rest of the algorithm takes at most $c'n$ time, where c' is some constant. Thus, the function $T(n)$ satisfies the following recurrence:

$$\begin{aligned} T(1) &\leq c, \\ T(n) &\leq 2 \cdot T(n/2) + c'n, \text{ if } n \geq 2 \text{ and } n \text{ is a power of 2.} \end{aligned}$$

As in Section 4.6.2, this recurrence solves to $T(n) = O(n \log n)$. Thus, we have proved the following result:

Theorem 4.7.5 *For any list L of n points in $\mathbb{R}^2$, algorithm $\textsc{ClosestPair}(L, n)$ computes their closest-pair distance in $O(n \log n)$ time.*

4.8 Counting Regions when Cutting a Circle

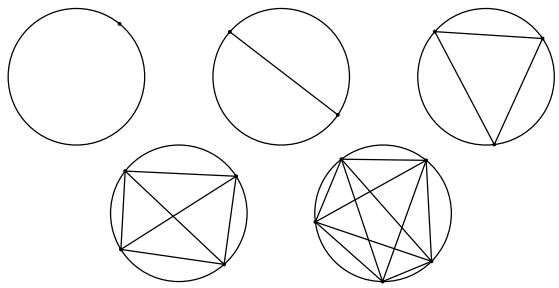

Take a circle, place n points on it, and connect each pair of points by a straight-line segment. The points must be placed in such a way that no three segments pass through one point. These segments divide the circle into regions. Define R_n to be the number of such regions. Can we determine R_n?

By looking at the figure above, we see that

$$R_1 = 1, R_2 = 2, R_3 = 4, R_4 = 8, R_5 = 16.$$

There seems to be a clear pattern and it is natural to guess that R_n is equal to 2^{n-1} for all $n \geq 1$. To prove this, we have to argue that the number of regions doubles if we increase n by 1. If you try to do this, however, then you will fail! The reason is that R_n is *not* equal to 2^{n-1} for *all* $n \geq 1$; our guess was correct only for $1 \leq n \leq 5$.

We will prove below that R_n grows only *polynomially* in n. This will imply that R_n cannot be equal to 2^{n-1} for all n, because the latter function grows *exponentially*.

4.8.1 A Polynomial Upper Bound on R_n

Let n be a (large) integer, consider a placement of n points on a circle, and connect each of the $\binom{n}{2}$ pairs of points by a straight-line segment. Recall that we assume that no three segments pass through one point. We define the following graph:

- Each of the n points on the circle is a vertex.
- Each intersection point between two segments is a vertex.

- These vertices divide the segments into subsegments and the circle into arcs in a natural way. Each such subsegment and arc is an edge of the graph.

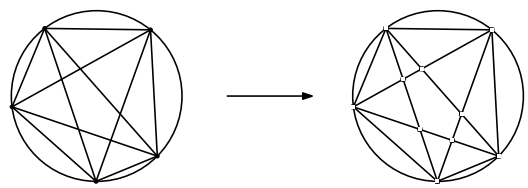

The figure below illustrates this for the case when $n = 5$. The graph on the right has $10 = 5 + 5$ vertices: Each of the 5 points on the circle leads to one vertex and each of the 5 intersection points leads to one vertex. These 10 vertices divide the $\binom{5}{2} = 10$ segments into 20 straight-line edges and the circle into 5 circular edges. Therefore, the graph has $20 + 5 = 25$ edges.

Note that, strictly speaking, this process does not define a proper graph, because any two consecutive vertices on the circle are connected by two edges (one straight-line edge and one circular edge), whereas in a proper graph, there can be only one edge between any pair of vertices. For simplicity, however, we will refer to the resulting structure as a graph.

Let V_n and E_n be the number of vertices and edges of the graph, respectively. We claim that

$$V_n \leq n + \binom{\binom{n}{2}}{2}. \tag{4.10}$$

This claim follows from the following observations:

- There are exactly n vertices on the circle.
- The n points on the circle are connected by $\binom{n}{2}$ segments, and any two such segments intersect at most once. Therefore, the number of vertices inside the circle is at most the number of pairs of segments. The latter quantity is equal to

$$\binom{\binom{n}{2}}{2}.$$

We next claim that

$$E_n \leq n + \binom{V_n}{2}. \tag{4.11}$$

This claim follows from the following observations:

- There are exactly n edges on the circle.
- Any straight-line edge joins two vertices. Therefore, the number of straight-line edges is at most the number of pairs of vertices, which is $\binom{V_n}{2}$.

The final claim is that

$$R_n \leq E_n. \tag{4.12}$$

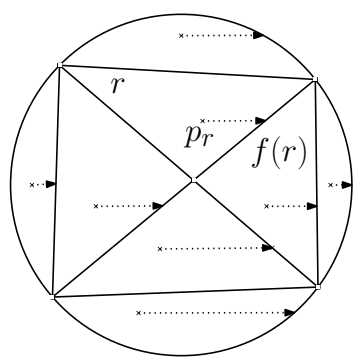

To prove this claim, we do the following. For each region r, choose a point p_r inside r, such that the y-coordinate of p_r is not equal to the y-coordinate of any vertex. Let $f(r)$ be the first edge that is reached when walking from p_r horizontally to the right.

This defines a one-to-one function f from the set of regions to the set of edges. Therefore, the number of regions, which is R_n, is at most the number of edges, which is E_n.

By combining (4.10), (4.11), and (4.12), we get

$$\begin{aligned} R_n &\leq E_n \\ &\leq n + \binom{V_n}{2} \\ &\leq n + \binom{n + \binom{\binom{n}{2}}{2}}{2}. \end{aligned}$$

In order to estimate the last quantity, we are going to use asymptotic notation; see Section 2.3. First observe that

$$\binom{n}{2} = \frac{n(n-1)}{2} = O(n^2).$$

This implies that

$$\binom{\binom{n}{2}}{2} = \binom{O(n^2)}{2} = O(n^4),$$

which implies that

$$n + \binom{\binom{n}{2}}{2} = n + O(n^4) = O(n^4),$$

which implies that

$$\binom{n + \binom{\binom{n}{2}}{2}}{2} = \binom{O(n^4)}{2} = O(n^8),$$

which implies that

$$R_n \leq n + \binom{n + \binom{\binom{n}{2}}{2}}{2} = n + O(n^8) = O(n^8).$$

Thus, we have proved our claim that R_n grows polynomially in n and, therefore, for large values of n, R_n is not equal to 2^{n-1}. (Using results on planar graphs that we will see in Section 7.5.1, it can be shown that, in fact, $R_n = O(n^4)$.)

We remark that there is a shorter way to prove that R_n is not equal to 2^{n-1} for all $n \geq 1$: You can verify by hand that $R_6 = 31$. Still, this single example does not rule out the possibility that R_n grows exponentially. The analysis that we gave above does rule this out.

We have proved above that $R_n = O(n^8)$. We also mentioned that this upper bound can be improved to $O(n^4)$. In the following subsections, we will prove that the latter upper bound cannot be improved. That is, we will prove that $R_n = \Theta(n^4)$. In fact, we will determine an exact formula, in terms of n, for the value of R_n.

4.8.2 A Recurrence Relation for R_n

Let $n \geq 2$ be an integer and consider a placement of n points on a circle. We denote these points by $p_1, p_2, \ldots, p_n$ and assume that they are numbered in counterclockwise order. As before, we connect each of the $\binom{n}{2}$ pairs of points by a straight-line segment. We assume that no three segments pass through one point. We are going to derive a recurrence relation for the number R_n of regions in the following way:

- Remove all segments that have p_n as an endpoint. At this moment, the number of regions is, by definition, equal to R_{n-1}.
- Add the $n-1$ line segments $p_1p_n, p_2p_n, \ldots, p_{n-1}p_n$ one by one. For each segment p_kp_n added, determine the *increase* I_k in the number of regions.
- Take the sum of R_{n-1} and all increases I_k, i.e.,

$$R_{n-1} + \sum_{k=1}^{n-1} I_k.$$

  This sum is equal to R_n, because in the entire process, we have counted each of the regions for n points exactly once.
- Thus, together with the base case $R_1 = 1$, we obtain a recurrence relation for the values R_n.

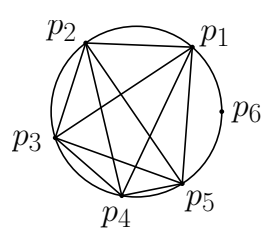

We start by illustrating this process for the case when $n = 6$. The figure below shows the situation after we have removed all segments that have p_6 as an endpoint. The number of regions is equal to $R_5 = 16$.

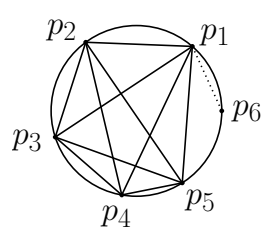

We are going to add, one by one, the five segments that have p_6 as an endpoint. When we add p_1p_6, one region gets cut into two. Thus, the number of regions increases by one. Using the notation introduced above, we have $I_1 = 1$.

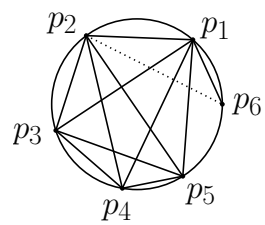

When we add p_2p_6, four regions get cut into two. Thus, the number of regions increases by four, and we have $I_2 = 4$.

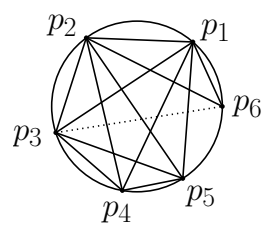

When we add p_3p_6, five regions get cut into two. Thus, the number of regions increases by five, and we have $I_3 = 5$.

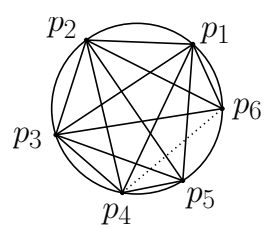

When we add p_4p_6, four regions get cut into two. Thus, the number of regions increases by four, and we have $I_4 = 4$.

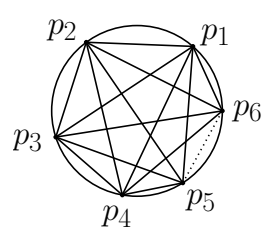

Finally, when we add p_5p_6, one region gets cut into two. Thus, the number of regions increases by one, and we have $I_5 = 1$.

After having added the five segments with endpoint p_6, we have accounted for all regions determined by the six points. In other words, the number of regions we have at the end is equal to R_6. Since the number of regions at the end is also equal to the sum of (i) the number of regions we started with, which is R_5, and (ii) the total increase, we have

$$R_6 = R_5 + I_1 + I_2 + I_3 + I_4 + I_5 = 31.$$

Let us look at this more carefully. We have seen that $I_3 = 5$. That is, when adding the segment p_3p_6, the number of regions increases by 5. Where does this number 5 come from? The segment p_3p_6 *intersects* 4 segments, namely p_1p_4, p_1p_5, p_2p_4, and p_2p_5. The increase in the number of regions is one more than the number of intersections. Thus, when adding a segment, if we determine the number X of intersections between this new segment and existing segments, then the increase in the number of regions is equal to $1 + X$.

When we add p_3p_6, we have $X = 4$. Where does this number 4 come from? We make the following observations:

- Any segment that intersects p_3p_6 has one endpoint above p_3p_6 and one endpoint below p_3p_6.

- Any pair (a, b) of points on the circle, with a above p_3p_6 and b below p_3p_6, defines a segment ab that intersects p_3p_6.

- Thus, the value of X is equal to the number of pairs (a, b) of points in $\{p_1, p_2, p_4, p_5\}$, where a is above p_3p_6 and b is below p_3p_6. Since there are 2 choices for a (viz., p_1 and p_2) and 2 choices for b (viz., p_4 and p_5), it follows from the Product Rule that $X = 2 \cdot 2 = 4$.

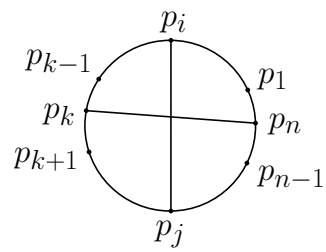

Now that we have seen the basic approach, we are going to derive the recurrence relation for R_n for an arbitrary integer $n \geq 2$. After having removed all segments that have p_n as an endpoint, we have R_{n-1} regions. For each integer k with $1 \leq k \leq n - 1$, we add the segment p_kp_n. What is the number of existing segments that are intersected by this new segment?

We observe that for $i < j$,

- $p_i p_j$ intersects $p_k p_n$ if and only if $1 \leq i \leq k-1$ and $k+1 \leq j \leq n-1$.

Since there are $k-1$ choices for i and $n-k-1$ choices for j, the Product Rule implies that the number of intersections due to $p_k p_n$ is equal to $(k-1)(n-k-1)$. Thus, the segment $p_k p_n$ goes through $1+(k-1)(n-k-1)$ regions, and each of them is cut into two. It follows that, when adding $p_k p_n$, the increase I_k in the number of regions is equal to

$$I_k = 1 + (k-1)(n-k-1).$$

We conclude that

$$\begin{aligned} R_n &= R_{n-1} + \sum_{k=1}^{n-1} I_k \\ &= R_{n-1} + \sum_{k=1}^{n-1} \left(1 + (k-1)(n-k-1)\right). \end{aligned}$$

In the summation on the right-hand side

- the term 1 occurs exactly $n-1$ times, and
- the term $(k-1)(n-k-1)$ is non-zero only if $2 \leq k \leq n-2$.

It follows that, for $n \geq 2$,

$$R_n = R_{n-1} + (n-1) + \sum_{k=2}^{n-2} (k-1)(n-k-1). \tag{4.13}$$

Thus, together with the base case

$$R_1 = 1, \tag{4.14}$$

we have determined the recurrence relation we were looking for.

4.8.3 Simplifying the Recurrence Relation

In this subsection, we will use a combinatorial proof (see Section 3.7) to show that the summation on the right-hand side of (4.13) satisfies

$$\sum_{k=2}^{n-2}(k-1)(n-k-1) = \binom{n-1}{3}, \tag{4.15}$$

for any integer $n \geq 2$. (In fact, (4.15) is a special case of the result in Exercise 3.62.)

If $n \in \{2,3\}$, then both sides of (4.15) are equal to zero. Assume that $n \geq 4$ and consider the set $S = \{1, 2, \ldots, n-1\}$. We know that the number of 3-element subsets of S is equal to $\binom{n-1}{3}$. As we will see below, the summation on the left-hand side of (4.15) counts exactly the same subsets.

We divide the 3-element subsets of S into groups based on their middle element. Observe that the middle element can be any of the values $2, 3, \ldots, n-2$. Thus, for any k with $2 \leq k \leq n-2$, the k-th group G_k consists of all 3-element subsets of S whose middle element is equal to k. Since the groups are pairwise disjoint, we have

$$\binom{n-1}{3} = \sum_{k=2}^{n-2} |G_k|.$$

What is the size of the k-th group G_k? Any 3-element subset in G_k consists of

- one element from $\{1, 2, \ldots, k-1\}$,
- the element k, and
- one element from $\{k+1, k+2, \ldots, n-1\}$.

It then follows from the Product Rule that

$$|G_k| = (k-1) \cdot 1 \cdot (n-k-1) = (k-1)(n-k-1).$$

Thus, we have proved the identity in (4.15), and the recurrence relation in (4.13) and (4.14) becomes

$$\begin{aligned} R_1 &= 1, \\ R_n &= R_{n-1} + (n-1) + \tbinom{n-1}{3}, \text{ if } n \geq 2. \end{aligned} \tag{4.16}$$

4.8.4 Solving the Recurrence Relation

Now that we have a recurrence relation that looks reasonable, we are going to apply the unfolding technique of Section 4.6 to solve it. Let $n \geq 2$ be an integer. By repeatedly applying the recurrence relation in (4.16), we get

$$\begin{aligned} R_n &= (n-1) + \binom{n-1}{3} + R_{n-1} \\ &= (n-1) + (n-2) + \binom{n-1}{3} + \binom{n-2}{3} + R_{n-2} \\ &= (n-1) + (n-2) + (n-3) + \binom{n-1}{3} + \binom{n-2}{3} + \binom{n-3}{3} \\ &\quad + R_{n-3}. \end{aligned}$$

By continuing, we get

$$\begin{aligned} R_n &= (n-1) + (n-2) + (n-3) + \cdots + 3 + 2 + 1 \\ &\quad + \binom{n-1}{3} + \binom{n-2}{3} + \binom{n-3}{3} + \cdots + \binom{3}{3} + \binom{2}{3} + \binom{1}{3} \\ &\quad + R_1. \end{aligned}$$

Since $\binom{2}{3} = \binom{1}{3} = 0$ and $R_1 = 1$, we get

$$\begin{aligned} R_n &= (n-1) + (n-2) + (n-3) + \cdots + 3 + 2 + 1 \\ &\quad + \binom{n-1}{3} + \binom{n-2}{3} + \binom{n-3}{3} + \cdots + \binom{3}{3} \\ &\quad + 1. \end{aligned}$$

Since, by Theorem 2.2.10, the first summation is equal to

$$1 + 2 + 3 + \cdots + (n-1) = n(n-1)/2 = \binom{n}{2},$$

we get

$$R_n = 1 + \binom{n}{2} + \sum_{k=3}^{n-1} \binom{k}{3}.$$

The final step is to simplify the summation on the right-hand side. We will use a combinatorial proof to show that

$$\sum_{k=3}^{n-1} \binom{k}{3} = \binom{n}{4}, \tag{4.17}$$

for any integer $n \geq 2$. (As was the case for (4.15), the identity in (4.17) is a special case of the result in Exercise 3.62.)

If $n \in \{2, 3\}$, then both sides of (4.17) are equal to zero. Assume that $n \geq 4$ and consider all 4-element subsets of the set $S = \{1, 2, \ldots, n\}$. We know that there are $\binom{n}{4}$ many such subsets. We divide these subsets into groups based on their largest element. For any k with $3 \leq k \leq n-1$, the k-th group G_k consists of all 4-element subsets of S whose largest element is equal to $k+1$. It should be clear that

$$\binom{n}{4} = \sum_{k=3}^{n-1} |G_k|.$$

To determine the size of the group G_k, we observe that any 4-element subset in G_k consists of

- three elements from $\{1, 2, \ldots, k\}$ and
- the element $k+1$.

It then follows from the Product Rule that

$$|G_k| = \binom{k}{3} \cdot 1 = \binom{k}{3},$$

completing the proof of (4.17).

After (finally!) having solved and simplified our recurrence relation, we conclude that for any integer $n \geq 1$,

$$R_n = 1 + \binom{n}{2} + \binom{n}{4}.$$

In Exercise 4.76, you will see a shorter way to determine the exact value of R_n. We went for the long derivation, because it allowed us to illustrate, along the way, several techniques from previous sections.

4.9 Exercises

4.1 The function $f : \mathbb{N} \to \mathbb{Z}$ is recursively defined as follows:

$$\begin{aligned} f(0) &= 7, \\ f(n) &= f(n-1) + 6n - 3 \text{ if } n \geq 1. \end{aligned}$$

Prove that $f(n) = 3n^2 + 7$ for all integers $n \geq 0$.

4.2 The function $f : \mathbb{N} \to \mathbb{Z}$ is recursively defined as follows:

$$\begin{array}{rcl} f(0) & = & -18, \\ f(n) & = & 9(n-2)(n-3) + f(n-1) \quad \text{if } n \geq 1. \end{array}$$

Prove that

$$f(n) = 3(n-1)(n-2)(n-3)$$

for all integers $n \geq 0$.

4.3 The function $f : \mathbb{N} \to \mathbb{Z}$ is recursively defined as follows:

$$\begin{array}{rcl} f(0) & = & 3, \\ f(n) & = & 2 \cdot f(n-1) - (f(n-1))^2 \text{ if } n \geq 1. \end{array}$$

Prove that $f(n) = 1 - 2^{2^n}$ for all integers $n \geq 1$. (Note that 2^{2^n} denotes 2 to the power of 2^n.)

4.4 The function $f : \mathbb{N} \to \mathbb{N}$ is defined by

$$\begin{array}{rcl} f(0) & = & 1, \\ f(n) & = & \frac{1}{2} \cdot 4^n \cdot f(n-1) \quad \text{if } n \geq 1. \end{array}$$

Prove that for every integer $n \geq 0$,

$$f(n) = 2^{n^2};$$

this reads as 2 to the power n^2.

4.5 The function $f : \mathbb{N} \to \mathbb{N}$ is defined by

$$\begin{array}{rcl} f(0) & = & 0, \\ f(1) & = & 0, \\ f(n) & = & f(n-2) + 2^{n-1} \quad \text{if } n \geq 2. \end{array}$$

- Prove that for every even integer $n \geq 0$,

$$f(n) = \frac{2^{n+1} - 2}{3}.$$

- Prove that for every odd integer $n \geq 1$,

$$f(n) = \frac{2^{n+1} - 4}{3}.$$

4.6 The function $f : \{1, 2, 3, \ldots\} \to \mathbb{R}$ is defined by

$$\begin{aligned} f(1) &= 2, \\ f(n) &= \tfrac{1}{2}\left(f(n-1) + \tfrac{1}{f(n-1)}\right) \quad \text{if } n \geq 2. \end{aligned}$$

- Prove that for every integer $n \geq 1$,

$$f(n) = \frac{3^{2^{n-1}} + 1}{3^{2^{n-1}} - 1}.$$

  Note that $3^{2^{n-1}}$ denotes 3 to the power of 2^{n-1}.

4.7 You are asked to come up with an exam question about recursive functions. You write down some recurrence, which you then solve. Afterwards, you give the recurrence to the students, together with the solution. The students must then prove that the given solution is indeed correct.

This is a painful process, because you must solve the recurrence yourself. Since you are lazy, you start with the following:

Exam Question:

The function $f : \mathbb{N} \to \mathbb{N}$ is defined by

$$\begin{aligned} f(0) &= XXX, \\ f(n) &= f(n-1) + YYY \quad \text{if } n \geq 1. \end{aligned}$$

Prove that for every integer $n \geq 0$,

$$f(n) = 7n^2 - 2n + 9.$$

- Complete the question, i.e., fill in XXX and YYY, so that you obtain a complete recurrence that has the given solution.

4.8 The function $f : \mathbb{N} \to \mathbb{Z}$ is defined by

$$f(n) = 2n(n-6)$$

for each integer $n \geq 0$. Derive a recursive form of this function.

4.9 The function $f : \mathbb{N}^2 \to \mathbb{N}$ is defined by

$$\begin{array}{lcll} f(0,n) & = & 2n & \text{if } n \geq 0, \\ f(m,0) & = & 0 & \text{if } m \geq 1, \\ f(m,1) & = & 2 & \text{if } m \geq 1, \\ f(m,n) & = & f(m-1, f(m,n-1)) & \text{if } m \geq 1 \text{ and } n \geq 2. \end{array}$$

- Determine $f(2,2)$.
- Determine $f(1,n)$ for $n \geq 1$.
- Determine $f(3,3)$.

4.10 The function $f : \mathbb{N}^3 \to \mathbb{N}$ is defined as follows:

$$\begin{array}{lcll} f(k,n,0) & = & k+n & \text{if } k \geq 0 \text{ and } n \geq 0, \\ f(k,0,1) & = & 0 & \text{if } k \geq 0, \\ f(k,0,2) & = & 1 & \text{if } k \geq 0, \\ f(k,0,i) & = & k & \text{if } k \geq 0 \text{ and } i \geq 3, \\ f(k,n,i) & = & f(k, f(k,n-1,i), i-1) & \text{if } k \geq 0,\ i \geq 1, \text{ and } n \geq 1. \end{array}$$

Determine $f(2,3,2)$.

4.11 The functions $f : \mathbb{N} \to \mathbb{N}$ and $g : \mathbb{N}^2 \to \mathbb{N}$ are recursively defined as follows:

$$\begin{array}{lcll} f(0) & = & 1, & \\ f(n) & = & g(n, f(n-1)) & \text{if } n \geq 1, \\ g(m,0) & = & 0 & \text{if } m \geq 0, \\ g(m,n) & = & m + g(m,n-1) & \text{if } m \geq 0 \text{ and } n \geq 1. \end{array}$$

Solve these recurrence relations for f, i.e., express $f(n)$ in terms of n.

4.12 The functions $f : \mathbb{N} \to \mathbb{N}$ and $g : \mathbb{N}^2 \to \mathbb{N}$ are recursively defined as follows:

$$\begin{array}{lcll} f(0) & = & 1, & \\ f(1) & = & 2, & \\ f(n) & = & g(f(n-2), f(n-1)) & \text{if } n \geq 2, \\ g(m,0) & = & 2m & \text{if } m \geq 0, \\ g(m,n) & = & g(m,n-1)+1 & \text{if } m \geq 0 \text{ and } n \geq 1. \end{array}$$

Solve these recurrence relations for f, i.e., express $f(n)$ in terms of n.

4.13 The functions $f : \mathbb{N} \to \mathbb{N}$ and $g : \mathbb{N}^2 \to \mathbb{N}$ are recursively defined as follows:

$$\begin{array}{lcll} f(0) & = & 1, & \\ f(n) & = & g(f(n-1), 2n) & \text{if } n \geq 1, \\ g(0,n) & = & 0 & \text{if } n \geq 0, \\ g(m,n) & = & g(m-1,n) + n & \text{if } m \geq 1 \text{ and } n \geq 0. \end{array}$$

Solve these recurrence relations for f, i.e., express $f(n)$ in terms of n.

4.14 The functions $f : \mathbb{N} \to \mathbb{N}$, $g : \mathbb{N}^2 \to \mathbb{N}$, and $h : \mathbb{N} \to \mathbb{N}$ are recursively defined as follows:

$$\begin{array}{lcll} f(n) & = & g(n, h(n)) & \text{if } n \geq 0, \\ g(m,0) & = & 0 & \text{if } m \geq 0, \\ g(m,n) & = & g(m, n-1) + m & \text{if } m \geq 0 \text{ and } n \geq 1, \\ h(0) & = & 1, & \\ h(n) & = & 2 \cdot h(n-1) & \text{if } n \geq 1. \end{array}$$

Solve these recurrences for f, i.e., express $f(n)$ in terms of n.

4.15 The sequence a_n of numbers, for $n \geq 0$, is recursively defined as follows:

$$\begin{array}{lcll} a_0 & = & 5, & \\ a_1 & = & 3, & \\ a_n & = & 6 \cdot a_{n-1} - 9 \cdot a_{n-2} & \text{if } n \geq 2. \end{array}$$

- Determine a_n for $n = 0, 1, 2, 3, 4, 5$.
- Prove that for every integer $n \geq 0$,

$$a_n = (5 - 4n) \cdot 3^n.$$

4.16 Let $\varphi = \frac{1+\sqrt{5}}{2}$ and $\psi = \frac{1-\sqrt{5}}{2}$, and let $n \geq 0$ be an integer. We have seen in Theorem 4.2.1 that

$$\frac{\varphi^n - \psi^n}{\sqrt{5}} \tag{4.18}$$

is equal to the n-th Fibonacci number f_n. Since the Fibonacci numbers are obviously integers, the number in (4.18) is an integer as well.

Prove that the number in (4.18) is a rational number using only Newton's Binomial Theorem (i.e., Theorem 3.6.5).

4.17 In Section 4.2, we have defined the Fibonacci numbers $f_0, f_1, f_2, \ldots$ In this exercise, you will prove that there exists a Fibonacci number whose 2018 rightmost digits (when written in decimal notation) are all zero.

In the rest of this exercise, N denotes the number 10^{4036}. For any integer $n \geq 0$, define

$$g_n = f_n \bmod 10^{2018}.$$

- Consider the ordered pairs (g_n, g_{n+1}), for $n = 0, 1, 2, \ldots, N$. Use the Pigeonhole Principle to prove that these ordered pairs cannot all be distinct. That is, prove that there exist integers $m \geq 0$, $p \geq 1$, such that $m + p \leq N$ and

$$(g_m, g_{m+1}) = (g_{m+p}, g_{m+p+1}).$$

- Prove that $(g_{m-1}, g_m) = (g_{m+p-1}, g_{m+p})$.
- Prove that $(g_0, g_1) = (g_p, g_{p+1})$.
- Consider the decimal representation of f_p. Prove that the 2018 rightmost digits of f_p are all zero.
- Let $b \geq 2$ and $k \geq 1$ be integers. Prove that there exists a Fibonacci number whose k rightmost digits (when written in base-b notation) are all zero.

4.18 In Section 4.2, we have defined the Fibonacci numbers $f_0, f_1, f_2, \ldots$ Prove that for each integer $n \geq 1$,

$$\sum_{i=1}^{n} f_{2i} = f_{2n+1} - 1$$

and

$$f_1^2 + f_2^2 + f_3^2 + \cdots + f_n^2 = f_n f_{n+1}.$$

4.19 In Section 4.2, we have defined the Fibonacci numbers $f_0, f_1, f_2, \ldots$ Prove that for each integer $n \geq 0$,

- f_{3n} is even,
- f_{3n+1} is odd,

- f_{3n+2} is odd,
- f_{4n} is a multiple of 3.

4.20 In Section 4.2, we have defined the Fibonacci numbers $f_0, f_1, f_2, \ldots$ In Section 4.2.1, we have seen that for any integer $m \geq 1$, the number of 00-free bitstrings of length m is equal to f_{m+2}.

Let $n \geq 2$ be an integer.

- How many 00-free bitstrings of length n do not contain any 0?
- How many 00-free bitstrings of length n have the following property: The rightmost 0 is at position 1.
- How many 00-free bitstrings of length n have the following property: The rightmost 0 is at position 2.
- Let k be an integer with $3 \leq k \leq n$. How many 00-free bitstrings of length n have the following property: The rightmost 0 is at position k.
- Use the previous results to prove that

$$f_{n+2} = 1 + \sum_{k=1}^{n} f_k.$$

4.21 In Section 4.2, we have defined the Fibonacci numbers $f_0, f_1, f_2, \ldots$ In Section 4.2.1, we have seen that for any integer $m \geq 1$, the number of 00-free bitstrings of length m is equal to f_{m+2}.

- Let $n \geq 2$ be an integer. What is the number of 00-free bitstrings of length $2n - 1$ for which the bit in the middle position is equal to 1?
- Let $n \geq 3$ be an integer. What is the number of 00-free bitstrings of length $2n - 1$ for which the bit in the middle position is equal to 0?
- Use the previous results to prove that for any integer $n \geq 3$,

$$f_{2n+1} = f_n^2 + f_{n+1}^2.$$

4.22 In Section 4.2, we have defined the Fibonacci numbers $f_0, f_1, f_2, \ldots$ In Section 4.2.1, we have seen that for any integer $m \geq 1$, the number of 00-free bitstrings of length m is equal to f_{m+2}.

Let $n \geq 1$ be an integer.

- How many 00-free bitstrings of length $n+2$ do not contain any 0?
- How many 00-free bitstrings of length $n+2$ contain exactly one 0?
- How many 00-free bitstrings of length $n+2$ have the following property: The bitstring contains at least two 0's, and the second rightmost 0 is at position 1.
- How many 00-free bitstrings of length $n+2$ have the following property: The bitstring contains at least two 0's, and the second rightmost 0 is at position 2.
- Let k be an integer with $3 \leq k \leq n$. How many 00-free bitstrings of length $n+2$ have the following property: The bitstring contains at least two 0's, and the second rightmost 0 is at position k.
- Let k be an element of $\{n+1, n+2\}$. How many 00-free bitstrings of length $n+2$ have the following property: The bitstring contains at least two 0's, and the second rightmost 0 is at position k.
- Use the previous results to prove that

$$\sum_{k=1}^{n} (n-k+1) \cdot f_k = f_{n+4} - n - 3,$$

i.e.,

$$n \cdot f_1 + (n-1) \cdot f_2 + (n-2) \cdot f_3 + \cdots + 2 \cdot f_{n-1} + 1 \cdot f_n = f_{n+4} - n - 3.$$

4.23 Use basic algebra to prove that

$$\left(x^2 + y^2 + (x+y)^2\right)^2 = 2\left(x^4 + y^4 + (x+y)^4\right).$$

In Section 4.2, we have defined the Fibonacci numbers $f_0, f_1, f_2, \ldots$ Prove that for each integer $n \geq 0$,

$$\left(f_n^2 + f_{n+1}^2 + f_{n+2}^2\right)^2 = 2\left(f_n^4 + f_{n+1}^4 + f_{n+2}^4\right).$$

4.24

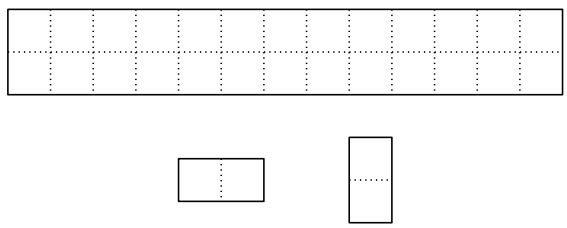

Let $n \geq 1$ be an integer and consider a $2 \times n$ board B_n consisting of $2n$ square cells. The top part of the figure below shows B_{13}.

A *brick* is a horizontal or vertical board consisting of 2 square cells; see the bottom part of the figure above. A *tiling* of the board B_n is a placement of bricks on the board such that

- the bricks exactly cover B_n and
- no two bricks overlap.

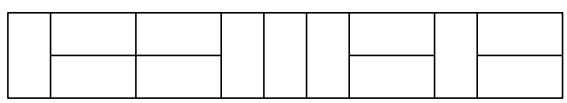

The figure below shows a tiling of B_{13}.

For $n \geq 1$, let T_n be the number of different tilings of the board B_n. Determine the value of T_n, i.e., express T_n in terms of numbers that we have seen in this chapter.

4.25

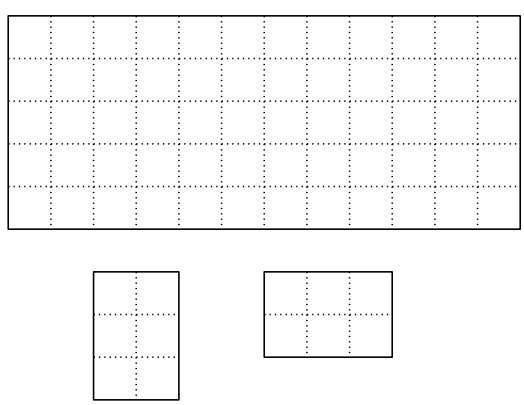

Let n be a positive integer and consider a $5 \times n$ board B_n consisting of $5n$ cells, each one having sides of length one. The top part of the figure below shows B_{12}.

A *brick* is a horizontal or vertical board consisting of $2 \times 3 = 6$ cells; see the bottom part of the figure above. A *tiling* of the board B_n is a placement of bricks on the board such that

- the bricks exactly cover B_n and
- no two bricks overlap.

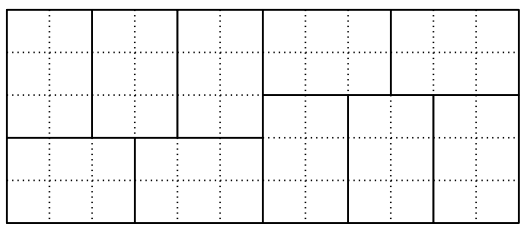

The figure below shows a tiling of B_{12}.

Let T_n be the number of different tilings of the board B_n.

- Let $n \geq 6$ be a multiple of 6. Determine the value of T_n.
- Let n be a positive integer that is not a multiple of 6. Prove that $T_n = 0$.

4.26

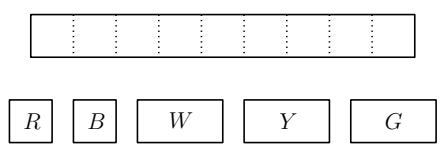

Let n be a positive integer and consider a $1 \times n$ board B_n consisting of n cells, each one having sides of length one. The top part of the figure below shows B_9.

We have an unlimited supply of *bricks*, which are of the following types (see the bottom part of the figure above):

- There are red (R) and blue (B) bricks, both of which are 1×1 cells.
- There are white (W), yellow (Y), and green (G) bricks, all of which are 1×2 cells.

A *tiling* of the board B_n is a placement of bricks on the board such that

- the bricks exactly cover B_n and
- no two bricks overlap.

In a tiling, a color can be used more than once and some colors may not be used at all. The figure below shows a tiling of B_9, in which each color is used and the color red is used twice.

B	W	R	G	R	Y

Let T_n be the number of different tilings of the board B_n.

- Determine T_1 and T_2.
- Let $n \geq 3$ be an integer. Prove that

$$T_n = 2 \cdot T_{n-1} + 3 \cdot T_{n-2}.$$

- Prove that for any integer n,

$$2(-1)^{n-1} + 3(-1)^{n-2} = (-1)^n.$$

- Prove that for any integer $n \geq 1$,

$$T_n = \frac{3^{n+1} + (-1)^n}{4}.$$

4.27 The sequence of numbers a_n, for $n \geq 0$, is recursively defined as follows:

$$\begin{aligned} a_0 &= 0, \\ a_1 &= 1, \\ a_n &= 2 \cdot a_{n-1} + a_{n-2} \quad \text{if } n \geq 2. \end{aligned}$$

- Determine a_n for $n = 0, 1, 2, 3, 4, 5$.
- Prove that

$$a_n = \frac{\left(1+\sqrt{2}\right)^n - \left(1-\sqrt{2}\right)^n}{2\sqrt{2}} \tag{4.19}$$

  for all integers $n \geq 0$.

  Hint: What are the solutions of the equation $x^2 = 2x + 1$?

- Since the numbers a_n, for $n \geq 0$, are obviously integers, the fraction on the right-hand side of (4.19) is an integer as well. Prove that the fraction on the right-hand side of (4.19) is an integer using only Newton's Binomial Theorem (i.e., Theorem 3.6.5).

4.28

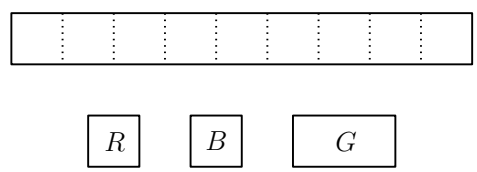

Let n be a positive integer and consider a $1 \times n$ board B_n consisting of n cells, each one having sides of length one. The top part of the figure below shows B_9.

You have an unlimited supply of *bricks*, which are of the following types (see the bottom part of the figure above):

- There are red (R) and blue (B) bricks, both of which are 1×1 cells. We refer to these bricks as *squares*.
- There are green (G) bricks, which are 1×2 cells. We refer to these as *dominoes*.

A *tiling* of the board B_n is a placement of bricks on the board such that

- the bricks exactly cover B_n and
- no two bricks overlap.

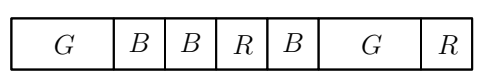

In a tiling, a color can be used more than once and some colors may not be used at all. The figure below shows an example of a tiling of B_9.

Let T_n be the number of different tilings of the board B_n.

- Determine T_1, T_2, and T_3.
- For any integer $n \geq 1$, express T_n in terms of the numbers that appear in Exercise 4.27 .

4.29 In this exercise, we use the notation of Exercise 4.28. Let $n \geq 1$ be an integer and consider the $1 \times n$ board B_n.

- Consider strings consisting of characters, where each character is S or D. Let k be an integer with $0 \leq k \leq \lfloor n/2 \rfloor$. Determine the number of such strings of length $n-k$, that contain exactly k many D's.

- Let k be an integer with $0 \leq k \leq \lfloor n/2 \rfloor$. Determine the number of tilings of the board B_n that use exactly k dominoes.

  Hint: How many bricks are used for such a tiling? In the first part, imagine that S stands for "square" and D stands for "domino".

- Use the results of the previous part to prove that

$$T_n = \sum_{k=0}^{\lfloor n/2 \rfloor} \binom{n-k}{k} \cdot 2^{n-2k}.$$

4.30 In this exercise, we consider strings of characters, where each character is an element of $\{a, b, c\}$. For any integer $n \geq 1$, let E_n be the number of such strings of length n that have an even number of c's, and let O_n be the number of such strings of length n that have an odd number of c's. (Recall that 0 is even.)

- Determine E_1, O_1, E_2, and O_2.

- Explain, in plain English, why

$$E_n + O_n = 3^n.$$

- Prove that for every integer $n \geq 2$,

$$E_n = 2 \cdot E_{n-1} + O_{n-1}.$$

- Prove that for every integer $n \geq 1$,

$$E_n = \frac{1 + 3^n}{2}.$$

4.31 Consider strings of n characters, where each character is an element of $\{a, b, c, d\}$, that contain an even number of as. (Recall that 0 is even.) Let E_n be the number of such strings. Prove that for any integer $n \geq 1$,

$$E_{n+1} = 2 \cdot E_n + 4^n.$$

4.32 Let A_n be the number of bitstrings of length n that contain 000. Prove that for $n \geq 4$,

$$A_n = A_{n-1} + A_{n-2} + A_{n-3} + 2^{n-3}.$$

4.33 Let $n \geq 1$ be an integer and define A_n to be the number of bitstrings of length n that do not contain 101.

- Determine A_1, A_2, A_3, and A_4.
- Prove that for each integer $n \geq 4$,

$$\begin{aligned} A_n &= 3 + A_1 + A_2 + A_3 + \cdots + A_{n-4} + A_{n-3} + A_{n-1} \\ &= 3 + \sum_{k=1}^{n-3} A_k + A_{n-1}. \end{aligned}$$

Hint: Divide the strings into groups depending on the number of leading 1s.

4.34 Let $n \geq 1$ be an integer and consider n people $P_1, P_2, \ldots, P_n$. Let A_n be the number of ways these n people can be divided into groups, such that each group consists of either one or two people.

- Determine A_1, A_2, A_3, and A_4.
- Prove that for each integer $n \geq 3$,

$$A_n = A_{n-1} + (n-1) \cdot A_{n-2}.$$

4.35 In this exercise, we consider strings of characters, where each character is an element of $\{a, b, c\}$. Such a string is called *aa-free*, if it does not contain two consecutive a's. For any integer $n \geq 1$, let F_n be the number of aa-free strings of length n.

- Determine F_1, F_2, and F_3.

- Let $n \geq 3$ be an integer. Express F_n in terms of F_{n-1} and F_{n-2}.
- Prove that for every integer $n \geq 1$,

$$F_n = \left(\frac{1}{2} + \frac{1}{\sqrt{3}}\right)\left(1+\sqrt{3}\right)^n + \left(\frac{1}{2} - \frac{1}{\sqrt{3}}\right)\left(1-\sqrt{3}\right)^n.$$

Hint: What are the solutions of the equation $x^2 = 2x + 2$? Using these solutions will simplify the proof.

4.36 In this exercise, we consider strings of characters, where each character is an element of $\{a, b, c\}$. Such a string is called *awesome*, if it does not contain the substring ab and does not contain the substring ba. For any integer $n \geq 1$, let

1. S_n denote the number of awesome strings of length n,
2. A_n denote the number of awesome strings of length n that start with a,
3. B_n denote the number of awesome strings of length n that start with b,
4. C_n denote the number of awesome strings of length n that start with c.

- Determine S_1 and S_2.
- Let $n \geq 1$ be an integer. Express S_n in terms of A_n, B_n, and C_n.
- Let $n \geq 2$ be an integer. Express C_n in terms of S_{n-1}.
- Let $n \geq 2$ be an integer. Prove that

$$S_n = (S_{n-1} - B_{n-1}) + (S_{n-1} - A_{n-1}) + S_{n-1}.$$

- Let $n \geq 3$ be an integer. Prove that

$$S_n = 2 \cdot S_{n-1} + S_{n-2}.$$

- Prove that for every integer $n \geq 1$,

$$S_n = \frac{1}{2}\left(1+\sqrt{2}\right)^{n+1} + \frac{1}{2}\left(1-\sqrt{2}\right)^{n+1}.$$

Hint: What are the solutions of the equation $x^2 = 2x + 1$? Using these solutions will simplify the proof.

4.37 A *block* in a bitstring is a maximal consecutive substring of 1's. For example, the bitstring 1100011110100111 has four blocks: 11, 1111, 1, and 111. These blocks have lengths 2, 4, 1, and 3, respectively.

Let $n \geq 1$ be an integer and let B_n be the number of bitstrings of length n that do not contain any block of odd length; in other words, every block in these bitstrings has an even length.

- Determine B_1, B_2, B_3, and B_4.
- Determine the value of B_n, i.e., express B_n in terms of numbers that we have seen in this chapter.

4.38 Let $n \geq 1$ be an integer and let S_n be the number of ways in which n can be written as a sum of 1s and 2s; the order in which the 1s and 2s occur in the sum matters. For example, $S_3 = 3$, because

$$3 = 1 + 1 + 1 = 1 + 2 = 2 + 1.$$

- Determine S_1, S_2, and S_4.
- Determine the value of S_n, i.e., express S_n in terms of numbers that we have seen in this chapter.

4.39 Ever since he was a child, Nick has been dreaming to be like Spiderman. As you all know, Spiderman can climb up the outside of a building; if he is at a particular floor, then, in one step, he can move up several floors. Nick is not that advanced yet. In one step, Nick can move up either one floor or two floors.

Let $n \geq 1$ be an integer and consider a building with n floors, numbered $1, 2, \ldots, n$. (The first floor has number 1; this is not the ground floor.) Nick is standing in front of this building, at the ground level. There are different ways in which Nick can climb to the n-th floor. For example, here are three different ways for the case when $n = 5$:

1. move up 2 floors, move up 1 floor, move up 2 floors.
2. move up 1 floor, move up 2 floors, move up 2 floors.
3. move up 1 floor, move up 2 floors, move up 1 floor, move up 1 floor.

Let S_n be the number of different ways, in which Nick can climb to the n-th floor.

- Determine, S_1, S_2, S_3, and S_4.
- Determine the value of S_n, i.e., express S_n in terms of numbers that we have seen in this chapter.

4.40 Let $n \geq 1$ be an integer and consider the set $S_n = \{1, 2, \ldots, n\}$. A *non-neighbor subset* of S_n is any subset T of S having the following property: If k is any element of T, then $k + 1$ is not an element of T. (Observe that the empty set is a non-neighbor subset of S_n.)

For example, if $n = 3$, then $\{1, 3\}$ is a non-neighbor subset, whereas $\{2, 3\}$ is not a non-neighbor subset.

Let N_n denote the number of non-neighbor subsets of the set S_n.

- Determine N_1, N_2, and N_3.
- Determine the value of N_n, i.e., express N_n in terms of numbers that we have seen in this chapter.

4.41 Let $n \geq 1$ be an integer and consider the set $S = \{1, 2, \ldots, n\}$.

- Assume we arrange the elements of S in sorted order on a horizontal line. Let B_n be the number of subsets of S that do not contain any two elements that are neighbors on this line. For example, if $n = 4$, then both subsets $\{1, 3\}$ and $\{1, 4\}$ are counted in B_4, but neither of the subsets $\{2, 3\}$ and $\{2, 3, 4\}$ is counted.

  For each integer $n \geq 1$, express B_n in terms of numbers that we have seen in this chapter.

- Assume we arrange the elements of S in sorted order along a circle. Let C_n be the number of subsets of S that do not contain any two elements that are neighbors on this circle. For example, if $n = 4$, then the subset $\{1, 3\}$ is counted in C_4, but neither of the subsets $\{2, 3\}$ and $\{1, 4\}$ is counted.

  For each integer $n \geq 4$, express C_n in terms of numbers that we have seen in this chapter.

4.42 For any integer $n \geq 1$, a permutation $a_1, a_2, \ldots, a_n$ of the set $\{1, 2, \ldots, n\}$ is called *awesome*, if the following condition holds:

- For every i with $1 \leq i \leq n$, the element a_i in the permutation belongs to the set $\{i-1, i, i+1\}$.

For example, for $n = 5$, the permutation $2, 1, 3, 5, 4$ is awesome, whereas $2, 1, 5, 3, 4$ is not an awesome permutation.

Let P_n denote the number of awesome permutations of the set $\{1, 2, \ldots, n\}$.

- Determine P_1, P_2, and P_3.
- Determine the value of P_n, i.e., express P_n in terms of numbers that we have seen in this chapter.

  Hint: Derive a recurrence relation. What are the possible values for the last element a_n in an awesome permutation?

4.43 A *block* in a bitstring is a maximal consecutive substring of 1's. For example, the bitstring 1100011110100111 has four blocks: 11, 1111, 1, and 111.

For a given integer $n \geq 1$, consider all 2^n bitstrings of length n. Let B_n be the total number of blocks in all these bitstrings.

For example, the left part of the table below contains all 8 bitstrings of length 3. Each entry in the rightmost column shows the number of blocks in the corresponding bitstring. Thus,

$$B_3 = 0 + 1 + 1 + 1 + 1 + 2 + 1 + 1 = 8.$$

0	0	0	0
0	0	1	1
0	1	0	1
1	0	0	1
0	1	1	1
1	0	1	2
1	1	0	1
1	1	1	1

- Determine B_1 and B_2.
- Let $n \geq 3$ be an integer.
  - Consider all bitstrings of length n that start with 0. What is the total number of blocks in these bitstrings?

- Determine the number of blocks in the bitstring

$$\underbrace{1\cdots1}_{n}.$$

- Determine the number of blocks in the bitstring

$$\underbrace{1\cdots1}_{n-1}0.$$

- Let k be an integer with $2 \le k \le n-1$. Consider all bitstrings of length n that start with

$$\underbrace{1\cdots1}_{k-1}0.$$

  Prove that the total number of blocks in these bitstrings is equal to

$$2^{n-k} + B_{n-k}.$$

- Prove that

$$B_n = 2 + B_{n-1} + \sum_{k=2}^{n-1} \left(2^{n-k} + B_{n-k}\right).$$

- Use $1 + 2 + 2^2 + 2^3 + \cdots + 2^{n-2} = 2^{n-1} - 1$, to prove that

$$B_n = 2^{n-1} + B_1 + B_2 + \cdots + B_{n-1}. \tag{4.20}$$

- Prove that (4.20) also holds for $n = 2$.
- Let $n \ge 3$. Prove that

$$B_n = 2^{n-2} + 2 \cdot B_{n-1}. \tag{4.21}$$

  Hint: Write (4.20) on one line. Below this line, write (4.20) with n replaced by $n-1$.

- Prove that for every $n \ge 1$,

$$B_n = \frac{n+1}{4} \cdot 2^n.$$

- The derivation of the recurrence in (4.21) was quite involved. Prove this recurrence in a direct way.

4.44 Let $n \geq 1$ be an integer and consider a set S consisting of n elements. A function $f : S \to S$ is called *cool*, if for all elements x of S,

$$f(f(f(x))) = x.$$

Let A_n be the number of cool functions $f : S \to S$.

- Let $f : S \to S$ be a cool function, and let x be an element of S. Prove that the set
$$\{x, f(x), f(f(x))\}$$
has size 1 or 3.

- Let $f : S \to S$ be a cool function, and let x and y be two distinct elements of S. Assume that $f(y) = y$. Prove that $f(x) \neq y$.

- Prove that for any integer $n \geq 4$,
$$A_n = A_{n-1} + (n-1)(n-2) \cdot A_{n-3}.$$
Hint: Let y be a fixed element in S. Some cool functions f have the property that $f(y) = y$, whereas some other cool functions f have the property that $f(y) \neq y$.

4.45 Let S be the set of ordered pairs of integers that is recursively defined in the following way:

- $(0, 0) \in S$.
- If $(a, b) \in S$ then $(a + 2, b + 3) \in S$.
- If $(a, b) \in S$ then $(a + 3, b + 2) \in S$.

Prove that for every element (a, b) in S, $a + b$ is divisible by 5.

4.46 Let S be the set of integers that is recursively defined in the following way:

- 4 is an element of S.

- If x and y are elements of S, then $x + y^2$ is an element of S.

Prove that every element of S is divisible by 4.

4.47 Let S be the set of ordered triples of integers that is recursively defined in the following way:

- $(66, 55, 1331) \in S$.
- If $(a, b, c) \in S$ then $(a + 7, b + 5, 14a - 10b + c + 24) \in S$.

Prove that for every element (a, b, c) in S,

$$a^2 - b^2 = c.$$

4.48 Let S be the set of integers that is recursively defined in the following way:

- 1 is an element of S.
- If x is an element of S, then $x + 2\sqrt{x} + 1$ is also an element of S.

Give a simple description of the set S and prove that your answer is correct.

4.49 The set S of bitstrings is recursively defined in the following way:

- The string 00 is an element of the set S.
- The string 01 is an element of the set S.
- The string 10 is an element of the set S.
- If the string s is an element of the set S, then the string $0s$ (i.e., the string obtained by adding the bit 0 at the front of s) is also an element of the set S.
- If the string s is an element of the set S, then the string $10s$ (i.e., the string obtained by adding the bits 10 at the front of s) is also an element of the set S.

Let s be an arbitrary string in the set S. Prove that s does not contain the substring 11.

4.50

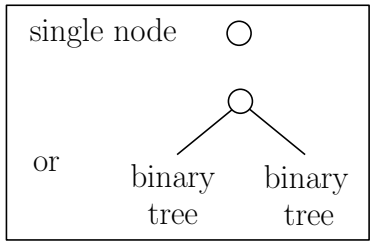

A binary tree is

- either one single node
- or a node whose left subtree is a binary tree and whose right subtree is a binary tree.

Prove that any binary tree with n leaves has exactly $2n - 1$ nodes.

4.51 In this exercise, we will denote Boolean variables by lowercase letters, such as p and q. A *proposition* is any Boolean formula that can be obtained by applying the following recursive rules:

1. For every Boolean variable p, p is a proposition.
2. If f is a proposition, then $\neg f$ is also a proposition.
3. If f and g are propositions, then $(f \vee g)$ is also a proposition.
4. If f and g are propositions, then $(f \wedge g)$ is also a proposition.

- Let p and q be Boolean variables. Prove that

$$\neg\left((p \wedge \neg q) \vee (\neg p \vee q)\right)$$

  is a proposition.

- Let $\uparrow$ denote the *not-and* operator. In other words, if f and g are Boolean formulas, then $(f \uparrow g)$ is the Boolean formula that has the following truth table (0 stands for *false*, and 1 stands for *true*):

f	g	$(f \uparrow g)$
0	0	1
0	1	1
1	0	1
1	1	0

- Let p be a Boolean variable. Use a truth table to prove that the Boolean formulas $(p \uparrow p)$ and $\neg p$ are equivalent.
- Let p and q be Boolean variables. Use a truth table to prove that the Boolean formulas $((p \uparrow p) \uparrow (q \uparrow q))$ and $p \vee q$ are equivalent.
- Let p and q be Boolean variables. Express the Boolean formula $(p \wedge q)$ as an equivalent Boolean formula that only uses the $\uparrow$-operator. Use a truth table to justify your answer.

- Prove that any proposition can be written as an equivalent Boolean formula that only uses the $\uparrow$-operator.

4.52 In Section 4.4, we have seen the recursive algorithm GOSSIP(n), which computes a sequence of phone calls for the persons $P_1, P_2, \ldots, P_n$. The base case for this algorithm was when $n = 4$. Assume we change the base case to $n = 2$: In this new base case, there are only two people P_1 and P_2, and only one phone call is needed. The rest of the algorithm remains unchanged.

Prove that the modified algorithm GOSSIP(n) results in a sequence of $2n - 3$ phone calls for any integer $n \geq 2$. (Thus, for $n \geq 4$, it makes one more phone call than the algorithm in Section 4.4.)

4.53 In Section 4.4, we have seen the recursive algorithm GOSSIP(n), which computes a sequence of phone calls for the persons $P_1, P_2, \ldots, P_n$, for any integer $n \geq 4$.

Give an iterative (i.e., non-recursive) version of this algorithm in pseudocode. Your algorithm must produce exactly the same sequence of phone calls as algorithm GOSSIP(n).

4.54 In Section 4.5, we have seen algorithm EUCLID(a, b), which takes as input two integers a and b with $a \geq b \geq 1$, and returns their greatest common divisior.

Assume we run algorithm EUCLID(a, b) with two input integers a and b that satisfy $b > a \geq 1$. What is the output of this algorithm?

4.55 The following recursive algorithm FIB takes as input an integer $n \geq 0$ and returns the n-th Fibonacci number f_n:

```
Algorithm FIB(n):

    if n = 0 or n = 1
    then f = n
    else f = FIB(n − 1) + FIB(n − 2)
    endif;
    return f
```

Let a_n be the number of additions made by algorithm FIB(n), i.e., the total number of times the +-function in the else-case is called. Prove that for all $n \geq 0$,

$$a_n = f_{n+1} - 1.$$

4.56 Consider the following recursive algorithm BEER(n), which takes as input an integer $n \geq 1$:

```
Algorithm BEER(n):

    if n = 1
    then eat some peanuts
    else choose an arbitrary integer m with 1 ≤ m ≤ n − 1;
        BEER(m);
        drink one pint of beer;
        BEER(n − m)
    endif
```

- Explain why, for any integer $n \geq 1$, algorithm BEER(n) terminates.

- Let $B(n)$ be the number of pints of beer you drink when running algorithm BEER(n). Determine the value of $B(n)$.

4.57 Consider the following recursive algorithm SILLY, which takes as input an integer $n \geq 1$ which is a power of 2:

```
Algorithm SILLY(n):

    if n = 1
    then drink one pint of beer
    else if n = 2
        then fart once
        else fart once;
            SILLY(n/2);
            fart once
        endif
    endif
```

For n a power of 2, let $F(n)$ be the number of times you fart when running algorithm SILLY(n). Determine the value of $F(n)$.

4.58 In the fall term of 2015, Nick took the course COMP 2804 at Carleton University. Nick was always sitting in the back of the classroom and spent most of his time eating bananas. Nick uses the following scheme to buy bananas:

- At the start of week 0, there are 2 bananas in Nick's fridge.
- For any integer $n \geq 0$, Nick does the following during week n:
  - At the start of week n, Nick determines the number of bananas in his fridge and stores this number in a variable x.
  - Nick goes to Jim's Banana Empire, buys x bananas, and puts them in his fridge.
  - Nick takes $n + 1$ bananas out of his fridge and eats them during week n.

For any integer $n \geq 0$, let $B(n)$ be the number of bananas in Nick's fridge at the start of week n. Determine the value of $B(n)$.

4.59 Jennifer loves to drink India Pale Ale (IPA). After a week of hard work, Jennifer goes to the pub and runs the following recursive algorithm, which takes as input an integer $n \geq 1$, which is a power of 4:

```
Algorithm JenniferDrinksIPA(n):

    if n = 1
    then place one order of chicken wings
    else for k = 1 to 4
        do JenniferDrinksIPA(n/4);
           drink n pints of IPA
        endfor
    endif
```

For n a power of 4, let

- $P(n)$ be the number of pints of IPA that Jennifer drinks when running algorithm JenniferDrinksIPA(n),
- $C(n)$ be the number of orders of chicken wings that Jennifer places when running algorithm JenniferDrinksIPA(n).

Determine the values of $P(n)$ and $C(n)$.

4.60 Elisa Kazan loves to drink cider. During the weekend, Elisa goes to the pub and runs the following recursive algorithm, which takes as input an integer $n \geq 0$:

```
Algorithm ElisaDrinksCider(n):

    if n = 0
    then order Fibonachos
    else if n is even
        then ElisaDrinksCider(n/2);
             drink n^2/2 pints of cider;
             ElisaDrinksCider(n/2)
        else for i = 1 to 4
            do ElisaDrinksCider((n − 1)/2);
               drink (n − 1)/2 pints of cider
            endfor;
            drink 1 pint of cider
        endif
    endif
```

For $n \geq 0$, let $C(n)$ be the number of pints of cider that Elisa drinks when running algorithm ElisaDrinksCider(n). Determine the value of $C(n)$.

4.61 Elisa Kazan loves to drink cider. After a week of bossing the Vice-Presidents around, Elisa goes to the pub and runs the following recursive algorithm, which takes as input an integer $n \geq 0$:

```
Algorithm ElisaGoesToThePub(n):

    if n = 0
    then drink one bottle of cider
    else for k = 0 to n − 1
        do ElisaGoesToThePub(k);
           drink one bottle of cider
        endfor
    endif
```

For $n \geq 0$, let $C(n)$ be the number of bottles of cider that Elisa drinks when running algorithm ElisaGoesToThePub(n).

Prove that for every integer $n \geq 1$,

$$C(n) = 3 \cdot 2^{n-1} - 1.$$

Hint: $1 + 2 + 2^2 + 2^3 + \cdots + 2^{n-2} = 2^{n-1} - 1$.

4.62 Elisa Kazan loves to drink cider. On Saturday night, Elisa goes to her neighborhood pub and runs the following recursive algorithm, which takes as input an integer $n \geq 1$:

```
Algorithm ElisaDrinksCider(n):

    if n = 1
    then drink one pint of cider
    else if n is even
        then ElisaDrinksCider(n/2);
             drink one pint of cider;
             ElisaDrinksCider(n/2)
        else drink one pint of cider;
             ElisaDrinksCider(n − 1);
             drink one pint of cider
        endif
    endif
```

For any integer $n \geq 1$, let $P(n)$ be the number of pints of cider that Elisa drinks when running algorithm ElisaDrinksCider(n). Determine the value of $P(n)$.

4.63 Let $n \geq 2$ be an integer and consider a sequence $s_1, s_2, \ldots, s_n$ of n pairwise distinct numbers. The following algorithm computes the smallest and largest elements in this sequence:

```
Algorithm MinMax(s_1, s_2, ..., s_n):

    min = s_1;
    max = s_1;
    for i = 2 to n
    do if s_i < min          (1)
       then min = s_i
       endif;
       if s_i > max          (2)
       then max = s_i
       endif
    endwhile;
    return (min, max)
```

This algorithm makes comparisons between input elements in lines (1) and (2). Determine the total number of comparisons as a function of n.

4.64 Let $n \geq 2$ be a power of 2 and consider a sequence S of n pairwise distinct numbers. The following algorithm computes the smallest and largest elements in this sequence:

```
Algorithm FastMinMax(S, n):

    if n = 2
    then let x and y be the two elements in S;
        if x < y          (1)
        then min = x;
             max = y
        else min = y;
             max = x
        endif
    else divide S into two subsequences S_1 and S_2, both of size n/2;
        (min_1, max_1) = FastMinMax(S_1, n/2);
        (min_2, max_2) = FastMinMax(S_2, n/2);
        if min_1 < min_2          (2)
        then min = min_1
        else min = min_2
        endif;
        if max_1 < max_2          (3)
        then max = max_2
        else max = max_1
        endif
    endif;
    return (min, max)
```

This algorithm makes comparisons between input elements in lines (1), (2), and (3). Let $C(n)$ be the total number of comparisons made by algorithm FastMinMax on an input sequence of length n.

- Derive a recurrence relation for $C(n)$.
- Use this recurrence relation to prove that $C(n) = \frac{3}{2}n - 2$ for each $n \geq 2$ that is a power of 2.

4.65 Consider the following recursive algorithm, which takes as input a sequence $(a_1, a_2, \ldots, a_n)$ of length n, where $n \geq 1$:

```
Algorithm MYSTERY(a_1, a_2, ..., a_n):

    if n = 1
    then return the sequence (a_1)
    else (b_1, b_2, ..., b_{n-1}) = MYSTERY(a_1, a_2, ..., a_{n-1});
        return the sequence (a_n, b_1, b_2, ..., b_{n-1})
    endif
```

- Express the output of algorithm MYSTERY$(a_1, a_2, \ldots, a_n)$ in terms of the input sequence $(a_1, a_2, \ldots, a_n)$.

4.66 Consider the following recursive algorithm, which takes as input a sequence $(a_1, a_2, \ldots, a_n)$ of n numbers, where n is a power of two, i.e., $n = 2^k$ for some integer $k \geq 0$:

```
Algorithm MYSTERY(a_1, a_2, ..., a_n):

    if n = 1
    then return a_1
    else for i = 1 to n/2
        do b_i = min(a_{2i-1}, a_{2i})          (*)
        endfor;
        MYSTERY(b_1, b_2, ..., b_{n/2})
    endif
```

- Express the output of algorithm MYSTERY$(a_1, a_2, \ldots, a_n)$ in terms of the input sequence $(a_1, a_2, \ldots, a_n)$.
- For any integer $n \geq 1$ that is a power of two, let $T(n)$ be the total number of times that line $(*)$ is executed when running algorithm MYSTERY$(a_1, a_2, \ldots, a_n)$. Derive a recurrence for $T(n)$ and use it to prove that for any integer $n \geq 1$ that is a power of two,

$$T(n) = n - 1.$$

4.67 Let k be a positive integer and let $n = 2^k$. You are given an $n \times n$ board B_n, all of whose (square) cells are white, except for one, which is black. (The left part of the figure below gives an example where $k = 3$ and $n = 8$.)

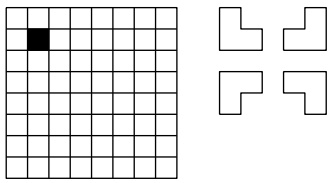

A *tromino* is an L-shaped object consisting of three 1×1 cells. Each tromino can appear in four different orientations; see the right part of the figure below.

A *tiling* of the board B_n is a placement of trominoes on the board such that

- the trominoes cover exactly all white cells (thus, the black cell is not covered by any tromino) and
- no two trominoes overlap.

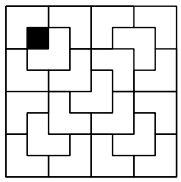

Here is a tiling of the board given above:

Describe a recursive algorithm that

- takes as input a board B_n having exactly one black cell (which can be anywhere on the board) and
- returns a tiling of this board.

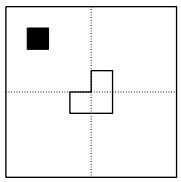

Hint: Look at the following figure:

4.68 Let $n \geq 1$ be an integer and consider a set S consisting of n points in $\mathbb{R}^2$. Each point p of S is given by its x- and y-coordinates p_x and p_y, respectively. We assume that no two points of S have the same x-coordinate and no two points of S have the same y-coordinate.

A point p of S is called *maximal* in S if there is no point in S that is to the north-east of p, i.e.,

$$\{q \in S : q_x > p_x \text{ and } q_y > p_y\} = \emptyset.$$

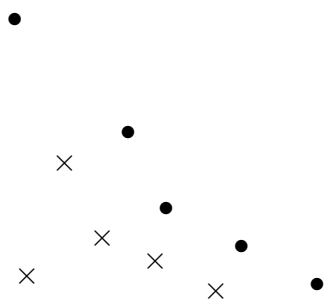

The figure below shows an example, in which the $\bullet$-points are maximal and the $\times$-points are not maximal. Observe that, in general, there is more than one maximal element in S.

Describe a recursive algorithm MaxElem that has the same structure as algorithm MergeSort in Section 4.6 and has the following specification:

Algorithm MaxElem(S, n)**:**
Input: A set S of n points in $\mathbb{R}^2$, in sorted order of their x-coordinates.
Output: All maximal elements of S, in sorted order of their x-coordinates.

The running time of your algorithm must be $O(n \log n)$.

4.69 The Hadamard matrices $H_0, H_1, H_2, \ldots$ are recursively defined as follows:

$$H_0 = (1)$$

and for $k \geq 1$,

$$H_k = \left(\begin{array}{c|c} H_{k-1} & H_{k-1} \\ \hline H_{k-1} & -H_{k-1} \end{array}\right).$$

Thus, H_0 is a 1×1 matrix whose only entry is 1,

$$H_1 = \begin{pmatrix} 1 & 1 \\ 1 & -1 \end{pmatrix},$$

and

$$H_2 = \begin{pmatrix} 1 & 1 & 1 & 1 \\ 1 & -1 & 1 & -1 \\ 1 & 1 & -1 & -1 \\ 1 & -1 & -1 & 1 \end{pmatrix}.$$

Observe that H_k has 2^k rows and 2^k columns.

If x is a column vector of length 2^k, then $H_k x$ is the column vector of length 2^k obtained by multiplying the matrix H_k with the vector x.

Describe a recursive algorithm MULT that has the following specification:

Algorithm MULT(k, x)**:**
Input: An integer $k \geq 0$ and a column vector x of length $n = 2^k$.
Output: The column vector $H_k x$ (having length n).

The running time $T(n)$ of your algorithm must be $O(n \log n)$.
Hint: The input only consists of k and x. The matrix H_k, which has n^2 entries, is not given as part of the input. Since you are aiming for an $O(n \log n)$–time algorithm, you cannot compute all entries of the matrix H_k.

4.70 Let $m \geq 1$ and $n \geq 1$ be integers and consider an $m \times n$ matrix A. The rows of this matrix are numbered $1, 2, \ldots, m$, and its columns are numbered $1, 2, \ldots, n$. Each entry of A stores one number and, for each row, all numbers in this row are pairwise distinct. For each $i = 1, 2, \ldots, m$, define

$g(i) =$ the position (i.e., column number) of the smallest number in row i.

We say that the matrix A is *awesome*, if

$$g(1) \leq g(2) \leq g(3) \leq \ldots \leq g(m).$$

In the matrix below, the smallest number in each row is in boldface. For this example, we have $m = 4$, $n = 10$, $g(1) = 3$, $g(2) = 3$, $g(3) = 5$, and $g(4) = 8$. Thus, this matrix is awesome.

$$A = \begin{pmatrix} 13 & 12 & \mathbf{5} & 8 & 6 & 9 & 15 & 20 & 19 & 7 \\ 3 & 4 & \mathbf{1} & 17 & 6 & 13 & 7 & 10 & 2 & 5 \\ 19 & 5 & 12 & 7 & \mathbf{2} & 4 & 11 & 13 & 6 & 3 \\ 7 & 4 & 17 & 10 & 5 & 14 & 12 & \mathbf{3} & 20 & 6 \end{pmatrix}.$$

From now on, we assume that the $m \times n$ matrix A is awesome.

- Let i be an integer with $1 \leq i \leq m$. Describe an algorithm that computes $g(i)$ in $O(n)$ time.
- Describe an algorithm that computes all values $g(1), g(2), \ldots, g(m)$ in $O(mn)$ total time.

In the rest of this exercise, you will show that all values $g(1), g(2), \ldots, g(m)$ can be computed in $O(m + n \log m)$ total time.

- Assume that m is even and assume that you are given the values

  $$g(2), g(4), g(6), g(8), \ldots, g(m).$$

  Describe an algorithm that computes the values

  $$g(1), g(3), g(5), g(7), \ldots, g(m-1)$$

  in $O(m + n)$ total time.

- Assume that $m = 2^k$, i.e., m is a power of two. Describe a recursive algorithm FindRowMinima that has the following specification:

  Algorithm FindRowMinima(A, i)**:**
  Input: An $m \times n$ awesome matrix A and an integer i with $0 \leq i \leq k$.
  Output: The values $g\left(j \cdot m/2^i\right)$ for $j = 1, 2, 3, \ldots, 2^i$.

  For each i with $0 \leq i \leq k$, let $T(i)$ denote the running time of algorithm FindRowMinima(A, i). The running time of your algorithm must satisfy the recurrence

  $$\begin{aligned} T(0) &= O(n), \\ T(i) &= T(i-1) + O\left(2^i + n\right), \text{ if } 1 \leq i \leq k. \end{aligned}$$

- Assume again that $m = 2^k$. Prove that all values $g(1), g(2), \ldots, g(m)$ can be computed in $O(m + n \log m)$ total time.

  Hint: $1 + 2 + 2^2 + 2^3 + \cdots + 2^k \leq 2m$.

4.71 Prove, for example by induction, that for $n \geq 1$,

$$1 + 2 + 3 + \cdots + n = \frac{n(n+1)}{2},$$

and

$$1^2 + 2^2 + 3^2 + \cdots + n^2 = \frac{n(n+1)(2n+1)}{6}.$$

4.72 Assume you remember that

$$1^2 + 2^2 + 3^2 + \cdots + n^2$$

is equal to a polynomial of degree three, i.e.,

$$1^2 + 2^2 + 3^2 + \cdots + n^2 = An^3 + Bn^2 + Cn + D,$$

but you have forgotten the values of A, B, C, and D. How can you determine these four values?

4.73 In Section 4.8.3, we have shown that

$$\sum_{k=2}^{n-2} (k-1)(n-k-1) = \binom{n-1}{3}.$$

Use Exercise 4.71 to give an alternative proof.

4.74 In Section 4.8.4, we have used the fact that

$$\sum_{k=1}^{n-1} k = \binom{n}{2},$$

which follows from Theorem 2.2.10. Give an alternative proof that uses the approach that we used to prove the identity in (4.17).

4.75 In Section 4.8.4, we have shown that

$$\sum_{k=3}^{n-1} \binom{k}{3} = \binom{n}{4}.$$

Use induction and Pascal's Identity (see Theorem 3.7.2) to give an alternative proof.

4.76 Consider the numbers R_n that we defined in Section 4.8. The n points on the circle define $\binom{n}{2}$ line segments, one segment for each pair of points. Let X be the total number of intersections among these $\binom{n}{2}$ line segments.

- Prove that
$$R_n = 1 + \binom{n}{2} + X.$$
Hint: Start with only the circle and the n points. Then add the $\binom{n}{2}$ line segments one by one.

- Prove that
$$X = \binom{n}{4}.$$

4.77 For an integer $n \geq 1$, draw n straight lines, such that no two of them are parallel and no three of them intersect in one single point. These lines divide the plane into regions (some of which are bounded and some of which are unbounded). Denote the number of these regions by C_n.

Derive a recurrence relation for the numbers C_n and use it to prove that for $n \geq 1$,
$$C_n = 1 + \frac{n(n+1)}{2}.$$

4.78 Let $n \geq 1$ be an integer. Consider $2n$ straight lines $\ell_1, \ell'_1, \ldots, \ell_n, \ell'_n$ such that

- for each i with $1 \leq i \leq n$, ℓ_i and ℓ'_i are parallel,
- no two of the lines $\ell_1, \ldots, \ell_n$ are parallel,
- no two of the lines $\ell'_1, \ldots, \ell'_n$ are parallel,
- no three of the $2n$ lines intersect in one single point.

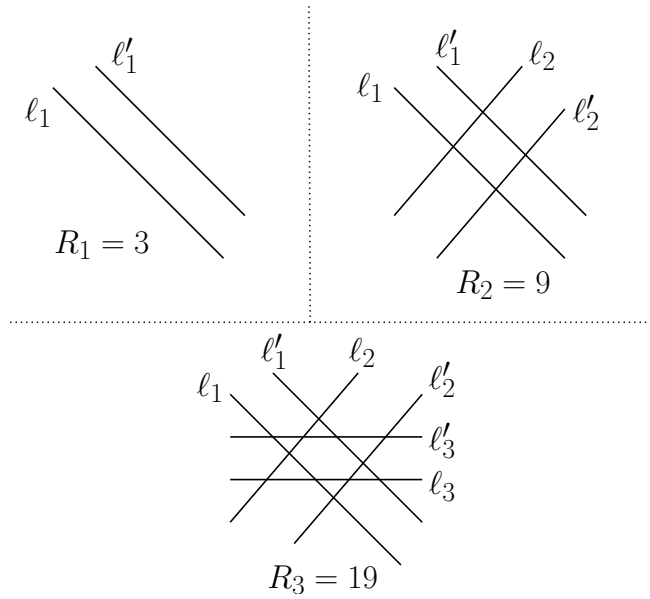

These lines divide the plane into regions (some of which are bounded and some of which are unbounded). Denote the number of these regions by R_n. From the figure below, you can see that $R_1 = 3$, $R_2 = 9$, and $R_3 = 19$.

- Derive a recurrence relation for the numbers R_n and use it to prove that $R_n = 2n^2 + 1$ for $n \geq 1$.

4.79 Let $m \geq 1$ and $n \geq 1$ be integers. Consider m horizontal lines and n non-horizontal lines such that

- no two of the non-horizontal lines are parallel,
- no three of the $m + n$ lines intersect in one single point.

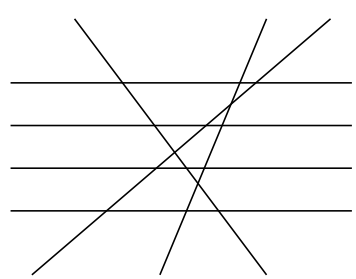

These lines divide the plane into regions (some of which are bounded and some of which are unbounded). Denote the number of these regions by $R_{m,n}$. From the figure below, you can see that $R_{4,3} = 23$.

- Derive a recurrence relation for the numbers $R_{m,n}$ and use it to prove that
$$R_{m,n} = 1 + m(n+1) + \binom{n+1}{2}.$$

4.80 A line is called *slanted* if it is neither horizontal nor vertical. Let $k \geq 1$, $m \geq 1$, and $n \geq 0$ be integers. Consider k horizontal lines, m vertical lines, and n slanted lines, such that

- no two of the slanted lines are parallel,
- no three of the $k + m + n$ lines intersect in one single point.

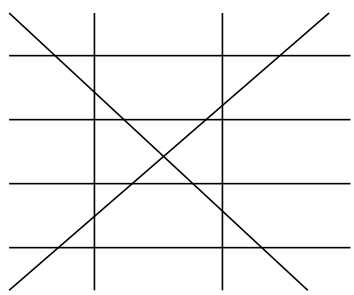

These lines divide the plane into regions (some of which are bounded and some of which are unbounded). Denote the number of these regions by $R_{k,m,n}$. From the figure below, you can see that $R_{4,2,2} = 30$.

- Prove that
$$R_{k,m,0} = (k+1)(m+1).$$
- Derive a recurrence relation for the numbers $R_{k,m,n}$ and use it to prove that
$$R_{k,m,n} = (k+1)(m+1) + (k+m)n + \binom{n+1}{2}.$$

4.81 The sequence $SF_0, SF_1, SF_2, \ldots$ of *snowflakes* is recursively defined in the following way:

- The snowflake SF_0 is an equilateral triangle with edges of length 1.
- For any integer $n \geq 1$, the snowflake SF_n is obtained by taking the snowflake SF_{n-1} and doing the following for each of its edges:

- Divide this edge into three edges of equal length.
- Draw an equilateral triangle that has the middle edge from the previous step as its base, and that is outside of SF_{n-1}.
- Remove the edge that is the base of the equilateral triangle from the previous step.

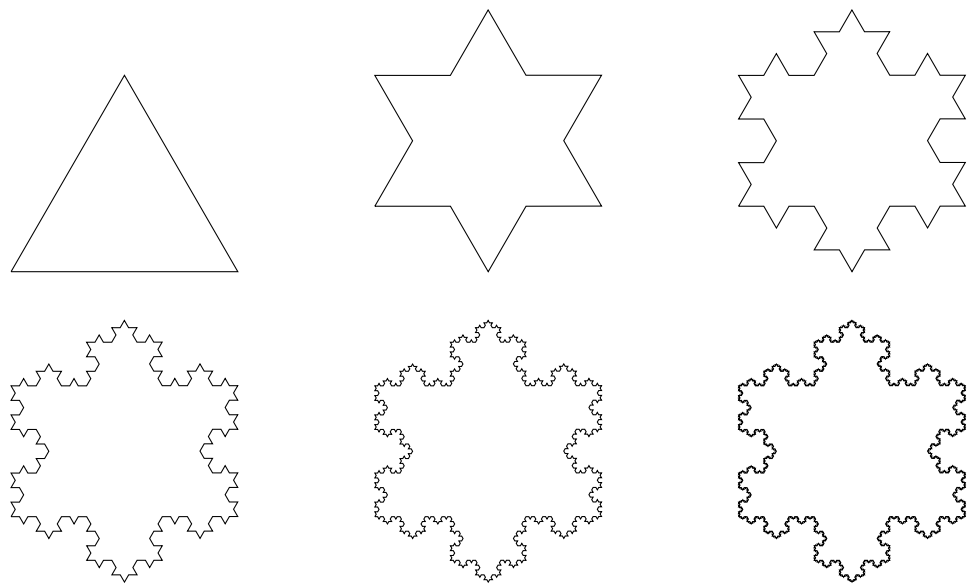

In the figure below, you see the snowflakes SF_0 up to SF_5.

- For any integer $n \geq 0$, let N_n be the total number of edges of SF_n. Determine the value of N_n, by deriving a recurrence relation and solving it.

- For any integer $n \geq 0$, let ℓ_n be the length of one single edge of SF_n. Determine the value of ℓ_n, by deriving a recurrence relation and solving it.

- For any integer $n \geq 0$, let L_n be the total length of all edges of SF_n. Prove that
$$L_n = 3 \cdot \left(\frac{4}{3}\right)^n.$$

- Let a_0 be the area of the triangle SF_0. For any integer $n \geq 1$, let a_n be the area of one single triangle that is added when constructing

SF_n from SF_{n-1}. Determine the value of a_n, by deriving a recurrence relation and solving it.

- For any integer $n \geq 1$, let A_n be the total area of all triangles that are added when constructing SF_n from SF_{n-1}. Prove that

$$A_n = \frac{3}{4} \cdot \left(\frac{4}{9}\right)^n \cdot a_0.$$

- Let $n \geq 0$ be an integer. Prove that the total area of SF_n is equal to

$$\frac{a_0}{5} \cdot \left(8 - 3 \cdot \left(\frac{4}{9}\right)^n\right).$$

Hint: For any real number $x \neq 1$,

$$\sum_{k=1}^{n} x^k = x \cdot \frac{1 - x^n}{1 - x}.$$

Chapter 5

Discrete Probability

We all have some intuitive understanding of the notions of "chance" and "probability". When buying a lottery ticket, we know that there is a chance of winning the jackpot, but we also know that this chance is very small. Before leaving home in the morning, we check the weather forecast and see that, with probability 80%, we get 15 centimetres of snow in Ottawa. In this chapter, we will give a formal definition of this notion of "probability". We start by presenting a surprising application of probability and random numbers.

5.1 Anonymous Broadcasting

Consider a group of n people $P_1, P_2, \ldots, P_n$, for some integer $n \geq 3$. One person in this group, say P_k, would like to broadcast, *anonymously*, a message to all other people in the group. That is, P_k wants to broadcast a message such that

- everybody in the group receives the message,
- nobody knows that the message was broadcast by P_k.

In other words, when P_i (with $i \neq k$) receives the message, she only knows that it was broadcast by one of $P_1, \ldots, P_{i-1}, P_{i+1}, \ldots, P_n$; she cannot determine who broadcast the message.

At first sight, it seems to be impossible to do this. In 1988, however, David Chaum published, in the Journal of Cryptology, a surprisingly simple

protocol that does achieve this. Chaum referred to the problem as the *Dining Cryptographers Problem*.

We will present and analyze the protocol for the case when $n = 3$. Thus, there are three people P_1, P_2, and P_3. We assume that exactly one of them broadcasts a message and refer to this person as the *broadcaster*. We also assume that the message is a bitstring. The broadcaster will announce the message one bit at a time.

The three people P_1, P_2, and P_3 sit at a table, in clockwise order of their indices. Let b be the current bit that the broadcaster wants to announce. The protocol for broadcasting this bit is as follows:

Step 1: Each person P_i generates a *random* bit b_i, for example, by flipping a coin. Thus, with 50% probability, $b_i = 0$ and with 50% probability, $b_i = 1$.

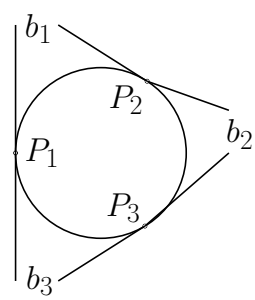

Step 2: Each person P_i shows the bit b_i to her clockwise neighbor.

At the end of this second step,

- P_1 knows b_1 and b_3, but not b_2,
- P_2 knows b_1 and b_2, but not b_3,
- P_3 knows b_2 and b_3, but not b_1.

Step 3: Each person P_i computes the sum s_i (modulo 2) of the bits that she knows. Thus,

- P_1 computes $s_1 = (b_1 + b_3) \bmod 2$,
- P_2 computes $s_2 = (b_1 + b_2) \bmod 2$,
- P_3 computes $s_3 = (b_2 + b_3) \bmod 2$.

Step 4: Each person P_i does the following:

- If P_i is not the broadcaster, she sets $t_i = s_i$.
- If P_i is the broadcaster, she sets $t_i = (s_i + b) \bmod 2$. Recall that b is the current bit that the broadcaster wants to announce. (Thus, if $b = 1$, then P_i "secretly" flips the bit s_i and stores the result in t_i.)

Step 5: Each person P_i shows her bit t_i to the other two people.

Step 6: Each person P_i computes the sum (modulo 2) of the three bits t_1, t_2, and t_3, i.e., the value $(t_1 + t_2 + t_3) \bmod 2$.

This concludes the description of the protocol for broadcasting one bit b. Observe that for any bit x, we have $(x + x) \bmod 2 = 0$. Therefore, the bit computed in the last step is equal to

$$\begin{aligned} t_1 + t_2 + t_3 &= s_1 + s_2 + s_3 + b \\ &= (b_1 + b_3) + (b_1 + b_2) + (b_2 + b_3) + b \\ &= (b_1 + b_1) + (b_2 + b_2) + (b_3 + b_3) + b \\ &= b, \end{aligned}$$

where all arithmetic is done modulo 2. In other words, the bit computed in the last step is equal to the bit that the broadcaster wants to announce. This shows that each person in the group receives this bit.

It remains to show that a non-broadcaster cannot determine who broadcast the bit. In the analysis below, we assume that

- $b = 1$, i.e., the broadcaster announces the bit 1,
- P_2 is not the broadcaster.

We have to show that P_2 cannot determine whether P_1 or P_3 is the broadcaster. Note that P_2 knows the values

$$b_1, b_2, t_1, t_2, t_3,$$

but does not know the bit b_3. We consider the cases when $b_1 = b_2$ and $b_1 \neq b_2$ separately.

Case 1: $b_1 = b_2$. This case has two subcases depending on the value of b_3.

Case 1.1: $b_3 = b_1$; thus, all three b-bits are equal.

- If P_1 is the broadcaster, then (all arithmetic is done modulo 2)

$$t_1 = s_1 + 1 = b_1 + b_3 + 1 = 1$$

and

$$t_3 = s_3 = b_2 + b_3 = 0.$$

- If P_3 is the broadcaster, then

$$t_1 = s_1 = b_1 + b_3 = 0$$

and

$$t_3 = s_3 + 1 = b_2 + b_3 + 1 = 1.$$

Thus, the broadcaster is the person whose t-bit is equal to 1.

Case 1.2: $b_3 \neq b_1$ and, thus, $b_3 \neq b_2$.

- If P_1 is the broadcaster, then

$$t_1 = s_1 + 1 = b_1 + b_3 + 1 = 0$$

and

$$t_3 = s_3 = b_2 + b_3 = 1.$$

- If P_3 is the broadcaster, then

$$t_1 = s_1 = b_1 + b_3 = 1$$

and

$$t_3 = s_3 + 1 = b_2 + b_3 + 1 = 0.$$

Thus, the broadcaster is the person whose t-bit is equal to 0.

Since P_2 knows b_1 and b_2, she knows when Case 1 occurs. Since P_2 does not know b_3, however, she cannot determine whether Case 1.1 or 1.2 occurs. As a result, P_2 cannot determine whether P_1 or P_3 is the broadcaster.

Case 2: $b_1 \neq b_2$. This case has two subcases depending on the value of b_3.

Case 2.1: $b_3 = b_1$ and, thus, $b_3 \neq b_2$.

- If P_1 is the broadcaster, then

$$t_1 = s_1 + 1 = b_1 + b_3 + 1 = 1$$

and

$$t_3 = s_3 = b_2 + b_3 = 1.$$

- If P_3 is the broadcaster, then

$$t_1 = s_1 = b_1 + b_3 = 0$$

and

$$t_3 = s_3 + 1 = b_2 + b_3 + 1 = 0.$$

Thus, t_1 is always equal to t_3, no matter whether P_1 or P_3 is the broadcaster.

Case 2.2: $b_3 \neq b_1$ and, thus, $b_3 = b_2$.

- If P_1 is the broadcaster, then

$$t_1 = s_1 + 1 = b_1 + b_3 + 1 = 0$$

and

$$t_3 = s_3 = b_2 + b_3 = 0.$$

- If P_3 is the broadcaster, then

$$t_1 = s_1 = b_1 + b_3 = 1$$

and

$$t_3 = s_3 + 1 = b_2 + b_3 + 1 = 1.$$

Thus, t_1 is always equal to t_3, no matter whether P_1 or P_3 is the broadcaster.

Since P_2 knows b_1 and b_2, she knows when Case 2 occurs. Since P_2 does not know b_3, however, she cannot determine whether Case 2.1 or 2.2 occurs. As in Case 1, P_2 cannot determine whether P_1 or P_3 is the broadcaster.

We conclude from Cases 1 and 2 that the broadcasting of the bit $b = 1$ is indeed anonymous. Now consider the case when the bit b to be announced is equal to 0. It follows from the protocol that in this case, there is no "secret bit flipping" done in Step 4 and all three people use the same rules to compute the s-values and the t-values. In this case, $t_1 = s_1$, $t_2 = s_2$, and

$t_3 = s_3$, and P_2 can determine the bit b_3. She cannot, however, determine whether P_1 or P_3 is the broadcaster.

To conclude this section, we remark that for each bit to be announced, the entire protocol must be followed. That is, in each round of the protocol, one bit is broadcast and each person P_i must flip a coin to determine the bit b_i that is used in this round. We also remark that the protocol works only if exactly one person is the broadcaster.

5.2 Probability Spaces

In this section, we give a formal definition of the notion of "probability" in terms of sets and functions.

Definition 5.2.1 A *sample space* S is a non-empty countable set. Each element of S is called an *outcome* and each subset of S is called an *event*.

In daily life, we express probabilities in terms of percentages. For example, the weather forecast may tell us that, with 80% probability, we will be getting a snowstorm today. In probability theory, probabilities are expressed in terms of numbers in the interval $[0, 1]$. A probability of 80% becomes a probability of 0.8.

Definition 5.2.2 Let S be a sample space. A *probability function* on S is a function $\Pr : S \to \mathbb{R}$ such that

- for all $\omega \in S$, $0 \leq \Pr(\omega) \leq 1$, and
- $\sum_{\omega \in S} \Pr(\omega) = 1$.

For any outcome ω in the sample space S, we will refer to $\Pr(\omega)$ as the probability that the outcome is equal to ω.

Definition 5.2.3 A *probability space* is a pair $(S, \Pr)$, where S is a sample space and $\Pr : S \to \mathbb{R}$ is a probability function on S.

A probability function $\Pr : S \to \mathbb{R}$ maps each element of the sample space S (i.e., each outcome) to a real number in the interval $[0, 1]$. It turns

out to be useful to extend this function so that it maps any event to a real number in $[0, 1]$. If A is an event (i.e., $A \subseteq S$), then we define

$$\Pr(A) = \sum_{\omega \in A} \Pr(\omega). \tag{5.1}$$

We will refer to $\Pr(A)$ as the probability that the event A occurs.

Note that since $S \subseteq S$, the entire sample space S is an event and

$$\Pr(S) = \sum_{\omega \in S} \Pr(\omega) = 1,$$

where the last equality follows from the second condition in Definition 5.2.2.

5.2.1 Examples

Flipping a coin: Assume we flip a coin. Since there are two possible outcomes (the coin comes up either *heads* (H) or *tails* (T)), the sample space is the set $S = \{H, T\}$. If the coin is *fair*, i.e., the probabilities of H and T are equal, then the probability function $\Pr : S \to \mathbb{R}$ is given by

$$\begin{aligned} \Pr(H) &= 1/2, \\ \Pr(T) &= 1/2. \end{aligned}$$

Observe that this function Pr satisfies the two conditions in Definition 5.2.2. Since this sample space has two elements, there are four events, one event for each subset. These events are

$$\emptyset, \{H\}, \{T\}, \{H, T\},$$

and it follows from (5.1) that

$$\begin{array}{rcccccc} \Pr(\emptyset) & = & 0, & & & & \\ \Pr(\{H\}) & = & \Pr(H) & = & 1/2, & & \\ \Pr(\{T\}) & = & \Pr(T) & = & 1/2, & & \\ \Pr(\{H, T\}) & = & \Pr(H) + \Pr(T) & = & 1/2 + 1/2 & = & 1. \end{array}$$

Flipping a coin twice: If we flip a fair coin twice, then there are four possible outcomes, and the sample space becomes $S = \{HH, HT, TH, TT\}$. For example, HT indicates that the first flip resulted in heads, whereas the

second flip resulted in tails. In this case, the probability function $\Pr : S \to \mathbb{R}$ is given by

$$\Pr(HH) = \Pr(HT) = \Pr(TH) = \Pr(TT) = 1/4.$$

Observe again that this function Pr satisfies the two conditions in Definition 5.2.2. Since the sample space consists of 4 elements, the number of events is equal to $2^4 = 16$. For example, $A = \{HT, TH\}$ is an event and it follows from (5.1) that

$$\Pr(A) = \Pr(HT) + \Pr(TH) = 1/4 + 1/4 = 1/2.$$

In words, when flipping a fair coin twice, the probability that we see one heads and one tails (without specifying the order) is equal to 1/2.

Rolling a die twice: If we roll a fair die, then there are six possible outcomes (1, 2, 3, 4, 5, and 6), each one occurring with probability 1/6. If we roll this die twice, we obtain the sample space

$$S = \{(i, j) : 1 \leq i \leq 6, 1 \leq j \leq 6\},$$

where i is the result of the first roll and j is the result of the second roll. Note that $|S| = 6 \times 6 = 36$. Since the die is fair, each outcome has the same probability. Therefore, in order to satisfy the two conditions in Definition 5.2.2, we must have

$$\Pr(i, j) = 1/36$$

for each outcome (i, j) in S.

If we are interested in the sum of the results of the two rolls, then we define the event

$$A_k = \text{“the sum of the results of the two rolls is equal to } k\text{”},$$

which, using the notation of sets, is the same as

$$A_k = \{(i, j) \in S : i + j = k\}.$$

Consider, for example, the case when $k = 4$. There are three possible outcomes of two rolls that result in a sum of 4. These outcomes are $(1, 3)$, $(2, 2)$, and $(3, 1)$. Thus, the event A_4 is equal to

$$A_4 = \{(1, 3), (2, 2), (3, 1)\}. \tag{5.2}$$

In the matrix below, the leftmost column indicates the result of the first roll, the top row indicates the result of the second roll, and each entry is the sum of the results of the two corresponding rolls.

	1	2	3	4	5	6
1	2	3	4	5	6	7
2	3	4	5	6	7	8
3	4	5	6	7	8	9
4	5	6	7	8	9	10
5	6	7	8	9	10	11
6	7	8	9	10	11	12

As can be seen from this matrix, the event A_k is non-empty only if $k \in \{2, 3, \ldots, 12\}$. For any other k, the event A_k is empty, which means that it can never occur.

It follows from (5.1) that

$$\Pr(A_k) = \sum_{(i,j)\in A_k} \Pr(i,j) = \sum_{(i,j)\in A_k} 1/36 = |A_k|/36.$$

For example, the number 4 occurs three times in the matrix and, therefore, the event A_4 has size three. Observe that we have already seen this in (5.2). It follows that

$$\Pr(A_4) = |A_4|/36 = 3/36 = 1/12.$$

In a similar way, we see that

$$\begin{aligned}
\Pr(A_2) &= 1/36, \\
\Pr(A_3) &= 2/36 &&= 1/18, \\
\Pr(A_4) &= 3/36 &&= 1/12, \\
\Pr(A_5) &= 4/36 &&= 1/9, \\
\Pr(A_6) &= 5/36, \\
\Pr(A_7) &= 6/36 &&= 1/6, \\
\Pr(A_8) &= 5/36, \\
\Pr(A_9) &= 4/36 &&= 1/9, \\
\Pr(A_{10}) &= 3/36 &&= 1/12, \\
\Pr(A_{11}) &= 2/36 &&= 1/18, \\
\Pr(A_{12}) &= 1/36.
\end{aligned}$$

A sample space is not necessarily uniquely defined. In the last example, where we were interested in the sum of the results of two rolls of a die, we could also have taken the sample space to be the set

$$S' = \{2, 3, 4, 5, 6, 7, 8, 9, 10, 11, 12\}.$$

The probability function $\Pr'$ corresponding to this sample space S' is given by

$$\Pr'(k) = \Pr(A_k),$$

because $\Pr'(k)$ is the probability that we get the outcome k in the sample space S', which is the same as the probability that event A_k occurs in the sample space S. You should verify that this function $\Pr'$ satisfies the two conditions in Definition 5.2.2 and, thus, is a valid probability function on S'.

5.3 Basic Rules of Probability

In this section, we prove some basic properties of probability functions. As we will see, all these properties follow from Definition 5.2.2. Throughout this section, $(S, \Pr)$ is a probability space.

Recall that an event is a subset of the sample space S. In particular, the empty set $\emptyset$ is an event. Intuitively, $\Pr(\emptyset)$ must be zero, because it is the probability that there is no outcome, which can never occur. The following lemma states that this is indeed the case.

Lemma 5.3.1 $\Pr(\emptyset) = 0$.

Proof. By (5.1), we have

$$\Pr(\emptyset) = \sum_{\omega \in \emptyset} \Pr(\omega).$$

Since there are zero terms in this summation, its value is equal to zero. ∎

We say that two events A and B are *disjoint*, if $A \cap B = \emptyset$. A sequence $A_1, A_2, \ldots, A_n$ of events is *pairwise disjoint*, if any pair in this sequence is disjoint. The following lemma is similar to the Sum Rule of Section 3.4.

Lemma 5.3.2 *If $A_1, A_2, \ldots, A_n$ is a sequence of pairwise disjoint events, then*

$$\Pr(A_1 \cup A_2 \cup \cdots \cup A_n) = \sum_{i=1}^{n} \Pr(A_i).$$

Proof. Let $A = A_1 \cup A_2 \cup \cdots \cup A_n$. Using (5.1), we have

$$\begin{aligned} \Pr(A) &= \sum_{\omega \in A} \Pr(\omega) \\ &= \sum_{i=1}^{n} \sum_{\omega \in A_i} \Pr(\omega) \\ &= \sum_{i=1}^{n} \Pr(A_i). \end{aligned}$$

∎

To give an example, assume we roll a fair die twice. What is the probability that the sum of the two results is even? If you look at the matrix in Section 5.2, then you see that there are 18 entries, out of 36, that are even. Therefore, the probability of having an even sum is equal to $18/36 = 1/2$. Below we will give a different way to determine this probability.

The sample space is the set

$$S = \{(i, j) : 1 \leq i \leq 6, 1 \leq j \leq 6\},$$

where i is the result of the first roll and j is the result of the second roll. Each element of S has the same probability $1/36$ of being an outcome of rolling the die twice.

The event we are interested in is

$$A = \{(i, j) \in S : \ i + j \text{ is even}\}.$$

Observe that $i + j$ is even if and only if both i and j are even or both i and j are odd. Therefore, we split the event A into two disjoint events

$$A_1 = \{(i, j) \in S : \ \text{both } i \text{ and } j \text{ are even}\}$$

and

$$A_2 = \{(i, j) \in S : \ \text{both } i \text{ and } j \text{ are odd}\}.$$

By Lemma 5.3.2, we have

$$\Pr(A) = \Pr(A_1) + \Pr(A_2).$$

The set A_1 has $3 \cdot 3 = 9$ elements, because there are 3 choices for i and 3 choices for j. Similarly, the set A_2 has 9 elements. It follows that

$$\Pr(A) = \Pr(A_1) + \Pr(A_2) = 9/36 + 9/36 = 1/2.$$

In the next lemma, we relate the probability that an event occurs to the probability that the event does not occur. If A is an event, then $\overline{A}$ denotes its *complement*, i.e., $\overline{A} = S \setminus A$. Intuitively, the sum of $\Pr(A)$ and $\Pr\left(\overline{A}\right)$ must be equal to one, because the event A either occurs or does not occur. The following lemma states that this is indeed the case. Observe that this is similar to the Complement Rule of Section 3.3.

Lemma 5.3.3 *For any event A,*

$$\Pr(A) = 1 - \Pr\left(\overline{A}\right).$$

Proof. Since A and $\overline{A}$ are disjoint and $S = A \cup \overline{A}$, it follows from Lemma 5.3.2 that

$$\Pr(S) = \Pr\left(A \cup \overline{A}\right) = \Pr(A) + \Pr\left(\overline{A}\right).$$

We have seen in Section 5.2 that $\Pr(S) = 1$. ∎

Consider again the sample space that we saw after Lemma 5.3.2. We showed that, when rolling a fair die twice, we get an even sum with probability 1/2. It follows from Lemma 5.3.3 that we get an odd sum with probability $1 - 1/2 = 1/2$.

The next lemma is similar to the Principle of Inclusion and Exclusion that we have seen in Section 3.5.

Lemma 5.3.4 *If A and B are events, then*

$$\Pr(A \cup B) = \Pr(A) + \Pr(B) - \Pr(A \cap B).$$

Proof. Since $B \setminus A$ and $A \cap B$ are disjoint and $B = (B \setminus A) \cup (A \cap B)$, it follows from Lemma 5.3.2 that

$$\Pr(B) = \Pr(B \setminus A) + \Pr(A \cap B).$$

Next observe that A and $B \setminus A$ are disjoint. Since $A \cup B = A \cup (B \setminus A)$, we again apply Lemma 5.3.2 and obtain

$$\Pr(A \cup B) = \Pr(A) + \Pr(B \setminus A).$$

By combining these two equations, we obtain the claim in the lemma. ∎

To give an example, assume we choose a number x in the sample space $S = \{1, 2, \ldots, 1000\}$, such that each element has the same probability $1/1000$ of being chosen. What is the probability that x is divisible by 2 or 3? Consider the events

$$A = \{i \in S : \ i \text{ is divisible by } 2\}$$

and

$$B = \{i \in S : \ i \text{ is divisible by } 3\}.$$

Then we want to determine $\Pr(A \cup B)$, which, by Lemma 5.3.4, is equal to

$$\Pr(A \cup B) = \Pr(A) + \Pr(B) - \Pr(A \cap B).$$

Since there are $\lfloor 1000/2 \rfloor = 500$ even numbers in S, we have

$$\Pr(A) = 500/1000.$$

Since there are $\lfloor 1000/3 \rfloor = 333$ elements in S that are divisible by 3, we have

$$\Pr(B) = 333/1000.$$

Observe that i belongs to $A \cap B$ if and only if i is divisible by 6, i.e.,

$$A \cap B = \{i \in S : \ i \text{ is divisible by } 6\}.$$

Since there are $\lfloor 1000/6 \rfloor = 166$ elements in S that are divisible by 6, we have

$$\Pr(A \cap B) = 166/1000.$$

We conclude that

$$\begin{aligned} \Pr(A \cup B) &= \Pr(A) + \Pr(B) - \Pr(A \cap B) \\ &= 500/1000 + 333/1000 - 166/1000 \\ &= 667/1000. \end{aligned}$$

Lemma 5.3.5 (Union Bound) *For any integer $n \geq 1$, if $A_1, A_2, \ldots, A_n$ is a sequence of events, then*

$$\Pr(A_1 \cup A_2 \cup \cdots \cup A_n) \leq \sum_{i=1}^{n} \Pr(A_i).$$

Proof. The proof is by induction on n. If $n = 1$, we have equality and, thus, the claim obviously holds. Let $n \geq 2$ and assume the claim is true for $n - 1$, i.e., assume that

$$\Pr(A_1 \cup A_2 \cup \cdots \cup A_{n-1}) \leq \sum_{i=1}^{n-1} \Pr(A_i).$$

Let $B = A_1 \cup A_2 \cup \cdots \cup A_{n-1}$. Then it follows from Lemma 5.3.4 that

$$\Pr(B \cup A_n) = \Pr(B) + \Pr(A_n) - \Pr(B \cap A_n) \leq \Pr(B) + \Pr(A_n),$$

because $\Pr(B \cap A_n) \geq 0$ (this follows from the first condition in Definition 5.2.2). Since we assumed that

$$\Pr(B) \leq \sum_{i=1}^{n-1} \Pr(A_i),$$

it follows that

$$\begin{aligned}
\Pr(A_1 \cup A_2 \cup \cdots \cup A_n) &= \Pr(B \cup A_n) \\
&\leq \Pr(B) + \Pr(A_n) \\
&\leq \sum_{i=1}^{n-1} \Pr(A_i) + \Pr(A_n) \\
&= \sum_{i=1}^{n} \Pr(A_i).
\end{aligned}$$

∎

Lemma 5.3.6 *If A and B are events with $A \subseteq B$, then*

$$\Pr(A) \leq \Pr(B).$$

Proof. Using (5.1) and the fact that $\Pr(\omega) \geq 0$ for each ω in S, we have

$$\begin{aligned} \Pr(A) &= \sum_{\omega \in A} \Pr(\omega) \\ &\leq \sum_{\omega \in B} \Pr(\omega) \\ &= \Pr(B). \end{aligned}$$

∎

5.4 Uniform Probability Spaces

In this section, we consider finite sample spaces S in which each outcome has the same probability. Since, by Definition 5.2.2, all probabilities add up to one, the probability of each outcome must be equal to $1/|S|$.

Definition 5.4.1 A *uniform probability space* is a pair $(S, \Pr)$, where S is a finite sample space and the probability function $\Pr : S \to \mathbb{R}$ satisfies

$$\Pr(\omega) = \frac{1}{|S|},$$

for each outcome ω in S.

The probability spaces that we have seen in Section 5.2.1 are all uniform, except the space $(S', \Pr')$ that we saw at the end of that section.

To give another example, when playing Lotto 6/49, you choose a 6-element subset of the set $A = \{1, 2, \ldots, 49\}$. Twice a week, the Ontario Lottery and Gaming Corporation (OLG) draws the six "winning numbers" uniformly at random from A. If your numbers are equal to those drawn by OLG, then you can withdraw from this course and spend the rest of your life on the beach. Most people find it silly to choose the subset $\{1, 2, 3, 4, 5, 6\}$. They think that it is better to choose, for example, the subset $\{2, 5, 16, 36, 41, 43\}$. Is this true?

For this example, the sample space is the set S consisting of all 6-element subsets of A. Since S has size $\binom{49}{6}$ and the subset drawn by OLG is uniform, each outcome (i.e., each 6-element subset of S) has a probability of

$$\frac{1}{\binom{49}{6}} = \frac{1}{13,983,816} \approx 0.000000072.$$

In particular, both $\{1, 2, 3, 4, 5, 6\}$ and $\{2, 5, 16, 36, 41, 43\}$ have the *same* probability of being the winning numbers. (Still, the latter subset was drawn by OLG on February 8, 2014.)

The lemma below states that in a uniform probability space $(S, \Pr)$, the probability of an event A is the ratio of the size of A and the size of S.

Lemma 5.4.2 *If $(S, \Pr)$ is a uniform probability space and A is an event, then*

$$\Pr(A) = \frac{|A|}{|S|}.$$

Proof. By using (5.1) and Definition 5.4.1, we get

$$\Pr(A) = \sum_{\omega \in A} \Pr(\omega) = \sum_{\omega \in A} \frac{1}{|S|} = \frac{1}{|S|} \sum_{\omega \in A} 1 = \frac{|A|}{|S|}.$$

∎

5.4.1 The Probability of Getting a Full House

In a standard deck of 52 cards, each card has a *suit* and a *rank*. There are four suits (spades ♠, hearts ♡, clubs ♣, and diamonds ♢), and 13 ranks (Ace, $2, 3, 4, 5, 6, 7, 8, 9, 10$, Jack, Queen, and King).

A hand of five cards is called a *full house*, if three of the cards are of the same rank and the other two cards are also of the same (but necessarily different) rank. For example, the hand

$$7\spadesuit, 7\heartsuit, 7\diamondsuit, Q\spadesuit, Q\clubsuit$$

is a full house, because it consists of three sevens and two Queens.

Assume we get a uniformly random hand of five cards. What is the probability that this hand is a full house? To answer this question, first observe that a hand of five cards is a *subset* of the set of all 52 cards. Thus, the sample space is the set S consisting of all 5-element subsets of the set of 52 cards and, therefore,

$$|S| = \binom{52}{5} = 2,598,960.$$

Each hand of five cards has a probability of $1/|S|$ of being chosen.

Since we are interested in the probability of a random hand being a full house, we define the event A to be the set of all elements in S that are full houses. By Lemma 5.4.2, we have

$$\Pr(A) = \frac{|A|}{|S|}.$$

Thus, to determine $\Pr(A)$, it remains to determine the size of the set A, i.e., the total number of full houses. For this, we will use the Product Rule of Section 3.1:

- The procedure is "choose a full house".
- First task: Choose the rank of the three cards in the full house. There are 13 ways to do this.
- Second task: Choose the suits of these three cards. There are $\binom{4}{3}$ ways to do this.
- Third task: Choose the rank of the other two cards in the full house. There are 12 ways to do this.
- Fourth task: Choose the suits of these two cards. There are $\binom{4}{2}$ ways to do this.

Thus, the number of full houses is equal to

$$|A| = 13 \cdot \binom{4}{3} \cdot 12 \cdot \binom{4}{2} = 3,744.$$

We conclude that the probability of getting a full house is equal to

$$\Pr(A) = \frac{|A|}{|S|} = \frac{3,744}{2,598,960} \approx 0.00144.$$

5.5 The Birthday Paradox

Let $n \geq 2$ be an integer and consider a group of n people. In this section, we will determine the probability p_n that at least two of them have the same birthday. We will ignore leap years, so that there are 365 days in one year.

Below, we will show that $p_2 = 1/365$. If $n \geq 366$, then it follows from the Pigeonhole Principle (see Section 3.10) that there must be at least two people with the same birthday and, therefore, $p_n = 1$. Intuitively, if n increases from 2 to 365, the value of p_n increases as well. What is the value of n such that p_n is larger than $1/2$ for the first time? That is, what is the value of n for which $p_{n-1} \leq 1/2 < p_n$? In this section, we will see that this question can be answered using simple counting techniques that we have seen in Chapter 3.

We denote the people by $P_1, P_2, \ldots, P_n$, we denote the number of days in one year by d, and we number the days in one year as $1, 2, \ldots, d$. The sample space is the set

$$S_n = \{(b_1, b_2, \ldots, b_n) : b_i \in \{1, 2, \ldots, d\} \text{ for each } 1 \leq i \leq n\},$$

where b_i denotes the birthday of P_i. Note that

$$|S_n| = d^n.$$

We consider the uniform probability space: For each element $(b_1, b_2, \ldots, b_n)$ in S_n, we have

$$\Pr(b_1, b_2, \ldots, b_n) = \frac{1}{|S_n|} = \frac{1}{d^n}.$$

The event we are interested in is

$$A_n = \text{ “at least two of the numbers in } b_1, b_2, \ldots, b_n \text{ are equal”}.$$

Using the notation of sets, this is the same as

$$A_n = \{(b_1, b_2, \ldots, b_n) \in S_n : \ b_1, b_2, \ldots, b_n \text{ contains duplicates}\}.$$

The probability p_n that we introduced above is equal to

$$p_n = \Pr(A_n).$$

As mentioned above, the Pigeonhole Principle implies that $p_n = 1$ for $n > d$. Therefore, we assume from now on that $n \leq d$.

Let us start by determining p_2. Since we consider the uniform probability space, we have, by Lemma 5.4.2,

$$p_2 = \Pr(A_2) = \frac{|A_2|}{|S_2|}.$$

We know already that $|S_2| = d^2$. The event A_2 is equal to

$$A_2 = \{(1,1),(2,2),\ldots,(d,d)\}.$$

Thus, $|A_2| = d$ and we obtain

$$p_2 = \frac{|A_2|}{|S_2|} = \frac{d}{d^2} = \frac{1}{d}.$$

To determine p_n for larger values of n, it is easier to determine the probability of the complement $\overline{A}_n$. The latter probability, together with Lemma 5.3.3, will give us the value of p_n. Note that

$$\overline{A}_n = \{(b_1,b_2,\ldots,b_n) \in S_n : \ b_1,b_2,\ldots,b_n \text{ are pairwise distinct}\}.$$

In words, $\overline{A}_n$ is the set of all ordered sequences consisting of n pairwise distinct elements of $\{1,2,\ldots,d\}$. In Section 3.6, see (3.1), we have seen that

$$|\overline{A}_n| = \frac{d!}{(d-n)!}.$$

We conclude that, for any n with $2 \le n \le d$,

$$\begin{aligned} p_n &= \Pr(A_n) \\ &= 1 - \Pr\left(\overline{A}_n\right) \\ &= 1 - \frac{|\overline{A}_n|}{|S_n|} \\ &= 1 - \frac{d!}{(d-n)!d^n}. \end{aligned}$$

By taking $d = 365$, we get $p_{22} = 0.476$ and $p_{23} = 0.507$. Thus, in a random group of 23 people[1], the probability that at least two of them have the same birthday is more than 50%. Most people are very surprised when they see this for the first time, because our intuition says that a much larger group is needed to have a probability of more than 50%. The values p_n approach 1 pretty fast. For example, $p_{40} = 0.891$ and $p_{100} = 0.9999997$.

[1] two soccer teams plus the referee

5.5.1 Throwing Balls into Boxes

When we derived the expression for p_n, we did not use the fact that the value of d is equal to 365. In other words, the expression is valid for any value of d. For general values of d, we can interpret the birthday problem in the following way: Consider d boxes $B_1, B_2, \ldots, B_d$, where d is a large integer. Assume that we throw n balls into these boxes so that each ball lands in a uniformly random box. Then p_n is the probability that there is at least one box that contains more than one ball. Since it is not easy to see how the expression

$$p_n = 1 - \frac{d!}{(d-n)!d^n}$$

depends on n, we will approximate it by a simpler expression. For this, we will use the inequality

$$1 - x \leq e^{-x}, \tag{5.3}$$

which is valid for any real number x. If x is close to zero, then the inequality is very accurate. The easiest way to prove this inequality is by showing that the minimum of the function $f(x) = x + e^{-x}$ is equal to $f(0) = 1$, using techniques from calculus.

If we define $q_n = 1 - p_n$, then we have

$$q_n = \frac{d!}{(d-n)!d^n}.$$

Using (5.3), we get

$$\begin{aligned}
q_n &= \frac{d}{d} \cdot \frac{d-1}{d} \cdot \frac{d-2}{d} \cdot \frac{d-3}{d} \cdots \frac{d-(n-1)}{d} \\
&= \frac{d-1}{d} \cdot \frac{d-2}{d} \cdot \frac{d-3}{d} \cdots \frac{d-(n-1)}{d} \\
&= (1-1/d) \cdot (1-2/d) \cdot (1-3/d) \cdots (1-(n-1)/d) \\
&\leq e^{-1/d} \cdot e^{-2/d} \cdot e^{-3/d} \cdots e^{-(n-1)/d} \\
&= e^{-(1+2+3+\cdots+(n-1))/d}.
\end{aligned}$$

Using the equality

$$1 + 2 + 3 + \cdots + (n-1) = n(n-1)/2,$$

see Theorem 2.2.10, we thus get

$$q_n \leq e^{-n(n-1)/(2d)},$$

and therefore,

$$p_n = 1 - q_n \geq 1 - e^{-n(n-1)/(2d)}.$$

If n is large, then $n(n-1)/(2d)$ is very close to $n^2/(2d)$ and, thus,

$$p_n \gtrsim 1 - e^{-n^2/(2d)}.$$

If we take $n = \sqrt{2d}$, then we get

$$p_n \gtrsim 1 - e^{-1} \approx 0.632.$$

Thus, for large values of d, if we throw $\sqrt{2d}$ balls into d boxes, then with probability (approximately) at least $1 - 1/e$, there is a box that contains more than one ball.

5.

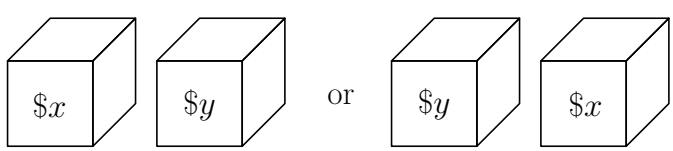

6 The Big Box Problem

Keith chooses two distinct elements x and y, with $x < y$, from the set $A = \{0, 1, 2, \ldots, 100\}$; he does *not* show these two numbers to us. He takes two identical boxes, and puts x dollars in one box and y dollars in the other box. Then Keith closes the two boxes, shuffles them, and puts them on a table. At this moment, we can see the two boxes, they look identical to us, and the only information we have is that they contain different amounts of money, where each amount is an element of the set A.

We will refer to the box containing x dollars as the *small box* and to the box containing y dollars as the *big box*. Our goal is to find the big box. We are allowed to do the following:

1. We can choose one of the two boxes, open it, and determine how much money is inside it.

2. Now we have to make our final decision: Either we keep the box we just opened or we take the other box.

For example, assume that the box we pick in the first step contains \$33. Then we know that the other box contains either less than \$33 or more than \$33. It seems that the only reasonable thing to do is to flip a fair coin when making our final decision. If we do that, then we find the big box with probability 0.5.

In the rest of this section, we will show the surprising result that we can find the big box with probability at least 0.505.

The idea is as follows. *Assume* that we know a number z such that $x < z < y$. (Keep in mind that we do not know x and we do not know y. Thus, we assume that we know a number z that is between the two unknown numbers x and y.)

- If the box we choose in the first step contains more than z dollars, then we know that this is the big box and, therefore, we keep it.

- If the box we choose in the first step contains less than z dollars, then we know that this is the small box and, therefore, we take the other box.

Thus, if we know this number z with $x < z < y$, then we are guaranteed to find the big box.

Of course, it is not realistic to assume that we know this magic number z. The trick is to choose a *random* z and *hope* that it is between x and y. If z is between x and y, then we find the big box with probability 1; otherwise, we find the big box with probability 1/2. As we will see later, the overall probability of finding the big box will be at least 0.505.

In order to avoid the case when $z = x$ or $z = y$, we will choose z from the set

$$B = \{1/2, 3/2, 5/2, \ldots, 100 - 1/2\}.$$

Note that $|B| = 100$. Our algorithm that attempts to find the big box does the following:

Algorithm FINDBIGBOX**:**

Step 1: Choose one of the two boxes uniformly at random, open it, and determine the amount of money inside it; let this amount be a.

Step 2: Choose z uniformly at random from the set B.

Step 3: Do the following:

- If $a > z$, then keep the box chosen in Step 1.
- Otherwise (i.e., if $a < z$), take the other box.

5.6.1 The Probability of Finding the Big Box

We are now going to determine the probability that this algorithm finds the big box. First, we have to ask ourselves what the sample space is. There are two places in the algorithm where a random element is chosen:

- In Step 1, we choose the element a, which is a random element from the set $\{x, y\}$. We know that this value a is equal to one of x and y. However, at the end of Step 1, we do not know whether $a = x$ or $a = y$.
- In Step 2, we choose a random element from the set B.

Based on this, the sample space S is the Cartesian product

$$S = \{x, y\} \times B = \{(a, z) : a \in \{x, y\}, z \in B\}$$

and Steps 1 and 2 can be replaced by

- choose a uniformly random element (a, z) in S.

Note that $|S| = 200$.

We say that algorithm FINDBIGBOX is *successful* if it finds the big box. Thus, we want to determine $\Pr(W)$, where W is the event

$$W = \text{“algorithm FINDBIGBOX is successful”}.$$

We are going to write this event as a subset of the sample space S. For this, we have to determine all elements (a, z) in S for which algorithm FINDBIGBOX is successful.

First consider the case when $a = x$. In this case, the box we choose in Step 1 is the small box. There are two possibilities for z:

- If $x = a > z$, then the algorithm keeps the small box and, thus, is not successful.
- If $x = a < z$, then the algorithm takes the other box (which is the big box) and, thus, is successful.

Thus, the event W contains the set

$$W_x = \{(x, z) : z \in \{x + 1/2, x + 3/2, \ldots, 100 - 1/2\}\}.$$

You can verify that

$$|W_x| = 100 - x.$$

The second case to consider is when $a = y$. In this case, the box we choose in Step 1 is the big box. Again, there are two possibilities for z:

- If $y = a > z$, then the algorithm keeps the big box and, thus, is successful.
- If $y = a < z$, then the algorithm takes the other box (which is the small box) and, thus, is not successful.

Thus, the event W contains the set

$$W_y = \{(y, z) : z \in \{1/2, 3/2, \ldots, y - 1/2\}\}.$$

You can verify that

$$|W_y| = y.$$

Since $W = W_x \cup W_y$ and the events W_x and W_y are disjoint, we have, by Lemma 5.3.2,

$$\begin{aligned} \Pr(W) &= \Pr(W_x \cup W_y) \\ &= \Pr(W_x) + \Pr(W_y). \end{aligned}$$

Since the element (a, z) is chosen uniformly at random from the sample space S, we can use Lemma 5.4.2 to determine the probability that algorithm FindBigBox is successful:

$$\begin{aligned} \Pr(W) &= \Pr(W_x) + \Pr(W_y) \\ &= \frac{|W_x|}{|S|} + \frac{|W_y|}{|S|} \\ &= \frac{100 - x}{200} + \frac{y}{200} \\ &= \frac{1}{2} + \frac{y - x}{200}. \end{aligned}$$

Since x and y are distinct integers and $x < y$, we have $y - x \geq 1$, and we conclude that

$$\Pr(W) \geq \frac{1}{2} + \frac{1}{200} = 0.505.$$

5.7 The Monty Hall Problem

The Monty Hall Problem is a well-known puzzle in probability theory. It is named after the host, Monty Hall, of the American television game show *Let's Make a Deal*. The problem became famous in 1990, when (part of) a reader's letter was published in Marilyn vos Savant's column *Ask Marilyn* in the magazine *Parade*:

> Suppose you're on a game show, and you're given the choice of three doors: Behind one door is a car; behind the others, goats. You pick a door, say No. 1, and the host, who knows what's behind the doors, opens another door, say No. 3, which has a goat. He then says to you, "Do you want to pick door No. 2?" Is it to your advantage to switch your choice?

Note that the host can always open a door that has a goat behind it. After the host has opened No. 3, we know that the car is either behind No. 1 or No. 2, and it seems that both these doors have the same probability (i.e., 50%) of having the car behind them. We will prove below, however, that this is not true: It is indeed to our advantage to switch our choice.

We assume that the car is equally likely to be behind any of the three doors. Moreover, the host knows what is behind each door.

- We initially choose one of the three doors uniformly at random; this door remains closed.
- The host opens one of the other two doors that has a goat behind it.
- Our final choice is to switch to the other door that is still closed.

Let A be the event that we win the car and let B be the event that the initial door has a goat behind it. Then it is not difficult to see that event A occurs if and only if event B occurs. Therefore, the probability that we win the car is equal to

$$\Pr(A) = \Pr(B) = 2/3.$$

5.8 Conditional Probability

Anil Maheshwari has two children. We are told that one of them is a boy. What is the probability that the other child is also a boy? Most people will say that this probability is 1/2. We will show below that this is not the correct answer.

Since Anil has two children, the sample space is

$$S = \{(b, b), (b, g), (g, b), (g, g)\},$$

where, for example, (b, g) indicates that the youngest child is a boy and the oldest child is a girl. We assume a uniform probability function, so that each outcome has a probability of 1/4.

We are given the additional information that one of the two children is a boy, or, to be more precise, that at least one of the two children is a boy. This means that the actual sample space is not S, but

$$\{(b, b), (b, g), (g, b)\}.$$

When asking for the probability that the other child is also a boy, we are really asking for the probability that both children are boys. Since there is only one possibility (out of three) for both children to be boys, it follows that this probability is equal to 1/3.

This is an example of a *conditional probability*: We are asking for the probability of an event (both children are boys), given that another event (at least one of the two children is a boy) occurs.

Definition 5.8.1 Let $(S, \Pr)$ be a probability space and let A and B be two events with $\Pr(B) > 0$. The *conditional probability* $\Pr(A \mid B)$, pronounced as "the probability of A given B", is defined as

$$\Pr(A \mid B) = \frac{\Pr(A \cap B)}{\Pr(B)}.$$

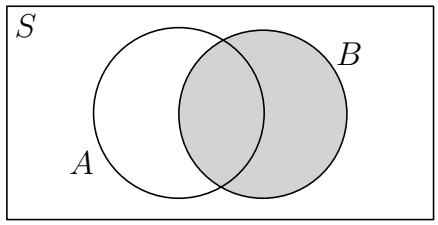

Let us try to understand where this definition comes from. Initially, the sample space is equal to S. When we are given the additional information that event B occurs, the sample space "shrinks" to B, and event A occurs if and only if event $A \cap B$ occurs.

You may think that $\Pr(A \mid B)$ should therefore be defined to be $\Pr(A \cap B)$. However, since the sum of all probabilities must be equal to 1, we have to normalize, i.e., divide by $\Pr(B)$. Equivalently, if $A = B$, we get $\Pr(A \mid A)$, which is the probability that event A occurs, given that event A occurs. This probability should be equal to 1. Indeed, using the definition, we do get

$$\Pr(A \mid A) = \frac{\Pr(A \cap A)}{\Pr(A)} = \frac{\Pr(A)}{\Pr(A)} = 1.$$

In Exercise 5.24, you are asked to give a formal proof that our definition gives a valid probability function on the sample space S.

5.8.1 Anil's Children

Returning to Anil's two children, we saw that the sample space is

$$S = \{(b, b), (b, g), (g, b), (g, g)\}$$

and we assumed a uniform probability function. The events we considered are

$$A = \text{“both children are boys”}$$

and

$$B = \text{“at least one of the two children is a boy”},$$

and we wanted to know $\Pr(A \mid B)$. Writing A and B as subsets of the sample space S, we get

$$A = \{(b, b)\}$$

and

$$B = \{(b, b), (b, g), (g, b)\}.$$

Using Definition 5.8.1, it follows that

$$\Pr(A \mid B) = \frac{\Pr(A \cap B)}{\Pr(B)} = \frac{\Pr(A)}{\Pr(B)} = \frac{|A|/|S|}{|B|/|S|} = \frac{1/4}{3/4} = 1/3,$$

which is the same answer as we got before.

5.8.2 Rolling a Die

Assume we roll a fair die, i.e., we choose an element uniformly at random from the sample space

$$S = \{1, 2, 3, 4, 5, 6\}.$$

Consider the events

$$A = \text{“the result is 3”}$$

and

$$B = \text{“the result is an odd integer”}.$$

What is the conditional probability $\Pr(A \mid B)$? To determine this probability, we assume that event B occurs, i.e., the roll of the die resulted in one of 1, 3, and 5. Given that event B occurs, event A occurs in one out of these three possibilities. Thus, $\Pr(A \mid B)$ should be equal to 1/3. We are going to verify that this is indeed the answer we get when using Definition 5.8.1: Since

$$A = \{3\}$$

and

$$B = \{1, 3, 5\},$$

we have

$$\Pr(A \mid B) = \frac{\Pr(A \cap B)}{\Pr(B)} = \frac{\Pr(A)}{\Pr(B)} = \frac{|A|/|S|}{|B|/|S|} = \frac{1/6}{3/6} = 1/3.$$

Let us now consider the conditional probability $\Pr(B \mid A)$. Thus, we are given that event A occurs, i.e., the roll of the die resulted in 3. Since 3 is an odd integer, event B is guaranteed to occur. Therefore, $\Pr(B \mid A)$ should be equal to 1. Again, we are going to verify that this is indeed the answer we get when using Definition 5.8.1:

$$\Pr(B \mid A) = \frac{\Pr(B \cap A)}{\Pr(A)} = \frac{\Pr(A)}{\Pr(A)} = 1.$$

This shows that, in general, $\Pr(A \mid B)$ is not equal to $\Pr(B \mid A)$. Observe that this is not surprising. (Do you see why?)

Consider the event

$$C = \text{“the result is a prime number”},$$

which, when written as a subset of the sample space, is

$$C = \{2, 3, 5\}.$$

Then $\Pr(C \mid B)$ should be equal to $2/3$ and $\Pr(C \mid A)$ should be equal to 1. Indeed, we have

$$\Pr(C \mid B) = \frac{\Pr(C \cap B)}{\Pr(B)} = \frac{|C \cap B|/|S|}{|B|/|S|} = \frac{2/6}{3/6} = 2/3$$

and

$$\Pr(C \mid A) = \frac{\Pr(C \cap A)}{\Pr(A)} = \frac{\Pr(A)}{\Pr(A)} = 1.$$

Recall that $\overline{B}$ denotes the complement of the event B. Thus, this is the event

$$\overline{B} = \text{“the result is an even integer”},$$

which, when written as a subset of the sample space, is

$$\overline{B} = \{2, 4, 6\}.$$

Then $\Pr\left(C \mid \overline{B}\right)$ should be equal to $1/3$. Indeed, we have

$$\Pr\left(C \mid \overline{B}\right) = \frac{\Pr\left(C \cap \overline{B}\right)}{\Pr\left(\overline{B}\right)} = \frac{|C \cap \overline{B}|/|S|}{|\overline{B}|/|S|} = \frac{1/6}{3/6} = 1/3.$$

Observe that

$$\Pr(C \mid B) + \Pr\left(C \mid \overline{B}\right) = 2/3 + 1/3 = 1.$$

You may think that this is true for any two events B and C. This is, however, not the case: Since

$$\overline{A} = \{1, 2, 4, 5, 6\},$$

we have

$$\Pr\left(C \mid \overline{A}\right) = \frac{\Pr\left(C \cap \overline{A}\right)}{\Pr\left(\overline{A}\right)} = \frac{|C \cap \overline{A}|/|S|}{|\overline{A}|/|S|} = \frac{2/6}{5/6} = 2/5$$

and, thus,

$$\Pr(C \mid A) + \Pr\left(C \mid \overline{A}\right) = 1 + 2/5 \neq 1.$$

It should be an easy exercise to verify that

$$\Pr(A \mid C) + \Pr\left(\overline{A} \mid C\right) = 1.$$

Intuitively, this should be true for any two events A and C: When we are given that event C occurs, then either A occurs or A does not occur (in which case $\overline{A}$ occurs). The following lemma states that this intuition is indeed correct.

Lemma 5.8.2 *Let* $(S, \Pr)$ *be a probability space and let* A *and* B *be two events with* $\Pr(B) > 0$*. Then*

$$\Pr(A \mid B) + \Pr\left(\overline{A} \mid B\right) = 1.$$

Proof. By definition, we have

$$\begin{aligned}\Pr(A \mid B) + \Pr\left(\overline{A} \mid B\right) &= \frac{\Pr(A \cap B)}{\Pr(B)} + \frac{\Pr\left(\overline{A} \cap B\right)}{\Pr(B)} \\ &= \frac{\Pr(A \cap B) + \Pr\left(\overline{A} \cap B\right)}{\Pr(B)}.\end{aligned}$$

Since the events $A \cap B$ and $\overline{A} \cap B$ are disjoint, we have, by Lemma 5.3.2,

$$\Pr(A \cap B) + \Pr\left(\overline{A} \cap B\right) = \Pr\left((A \cap B) \cup \left(\overline{A} \cap B\right)\right).$$

By drawing a Venn diagram, you will see that

$$(A \cap B) \cup \left(\overline{A} \cap B\right) = B,$$

implying that

$$\Pr(A \cap B) + \Pr\left(\overline{A} \cap B\right) = \Pr(B).$$

We conclude that

$$\Pr(A \mid B) + \Pr\left(\overline{A} \mid B\right) = \frac{\Pr(B)}{\Pr(B)} = 1.$$

∎

5.8.3 Flip and Flip or Roll

We are given a fair red coin, a fair blue coin, and a fair die. First, we flip the red coin. If the result of this flip is heads, then we flip the blue coin and return the result of this second flip. Otherwise, the red coin came up tails, in which case we roll the die and return the result of this roll.

What is the probability that the value 5 is returned? Our intuition says that this probability is equal to 1/12: The value 5 is returned if and only if the red coin comes up tails (which happens with probability 1/2) and the result of rolling the die is 5 (which happens with probability 1/6). We will prove that this is indeed the correct answer.

We start by modifying the above random process so that it better reflects the random choices that are being made:

Algorithm FlipAndFlipOrRoll**:**

f_r = the result of flipping the red coin;
if $f_r = H$
then f_b = the result of flipping the blue coin;
return the ordered pair (f_r, f_b)
else d = the result of rolling the die;
return the ordered pair (f_r, d)
endif

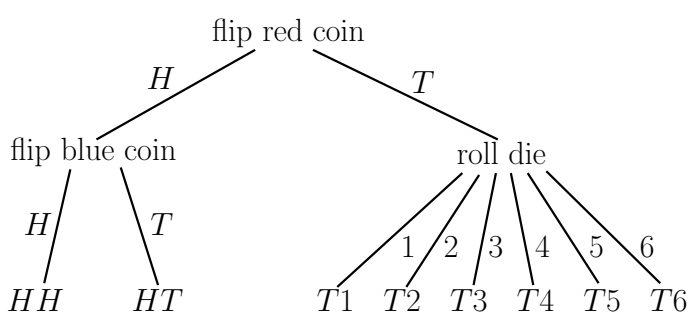

The possible executions of this algorithm are visualized in the following tree diagram:

The sample space is the set S of all possible values that can be returned by algorithm FlipAndFlipOrRoll. Thus, we have

$$S = \{(H,H),(H,T),(T,1),(T,2),(T,3),(T,4),(T,5),(T,6)\}.$$

We are interested in the probability that the algorithm returns the value $(T, 5)$, i.e., the probability of the event

$$A = \{(T, 5)\}.$$

Since the event A obviously depends on the result of flipping the red coin, we consider the event

$$R = \text{ “the result of flipping the red coin is tails”}.$$

If we write this event as a subset of the sample space, we get

$$R = \{(T, 1), (T, 2), (T, 3), (T, 4), (T, 5), (T, 6)\}.$$

Observe that $\Pr(R) = 1/2$ and $A \cap R = A$, which implies that

$$\Pr(A) = \Pr(A \cap R).$$

If we rewrite the expression for the conditional probability $\Pr(A \mid R)$ in Definition 5.8.1, we get

$$\Pr(A) = \Pr(A \cap R) = \Pr(R) \cdot \Pr(A \mid R).$$

We have seen already that $\Pr(R) = 1/2$. To determine $\Pr(A \mid R)$, we assume that event R occurs. Under this assumption, event A occurs if and only if the result of rolling the die is 5, which happens with probability $1/6$. Thus,

$$\Pr(A \mid R) = 1/6$$

and we conclude that

$$\Pr(A) = 1/2 \cdot 1/6 = 1/12,$$

which is the answer we were expecting to see.

You may object to this method of determining $\Pr(A)$: When we determined $\Pr(A \mid R)$, we did not use the definition of conditional probability, i.e.,

$$\Pr(A \mid R) = \frac{\Pr(A \cap R)}{\Pr(R)}.$$

Instead, we used the “informal definition”, by determining the probability that event A occurs, assuming that event R occurs. Thus, we do not yet

have a formal justification as to why $\Pr(A)$ is equal to $1/12$. In the rest of this section, we do present a formal justification.

For each integer i with $1 \leq i \leq 6$, we consider the event

$$A_i = \{(T, i)\}$$

and its probability

$$p_i = \Pr(A_i).$$

First observe that

$$p_1 = p_2 = p_3 = p_4 = p_5 = p_6,$$

because the die is fair. Let p denote the common value of the p_i's. Next observe that

$$R = A_1 \cup A_2 \cup A_3 \cup A_4 \cup A_5 \cup A_6,$$

where the six events on the right-hand side are pairwise disjoint. We have seen already that $\Pr(R) = 1/2$. It follows that

$$\begin{aligned} 1/2 &= \Pr(R) \\ &= \Pr\left(\bigcup_{i=1}^{6} A_i\right) \\ &= \sum_{i=1}^{6} \Pr(A_i) \\ &= \sum_{i=1}^{6} p \\ &= 6p, \end{aligned}$$

implying that $p = 1/12$. Since the event A we are interested in is equal to the event A_5, we conclude that

$$\Pr(A) = \Pr(A_5) = p_5 = p = 1/12.$$

Thus, we have obtained a formal proof of the fact that the probability of the event A is equal $1/12$.

Using the definition of conditional probability, we can now also formally determine $\Pr(A \mid R)$:

$$\begin{aligned}\Pr(A \mid R) &= \frac{\Pr(A \cap R)}{\Pr(R)} \\ &= \frac{\Pr(A)}{\Pr(R)} \\ &= \frac{1/12}{1/2} \\ &= 1/6.\end{aligned}$$

5.9 The Law of Total Probability

Both Mick and Keith have a random birthday. What is the probability that they have the same birthday? We have seen in Section 5.5 that this probability is equal to 1/365. A common way to determine this probability is as follows: Consider Mick's birthday, which can be any of the 365 days of the year. By symmetry, it does not really matter what Mick's birthday is, so we just assume that it is July 26. Then Mick and Keith have the same birthday if and only if Keith's birthday is also on July 26. Therefore, since Keith has a random birthday, the probability that Mick and Keith have the same birthday is equal to 1/365. The following theorem explains this reasoning.

Theorem 5.9.1 (Law of Total Probability) *Let $(S, \Pr)$ be a probability space and let A be an event. Assume that $B_1, B_2, \ldots, B_n$ is a sequence of events such that*

1. $\Pr(B_i) > 0$ *for all i with $1 \leq i \leq n$,*
2. *the events $B_1, B_2, \ldots, B_n$ are pairwise disjoint, and*
3. $\bigcup_{i=1}^{n} B_i = S$.

Then

$$\Pr(A) = \sum_{i=1}^{n} \Pr(A \mid B_i) \cdot \Pr(B_i).$$

Proof. The assumptions imply that

$$\begin{aligned} A &= A \cap S \\ &= A \cap \left(\bigcup_{i=1}^{n} B_i \right) \\ &= \bigcup_{i=1}^{n} (A \cap B_i) \,. \end{aligned}$$

Since the events $A \cap B_1, A \cap B_2, \ldots, A \cap B_n$ are pairwise disjoint, it follows from Lemma 5.3.2 that

$$\begin{aligned} \Pr(A) &= \Pr \left(\bigcup_{i=1}^{n} (A \cap B_i) \right) \\ &= \sum_{i=1}^{n} \Pr\left(A \cap B_i\right). \end{aligned}$$

The theorem follows by observing that, from Definition 5.8.1,

$$\Pr\left(A \cap B_i\right) = \Pr\left(A \mid B_i\right) \cdot \Pr\left(B_i\right).$$

∎

Let us consider the three conditions in this theorem. The first condition is that $\Pr\left(B_i\right) > 0$, i.e., there is a positive probability that event B_i occurs. The second and third conditions, i.e.,

- the events $B_1, B_2, \ldots, B_n$ are pairwise disjoint, and
- $\bigcup_{i=1}^{n} B_i = S$,

are equivalent to

- exactly one of the events $B_1, B_2, \ldots, B_n$ is guaranteed to occur.

In the example in the beginning of this section, we wanted to know $\Pr(A)$, where A is the event

$$A = \text{“Mick and Keith have the same birthday”}.$$

In order to apply Theorem 5.9.1, we *define* a sequence $B_1, B_2, \ldots$ of events that satisfy the conditions in this theorem and for which $\Pr\left(A \mid B_i\right)$ is easy

to determine. For this example, we define the event B_i, for each i with $1 \leq i \leq 365$, to be

$$B_i = \text{“Mick's birthday is on the } i\text{-th day of the year”}.$$

It is clear that (i) $\Pr(B_i) = 1/365 > 0$ and (ii) exactly one of the events $B_1, B_2, \ldots, B_{365}$ is guaranteed to occur. It follows that

$$\Pr(A) = \sum_{i=1}^{365} \Pr(A \mid B_i) \cdot \Pr(B_i).$$

To determine $\Pr(A \mid B_i)$, we assume that the event B_i occurs, i.e., we fix Mick's birthday to be the i-th day of the year. Given this event B_i, event A occurs if and only if Keith's birthday is also on the i-th day. Thus, we have $\Pr(A \mid B_i) = 1/365$ and it follows that

$$\begin{aligned}
\Pr(A) &= \sum_{i=1}^{365} (1/365) \cdot \Pr(B_i) \\
&= (1/365) \sum_{i=1}^{365} \Pr(B_i) \\
&= (1/365) \cdot 1 \\
&= 1/365,
\end{aligned}$$

which is the same answer as we got in the beginning of this section.

5.9.1 Flipping a Coin and Rolling Dice

Consider the following experiment:

- We flip a fair coin.
  - If the coin comes up heads, then we roll a fair die. Let R denote the result of this die.
  - If the coin comes up tails, then we roll two fair dice. Let R denote the sum of the results of these dice.

What is the probability that the value of R is equal to 2? That is, if we define the event A to be

$$A = \text{“the value of } R \text{ is equal to 2”},$$

then we want to know $\Pr(A)$. Since the value of R depends on whether the coin comes up heads or tails, we define the event

$$B = \text{“the coin comes up heads”}.$$

Since (i) both B and its complement $\overline{B}$ occur with a positive probability and (ii) exactly one of B and $\overline{B}$ is guaranteed to occur, we can apply Theorem 5.9.1 and get

$$\Pr(A) = \Pr(A \mid B) \cdot \Pr(B) + \Pr\left(A \mid \overline{B}\right) \cdot \Pr\left(\overline{B}\right).$$

We determine the four terms on the right-hand side:

- It should be clear that

$$\Pr(B) = \Pr\left(\overline{B}\right) = 1/2.$$

- To determine $\Pr(A \mid B)$, we assume that the event B occurs, i.e., the coin comes up heads. Because of this assumption, we roll one die, and the event A occurs if and only if the result of this roll is 2. It follows that

$$\Pr(A \mid B) = 1/6.$$

- To determine $\Pr\left(A \mid \overline{B}\right)$, we assume that the event $\overline{B}$ occurs, i.e., the coin comes up tails. Because of this assumption, we roll two dice, and the event A occurs if and only if both rolls result in 1. Since there are 36 possible outcomes when rolling two dice, it follows that

$$\Pr\left(A \mid \overline{B}\right) = 1/36.$$

We conclude that

$$\begin{aligned}
\Pr(A) &= \Pr(A \mid B) \cdot \Pr(B) + \Pr\left(A \mid \overline{B}\right) \cdot \Pr\left(\overline{B}\right) \\
&= 1/6 \cdot 1/2 + 1/36 \cdot 1/2 \\
&= 7/72.
\end{aligned}$$

5.10 Please Take a Seat

Let $n \geq 2$ and $k \geq 0$ be integers. There are $n+k$ chairs $C_1, C_2, \ldots, C_{n+k}$ inside a room. Outside this room, there are n people $P_1, P_2, \ldots, P_n$. These people are told to enter the room one by one, in increasing order of their indices, and each person must sit down in the chair having her index: For $i = 1, 2, \ldots, n$, person P_i enters the room and sits down in chair C_i.

The first person P_1 did not listen to the instructions and, instead of taking chair C_1, chooses one of the $n+k$ chairs uniformly at random and sits down in the chosen chair. (Note that chair C_1 may be the chosen chair.) From then on, for $i = 2, 3, \ldots, n$, person P_i checks if chair C_i is available. If this is the case, then P_i sits down in chair C_i. Otherwise, P_i chooses one of the available chairs uniformly at random and sits down in the chosen chair.

We want to determine the probability $p_{n,k}$ that, at the end, the last person P_n sits in chair C_n. Before we analyze this probability, we present this process in pseudocode:

```
Algorithm TakeASeat(n, k):

    // n ≥ 2 and k ≥ 0;
    // the input consists of n people P_1, P_2, ..., P_n and
    // n + k chairs C_1, C_2, ..., C_{n+k}
    j = uniformly random element in {1, 2, ..., n + k};
    person P_1 sits down in chair C_j;
    for i = 2 to n
    do if chair C_i is available
        then person P_i sits down in chair C_i
        else j = index of a uniformly random available chair;
             person P_i sits down in chair C_j
        endif
    endfor
```

We consider the event

$$A_{n,k} = \text{“after algorithm TakeASeat}(n,k) \text{ has terminated, person } P_n \text{ sits in chair } C_n\text{”}.$$

The probability that was mentioned above is given by

$$p_{n,k} = \Pr\left(A_{n,k}\right).$$

In the for-loop in algorithm TakeASeat(n, k), the variable i runs from 2 to n. We will label the iterations of this loop by the value of the variable i. Thus, iteration 3 will refer to the iteration in which $i = 3$; observe that this is actually the second time that the algorithm goes through the for-loop.

At this moment, you should convince yourself (for example, by induction on i) that the following holds for each $i = 2, 3, \ldots, n$:

- At the start of iteration i,
  - all chairs $C_2, C_3, \ldots, C_{i-1}$ have been taken, and
  - exactly one of the chairs $C_1, C_i, C_{i+1}, \ldots, C_{n+k}$ has been taken.

If we take $i = n$, then we see that at the start of iteration n

- all chairs $C_2, C_3, \ldots, C_{n-1}$ have been taken, and
- exactly one of the $k + 2$ chairs $C_1, C_n, C_{n+1}, \ldots, C_{n+k}$ has been taken.

Event $A_{n,k}$ occurs if and only if chair C_n is available (i.e., has not been taken) at the start of iteration n.

Is it true that the chair among $C_1, C_n, C_{n+1}, \ldots, C_{n+k}$ that has been taken at the start of iteration n is a uniformly random chair from these $k+2$ chairs? If this is the case, then chair C_n has been taken with probability $1/(k + 2)$ and, thus, C_n is available with probability $1 - 1/(k + 2) = (k + 1)/(k + 2)$. In other words, if the question above has a positive answer, then

$$p_{n,k} = \Pr(A_{n,k}) = \frac{k+1}{k+2}.$$

In the rest of this section, we will present two ways to prove that this is indeed the correct value of $p_{n,k}$. In both proofs, we will use the Law of Total Probability of Section 5.9.

Note that $p_{n,k}$ does not depend on n. In particular, if $k = 0$, then the probability that person P_n sits in chair C_n is equal to $1/2$.

5.10.1 Determining $p_{n,k}$ Using a Recurrence Relation

Let us start with the case when $n = 2$. Thus, there are two people P_1 and P_2, and $2 + k$ chairs $C_1, C_2, \ldots, C_{2+k}$. Event $A_{2,k}$ occurs if and only if P_1 chooses

one of the $1+k$ chairs $C_1, C_3, C_4, \ldots, C_{2+k}$. Since P_1 chooses a uniformly random chair out of $2+k$ chairs, it follows that

$$p_{2,k} = \Pr(A_{2,k}) = \frac{k+1}{k+2}.$$

Assume from now on that $n \geq 3$. We are going to derive a recurrence relation that expresses $p_{n,k}$ in terms of $p_{2,k}, p_{3,k}, \ldots, p_{n-1,k}$.

Consider the (random) index j of the chair that P_1 chooses in the first line of algorithm TakeASeat(n,k). We consider three cases, depending on the value of j.

- Assume that $j \in \{1, n+1, n+2, \ldots, n+k\}$. Then for each $i = 2, 3, \ldots, n$, chair C_i is available at the start of iteration i and person P_i sits down in chair C_i. In particular, during iteration n, P_n sits down in chair C_n and event $A_{n,k}$ occurs.

- Assume that $j = n$. Then chair C_n has been taken at the start of iteration n and event $A_{n,k}$ does not occur.

- Assume that $j \in \{2, 3, \ldots, n-1\}$. Then for each $i = 2, 3, \ldots, j-1$, chair C_i is available at the start of iteration i and person P_i sits down in chair C_i. At the start of iteration j, the chairs $C_1, C_{j+1}, C_{j+2}, \ldots, C_{n+k}$ are available and person P_j chooses one of these chairs uniformly at random. Thus, iterations $j, j+1, \ldots, n$ can be viewed as running algorithm TakeASeat$(n-j+1, k)$, where the $n-j+1$ people are $P_j, P_{j+1}, \ldots, P_n$ and the $n-j+1+k$ chairs are $C_1, C_{j+1}, C_{j+2}, \ldots, C_{n+k}$. In this case, event $A_{n,k}$ occurs if and only if, after algorithm TakeASeat$(n-j+1, k)$ has terminated, person P_n sits in chair C_n, i.e., event $A_{n-j+1,k}$ occurs.

Thus, we can determine the probability that event $A_{n,k}$ occurs, if we are given the value of j; note that this is a conditional probability. Since j is a random element in the set $\{1, 2, \ldots, n+k\}$, we are going to use the Law of Total Probability (Theorem 5.9.1): For each $j \in \{1, 2, \ldots, n+k\}$, we consider the event

$$B_{n,k,j} = \text{“in the second line of algorithm TakeASeat}(n,k), \text{ person } P_1 \text{ sits down in chair } C_j\text{”}.$$

Since exactly one of these events is guaranteed to occur, we can apply Theorem 5.9.1 and obtain

$$\Pr(A_{n,k}) = \sum_{j=1}^{n+k} \Pr(A_{n,k} \mid B_{n,k,j}) \cdot \Pr(B_{n,k,j}).$$

It follows from the first line in algorithm TakeASeat(n, k) that, for each j with $1 \leq j \leq n+k$,

$$\Pr(B_{n,k,j}) = \frac{1}{n+k}.$$

- Assume that $j \in \{1, n+1, n+2, \ldots, n+k\}$. We have seen above that event $A_{n,k}$ occurs. Thus,

$$\Pr(A_{n,k} \mid B_{n,k,j}) = 1.$$

- Assume that $j = n$. We have seen above that event $A_{n,k}$ does not occur. Thus,

$$\Pr(A_{n,k} \mid B_{n,k,n}) = 0.$$

- Assume that $j \in \{2, 3, \ldots, n-1\}$. We have seen above that event $A_{n,k}$ occurs if and only if event $A_{n-j+1,k}$ occurs. Thus,

$$\Pr(A_{n,k} \mid B_{n,k,j}) = \Pr(A_{n-j+1,k}) = p_{n-j+1,k}.$$

We conclude that

$$\begin{aligned}
p_{n,k} &= \Pr(A_{n,k}) \\
&= \sum_{j=1}^{n+k} \Pr(A_{n,k} \mid B_{n,k,j}) \cdot \Pr(B_{n,k,j}) \\
&= \sum_{j=1}^{n+k} \Pr(A_{n,k} \mid B_{n,k,j}) \cdot \frac{1}{n+k} \\
&= \frac{1}{n+k} \sum_{j=1}^{n+k} \Pr(A_{n,k} \mid B_{n,k,j}) \\
&= \frac{1}{n+k} \left((k+1) + \sum_{j=2}^{n-1} p_{n-j+1,k} \right).
\end{aligned}$$

If we write out the terms in this summation, then we get, for each $n \geq 3$,

$$p_{n,k} = \frac{k+1}{n+k} + \frac{1}{n+k}\left(p_{2,k} + p_{3,k} + \cdots + p_{n-1,k}\right).$$

As we have seen above, the base case is given by

$$p_{2,k} = \frac{k+1}{k+2}.$$

It remains to solve the recurrence relation. If you use the recurrence to determine $p_{n,k}$ for some small values of n, then you will notice that they are all equal to $(k+1)/(k+2)$. This suggests that

$$p_{n,k} = \frac{k+1}{k+2}$$

for all integers $n \geq 2$. (Recall that we already suspected this.) Using induction on n, it can easily be proved that this is indeed the case.

5.10.2 Determining $p_{n,k}$ by Modifying the Algorithm

Our second solution is obtained by modifying algorithm TakeASeat(n, k): Person P_1 again did not listen to the instructions and, instead of taking chair C_1, chooses one of the $n+k$ chairs uniformly at random and sits down in the chosen chair. From then on, for $i = 2, 3, \ldots, n-1$, person P_i checks if chair C_i is available. If this is the case, then P_i sits down in chair C_i. Otherwise, P_1 is sitting in C_i, in which case (i) P_i kicks P_1 out of chair C_i, (ii) P_i sits down in chair C_i, and (iii) P_1 chooses one of the available chairs uniformly at random and sits down in the chosen chair. In the last step, person P_n checks if chair C_n is available. If this is the case, then P_n sits down in chair C_n. Otherwise, P_n chooses one of the available chairs uniformly at random and sits down in the chosen chair. In pseudocode, this modified algorithm looks as follows:

Algorithm TakeASeat$'(n, k)$**:**

```
// n ≥ 2 and k ≥ 0;
// the input consists of n people P_1, P_2, ..., P_n and
// n + k chairs C_1, C_2, ..., C_{n+k}
j = uniformly random element in {1, 2, ..., n + k};
person P_1 sits down in chair C_j;
for i = 2 to n − 1
do // P_2 sits in C_2, P_3 sits in C_3, ..., P_{i−1} sits in C_{i−1}
    if chair C_i has been taken
    then // P_1 sits in C_i
            j = uniformly random element
                in {1, i + 1, i + 2, ..., n + k};
            person P_1 sits down in chair C_j
    endif;
    person P_i sits down in chair C_i
endfor;
// P_2 sits in C_2, P_3 sits in C_3, ..., P_{n−1} sits in C_{n−1}
if chair C_n is available
then person P_n sits down in chair C_n
else j = uniformly random element
            in {1, n + 1, n + 2, ..., n + k};
        person P_n sits down in chair C_j
endif
```

As in the previous subsection, we label the iterations of the for-loop by the value of the variable i. Moreover, we consider the first two lines of the algorithm to be iteration 1. Thus, up to the end of the for-loop, algorithm TakeASeat$'(n, k)$ makes iterations that are labeled $1, 2, \ldots, n-1$.

It follows from algorithm TakeASeat$'(n, k)$ that, after the for-loop has terminated,

- for each $i = 2, 3, \ldots, n-1$, person P_i sits in chair C_i, and
- person P_1 sits in one of the chairs $C_1, C_n, C_{n+1}, \ldots, C_{n+k}$.

Recall that $A_{n,k}$ is the event that person P_n sits in chair C_n, after the original algorithm TakeASeat(n, k) has terminated. It follows from the modified algorithm TakeASeat$'(n, k)$ that event $A_{n,k}$ occurs if and only if,

after the for-loop of algorithm TakeASeat$'(n,k)$ has terminated, person P_1 sits in one of the chairs $C_1, C_{n+1}, C_{n+2}, \ldots, C_{n+k}$. In other words, $p_{n,k} = \Pr(A_{n,k})$ is equal to the probability that, after the for-loop has terminated, P_1 sits in one of $C_1, C_{n+1}, C_{n+2}, \ldots, C_{n+k}$.

We have seen that, after the for-loop has terminated, P_1 sits in one of the chairs $C_1, C_n, C_{n+1}, \ldots, C_{n+k}$. Thus, there is a value of i with $1 \leq i \leq n-1$, such that P_1 sits down in one of these chairs during iteration i. As soon as P_1 sits down in one of these chairs, P_1 stays there until the end of the algorithm. This implies that there is exactly one integer i having this property. Based on this, and since this integer i is random, we are again going to use the Law of Total Probability (Theorem 5.9.1): For each $i \in \{1, 2, \ldots, n-1\}$, we consider the event

$$B_{n,k,i} = \text{“during iteration } i\text{, person } P_1 \text{ chooses one of the chairs } C_1, C_n, C_{n+1}, \ldots, C_{n+k}\text{.”}$$

Since exactly one of these events is guaranteed to occur, Theorem 5.9.1 implies that

$$\Pr(A_{n,k}) = \sum_{i=1}^{n-1} \Pr(A_{n,k} \mid B_{n,k,i}) \cdot \Pr(B_{n,k,i}).$$

Consider the event

$$B_{n,k} = \text{“a uniformly random element from the set } \{1, n, n+1, \ldots, n+k\} \text{ is not equal to } n\text{.”}$$

Then for each i with $1 \leq i \leq n-1$, we have

$$\Pr(A_{n,k} \mid B_{n,k,i}) = \Pr(B_{n,k}) = \frac{k+1}{k+2}.$$

It follows that

$$\begin{aligned} p_{n,k} &= \Pr(A_{n,k}) \\ &= \sum_{i=1}^{n-1} \frac{k+1}{k+2} \cdot \Pr(B_{n,k,i}) \\ &= \frac{k+1}{k+2} \sum_{i=1}^{n-1} \Pr(B_{n,k,i}) \\ &= \frac{k+1}{k+2}, \end{aligned}$$

because the last summation is equal to 1.

5.11 Independent Events

Consider two events A and B in a sample space S. In this section, we will define the notion of these two events being "independent". Intuitively, this should express that (i) the probability that event A occurs does not depend on whether or not event B occurs, and (ii) the probability that event B occurs does not depend on whether or not event A occurs. Thus, if we assume that $\Pr(A) > 0$ and $\Pr(B) > 0$, then (i) $\Pr(A)$ should be equal to the conditional probability $\Pr(A \mid B)$, and (ii) $\Pr(B)$ should be equal to the conditional probability $\Pr(B \mid A)$. As we will show below, the following definition exactly captures this.

Definition 5.11.1 Let $(S, \Pr)$ be a probability space and let A and B be two events. We say that A and B are *independent* if

$$\Pr(A \cap B) = \Pr(A) \cdot \Pr(B).$$

In this definition, it is not assumed that $\Pr(A) > 0$ and $\Pr(B) > 0$. If $\Pr(B) > 0$, then

$$\Pr(A \mid B) = \frac{\Pr(A \cap B)}{\Pr(B)},$$

and A and B are independent if and only if

$$\Pr(A \mid B) = \Pr(A).$$

Similarly, if $\Pr(A) > 0$, then A and B are independent if and only if

$$\Pr(B \mid A) = \Pr(B).$$

5.11.1 Rolling Two Dice

Assume we roll a red die and a blue die; thus, the sample space is

$$S = \{(i, j) : 1 \leq i \leq 6, 1 \leq j \leq 6\},$$

where i is the result of the red die and j is the result of the blue die. We assume a uniform probability function. Thus, each outcome has a probability of $1/36$.

Let D_1 denote the result of the red die and let D_2 denote the result of the blue die. Consider the events

$$A = \text{“}D_1 + D_2 = 7\text{”}$$

and

$$B = \text{“}D_1 = 4\text{”}.$$

Are these events independent?

- Since
$$A = \{(1,6),(2,5),(3,4),(4,3),(5,2),(6,1)\},$$
we have $\Pr(A) = 6/36 = 1/6$.

- Since
$$B = \{(4,1),(4,2),(4,3),(4,4),(4,5),(4,6)\},$$
we have $\Pr(B) = 6/36 = 1/6$.

- Since
$$A \cap B = \{(4,3)\},$$
we have $\Pr(A \cap B) = 1/36$.

- It follows that $\Pr(A \cap B) = \Pr(A) \cdot \Pr(B)$ and we conclude that A and B are independent.

As an exercise, you should verify that the events

$$A' = \text{“}D_1 + D_2 = 11\text{”}$$

and

$$B' = \text{“}D_1 = 5\text{”}$$

are not independent.

Now consider the two events

$$A'' = \text{“}D_1 + D_2 = 4\text{”}$$

and

$$B'' = \text{“}D_1 = 4\text{”}.$$

Since $A'' \cap B'' = \emptyset$, we have

$$\Pr(A'' \cap B'') = \Pr(\emptyset) = 0.$$

On the other hand, $\Pr(A'') = 1/12$ and $\Pr(B'') = 1/6$. Thus,

$$\Pr(A'' \cap B'') \neq \Pr(A'') \cdot \Pr(B'')$$

and the events A'' and B'' are not independent. This is not surprising: If we know that B'' occurs, then A'' does not occur, i.e., $\Pr(A'' \mid B'') = 0$. Thus, the event B'' has an effect on the probability that the event A'' occurs.

5.11.2 A Basic Property of Independent Events

Consider two events A and B in a sample space S. If these events are independent, then the probability that A occurs does not depend on whether or not B occurs. Since whether or not B occurs is the same as whether the complement $\overline{B}$ does not or does occur, it should not be a surprise that the events A and $\overline{B}$ are independent as well. The following lemma states that this is indeed the case.

Lemma 5.11.2 *Let $(S, \Pr)$ be a probability space and let A and B be two events. If A and B are independent, then A and $\overline{B}$ are also independent.*

Proof. To prove that A and $\overline{B}$ are independent, we have to show that

$$\Pr\left(A \cap \overline{B}\right) = \Pr(A) \cdot \Pr\left(\overline{B}\right).$$

Using Lemma 5.3.3, this is equivalent to showing that

$$\Pr\left(A \cap \overline{B}\right) = \Pr(A) \cdot (1 - \Pr(B)). \tag{5.4}$$

Since the events $A \cap B$ and $A \cap \overline{B}$ are disjoint and

$$A = (A \cap B) \cup \left(A \cap \overline{B}\right),$$

it follows from Lemma 5.3.2 that

$$\Pr(A) = \Pr(A \cap B) + \Pr\left(A \cap \overline{B}\right).$$

Since A and B are independent, we have

$$\Pr(A \cap B) = \Pr(A) \cdot \Pr(B).$$

It follows that

$$\Pr(A) = \Pr(A) \cdot \Pr(B) + \Pr\left(A \cap \overline{B}\right),$$

which is equivalent to (5.4). ∎

5.11.3 Pairwise and Mutually Independent Events

We have defined the notion of two events being independent. The following definition generalizes this in two ways to sequences of events:

Definition 5.11.3 Let $(S, \Pr)$ be a probability space, let $n \geq 2$, and let $A_1, A_2, \ldots, A_n$ be a sequence of events.

1. We say that this sequence is *pairwise independent* if for any two distinct indices i and j, the events A_i and A_j are independent, i.e.,

$$\Pr(A_i \cap A_j) = \Pr(A_i) \cdot \Pr(A_j).$$

2. We say that this sequence is *mutually independent* if for all k with $2 \leq k \leq n$ and all indices $i_1 < i_2 < \ldots < i_k$,

$$\Pr(A_{i_1} \cap A_{i_2} \cap \cdots \cap A_{i_k}) = \Pr(A_{i_1}) \cdot \Pr(A_{i_2}) \cdots \Pr(A_{i_k}).$$

Thus, in order to show that the sequence $A_1, A_2, \ldots, A_n$ is pairwise independent, we have to verify $\binom{n}{2}$ equalities. On the other hand, to show that this sequence is mutually independent, we have to verify $\sum_{k=2}^{n} \binom{n}{k} = 2^n - 1 - n$ equalities.

For example, if we want to prove that the sequence A, B, C of three events is mutually independent, then we have to show that

$$\Pr(A \cap B) = \Pr(A) \cdot \Pr(B),$$

$$\Pr(A \cap C) = \Pr(A) \cdot \Pr(C),$$

$$\Pr(B \cap C) = \Pr(B) \cdot \Pr(C),$$

and

$$\Pr(A \cap B \cap C) = \Pr(A) \cdot \Pr(B) \cdot \Pr(C).$$

To give an example, consider flipping a coin three times and assume that the result is a uniformly random element from the sample space

$$S = \{HHH, HHT, HTH, THH, HTT, THT, TTH, TTT\},$$

where, e.g., HHT indicates that the first two flips result in heads and the third flip results in tails. For $i = 1, 2, 3$, let f_i denote the result of the i-th flip, and consider the events

$$A = \text{“}f_1 = f_2\text{”},$$

$$B = \text{“}f_2 = f_3\text{”},$$

and

$$C = \text{“}f_1 = f_3\text{”}.$$

If we write these events as subsets of the sample space, then we get

$$A = \{HHH, HHT, TTH, TTT\},$$

$$B = \{HHH, THH, HTT, TTT\},$$

and

$$C = \{HHH, HTH, THT, TTT\}.$$

It follows that

$$\begin{array}{rclclcl}
\Pr(A) & = & |A|/|S| & = & 4/8 & = & 1/2, \\
\Pr(B) & = & |B|/|S| & = & 4/8 & = & 1/2, \\
\Pr(C) & = & |C|/|S| & = & 4/8 & = & 1/2, \\
\Pr(A \cap B) & = & |A \cap B|/|S| & = & 2/8 & = & 1/4, \\
\Pr(A \cap C) & = & |A \cap C|/|S| & = & 2/8 & = & 1/4, \\
\Pr(B \cap C) & = & |B \cap C|/|S| & = & 2/8 & = & 1/4.
\end{array}$$

Thus, the sequence A, B, C is pairwise independent. Since

$$A \cap B \cap C = \{HHH, TTT\},$$

we have

$$\Pr(A \cap B \cap C) = |A \cap B \cap C|/|S| = 2/8 = 1/4.$$

Thus,

$$\Pr(A \cap B \cap C) \neq \Pr(A) \cdot \Pr(B) \cdot \Pr(C)$$

and, therefore, the sequence A, B, C is not mutually independent. Of course, this is not surprising: If both events A and B occur, then event C also occurs.

5.12 Describing Events by Logical Propositions

We have defined an event to be a subset of a sample space. In several examples, however, we have described events in plain English or as logical propositions.

- Since the intersection ($\cap$) of sets corresponds to the conjunction ($\wedge$) of propositions, we often write $A \wedge B$ for the event "both A and B occur".
- Similarly, since the union ($\cup$) of sets corresponds to the disjunction ($\vee$) of propositions, we often write $A \vee B$ for the event "A or B occurs".

5.12.1 Flipping a Coin and Rolling a Die

If we flip a coin and roll a die, the sample space is

$$S = \{H1, H2, H3, H4, H5, H6, T1, T2, T3, T4, T5, T6\}.$$

The events

$$A = \text{"the coin comes up heads"}$$

and

$$B = \text{"the result of the die is even"}$$

correspond to the subsets

$$A = \{H1, H2, H3, H4, H5, H6\}$$

and

$$B = \{H2, H4, H6, T2, T4, T6\}$$

of the sample space S, respectively. The event that both A and B occur is written as $A \wedge B$ and corresponds to the subset

$$A \cap B = \{H2, H4, H6\}$$

of S. The event that A or B occurs is written as $A \vee B$ and corresponds to the subset

$$A \cup B = \{H1, H2, H3, H4, H5, H6, T2, T4, T6\}$$

of S.

Assume that both the coin and the die are fair, and the results of rolling the die and flipping the coin are independent. The probability that both A and B occur, i.e., $\Pr(A \wedge B)$, is equal to $|A \cap B|/|S| = 3/12 = 1/4$. We can also use independence to determine this probability:

$$\Pr(A \wedge B) = \Pr(A) \cdot \Pr(B) = 1/2 \cdot 3/6 = 1/4.$$

Observe that when we determine $\Pr(A)$, we do not consider the entire sample space S. Instead, we consider the coin's sample space, which is $\{H, T\}$. Similarly, when we determine $\Pr(B)$, we consider the die's sample space, which is $\{1, 2, 3, 4, 5, 6\}$.

The probability that A or B occurs, i.e., $\Pr(A \vee B)$, is equal to

$$\Pr(A \vee B) = |A \cup B|/|S| = 9/12 = 3/4.$$

5.12.2 Flipping Coins

Let $n \geq 2$ be an integer and assume we flip n fair coins. For each i with $1 \leq i \leq n$, consider the event

$$A_i = \text{“the } i\text{-th coin comes up heads”}.$$

We assume that the coin flips are independent of each other, by which we mean that the sequence $A_1, A_2, \ldots, A_n$ of events is mutually independent. Consider the event

$$A = A_1 \wedge A_2 \wedge \cdots \wedge A_n.$$

What is $\Pr(A)$, i.e., the probability that all n coins come up heads? Since there are 2^n many possible outcomes for n coin flips and only one of them satisfies event A, this probability is equal to $1/2^n$. Alternatively, we can use independence to determine $\Pr(A)$:

$$\begin{aligned} \Pr(A) &= \Pr\left(A_1 \wedge A_2 \wedge \cdots \wedge A_n\right) \\ &= \Pr\left(A_1\right) \cdot \Pr\left(A_2\right) \cdots \Pr\left(A_n\right). \end{aligned}$$

Since each coin is fair, we have $\Pr\left(A_i\right) = 1/2$ and, thus, we get

$$\Pr(A) = \underbrace{(1/2) \cdot (1/2) \cdots (1/2)}_{n \text{ times}} = (1/2)^n = 1/2^n.$$

5.12.3 The Probability of a Circuit Failing

Consider a circuit C that consists of n components $C_1, C_2, \ldots, C_n$. Let p be a real number with $0 < p < 1$ and assume that any component fails with probability p, independently of the other components. For each i with $1 \leq i \leq n$, consider the event

$$A_i = \text{“component } C_i \text{ fails”}.$$

Let A be the event

$$A = \text{“the entire circuit fails”}.$$

- Assume that the entire circuit fails when at least one component fails. What is $\Pr(A)$, i.e., the probability that the circuit fails? By our assumption, we have
$$A = A_1 \vee A_2 \vee \cdots \vee A_n$$
and, thus, using De Morgan's Law,
$$\overline{A} = \overline{A}_1 \wedge \overline{A}_2 \wedge \cdots \wedge \overline{A}_n.$$
Using independence and Lemmas 5.3.3 and 5.11.2, we get
$$\begin{aligned}
\Pr(A) &= 1 - \Pr\left(\overline{A}\right) \\
&= 1 - \Pr\left(\overline{A}_1 \wedge \overline{A}_2 \wedge \cdots \wedge \overline{A}_n\right) \\
&= 1 - \Pr\left(\overline{A}_1\right) \cdot \Pr\left(\overline{A}_2\right) \cdots \Pr\left(\overline{A}_n\right) \\
&= 1 - \underbrace{(1-p)(1-p)\cdots(1-p)}_{n \text{ times}} \\
&= 1 - (1-p)^n.
\end{aligned}$$
Since $0 < p < 1$, we have $\lim_{n\to\infty} \Pr(A) = 1$. We conclude that for large values of n, it is very likely that the circuit fails.

- Now assume that the entire circuit fails when all components fail. Again, we want to know the probability $\Pr(A)$ that the circuit fails. In this case, we have
$$A = A_1 \wedge A_2 \wedge \cdots \wedge A_n,$$
and we get
$$\begin{aligned}
\Pr(A) &= \Pr\left(A_1 \wedge A_2 \wedge \cdots \wedge A_n\right) \\
&= \Pr\left(A_1\right) \cdot \Pr\left(A_2\right) \cdots \Pr\left(A_n\right) \\
&= \underbrace{p \cdot p \cdots p}_{n \text{ times}} \\
&= p^n.
\end{aligned}$$
Since $0 < p < 1$, we have $\lim_{n\to\infty} \Pr(A) = 0$. Thus, for large values of n, it is very likely that the circuit does not fail.

5.13 Choosing a Random Element in a Linked List

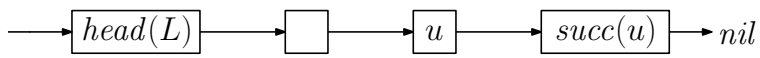

Consider a linked list L. Each node u in L stores a pointer to its successor node $succ(u)$. If u is the last node in L, then u does not have a successor and $succ(u) = nil$. We are also given a pointer to the first node $head(L)$ of L.

Our task is to choose, uniformly at random, a node in L. Thus, if this list has n nodes, then each node must have a probability of $1/n$ of being chosen.

We assume that we are given a function RANDOM: For any integer $i \geq 1$, a call to RANDOM(i) returns a uniformly random element from the set $\{1, 2, \ldots, i\}$; the value returned is independent of all other calls to this function.

To make the problem interesting, we assume that we do not know the value of n, i.e., at the start, we do not know the number of nodes in the list L. Also, we are allowed to only make one pass over this list. We will prove below that the following algorithm solves the problem:

Algorithm CHOOSERANDOMNODE(L)**:**

```
u = head(L);
i = 1;
while u ≠ nil
do r = RANDOM(i);
    if r = 1
    then x = u
    endif;
    u = succ(u);
    i = i + 1
endwhile;
return x
```

In one iteration of the while-loop, the call to RANDOM(i) returns a uniformly random element r from the set $\{1, 2, \ldots, i\}$. If $r = 1$, which happens with probability $1/i$, the value of x is set to the currently visited node. If $r \neq 1$, which happens with probability $1 - 1/i$, the value of x does not change during this iteration of the while-loop. Thus,

- in the first iteration, x is set to the first node of L with probability 1,
- in the second iteration, x is set to the second node of L with probability $1/2$, whereas the value of x does not change with probability $1/2$,
- in the third iteration, x is set to the third node of L with probability $1/3$, whereas the value of x does not change with probability $2/3$,
- in the last iteration, x is set to the last node of L with probability $1/|L|$, whereas the value of x does not change with probability $(|L|-1)/|L|$.

We now prove that the output x of algorithm ChooseRandomNode(L) is a uniformly random node of the list L. Let n denote the number of nodes in L and let v be an arbitrary node in L. We will prove that, after the algorithm has terminated, $x = v$ with probability $1/n$.

Let k be the integer such that v is the k-th node in L; thus, $1 \leq k \leq n$. We observe that, after the algorithm has terminated, $x = v$ if and only if

- during the k-th iteration, the value of x is set to v, and
- for all $i = k+1, k+2, \ldots, n$, during the i-th iteration, the value of x does not change.

Consider the event

$$A = \text{“after the algorithm has terminated, } x = v\text{”}.$$

For each i with $1 \leq i \leq n$, consider the event

$$A_i = \text{“the value of } x \text{ changes during the } i\text{-th iteration”}.$$

Then

$$A = A_k \wedge \overline{A}_{k+1} \wedge \overline{A}_{k+2} \wedge \overline{A}_{k+3} \wedge \cdots \wedge \overline{A}_n.$$

Recall that we assume that the output of the function Random is independent of all other calls to this function. This implies that the events

$A_1, A_2, \ldots, A_n$ are mutually independent. It follows that

$$\begin{aligned}
\Pr(A) &= \Pr\left(A_k \wedge \overline{A}_{k+1} \wedge \overline{A}_{k+2} \wedge \overline{A}_{k+3} \wedge \cdots \wedge \overline{A}_n\right) \\
&= \Pr\left(A_k\right) \cdot \Pr\left(\overline{A}_{k+1}\right) \cdot \Pr\left(\overline{A}_{k+2}\right) \cdot \Pr\left(\overline{A}_{k+3}\right) \cdots \Pr\left(\overline{A}_n\right) \\
&= \frac{1}{k} \cdot \left(1 - \frac{1}{k+1}\right) \cdot \left(1 - \frac{1}{k+2}\right) \cdot \left(1 - \frac{1}{k+3}\right) \cdots \left(1 - \frac{1}{n}\right) \\
&= \frac{1}{k} \cdot \frac{k}{k+1} \cdot \frac{k+1}{k+2} \cdot \frac{k+2}{k+3} \cdots \frac{n-1}{n} \\
&= \frac{1}{n}.
\end{aligned}$$

5.14 Long Runs in Random Bitstrings

Let n be a large integer and assume we flip a fair coin n times, where all flips are mutually independent. If we write 0 for heads and 1 for tails, then we obtain a random bitstring

$$R = r_1 r_2 \ldots r_n.$$

A *run of length* k is a substring of R, all of whose bits are the same. For example, the bitstring

$$00111100101000011000$$

contains, among others, the following substrings in bold,

$$00\mathbf{1111}00101\mathbf{00}01\mathbf{1}000,$$

which are runs of lengths 4, 2, and 1, respectively.

Would you be surprised to see a "long" run in the random bitstring R, say a run of length about $\log n$? Most people will answer this question with "yes". We will prove below, however, that the correct answer is "no": The probability that this happens is about $1-1/n^2$; thus, it converges to 1 when n goes to infinity. In other words, you should be surprised if a random bitstring does *not* contain a run of length about $\log n$.

We choose a positive integer k and consider the event

$$A = \text{“}R \text{ contains a run of length at least } k\text{”}.$$

We are going to prove a lower bound on $\Pr(A)$ in terms of n and k. At the end, we will show that by taking k to be slightly less than $\log n$, we have $\Pr(A) \geq 1 - 1/n^2$.

For each i with $1 \leq i \leq n - k + 1$, we consider the event

$$A_i = \text{“the substring of length } k \text{ starting at position } i \text{ is a run”}.$$

Since a run of length at least k can start at any of the positions $1, 2, \ldots, n - k + 1$, we have

$$A = A_1 \vee A_2 \vee \cdots \vee A_{n-k+1},$$

implying that

$$\Pr(A) = \Pr\left(A_1 \vee A_2 \vee \cdots \vee A_{n-k+1}\right).$$

Observe that the events $A_1, A_2, \ldots, A_{n-k+1}$ are not pairwise disjoint. As a result, the probability on the right-hand side is difficult to analyze; it requires the Principle of Inclusion and Exclusion (see Section 3.5). Because of this, we consider the complement of the event A, i.e., the event

$$\overline{A} = \text{“each run in } R \text{ has length less than } k\text{”}.$$

Using De Morgan's Law, we get

$$\overline{A} = \overline{A}_1 \wedge \overline{A}_2 \wedge \cdots \wedge \overline{A}_{n-k+1},$$

where $\overline{A}_i$ is the complement of A_i, i.e, the event

$$\overline{A}_i = \text{“the substring of length } k \text{ starting at position } i \text{ is not a run”}.$$

It follows that

$$\Pr\left(\overline{A}\right) = \Pr\left(\overline{A}_1 \wedge \overline{A}_2 \wedge \cdots \wedge \overline{A}_{n-k+1}\right). \tag{5.5}$$

We determine $\Pr\left(\overline{A}_i\right)$, by first determining $\Pr\left(A_i\right)$. The event A_i occurs if and only if

$$r_i = r_{i+1} = \cdots = r_{i+k-1} = 0$$

or

$$r_i = r_{i+1} = \cdots = r_{i+k-1} = 1.$$

Since the coin flips are mutually independent, it follows that

$$\Pr\left(A_i\right) = 1/2^k + 1/2^k = 1/2^{k-1}$$

and, therefore,

$$\Pr\left(\overline{A}_i\right) = 1 - \Pr\left(A_i\right) = 1 - 1/2^{k-1}.$$

Is the probability on the right-hand side of (5.5) equal to the product of the individual probabilities? If the events $\overline{A}_1, \overline{A}_2, \ldots, \overline{A}_{n-k+1}$ are mutually independent, then the answer is "yes". However, it should be clear that, for example, the events $\overline{A}_1$ and $\overline{A}_2$ are not independent: If we are told that event A_1 occurs, then the first k bits in the bitstring R are equal; let us say they are all equal to 0. In this case, the probability that event A_2 occurs is equal to the probability that the $(k+1)$-st bit in R is 0, which is equal to $1/2$ and not $1/2^{k-1}$ (assuming that $k \geq 3$). It seems that we are stuck. Fortunately, there is a way out:

Let us assume that the integer k is chosen such that n/k is an integer. We divide the bitstring $R = r_1 r_2 \ldots r_n$ into n/k *blocks*, each having length k. Thus,

- the first block is the substring $r_1 r_2 \ldots r_k$,
- the second block is the substring $r_{k+1} r_{k+2} \ldots r_{2k}$,
- the third block is the substring $r_{2k+1} r_{2k+2} \ldots r_{3k}$,
- the (n/k)-th block is the substring $r_{n-k+1} r_{n-k+2} \ldots r_n$.

For each i with $1 \leq i \leq n/k$, we consider the event

$$B_i = \text{“the } i\text{-th block is a run”}.$$

Thus, the complement of B_i is the event

$$\overline{B}_i = \text{“the } i\text{-th block is not a run”}.$$

Since $B_i = A_{(i-1)k+1}$ and $\overline{B}_i = \overline{A}_{(i-1)k+1}$, we have

$$\Pr\left(\overline{B}_i\right) = 1 - 1/2^{k-1}.$$

Observe that

- the events $\overline{B}_1, \overline{B}_2, \ldots, \overline{B}_{n/k}$ are mutually independent, because the blocks do not overlap, and
- if the event $\overline{A}$ occurs, then the event $\overline{B}_1 \wedge \overline{B}_2 \wedge \cdots \wedge \overline{B}_{n/k}$ also occurs (but, in general, the converse is not true!).

Using Lemma 5.3.6, it follows that

$$\begin{aligned}
\Pr\left(\overline{A}\right) &\leq \Pr\left(\overline{B}_1 \wedge \overline{B}_2 \wedge \cdots \wedge \overline{B}_{n/k}\right) \\
&= \Pr\left(\overline{B}_1\right) \cdot \Pr\left(\overline{B}_2\right) \cdots \Pr\left(\overline{B}_{n/k}\right) \\
&= \left(1 - 1/2^{k-1}\right) \cdot \left(1 - 1/2^{k-1}\right) \cdots \left(1 - 1/2^{k-1}\right) \\
&= \left(1 - 1/2^{k-1}\right)^{n/k}.
\end{aligned}$$

Using the inequality $1 - x \leq e^{-x}$, see (5.3), we get

$$1 - 1/2^{k-1} \leq e^{-1/2^{k-1}} = e^{-2/2^k}$$

and, thus,

$$\Pr\left(\overline{A}\right) \leq \left(e^{-2/2^k}\right)^{n/k} = e^{-2n/(k2^k)}. \tag{5.6}$$

Note that until now, k was arbitrary. We choose k to be

$$k = \log n - 2 \log \log n.$$

Using basic properties of logarithms, see Section 2.4, we will show below that, for this choice of k, the right-hand side in (5.6) is a "nice" function of n.

In Section 2.4, we have seen that

$$2^{\log n} = n$$

and

$$2^{2 \log \log n} = \log^2 n.$$

It follows that

$$2^k = 2^{\log n - 2 \log \log n} = \frac{2^{\log n}}{2^{2 \log \log n}} = \frac{n}{\log^2 n}.$$

Thus,

$$\begin{aligned}
\frac{2n}{k2^k} &= \frac{2 \log^2 n}{k} \\
&= \frac{2 \log^2 n}{\log n - 2 \log \log n} \\
&\geq \frac{2 \log^2 n}{\log n} \\
&= 2 \log n \\
&= 2 \frac{\ln n}{\ln 2} \\
&\geq 2 \ln n,
\end{aligned}$$

implying that

$$\begin{aligned}\Pr\left(\overline{A}\right) &\leq e^{-2n/(k2^k)} \\ &\leq e^{-2\ln n} \\ &= 1/n^2.\end{aligned}$$

We conclude that, for the value of k chosen above,

$$\Pr(A) = 1 - \Pr\left(\overline{A}\right) \geq 1 - 1/n^2.$$

Thus, with probability at least $1 - 1/n^2$, a random bitstring of length n contains a run of length at least $\log n - 2\log\log n$.

We remark that we have been cheating, because we assumed that both k and n/k are integers. Assume that n is of the form 2^{2^m}, for some positive integer m. Then both $\log n$ and $\log\log n$ are integers and, thus, k is an integer as well. In a correct derivation, we divide the bitstring R into $\lfloor n/k \rfloor$ blocks of size k and, if n/k is not an integer, one block of length less than k. We then get

$$\begin{aligned}\Pr\left(\overline{A}\right) &\leq \left(1 - 1/2^{k-1}\right)^{\lfloor n/k \rfloor} \\ &\leq \left(e^{-2/2^k}\right)^{\lfloor n/k \rfloor} \\ &= e^{-2\lfloor n/k \rfloor/2^k}.\end{aligned}$$

As we have seen before, for $k = \log n - 2\log\log n$, we have $2^k = n/\log^2 n$. Since

$$\lfloor n/k \rfloor > n/k - 1,$$

we get

$$\begin{aligned}\frac{2\lfloor n/k \rfloor}{2^k} &> \frac{2(n/k - 1)}{2^k} \\ &= \frac{(2\log^2 n)(n/k - 1)}{n} \\ &= \frac{2\log^2 n}{k} - \frac{2\log^2 n}{n} \\ &\geq 2\ln n - \frac{2\log^2 n}{n}\end{aligned}$$

and, thus,

$$\begin{aligned}
\Pr\left(\overline{A}\right) &\leq e^{-2\lfloor n/k \rfloor/2^k} \\
&\leq e^{-2\ln n + (2\log^2 n)/n} \\
&= e^{-2\ln n} \cdot e^{(2\log^2 n)/n} \\
&= (1/n^2) \cdot \left(1 + O((\log^2 n)/n)\right) \\
&= 1/n^2 + O\left((\log^2 n)/n^3\right).
\end{aligned}$$

This upper bound is larger than the upper bound we had before by only a small additive factor of $O((\log^2 n)/n^3)$.

5.15 Infinite Probability Spaces

In Section 5.2, we defined a sample space to be any non-empty countable set. All sample spaces that we have seen so far are finite. In some cases, infinite (but countable) sample spaces arise in a natural way. To give an example, assume we flip a fair coin repeatedly and independently until it comes up heads for the first time. The sample space S is the set of all sequences of coin flips that can occur. If we denote by T^nH the sequence consisting of n tails followed by one heads, then

$$\begin{aligned}
S &= \{H, TH, TTH, TTTH, TTTTH, \ldots\} \\
&= \{T^nH : n \geq 0\},
\end{aligned}$$

which is indeed an infinite set.

Since the coin is fair and the coin flips are mutually independent, the outcome T^nH has a probability of $(1/2)^{n+1}$, i.e.,

$$\Pr\left(T^nH\right) = (1/2)^{n+1}.$$

Recall that according to Definition 5.2.2, in order for this to be a valid probability function, the sum of all probabilities must be equal to 1, i.e., the infinite series

$$\sum_{n=0}^{\infty} \Pr\left(T^nH\right) = \sum_{n=0}^{\infty} (1/2)^{n+1}$$

must be equal to 1. Since you may have forgotten about infinite series, we recall the definition in the following subsection.

5.15.1 Infinite Series

> The divergent series are the invention of the devil, and it is a shame to base on them any demonstration whatsoever.
>
> — Niels Henrik Abel, 1828

Definition 5.15.1 Let $a_0, a_1, a_2, \ldots$ be an infinite sequence of real numbers. If

$$\lim_{N\to\infty} \sum_{n=0}^{N} a_n = \lim_{N\to\infty} (a_0 + a_1 + a_2 + \cdots + a_N)$$

exists, then we say that the infinite series $\sum_{n=0}^{\infty} a_n$ *converges*. In this case, the value of this infinite series is equal to

$$\sum_{n=0}^{\infty} a_n = \lim_{N\to\infty} \sum_{n=0}^{N} a_n.$$

For example, let x be a real number with $x \neq 1$, and define $a_n = x^n$ for $n \geq 0$. We claim that

$$\sum_{n=0}^{N} a_n = \sum_{n=0}^{N} x^n = 1 + x + x^2 + \cdots + x^N = \frac{1 - x^{N+1}}{1 - x},$$

which can be proved either by induction on N or by verifying that

$$(1 - x)\left(1 + x + x^2 + \cdots + x^N\right) = 1 - x^{N+1}.$$

If $-1 < x < 1$, then $\lim_{N\to\infty} x^{N+1} = 0$ and it follows that

$$\begin{aligned} \sum_{n=0}^{\infty} x^n &= \lim_{N\to\infty} \sum_{n=0}^{N} x^n \\ &= \lim_{N\to\infty} \frac{1 - x^{N+1}}{1 - x} \\ &= \frac{1}{1 - x}. \end{aligned}$$

We have proved the following result:

Lemma 5.15.2 *If x is a real number with $-1 < x < 1$, then*

$$\sum_{n=0}^{\infty} x^n = \frac{1}{1-x}.$$

Now we can return to the coin flipping example that we saw in the beginning of Section 5.15. If we take $x = 1/2$ in Lemma 5.15.2, then we get

$$\begin{aligned}
\sum_{n=0}^{\infty} \Pr(T^n H) &= \sum_{n=0}^{\infty} (1/2)^{n+1} \\
&= (1/2) \sum_{n=0}^{\infty} (1/2)^n \\
&= (1/2) \cdot \frac{1}{1-1/2} \\
&= 1.
\end{aligned}$$

Thus, we indeed have a valid probability function on the infinite sample space $S = \{T^n H : n \geq 0\}$.

> The limit does not exist.
>
> — Cady Heron (played by Lindsay Lohan),
> — *Mean Girls*, 2004

We have seen in Lemma 5.15.2 that the infinite series $\sum_{n=0}^{\infty} x^n$ converges if $-1 < x < 1$. It is not difficult to see that for all other values of x, the limit

$$\lim_{N \to \infty} \sum_{n=0}^{N} x^n$$

does not exist. As a result, if $x \geq 1$ or $x \leq -1$, the infinite series $\sum_{n=0}^{\infty} x^n$ does not converge. Another example of an infinite series that does not converge is

$$\sum_{n=1}^{\infty} 1/n = 1 + 1/2 + 1/3 + 1/4 + \cdots$$

In Section 6.8.3, we will prove that

$$\sum_{n=1}^{N} 1/n = 1 + 1/2 + 1/3 + 1/4 + \cdots + 1/N$$

is about $\ln N$. It follows that

$$\lim_{N\to\infty} \sum_{n=0}^{N} 1/n$$

is about

$$\lim_{N\to\infty} \ln N,$$

which clearly does not exist.

5.15.2 Who Flips the First Heads

Consider a game in which two players P_1 and P_2 take turns flipping, independently, a fair coin. Thus, first P_1 flips the coin, then P_2 flips the coin, then P_1 flips the coin, then P_2 flips the coin, etc. The player who flips heads first is the winner of the game.

Who is more likely to win this game? Our intuition says that P_1 has an advantage, because he is the player who starts: If the first flip is heads, then the game is over and P_1 wins. We will prove below that this intuition is correct: P_1 has a probability of $2/3$ of winning the game and, thus, the winning probability of P_2 is only $1/3$.

The sample space S is the set of all sequences of coin flips that can occur. Since the game is over as soon as a heads is flipped, we have

$$S = \{T^n H : n \geq 0\}.$$

Since P_1 starts, the event

$$A = \text{“}P_1 \text{ wins the game”}$$

corresponds to the subset

$$A = \{T^n H : n \geq 0 \text{ and } n \text{ is even}\},$$

which we rewrite as

$$A = \{T^{2m} H : m \geq 0\}.$$

The probability that P_1 wins the game is equal to $\Pr(A)$. How do we determine this probability? According to (5.1) in Section 5.2,

$$\Pr(A) = \sum_{\omega \in A} \Pr(\omega).$$

Since each outcome ω in A is of the form $T^{2m}H$, we have

$$\Pr(A) = \sum_{m=0}^{\infty} \Pr\left(T^{2m}H\right).$$

Thus, we have

$$\begin{aligned}
\Pr(A) &= \sum_{m=0}^{\infty} \Pr\left(T^{2m}H\right) \\
&= \sum_{m=0}^{\infty} (1/2)^{2m+1} \\
&= (1/2) \sum_{m=0}^{\infty} (1/2)^{2m} \\
&= (1/2) \sum_{m=0}^{\infty} (1/4)^{m}.
\end{aligned}$$

By taking $x = 1/4$ in Lemma 5.15.2, we get

$$\Pr(A) = (1/2) \cdot \frac{1}{1 - 1/4} = 2/3.$$

Let B be the event

$$B = \text{“}P_2 \text{ wins the game”}.$$

Since either P_1 or P_2 wins the game, we have

$$\Pr(B) = 1 - \Pr(A) = 1 - 2/3 = 1/3.$$

Let us verify, using an infinite series, that $\Pr(B)$ is indeed equal to $1/3$. The event B corresponds to the subset

$$B = \{T^n H : n \geq 0 \text{ and } n \text{ is odd}\},$$

which we rewrite as

$$B = \{T^{2m+1}H : m \geq 0\}.$$

The probability that P_2 wins the game is thus equal to

$$\begin{aligned}
\Pr(B) &= \sum_{m=0}^{\infty} \Pr\left(T^{2m+1}H\right) \\
&= \sum_{m=0}^{\infty} (1/2)^{2m+2} \\
&= (1/4) \sum_{m=0}^{\infty} (1/2)^{2m} \\
&= (1/4) \sum_{m=0}^{\infty} (1/4)^{m} \\
&= (1/4) \cdot \frac{1}{1-1/4} = 1/3.
\end{aligned}$$

5.15.3 Who Flips the Second Heads

Let us change the game from the previous subsection: Again, the two players P_1 and P_2 take turns flipping, independently, a fair coin, where P_1 starts. The game ends as soon as a second heads comes up. The player who flips the second heads wins the game.

Before you continue reading: Who do you think has a higher probability of winning this game?

In this game, a sequence of coin flips can occur if and only if (i) the sequence contains exactly two heads and (ii) the last element in the sequence is heads. Thus, the sample space S is given by

$$S = \{T^m H T^n H : m \geq 0, n \geq 0\}.$$

The event

$$A = \text{“}P_1 \text{ wins the game”}$$

corresponds to the subset

$$A = \{T^m H T^n H : m \geq 0, n \geq 0,\ m+n \text{ is odd}\}.$$

Below, we will determine $\Pr(A)$, i.e., the probability that P_1 wins the game.

We split the event A into two events

$$A_1 = \text{“}P_1 \text{ flips both the first and the second heads”}$$

and

$$A_2 = \text{“}P_2 \text{ flips the first heads and } P_1 \text{ flips the second heads”}.$$

If we write these two events as subsets of the sample space S, we get

$$\begin{aligned} A_1 &= \{T^m H T^n H : m \geq 0, n \geq 0,\ m \text{ is even and } n \text{ is odd}\} \\ &= \{T^{2k} H T^{2\ell+1} H : k \geq 0, \ell \geq 0\} \end{aligned}$$

and

$$\begin{aligned} A_2 &= \{T^m H T^n H : m \geq 0, n \geq 0,\ m \text{ is odd and } n \text{ is even}\} \\ &= \{T^{2k+1} H T^{2\ell} H : k \geq 0, \ell \geq 0\}. \end{aligned}$$

Observe that $A_1 \cap A_2 = \emptyset$ and $A = A_1 \cup A_2$, implying that

$$\Pr(A) = \Pr(A_1) + \Pr(A_2).$$

We determine the two probabilities on the right-hand side.

We have

$$\begin{aligned} \Pr(A_1) &= \sum_{k=0}^{\infty} \sum_{\ell=0}^{\infty} \Pr\left(T^{2k} H T^{2\ell+1} H\right) \\ &= \sum_{k=0}^{\infty} \sum_{\ell=0}^{\infty} (1/2)^{2k+2\ell+3} \\ &= (1/2^3) \sum_{k=0}^{\infty} (1/2)^{2k} \sum_{\ell=0}^{\infty} (1/2)^{2\ell} \\ &= (1/8) \sum_{k=0}^{\infty} (1/4)^k \sum_{\ell=0}^{\infty} (1/4)^{\ell} \\ &= (1/8) \sum_{k=0}^{\infty} (1/4)^k \cdot \frac{1}{1-1/4} \\ &= (1/6) \sum_{k=0}^{\infty} (1/4)^k \\ &= (1/6) \cdot \frac{1}{1-1/4} \\ &= 2/9 \end{aligned}$$

and

$$\begin{aligned}\Pr(A_2) &= \sum_{k=0}^{\infty}\sum_{\ell=0}^{\infty}\Pr\left(T^{2k+1}HT^{2\ell}H\right)\\ &= \sum_{k=0}^{\infty}\sum_{\ell=0}^{\infty}(1/2)^{2k+2\ell+3}\\ &= 2/9.\end{aligned}$$

Thus, the probability that P_1 wins the game is equal to

$$\begin{aligned}\Pr(A) &= \Pr(A_1)+\Pr(A_2)\\ &= 2/9+2/9\\ &= 4/9.\end{aligned}$$

The probability that P_2 wins the game is equal to

$$1-\Pr(A)=5/9.$$

Thus, P_2 has a slightly larger probability of winning the game.

You will agree that this was a painful way of determining $\Pr(A)$. In Exercise 5.91, you will see an easier way to determine this probability: The game of this subsection can be seen as two rounds of the game in Section 5.15.2. This observation, together with the Law of Total Probability (Theorem 5.9.1) leads to an easier way to prove that $\Pr(A)=4/9$.

5.16 Exercises

5.1 Consider a coin that has 0 on one side and 1 on the other side. We flip this coin once and roll a die twice, and are interested in the product of the three numbers.

- What is the sample space?
- How many possible events are there?
- If both the coin and the die are fair, how would you define the probability function Pr for this sample space?

5.2 Consider the sample space $S = \{a, b, c, d\}$ and a probability function $\Pr : S \to \mathbb{R}$ on S. Consider the events $A = \{a\}$, $B = \{a, b\}$, $C = \{a, b, c\}$, and $D = \{b, d\}$. You are given that $\Pr(A) = 1/10$, $\Pr(B) = 1/2$, and $\Pr(C) = 7/10$. Determine $\Pr(D)$.

5.3 Let n be a positive integer. We flip a fair coin $2n$ times and consider the possible outcomes, which are strings of length $2n$ with each character being H (= heads) or T (= tails). Thus, we take the sample space S to be the set of all such strings. Since our coin is fair, each string of S should have the same probability. Thus, we define $\Pr(s) = 1/|S|$ for each string s in S. In other words, we have a uniform probability space.

You are asked to determine the probability that in the sequence of $2n$ flips, the coin comes up heads exactly n times:

- What is the event A that describes this?
- Determine $\Pr(A)$.

5.4 A cup contains two pennies (P), one nickel (N), and one dime (D). You choose one coin uniformly at random, and then you choose a second coin from the remaining coins, again uniformly at random.

- Let S be the sample space consisting of all ordered pairs of letters P, N, and D that represent the possible outcomes. Write out all elements of S.
- Determine the probability for each element in this sample space.

5.5 You are given a box that contains the 8 lowercase letters a, b, c, d, e, f, g, h and the 5 uppercase letters V, W, X, Y, Z.

In this exercise, we will consider two ways to choose 4 random letters from the box. In the first way, we do uniform sampling without replacement, whereas in the second way, we do uniform sampling with replacement. For each case, you are asked to determine the probability that the 4-th letter chosen is an uppercase letter. Before starting this exercise, spend a few minutes and guess for which case this probability is smaller.

- You choose 4 letters from the box: These letters are chosen in 4 steps, and in each step, you choose a uniformly random letter from the box; this letter is removed from the box.

  - What is the sample space?
  - Consider the event

    $$A = \text{“the 4-th letter chosen is an uppercase letter ”}.$$

    Determine $\Pr(A)$.

- You choose 4 letters from the box: These letters are chosen in 4 steps, and in each step, you choose a uniformly random letter from the box; this letter is *not* removed from the box.
  - What is the sample space?
  - Consider the event

    $$B = \text{“the 4-th letter chosen is an uppercase letter”}.$$

    Determine $\Pr(B)$.

5.6 You flip a fair coin, independently, six times.

- What is the sample space?
- Consider the events

$$\begin{aligned} A &= \text{“the coin comes up heads at least four times”}, \\ B &= \text{“the number of heads is equal to the number of tails”}, \\ C &= \text{“there are at least four consecutive heads”}. \end{aligned}$$

Determine $\Pr(A)$, $\Pr(B)$, $\Pr(C)$, $\Pr(A \mid B)$, and $\Pr(C \mid A)$.

5.7 Let $k \geq 2$ be an integer and consider the sample space S consisting of all sequences of k characters, where each character is one of the digits $0, 1, 2, \ldots, 9$.

If we choose a sequence s uniformly at random from the sample space S, what is the probability that none of the digits in s is equal to 5?

5.8 You are given a red coin and a blue coin. Both coins have the number 1 on one side and the number 2 on the other side. You flip both coins once (independently of each other) and take the sum of the two results. Consider the events

$$\begin{aligned} A &= \text{“the sum of the results equals 2”}, \\ B &= \text{“the sum of the results equals 3”}, \\ C &= \text{“the sum of the results equals 4”}. \end{aligned}$$

- Assume both coins are fair. Determine $\Pr(A)$, $\Pr(B)$, and $\Pr(C)$.
- Let p and q be real numbers with $0 < p < 1$ and $0 < q < 1$. Assume the red coin comes up "1" with probability p and the blue coin comes up "1" with probability q. Is it possible to choose p and q such that

$$\Pr(A) = \Pr(B) = \Pr(C)?$$

5.9 Let $p_1, p_2, \ldots, p_6, q_1, q_2, \ldots, q_6$ be real numbers such that each p_i is strictly positive, each q_i is strictly positive, and $p_1+p_2+\cdots+p_6 = q_1+q_2+\cdots+q_6 = 1$.

You are given a red die and a blue die. For any i with $1 \leq i \leq 6$, if you roll the red die, then the result is i with probability p_i, and if you roll the blue die, then the result is i with probability q_i.

You roll each die once (independently of each other) and take the sum of the two results. For any $s \in \{2, 3, \ldots, 12\}$, consider the event

$$A_s = \text{"the sum of the results equals } s\text{"}.$$

- Let $x > 0$ and $y > 0$ be real numbers. Prove that

$$\frac{x}{y} + \frac{y}{x} \geq 2.$$

  Hint: Rewrite this inequality until you get an equivalent inequality which obviously holds.

- Assume that $\Pr(A_2) = \Pr(A_{12})$ and denote this common value by a. Prove that

$$\Pr(A_7) \geq 2a.$$

- Is it possible to choose $p_1, p_2, \ldots, p_6, q_1, q_2, \ldots, q_6$ such that for any $s \in \{2, 3, \ldots, 12\}$, $\Pr(A_s) = 1/11$?

5.10 The Fibonacci numbers are defined as follows: $f_0 = 0$, $f_1 = 1$, and $f_n = f_{n-1} + f_{n-2}$ for $n \geq 2$.

Let n be a large integer. A *Fibonacci die* is a die that has f_n faces. Such a die is fair: If we roll it, each face is on top with the same probability $1/f_n$. There are three different types of Fibonacci dice:

- D_1: f_{n-2} of its faces show the number 1 and the other f_{n-1} faces show the number 4.

- D_2: Each face shows the number 3.
- D_3: f_{n-2} of its faces show the number 5 and the other f_{n-1} faces show the number 2.

Assume we roll each of D_1, D_2, and D_3 once, independently of each other. Let R_1, R_2, and R_3 be the numbers on the top faces of D_1, D_2, and D_3, respectively. Determine

$$\Pr(R_1 > R_2)$$

and

$$\Pr(R_2 > R_3),$$

and show that

$$\Pr(R_3 > R_1) = \frac{f_{n-2} f_{n+1}}{f_n^2}.$$

5.11 You are given a fair die. If you roll this die repeatedly, then the results of the rolls are independent of each other.

- You roll the die 6 times. Consider the event

  $$A = \text{“there is at least one 6 in this sequence of 6 rolls”}.$$

  Determine $\Pr(A)$.

- You roll the die 12 times. Consider the event

  $$B = \text{“there are at least two 6's in this sequence of 12 rolls”}.$$

  Determine $\Pr(B)$.

- You roll the die 18 times. Consider the event

  $$C = \text{“there are at least three 6's in this sequence of 18 rolls”}.$$

  Determine $\Pr(C)$.

Before starting this exercise, spend a few minutes and guess which of these three probabilities is the smallest.

5.12 When Tri is a big boy, he wants to have four children. Assuming that the genders of these children are uniformly random, which of the following three events has the highest probability?

1. All four kids are of the same gender.
2. Exactly three kids are of the same gender.
3. Two kids are boys and two kids are girls.

5.13 A group of ten people sits down, uniformly at random, around a table. Lindsay and Simon are part of this group. Determine the probability that Lindsay and Simon sit next to each other.

5.14 Consider five people, each of which has a uniformly random and independent birthday. (We ignore leap years.) Consider the event

$$A = \text{“at least three people have the same birthday”}.$$

Determine $\Pr(A)$.

5.15 Donald Trump wants to hire two secretaries. There are n applicants $a_1, a_2, \ldots, a_n$, where $n \geq 2$ is an integer. Each of these applicants has a uniformly random birthday, and all birthdays are mutually independent. (We ignore leap years.)

Since Donald is too busy making America great again, he does not have time to interview the applicants. Instead, he uses the following strategy: If there is an index i such that a_i and a_{i+1} have the same birthday, then he chooses the smallest such index i and hires a_i and a_{i+1}. In this case, the hiring process is a *tremendous success*. If such an index i does not exist, then nobody is hired and the hiring process is a *total disaster*.

Determine the probability that the hiring process is a tremendous success.

5.16

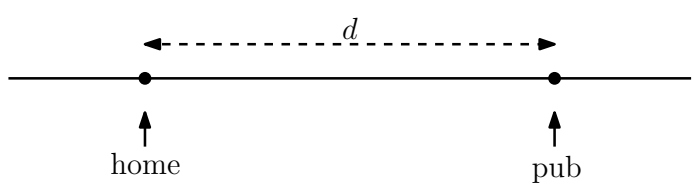

Let d and n be integers such that $d \geq 1$, $n \geq d$, and $n + d$ is even. You live on Somerset Street and want to go to your local pub, which is also located on Somerset Street, at distance d to the east from your home.

You use the following strategy:

- Initially, you are at your home.
- For each $i = 1, 2, \ldots, n$, you do the following:
  - You flip a fair and independent coin.
  - If the coin comes up heads, you walk a distance 1 to the east.
  - If the coin comes up tails, you walk a distance 1 to the west.

Consider the event

$$A = \text{“after these } n \text{ steps, you are at your local pub”}.$$

Prove that

$$\Pr(A) = \binom{n}{\frac{n+d}{2}} / 2^n.$$

5.17 In Section 5.4.1, we have seen the different cards that are part of a standard deck of cards.

- You choose 2 cards uniformly at random from the 13 spades in a deck of 52 cards. Determine the probability that you choose an Ace and a King.
- You choose 2 cards uniformly at random from a deck of 52 cards. Determine the probability that you choose an Ace and a King.
- You choose 2 cards uniformly at random from a deck of 52 cards. Determine the probability that you choose an Ace and a King of the same suit.

5.18 In Section 5.4.1, we have seen the different cards that are part of a standard deck of cards.

A *hand of cards* is a subset consisting of five cards. A hand of cards is called a *straight*, if the ranks of these five cards are consecutive and the cards are not all of the same suit.

An Ace and a 2 are considered to be consecutive, whereas a King and an Ace are also considered to be consecutive. For example, each of the three hands below is a straight:

$$8\spadesuit, 9\heartsuit, 10\diamondsuit, J\spadesuit, Q\clubsuit$$

$$A\diamondsuit, 2\heartsuit, 3\spadesuit, 4\spadesuit, 5\clubsuit$$
$$10\diamondsuit, J\heartsuit, Q\spadesuit, K\spadesuit, A\clubsuit$$

- Assume you get a uniformly random hand of cards. Determine the probability that this hand is a straight.

5.19 Three people P_1, P_2, and P_3 are in a dark room. Each person has a bag containing one red hat and one blue hat. Each person chooses a uniformly random hat from her bag and puts it on her head. Afterwards, the lights are turned on.

Each person does not know the color of her hat, but can see the colors of the other two hats. Each person P_i can do one of the following:

- Person P_i announces "my hat is red".
- Person P_i announces "my hat is blue".
- Person P_i says "I pass".

The game is a *success* if at least one person announces the correct color of her hat and no person announces the wrong color of her hat. (If a person passes, then she does not announce any color.)

- Assume person P_1 announces "my hat is red" and both P_2 and P_3 pass. Consider the event

  $$A = \text{“the game is a success”}.$$

  Determine $\Pr(A)$.

- Assume each person P_i does the following:
  - If the two hats that P_i sees have different colors, then P_i passes.
  - If the two hats that P_i sees are both red, then P_i announces "my hat is blue".
  - If the two hats that P_i sees are both blue, then P_i announces "my hat is red".

  Consider the event

  $$B = \text{“the game is a success”}.$$

  Determine $\Pr(B)$.

5.20 Let A be an event in some probability space $(S, \Pr)$. You are given that the events A and A are independent[2]. Determine $\Pr(A)$.

5.21 You are given three events A, B, and C in some probability space $(S, \Pr)$. Is the following true or false?

$$\Pr\left(A \cap \overline{B} \cap \overline{C}\right) = \Pr(A \cup B \cup C) - \Pr(B) - \Pr(C) + \Pr\left(B \cap C\right).$$

5.22 Let S be a set consisting of 6 positive integers and 8 negative integers. Choose a 4-element subset of S uniformly at random, and multiply the elements in this subset. Denote the product by x. Determine the probability that $x > 0$.

5.23 Prove the inequality in (5.3), i.e., prove that

$$1 - x \leq e^{-x}$$

for all real numbers x.

5.24 Let $(S, \Pr)$ be a probability space and let B be an event with $\Pr(B) > 0$. Consider the function $\Pr' : S \to \mathbb{R}$ by

$$\Pr'(\omega) = \begin{cases} \frac{\Pr(\omega)}{\Pr(B)} & \text{if } \omega \in B, \\ 0 & \text{if } \omega \notin B. \end{cases}$$

- Prove that $\Pr'$ is a probability function on S according to Definition 5.2.2.
- Prove that for any event A,

$$\Pr'(A) = \frac{\Pr(A \cap B)}{\Pr(B)}.$$

5.25 Consider two events A and B in some probability space $(S, \Pr)$.

- Assume that $\Pr(A) = 1/2$ and $\Pr\left(B \mid \overline{A}\right) = 3/5$. Determine $\Pr(A \cup B)$.
- Assume that $\Pr(A \cup B) = 5/6$ and $\Pr\left(\overline{A} \mid \overline{B}\right) = 1/3$. Determine $\Pr(B)$.

[2]This is not a typo.

5.26 Give an example of a sample space S and six events A, B, C, D, E, and F such that

- $\Pr(A \mid B) = \Pr(A)$,
- $\Pr(C \mid D) < \Pr(C)$,
- $\Pr(E \mid F) > \Pr(E)$.

Hint: The sequence of six events may contain duplicates. Try to make the sample space S as small as you can.

5.27 You roll a fair die twice. Consider the events

$$\begin{aligned} A &= \text{“the sum of the two rolls is 7”}, \\ B &= \text{“the result of the first roll is 4”}. \end{aligned}$$

Determine the conditional probabilities $\Pr(A \mid B)$ and $\Pr(B \mid A)$.

5.28 You flip a fair coin three times. Consider the four events (recall that zero is even)

$$\begin{aligned} A &= \text{“the coin comes up heads an odd number of times”}, \\ B &= \text{“the coin comes up heads an even number of times”}, \\ C &= \text{“the coin comes up tails an odd number of times”}, \\ D &= \text{“the coin comes up tails an even number of times”}. \end{aligned}$$

- Determine $\Pr(A)$, $\Pr(B)$, $\Pr(C)$, $\Pr(D)$, $\Pr(A \mid C)$, and $\Pr(A \mid D)$.
- Are there any two events in the sequence A, B, C, and D that are independent?

5.29 Consider a box that contains four beer bottles b_1, b_2, b_3, b_4 and two cider bottles c_1, c_2. You choose a uniformly random bottle from the box (and do not put it back), after which you again choose a uniformly random bottle from the box.

Consider the events

$$\begin{aligned} A &= \text{“the first bottle chosen is a beer bottle”}, \\ B &= \text{“the second bottle chosen is a beer bottle”}. \end{aligned}$$

- What is the sample space?
- For each element ω in your sample space, determine $\Pr(\omega)$.
- Determine $\Pr(A)$.
- Determine $\Pr(B)$.
- Are the events A and B independent?

5.30 A standard deck of 52 cards contains 13 spades (♠), 13 hearts (♡), 13 clubs (♣), and 13 diamonds (♢). You choose a uniformly random card from this deck. Consider the events

$$\begin{aligned} A &= \text{“the chosen card is a clubs or a diamonds card”}, \\ B &= \text{“the chosen card is a clubs or a hearts card”}, \\ C &= \text{“the chosen card is a clubs or a spades card”}. \end{aligned}$$

- Are the events A, B, and C pairwise independent?
- Are the events A, B, and C mutually independent?

5.31 You roll a fair die twice. Consider the events

$$\begin{aligned} A &= \text{“the sum of the results is at least 9”}, \\ B &= \text{“at least one of the two rolls results in 2”}, \\ C &= \text{“at least one of the two rolls results in 5”}. \end{aligned}$$

- Determine $\Pr(A)$, $\Pr(B)$, and $\Pr(C)$.
- Determine $\Pr(B \mid C)$.
- Are the events A and B independent?
- Are the events A and C independent?

5.32 A hand of 13 cards is chosen uniformly at random from a standard deck of 52 cards. Consider the events

$$\begin{aligned} A &= \text{“the hand has at least one Ace”}, \\ B &= \text{“the hand has at least two Aces”}, \\ C &= \text{“the hand has the Ace of spades”}. \end{aligned}$$

Determine the conditional probabilities $\Pr(A \mid B)$, $\Pr(B \mid A)$, and $\Pr(B \mid C)$.

5.33 We take a uniformly random permutation of a standard deck of 52 cards, so that each permutation has a probability of $1/52!$. Consider the events

$$\begin{aligned} A &= \text{“the top card is an Ace”}, \\ B &= \text{“the bottom card is the Ace of spades”}, \\ C &= \text{“the bottom card is the Queen of spades”}. \end{aligned}$$

Determine the conditional probabilities $\Pr(A \mid B)$ and $\Pr(A \mid C)$.

5.34 Consider two dice, each one having one face showing the letter a, two faces showing the letter b, and the remaining three faces showing the letter c. You roll each die once, independently of the other die.

- What is the sample space?
- Consider the events

  $$\begin{aligned} A &= \text{“at least one of the two dice shows the letter } b \text{ on its top face”}, \\ B &= \text{“both dice show the same letter on their top faces”}. \end{aligned}$$

  Determine $\Pr(A)$, $\Pr(B)$, and $\Pr(A \mid B)$.

5.35 You flip a fair coin, independently, three times. Consider the events

$$\begin{aligned} A &= \text{“the first flip results in heads”}, \\ B &= \text{“the coin comes up heads exactly once”}. \end{aligned}$$

Determine the conditional probabilities $\Pr(A \mid B)$ and $\Pr(B \mid A)$.

5.36 You roll a fair die twice. Consider the events

$$\begin{aligned} A &= \text{“the sum of the results is even”}, \\ B &= \text{“the sum of the results is at least 10”}. \end{aligned}$$

Determine the conditional probability $\Pr(A \mid B)$.

5.37 You flip a fair coin seven times, independently of each other. Consider the events

$$\begin{aligned} A &= \text{“the number of heads is at least six”}, \\ B &= \text{“the number of heads is at least five”}, \\ C &= \text{“the number of tails is at least two”}, \\ D &= \text{“the number of heads is at least four”}. \end{aligned}$$

Determine the conditional probabilities $\Pr(A \mid B)$ and $\Pr(C \mid D)$.

5.38 Consider the set $Y = \{1, 2, 3, \ldots, 10\}$. We choose, uniformly at random, a 6-element subset X of Y. Consider the events

$$\begin{aligned} A &= \text{“5 is an element of } X\text{”}, \\ B &= \text{“6 is an element of } X\text{”}, \\ C &= \text{“6 is an element of } X \text{ or 7 is an element of } X\text{”}. \end{aligned}$$

- Determine $\Pr(A)$, $\Pr(B)$, and $\Pr(C)$.
- Determine $\Pr(A \mid B)$, $\Pr(A \mid C)$, and $\Pr(B \mid C)$.

5.39 Let A and B be two events in some probability space $(S, \Pr)$ such that $\Pr(A) = 2/5$ and $\Pr\left(\overline{A \cup B}\right) = 3/10$.

- Assume that A and B are disjoint. Determine $\Pr(B)$.
- Assume that A and B are independent. Determine $\Pr(B)$.

5.40 In this exercise, we assume that, when a child is born, its gender is uniformly random, its day of birth is uniformly random, the gender and day of birth are independent of each other and independent of other children.

Anil Maheshwari has two children. You are given that at least one of Anil's kids is a boy who was born on a Sunday. Determine the probability that Anil has two boys.

5.41 Elisa and Nick go to Tan Tran's Darts Bar. When Elisa throws a dart, she hits the dartboard with probability p. When Nick throws a dart, he hits the dartboard with probability q. Here, p and q are real numbers with $0 < p < 1$ and $0 < q < 1$. Elisa and Nick throw one dart each, independently of each other. Consider the events

$$\begin{aligned} E &= \text{“Elisa's dart hits the dartboard”}, \\ N &= \text{“Nick's dart hits the dartboard”}. \end{aligned}$$

Determine $\Pr(E \mid E \cup N)$ and $\Pr(E \cap N \mid E \cup N)$.

5.42

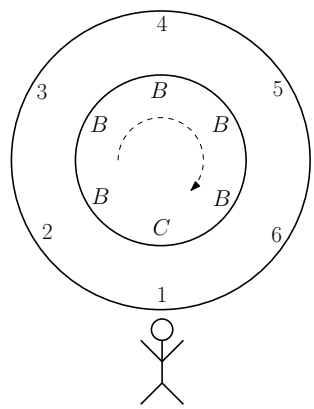

As everyone knows, Elisa Kazan loves to drink cider. You may not be aware that Elisa is not a big fan of beer.

Consider a round table that has six seats numbered $1, 2, 3, 4, 5, 6$. Elisa is sitting in seat 1. On top of the table, there is a rotating tray[3]. On this tray, there are five bottles of beer (B) and one bottle of cider (C), as in the figure below. After the tray has been spun, there is always a bottle exactly in front of Elisa. (In other words, you can only spin the tray by a multiple of 60 degrees.) Moreover, Elisa can only see the bottle that is in front of her.

Elisa spins the tray uniformly at random in clockwise order. After the tray has come to a rest, there is a bottle of beer in front of her. Since Elisa is obviously not happy, she gets a second chance, i.e., Elisa can choose between one of the following two options:

1. Spin the tray again uniformly at random and independently of the first spin. After the tray has come to a rest, Elisa must drink the bottle that is in front of her.

2. Rotate the tray one position (i.e., 60 degrees) in clockwise order, after which Elisa must drink the bottle that is in front of her.

- Elisa decides to go for the first option. Determine the probability that she drinks the bottle of cider.

- Elisa decides to go for the second option. Determine the probability that she drinks the bottle of cider.

5.43 You are given three dice D_1, D_2, and D_3:

[3]According to Wikipedia, such a tray is called a Lazy Susan or Lazy Suzy. You may have seen them in Chinese restaurants.

- Die D_1 has 0 on two of its faces and 1 on the other four faces.
- Die D_2 has 0 on all six faces.
- Die D_3 has 1 on all six faces.

You throw these three dice in a box so that they end up at uniformly random orientations. You pick a uniformly random die in the box and observe that it has 0 on its top face. Determine the probability that the die that you picked is D_1.
Hint: You want to determine $\Pr(A \mid B)$, where A is the event that you pick D_1 and B is the event that you see a 0 on the top face of the die that you picked. There are different ways to define the sample space S. One way is to take

$$S = \{(D_1, 0), (D_1, 1), (D_2, 0), (D_3, 1)\},$$

where, for example, $(D_1, 1)$ is the outcome in which you observe 1 on top of die D_1. Note that this is not a uniform probability space.

5.44 According to Statistics Canada, a random person in Canada has

- a probability of 4/5 to live to at least 70 years old and
- a probability of 1/2 to live to at least 80 years old.

John (a random person in Canada) has just celebrated his 70-th birthday. What is the probability that John will celebrate his 80-th birthday?

5.45 Nick is taking the course SPID 2804 (The Effect of Spiderman on the Banana Industry). The final exam for this course consists of one true/false question. To answer this question, Nick uses the following approach:

1. If Nick knows that the answer to the question is "true", he answers "true".
2. If Nick knows that the answer is "false", he answers "false".
3. If Nick does not know the answer, he flips a fair coin.
   (a) If the coin comes up heads, he answers "true".
   (b) If the coin comes up tails, he answers "false".

You are given that Nick knows the answer to the question with probability 0.8. Consider the event

$$A = \text{“Nick gives the correct answer to the question”}.$$

Determine $\Pr(A)$.

5.46 Let A and B be events in some probability space $(S, \Pr)$, such that $\Pr(A) \neq 0$ and $\Pr(B) \neq 0$. Use the definition of conditional probability to prove *Bayes' Theorem*:

$$\Pr(A \mid B) = \frac{\Pr(B \mid A) \cdot \Pr(A)}{\Pr(B)}.$$

5.47 Medical doctors have developed a test for detecting disease X.

- The test is 98% effective on people who have X: If a person has X, then with probability 0.98, the test says that the person indeed has X.
- The test gives a false reading for 3% of the population without the disease: If a person does not have X, then with probability 0.03, the test says that the person does have X.
- It is known that 0.1% of the population has X.

Assume we choose a person uniformly at random from the population and test this person for disease X.

- Determine the probability that the test says that the person has X.
- Assume the test says that the person has X. Use Exercise 5.46 to determine the probability that the person indeed has X.

5.48 In this exercise, we consider a standard deck of 52 cards.

- We choose, uniformly at random, one card from the deck. Consider the events

$$\begin{aligned} A &= \text{“the rank of the chosen card is Ace”}, \\ B &= \text{“the suit of the chosen card is diamonds”}. \end{aligned}$$

  Are the events A and B independent?

- Assume we remove the Queen of hearts from the deck. We choose, uniformly at random, one card from the remaining 51 cards. Consider the events

$$\begin{aligned} C &= \text{“the rank of the chosen card is Ace”}, \\ D &= \text{“the suit of the chosen card is diamonds”}. \end{aligned}$$

  Are the events C and D independent?

5.49 Let $n \geq 2$ and $m \geq 1$ be integers and consider two sets A and B, where A has size n and B has size m. We choose a uniformly random function $f : A \to B$. For any two integers i and k with $1 \leq i \leq n$ and $1 \leq k \leq m$, consider the event

$$A_{ik} = \text{“}f(i) = k\text{”}.$$

- For two integers i and k, determine $\Pr(A_{ik})$.
- For two distinct integers i and j, and for an integer k, are the two events A_{ik} and A_{jk} independent?

5.50 Consider three events A, B, and C in some probability space $(S, \Pr)$, and assume that $\Pr(B \cap C) \neq 0$ and $\Pr(C) \neq 0$. Prove that

$$\Pr(A \cap B \cap C) = \Pr(A \mid B \cap C) \cdot \Pr(B \mid C) \cdot \Pr(C).$$

5.51 You have a fair die and do the following experiment:

- Roll the die once; let x be the outcome.
- Roll the die x times (independently); let y be the smallest outcome of these x rolls.
- Roll the die y times (independently); let z be the largest outcome of these y rolls.

Use Exercise 5.50 to determine

$$\Pr(x = 1 \text{ and } y = 2 \text{ and } z = 3).$$

5.52 A standard deck of 52 cards has four Aces.

- You get a uniformly random hand of three cards. Consider the event

$$A = \text{“the hand consists of three Aces”}.$$

  Determine $\Pr(A)$.

- You get three cards, which are chosen one after another. Each of these three cards is chosen uniformly at random from the current deck of cards. (When a card has been chosen, it is removed from the current deck.) Consider the events

$$B = \text{“all three cards are Aces”}$$

  and, for $i = 1, 2, 3$,

$$B_i = \text{“the } i\text{-th card is an Ace.”}$$

  Express the event B in terms of B_1, B_2, and B_3, and use this expression, together with Exercise 5.50, to determine $\Pr(B)$.

5.53 Let p be a real number with $0 < p < 1$. You are given two coins C_1 and C_2. The coin C_1 is fair, i.e., if you flip this coin, it comes up heads with probability $1/2$ and tails with probability $1/2$. If you flip the coin C_2, it comes up heads with probability p and tails with probability $1-p$. You pick one of these two coins uniformly at random, and flip it twice. These two coin flips are independent of each other. Consider the events

$$\begin{aligned} A &= \text{“the first coin flip results in heads”}, \\ B &= \text{“the second coin flip results in heads”}. \end{aligned}$$

- Determine $\Pr(A)$.
- Assume that $p = 1/4$. Are the events A and B independent?
- Determine all values of p for which the events A and B are independent.

5.54 Let $n \geq 2$ be an integer. Assume we have n balls and 10 boxes. We throw the balls independently and uniformly at random in the boxes. Thus, for each k and i with $1 \leq k \leq n$ and $1 \leq i \leq 10$,

$$\Pr(\text{ the } k\text{-th ball falls in the } i\text{-th box }) = 1/10.$$

Consider the event

$$A_n = \text{ “there is a box that contains at least two balls”}$$

and let $p_n = \Pr(A_n)$.

- Determine the smallest value of n for which $p_n \geq 1/2$.
- Determine the smallest value of n for which $p_n \geq 2/3$.

5.55 Donald Trump wants to hire a secretary and receives n applications for this job, where $n \geq 1$ is an integer. Since he is too busy in making important announcements on Twitter, he appoints a three-person hiring committee. After having interviewed the n applicants, each committee member ranks the applicants from 1 to n. An applicant is hired for the job if he/she is ranked first by at least two committee members.

Since the committee members do not have the ability to rank the applicants, each member chooses a uniformly random ranking (i.e., permutation) of the applicants, independently of each other.

John is one of the applicants. Determine the probability that John is hired.

5.56

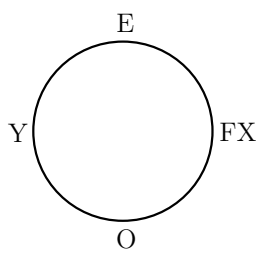

Edward, Francois-Xavier, Omar, and Yaser are sitting at a round table, as in the figure below.

At 11:59am, they all lower their heads. At noon, each of the boys chooses a uniformly random element from the set $\{CW, CCW, O\}$; these choices are independent of each other. If a boy chooses CW, then he looks at his clockwise neighbor, if he chooses CCW, then he looks at his counter-clockwise neighbor, and if he chooses O, then he looks at the boy at the other side of the table. When two boys make eye contact, they both shout *Vive le Québec libre*.

- Consider the event

  A = "both Edward and Francois-Xavier shout *Vive le Québec libre*, whereas neither Omar nor Yaser does".

  Determine $\Pr(A)$.

- Consider the event

  B = "both Francois-Xavier and Yaser shout *Vive le Québec libre*, whereas neither Edward nor Omar does".

  Determine $\Pr(B)$.

- For any integer i with $0 \leq i \leq 4$, consider the event

  $$C_i = \text{"exactly } i \text{ boys shout } \textit{Vive le Québec libre}\text{"}.$$

  Determine

  $$\sum_{i=0}^{4} \Pr(C_i).$$

  Justify your answer in plain English.

- Determine each of the five probabilities $\Pr(C_0)$, $\Pr(C_1)$, $\ldots$, $\Pr(C_4)$.

5.57 You are given a fair die. For any integer $n \geq 1$, you roll this die n times (the rolls are independent). Consider the events

$$A_n = \text{"the sum of the results of the } n \text{ rolls is even"}$$

and

$$B_n = \text{"the last roll in the sequence of } n \text{ rolls results in an even number"},$$

and their probabilities

$$p_n = \Pr(A_n)$$

and

$$q_n = \Pr(B_n).$$

- Determine p_1.

- For any integer $n \geq 1$, determine q_n.
- For any integer $n \geq 2$, express the event A_n in terms of the events A_{n-1} and B_n.
- Use the previous parts to determine p_n for any integer $n \geq 2$.

5.58 You are asked to design a random bit generator. You find a coin in your pocket, but, unfortunately, you are not sure if it is a fair coin. After some thought, you come up with the following algorithm GENERATEBIT(n), which takes as input an integer $n \geq 1$:

```
Algorithm GenerateBit(n):

    // all coin flips made are mutually independent
    flip the coin n times;
    k = the number of heads in the sequence of n coin flips;
    if k is odd
    then return 0
    else return 1
    endif
```

In this exercise, you will show that, when $n \to \infty$, the output of algorithm GENERATEBIT(n) is a uniformly random bit.

Let p be the real number with $0 < p < 1$, such that, if the coin is flipped once, it comes up heads with probability p and tails with probability $1 - p$. (Note that algorithm GENERATEBIT does not need to know the value of p.) For any integer $n \geq 1$, consider the two events

$$A_n = \text{“algorithm GenerateBit}(n) \text{ returns 0”}$$

and

$$B_n = \text{“the } n\text{-th coin flip made by algorithm GenerateBit}(n) \text{ results in heads”},$$

and define

$$P_n = \Pr(A_n)$$

and

$$Q_n = P_n - 1/2.$$

- Determine P_1 and Q_1.
- For any integer $n \geq 2$, prove that

$$P_n = p + (1 - 2p) \cdot P_{n-1}.$$

  Hint: Express the event A_n in terms of the events A_{n-1} and B_n.

- For any integer $n \geq 2$, prove that

$$Q_n = (1 - 2p) \cdot Q_{n-1}.$$

- For any integer $n \geq 1$, prove that

$$Q_n = (1 - 2p)^{n-1} \cdot (p - 1/2).$$

- Prove that

$$\lim_{n\to\infty} Q_n = 0$$

  and

$$\lim_{n\to\infty} P_n = 1/2.$$

5.59 In this exercise, we will use the product notation. In case you are not familiar with this notation:

- For $k \leq m$, $\prod_{i=k}^{m} x_i$ denotes the product

$$x_k \cdot x_{k+1} \cdot x_{k+2} \cdots x_m.$$

- If $k > m$, then $\prod_{i=k}^{m} x_i$ is an "empty" product, which we define to be equal to 1.

Let $n \geq 1$ be an integer, and for each $i = 1, 2, \ldots, n$, let p_i be a real number such that $0 < p_i < 1$. In this exercise, you will prove that

$$\sum_{i=1}^{n} p_i \prod_{j=i+1}^{n} (1 - p_j) = 1 - \prod_{i=1}^{n} (1 - p_i). \tag{5.7}$$

For example,

- for $n = 1$, (5.7) becomes

$$p_1 = 1 - (1 - p_1),$$

- for $n = 2$, (5.7) becomes

$$p_1(1 - p_2) + p_2 = 1 - (1 - p_1)(1 - p_2),$$

- for $n = 3$, (5.7) becomes

$$p_1(1 - p_2)(1 - p_3) + p_2(1 - p_3) + p_3 = 1 - (1 - p_1)(1 - p_2)(1 - p_3).$$

Assume we do an experiment consisting of n tasks $T_1, T_2, \ldots, T_n$. Each task is either a success or a failure, independently of the other tasks. For each $i = 1, 2, \ldots, n$, let p_i be the probability that T_i is a success. Consider the event

$$A = \text{“at least one task is a success”}.$$

- Prove (5.7) by determining $\Pr(A)$ in two different ways.

5.60 Let $n \geq 0$ be an integer. In this exercise, you will prove that

$$\sum_{k=0}^{n} \frac{1}{2^k} \cdot \binom{n+k}{k} = 2^n. \tag{5.8}$$

The Ottawa Senators and the Toronto Maple Leafs play a best-of-$(2n+1)$ series: These two hockey teams play games against each other, and the first team to win $n + 1$ games wins the series. Assume that

- each game has a winner (thus, no game ends in a tie),
- in any game, the Sens have a probability of $1/2$ of defeating the Leafs, and
- the results of the games are mutually independent.

Consider the events

$$A = \text{“the Sens win the series”}$$

and

$$B = \text{“the Leafs win the series”}.$$

- Explain in plain English why $\Pr(A) = \Pr(B) = 1/2$.
- For each k with $0 \le k \le n$, consider the event

  $A_k =$ "the Sens win the series after winning the $(n+k+1)$-st game".

  Express the event A in terms of the events $A_0, A_1, \ldots, A_n$.
- Consider a fixed value of k with $0 \le k \le n$. Prove that

$$\Pr(A_k) = \frac{1}{2^{n+k+1}} \cdot \binom{n+k}{k}.$$

  Hint: Assume event A_k occurs. Which team wins the $(n+k+1)$-st game? In the first $n+k$ games, how many games are won by the Leafs?
- Prove that (5.8) holds by combining the results of the previous parts.

5.61 Let $n \ge 0$ be an integer. In this exercise, you will prove that

$$\sum_{k=0}^{n} \frac{1}{k+1}\binom{n}{k} = \frac{1}{n+1}\left(2^{n+1} - 1\right). \tag{5.9}$$

There are $n+1$ students in Carleton's Computer Science program. We denote these students by $P_1, P_2, \ldots, P_{n+1}$. We play the following game:

1. We choose a uniformly random subset X of $\{P_1, P_2, \ldots, P_{n+1}\}$.
2. (a) If $X \neq \emptyset$, then we choose a uniformly random student in X. The chosen student wins a six-pack of cider.

   (b) If $X = \emptyset$, then nobody wins the six-pack.

The random choices made are independent of each other.

- Consider the event

$$A_0 = \text{"nobody wins the six-pack"}.$$

  Determine $\Pr(A_0)$.

- For each $i = 1, 2, \ldots, n+1$, consider the event

$$A_i = \text{“student } P_i \text{ wins the six-pack”}.$$

  Explain in plain English why

$$\Pr(A_1) = \Pr(A_2) = \ldots = \Pr(A_{n+1}).$$

- Prove that

$$\Pr(A_1) = \frac{1 - 1/2^{n+1}}{n+1}.$$

- For each k with $0 \leq k \leq n$, consider the event

$$B_k = \text{“}X \text{ has size } k+1 \text{ and } P_1 \text{ wins the six-pack”}.$$

  Prove that

$$\Pr(B_k) = \frac{\binom{n}{k}}{2^{n+1}} \cdot \frac{1}{k+1}.$$

- Express the event A_1 in terms of the events $B_0, B_1, \ldots, B_n$.
- Prove that (5.9) holds by combining the results of the previous parts.

5.62 Let n and k be integers with $1 \leq n \leq k \leq 2n$. In this exercise, you will prove that

$$\sum_{i=k-n}^{n} \binom{k}{i}\binom{2n-k}{n-i} = \binom{2n}{n}. \tag{5.10}$$

Jim is working on his assignment for the course COMP 4999 (Computational Aspects of Growing Cannabis). There are $2n$ questions on this assignment and each of them is worth 1 mark. Two minutes before the deadline, Jim has completed the first k questions. Jim is very smart and all answers to these k questions are correct. Jim knows that the instructor, Professor Mary Juana, does not accept late submissions. Because of this, Jim leaves the last $2n-k$ questions blank and hands in his assignment.

Tri is a teaching assistant for this course. Since Tri is lazy, he does not want to mark all questions. Instead, he chooses a uniformly random subset of n questions out of the $2n$ questions, and only marks the n chosen questions. For each correct answer, Tri gives 2 marks, whereas he gives 0 marks for each wrong (or blank) answer.

For each integer $i \geq 0$, consider the event

$$A_i = \text{“Jim receives exactly } 2i \text{ marks for his assignment”}.$$

- Determine the value of the summation $\sum_i \Pr(A_i)$. Explain your answer in plain English.
- Determine all values of i for which the event A_i is non-empty. For each such value i, determine $\Pr(A_i)$.
- Prove that (5.10) holds by combining the results of the previous parts.

5.63 Let a and z be integers with $a > z \geq 1$, and let p be a real number with $0 < p < 1$. Alexa and Zoltan play a game consisting of several rounds. In one round,

1. Alexa receives a points with probability p and 0 points with probability $1 - p$,
2. Zoltan receives z points (with probability 1).

We assume that the results of different rounds are independent.

- Consider the event

  $$A = \text{“in one round, Alexa receives more points than Zoltan”}.$$

  We say that Alexa is a *better player* than Zoltan, if $\Pr(A) > 1/2$.

  For which values of p is Alexa a better player than Zoltan?

- Assume that $a = 3$, $z = 2$, and p is chosen such that $p > 1/2$ and $p^2 < 1/2$. (For example, $p = (\sqrt{5} - 1)/2$.)
  - Is Alexa a better player than Zoltan?
  - Alexa and Zoltan play a game consisting of two rounds. We consider the total number of points that each player wins during these two rounds. Consider the event

    $$B = \text{“in two rounds, Alexa receives more points than Zoltan”}.$$

    Prove that $\Pr(B) < 1/2$. (This seems to suggest that Zoltan is a better player than Alexa.)

- Let n be a large integer, and assume that $a = n + 1$, $z = n$, and p is chosen very close to (but less than) 1. (For example, $n = 500$ and $p = 0.99$.)

- Is Alexa a better player than Zoltan?
- Alexa and Zoltan play a game consisting of n rounds. We consider the total number of points that each player wins during these n rounds. Consider the event

  $$C = \text{“in } n \text{ rounds, Alexa receives more points than Zoltan”}.$$

  Prove that $\Pr(C) = p^n$. (If $n = 500$ and $p = 0.99$, then $p^n \approx 0.0066$. This seems to suggest that Zoltan is a *much* better player than Alexa.)

5.64 Let $k \geq 1$ be an integer. Assume we live on a planet on which one year has $d = 4k^2$ days. Consider $\sqrt{d} = 2k$ people $P_1, P_2, \ldots, P_{2k}$ living on our planet. Each person has a uniformly random birthday, and the birthdays of these $2k$ people are mutually independent. Consider the event

$$A = \text{“at least two of } P_1, P_2, \ldots, P_{2k} \text{ have the same birthday”}.$$

This exercise will lead you through a proof of the claim that

$$0.221 < \Pr(A) < 0.5.$$

Thus, if one year has d days, then $\sqrt{d}$ people are enough to have a good chance that not all birthdays are distinct. (This result is similar to the one we obtained in Section 5.5.1.)

- For each i with $1 \leq i \leq 2k$, consider the event

  $$B_i = \text{“}P_i \text{ has the same birthday as at least one of } P_1, P_2, \ldots, P_{i-1}\text{”}.$$

  Prove that

  $$\Pr(B_i) \leq \frac{i-1}{d}.$$

- Express the event A in terms of the events $B_1, B_2, \ldots, B_{2k}$.
- Use the Union Bound (Lemma 5.3.5) to prove that

  $$\Pr(A) < 1/2.$$

- Consider the event

  $$B = \text{“at least two of } P_{k+1}, P_{k+2}, \ldots, P_{2k} \text{ have the same birthday”}$$

  and for each i with $1 \le i \le k$, the event

  $$C_i = \text{“}P_i \text{ has the same birthday as at least one of } P_{k+1}, P_{k+2}, \ldots, P_{2k}\text{”}.$$

  Prove that

  $$\Pr\left(C_i \mid \overline{B}\right) = \frac{1}{4k}.$$

- Prove that if the event $\overline{A}$ occurs, then the event

  $$\left(\overline{C}_1 \cap \overline{B}\right) \cap \left(\overline{C}_2 \cap \overline{B}\right) \cap \cdots \cap \left(\overline{C}_k \cap \overline{B}\right)$$

  also occurs.

- Prove that

  $$\Pr\left(\overline{A}\right) \le \left(1 - \frac{1}{4k}\right)^k.$$

  You may use the fact that the events $\overline{C}_1 \cap \overline{B}$, $\overline{C}_2 \cap \overline{B}$, $\ldots$, $\overline{C}_k \cap \overline{B}$ are mutually independent.

- Use the inequality $1 - x \le e^{-x}$ to prove that

  $$\Pr(A) \ge 1 - e^{-1/4} > 0.221.$$

5.65 Let n be a large power of two (thus, $\log n$ is an integer). Consider a binary string $s = s_1 s_2 \ldots s_n$, where each bit s_i is 0 with probability 1/2, and 1 with probability 1/2, independently of the other bits.

A *run of length* k is a substring of length k, all of whose bits are equal. In Section 5.14, we have seen that it is very likely that the bitstring s contains a run of length at least $\log n - 2\log\log n$. In this exercise, you will prove that it is very unlikely that s contains a run of length more than $2\log n$.

- Let k be an integer with $1 \le k \le n$. Consider the event

  $$A = \text{“the bitstring } s \text{ contains a run of length at least } k\text{”}.$$

For each i with $1 \leq i \leq n-k+1$, consider the event

$$A_i = \text{“the substring } s_i s_{i+1} \ldots s_{i+k-1} \text{ is a run”}.$$

Use the Union Bound (Lemma 5.3.5) to prove that

$$\Pr(A) \leq \frac{n-k+1}{2^{k-1}}.$$

- Let $k = 2\log n$. Prove that

$$\Pr(A) \leq 2/n.$$

5.66 A hand of 5 cards is chosen uniformly at random from a standard deck of 52 cards. Consider the event

$$A = \text{“the hand has at least one Ace”}.$$

- Explain what is wrong with the following argument:

> We are going to determine $\Pr(A)$. Event A states that the hand has at least one Ace. By symmetry, we may assume that A is the event that the hand has the Ace of spades. Since there are $\binom{52}{5}$ hands of five cards and exactly $\binom{51}{4}$ of them contain the Ace of spades, it follows that
>
> $$\Pr(A) = \frac{\binom{51}{4}}{\binom{52}{5}} = \frac{5}{52}.$$

- Explain what is wrong with the following argument:

We are going to determine $\Pr(A)$ using the Law of Total Probability (Theorem 5.9.1). For each $x \in \{\spadesuit, \heartsuit, \clubsuit, \diamondsuit\}$, consider the event

$$B_x = \text{“the hand has the Ace of suit } x\text{”}.$$

We observe that

$$\Pr(B_x) = \frac{\binom{51}{4}}{\binom{52}{5}} = \frac{5}{52}.$$

We next observe that

$$\Pr(A \mid B_x) = 1,$$

because if event B_x occurs, then event A also occurs. Thus, using the Law of Total Probability, we get

$$\begin{aligned}
\Pr(A) &= \sum_x \Pr(A \mid B_x) \cdot \Pr(B_x) \\
&= \sum_x 1 \cdot \Pr(B_x) \\
&= \sum_x \frac{5}{52} \\
&= 4 \cdot \frac{5}{52} \\
&= \frac{5}{13}.
\end{aligned}$$

- Determine the value of $\Pr(A)$.

5.67 You are doing two projects P and Q. The probability that project P is successful is equal to $2/3$ and the probability that project Q is successful is equal to $4/5$. Whether or not these two projects are successful are independent of each other. What is the probability that both P and Q are not successful?

5.68 Consider two independent events A and B in some probability space $(S, \Pr)$. Assume that A and B are disjoint, i.e., $A \cap B = \emptyset$. What can you say about $\Pr(A)$ and $\Pr(B)$?

5.69 You flip three fair coins independently of each other. Let A be the event "at least two flips in a row are heads" and let B be the event "the number of heads is even". (Note that zero is even.) Are A and B independent?

5.70 You flip three fair coins independently of each other. Consider the events

$$A = \text{ "there is at most one tails"}$$

and

$$B = \text{ "not all flips are identical"}.$$

Are A and B independent?

5.71 Let $n \geq 2$ be an integer and consider two fixed integers a and b with $1 \leq a < b \leq n$.

- Use the Product Rule to determine the number of permutations of $\{1, 2, \ldots, n\}$ in which a is to the left of b.
- Consider a uniformly random permutation of the set $\{1, 2, \ldots, n\}$, and define the event

  $$A = \text{ "in this permutation, } a \text{ is to the left of } b\text{"}.$$

  Use your answer to the first part of this exercise to determine $\Pr(A)$.

5.72 Let $n \geq 4$ be an integer and consider a uniformly random permutation of the set $\{1, 2, \ldots, n\}$. Consider the event

$$A = \text{ "in this permutation, both 3 and 4 are to the left of both 1 and 2"}.$$

Determine $\Pr(A)$.

5.73 Let $n \geq 3$ be an integer, consider a uniformly random permutation of the set $\{1, 2, \ldots, n\}$, and define the events

$$A = \text{ "in this permutation, 2 is to the left of 3"}$$

and

$$B = \text{ "in this permutation, 1 is to the left of 2 and 1 is to the left of 3"}.$$

Are these two events independent?

5.74 Let $n \geq 4$ be an integer. Consider a uniformly random permutation of $\{1, 2, \ldots, n\}$ and define the events

$$A = \text{“1 and 2 are next to each other, with 1 to the left of 2, or 4 and 3 are next to each other, with 4 to the left of 3”}$$

and

$$B = \text{“1 and 2 are next to each other, with 1 to the left of 2, or 2 and 3 are next to each other, with 2 to the left of 3”.}$$

Determine $\Pr(A)$ and $\Pr(B)$. (Before you determine these probabilities, spend a few minutes and guess which probability is larger.)

5.75 You flip two fair coins independently of each other. Consider the events

$$\begin{aligned} A &= \text{“the number of heads is odd”}, \\ B &= \text{“the first coin comes up heads”}, \\ C &= \text{“the second coin comes up heads”}. \end{aligned}$$

- Are the events A and B independent?
- Are the events A and C independent?
- Are the events B and C independent?
- Are the events A, B, and C pairwise independent?
- Are the events A, B, and C mutually independent?

5.76 You roll a fair die once. Consider the events

$$\begin{aligned} A &= \text{“the result is an element of } \{1, 3, 4\}\text{”}, \\ B &= \text{“the result is an element of } \{3, 4, 5, 6\}\text{”}. \end{aligned}$$

Are these two events independent?

5.77 You roll a fair die once. Consider the events

$$\begin{aligned} A &= \text{“the result is even”}, \\ B &= \text{“the result is odd”}, \\ C &= \text{“the result is at most 4”}. \end{aligned}$$

- Are the events A and B independent?
- Are the events A and C independent?
- Are the events B and C independent?

5.78 You are given a tetrahedron, which is a die with four faces. Each of these faces has one of the bitstrings 110, 101, 011, and 000 written on it. Different faces have different bitstrings.

We roll the tetrahedron so that each face is at the bottom with equal probability 1/4. For $k = 1, 2, 3$, consider the event

$A_k =$ "the bitstring written on the bottom face has 0 at position k".

For example, if the bitstring at the bottom face is 101, then A_1 is false, A_2 is true, and A_3 is false.

- Are the events A_1 and A_2 independent?
- Are the events A_1 and A_3 independent?
- Are the events A_2 and A_3 independent?
- Are the events A_1, A_2, A_3 pairwise independent?
- Are the events A_1, A_2, A_3 mutually independent?

5.79 In a group of 100 children, 34 are boys and 66 are girls. You are given the following information about the girls:

- Each girl has green eyes or is blond or is left-handed.
- 20 of the girls have green eyes.
- 40 of the girls are blond.
- 50 of the girls are left-handed.
- 10 of the girls have green eyes and are blond.
- 14 of the girls have green eyes and are left-handed.
- 4 of the girls have green eyes, are blond, and are left-handed.

We choose one of these 100 children uniformly at random. Consider the events

$$\begin{aligned} G &= \text{“the child chosen is a girl with green eyes”}, \\ B &= \text{“the child chosen is a blond girl”}, \\ L &= \text{“the child chosen is a left-handed girl”}. \end{aligned}$$

- Are the events G and B independent?
- Are the events G and L independent?
- Are the events B and L independent?
- Verify whether or not the following equation holds:

$$\Pr(G \wedge B \wedge L) = \Pr(G) \cdot \Pr(B) \cdot \Pr(L).$$

5.80

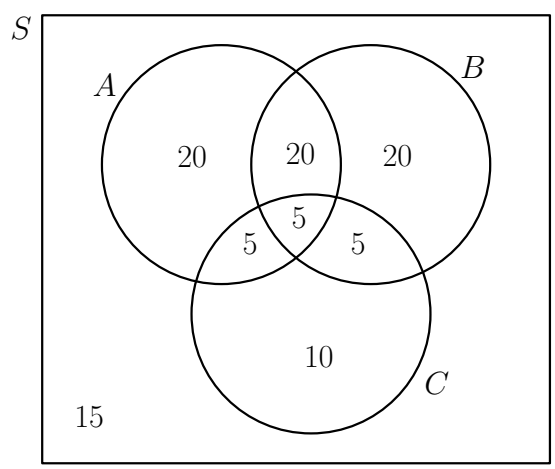

Let S be a sample space consisting of 100 elements. Consider three events A, B, and C, as indicated in the figure below. For example, the event A consists of 50 elements, 20 of which are only in A, 20 of which are only in $A \cap B$, 5 of which are only in $A \cap C$, and 5 of which are in $A \cap B \cap C$.

Consider the uniform probability function on this sample space.

- Are the events A and B independent?

- Determine whether or not

$$\Pr(A \cap B \mid C) = \Pr(A \mid C) \cdot \Pr(B \mid C).$$

5.81 Annie, Boris, and Charlie write an exam that consists of only one question: *What is* 26 *times* 26*?* Calculators are not allowed during the exam. Both Annie and Boris are pretty clever and each of them gives the correct answer with probability 9/10. Charlie has trouble with two-digit numbers and gives the correct answer with probability 6/10.

- Assume that the three students do not cheat, i.e., each student answers the question independently of the other two students. Determine the probability that at least two of them give the correct answer.
- Assume that Annie and Boris do not cheat, but Charlie copies Annie's answer. Determine the probability that at least two of them give the correct answer.

Hint: The answer to the second part is smaller than the answer to the first part.

5.82 Alexa and Zoltan play the following game:

AZ-game:

Step 1: Alexa chooses a uniformly random element from the set $\{1, 2, 3\}$. Let a denote the element that Alexa chooses.
Step 2: Zoltan chooses a uniformly random element from the set $\{1, 2, 3\}$. Let z denote the element that Zoltan chooses.
Step 3: Using one of the three strategies mentioned below, Alexa chooses an element from the set $\{1, 2, 3\} \setminus \{a\}$. Let a' denote the element that Alexa chooses.
Step 4: Using one of the three strategies mentioned below, Zoltan chooses an element from the set $\{1, 2, 3\} \setminus \{z\}$. Let z' denote the element that Alexa chooses.

The AZ-game is a *success* if $a' \neq z'$.

- *MinMin Strategy:* In Step 3, Alexa chooses the smallest element in the set $\{1, 2, 3\} \setminus \{a\}$, and Zoltan chooses the smallest element in the set $\{1, 2, 3\} \setminus \{z\}$.

  - Describe the sample space for this strategy.
  - For this strategy, determine the probability that the AZ-game is a success.

- *MinMax Strategy:* In Step 3, Alexa chooses the smallest element in the set $\{1, 2, 3\} \setminus \{a\}$, and Zoltan chooses the largest element in the set $\{1, 2, 3\} \setminus \{z\}$.
  - Describe the sample space for this strategy.
  - For this strategy, determine the probability that the AZ-game is a success.

- *Random Strategy:* In Step 3, Alexa chooses a uniformly random element in the set $\{1, 2, 3\} \setminus \{a\}$, and Zoltan chooses a uniformly random element in the set $\{1, 2, 3\} \setminus \{z\}$.
  - Describe the sample space for this strategy.
  - For this strategy, determine the probability that the AZ-game is a success.

5.83 You are given a box that contains one red ball and one blue ball. Consider the following algorithm *RandomRedBlue*(n) that takes as input an integer $n \geq 3$:

```
Algorithm RandomRedBlue(n):

    // n ≥ 3
    // initially, the box contains one red ball and one blue ball
    // all random choices are mutually independent
    for k = 1 to n − 2
    do choose a uniformly random ball in the box;
        if the chosen ball is red
        then put the chosen ball back in the box;
                add one red ball to the box
        else put the chosen ball back in the box;
                add one blue ball to the box
        endif
    endfor
```

For any integers $n \geq 3$ and i with $1 \leq i \leq n-1$, consider the event

$$A_i^n = \text{“at the end of algorithm } \textit{RandomRedBlue}(n), \text{ the number of red balls in the box is equal to } i\text{”}.$$

In this exercise, you will prove that for any integers $n \geq 3$ and i with $1 \leq i \leq n-1$,

$$\Pr\left(A_i^n\right) = \frac{1}{n-1}. \tag{5.11}$$

- Let $n \geq 3$ and k be integers with $1 \leq k \leq n-2$. When running algorithm *RandomRedBlue*(n),
  - how many balls does the box contain at the start of the k-th iteration,
  - how many balls does the box contain at the end of the k-th iteration?
- Let $n \geq 3$ be an integer. After algorithm *RandomRedBlue*(n) has terminated, how many balls does the box contain?
- For any integer $n \geq 3$, prove that

$$\Pr\left(A_1^n\right) = \frac{1}{n-1}.$$

- For any integer $n \geq 3$, prove that

$$\Pr\left(A_{n-1}^n\right) = \frac{1}{n-1}.$$

- Let $n = 3$. Prove that (5.11) holds for all values of i in the indicated range.
- Let $n \geq 4$. Consider the event

$$A = \text{“in the } (n-2)\text{-th iteration of algorithm } \textit{RandomRedBlue}(n), \text{ a red ball is chosen”}.$$

  For any integer i with $2 \leq i \leq n-2$, express the event A_i^n in terms of the events A_{i-1}^{n-1}, A_i^{n-1}, and A.

- Let $n \geq 4$. For any integer i with $2 \leq i \leq n-2$, prove that

$$\Pr\left(A_i^n\right) = \Pr\left(A \mid A_{i-1}^{n-1}\right) \cdot \Pr\left(A_{i-1}^{n-1}\right) + \Pr\left(\overline{A} \mid A_i^{n-1}\right) \cdot \Pr\left(A_i^{n-1}\right).$$

- Let $n \geq 4$. Prove that (5.11) holds for all values of i in the indicated range.

5.84 Prove that for any real number $x \neq 1$ and any integer $N \geq 0$,

$$\sum_{n=0}^{N} x^n = \frac{1 - x^{N+1}}{1 - x}.$$

5.85 Use the following argumentation to convince yourself that

$$\sum_{n=0}^{\infty} 1/2^n = 2.$$

Take the interval $I = [0, 2)$ of length 2 on the real line and, for each $n \geq 0$, an interval I_n of length $1/2^n$. It is possible to place all intervals I_n with $n \geq 0$ in I such that

- no two intervals I_n and I_m, with $m \neq n$, overlap and
- all intervals I_n with $n \geq 0$ completely cover the interval I.

5.86 Alexa, Tri, and Zoltan play the OddPlayer game: In one round, each player flips a fair coin.

1. Assume that not all flips are equal. Then the coin flips of exactly two players are equal. The player whose coin flip is different is called the *odd player*. In this case, the odd player wins the game. For example, if Alexa flips tails, Tri flips heads, and Zoltan flips tails, then Tri is the odd player and wins the game.
2. If all three coin flips are equal, then the game is repeated.

Below, this game is presented in pseudocode:

Algorithm ODDPLAYER**:**

```
// all coin flips are mutually independent
each player flips a fair coin;
if not all coin flips are equal
then the game terminates and the odd player wins
else OddPlayer
endif
```

- What is the sample space?
- Consider the event

$$A = \text{“Alexa wins the game”}.$$

  Express this event as a subset of the sample space.
- Use your expression from the previous part to determine $\Pr(A)$.
- Use symmetry to determine $\Pr(A)$. Explain your answer in plain English and a few sentences.

  Hint: What is the probability that Tri wins the game? What is the probability that Zoltan wins the game?

5.87 Two players P_1 and P_2 take turns rolling two fair and independent dice, where P_1 starts the game. The first player who gets a sum of seven wins the game. Determine the probability that player P_1 wins the game.

5.88 By flipping a fair coin repeatedly and independently, we obtain a sequence of H's and T's. We stop flipping the coin as soon as the sequence contains either HH or TH.

Two players P_1 and P_2 play a game, in which P_1 wins if the last two symbols in the sequence are HH. Otherwise, the last two symbols in the sequence are TH, in which case P_2 wins. Determine the probability that player P_1 wins the game.

5.89 Two players P_1 and P_2 play a game in which they take turns flipping, independently, a fair coin: First P_1 flips the coin, then P_2 flips the coin, then P_1 flips the coin, then P_2 flips the coin, etc. The game ends as soon as the

sequence of coin flips contains either HH or TT. The player who flips the coin for the last time is the winner of the game. For example, if the sequence of coin flips is $HTHTHH$, then P_2 wins the game.

Determine the probability that player P_1 wins the game.

5.90 We flip a fair coin repeatedly and independently, and stop as soon as we see one of the two sequences HTT and HHT. Let A be the event that the process stops because HTT is seen.

- Prove that the event A is given by the set

$$\{T^m(HT)^n HTT : m \geq 0, n \geq 0\}.$$

  In other words, event A holds if and only if the sequence of coin flips is equal to $T^m(HT)^n HTT$ for some $m \geq 0$ and $n \geq 0$.

- Prove that $\Pr(A) = 1/3$.

5.91 For $i \in \{1, 2\}$, consider the game G_i, in which two players P_1 and P_2 take turns flipping, independently, a fair coin, where P_i starts. The game ends as soon as heads comes up. The player who flips heads first is the winner of the game G_i. For $j \in \{1, 2\}$, consider the event

$$B_{ij} = \text{“}P_j \text{ wins the game } G_i\text{”}.$$

In Section 5.15.2, we have seen that

$$\Pr(B_{11}) = \Pr(B_{22}) = 2/3 \tag{5.12}$$

and

$$\Pr(B_{12}) = \Pr(B_{21}) = 1/3. \tag{5.13}$$

Consider the game G, in which P_1 and P_2 take turns flipping, independently, a fair coin, where P_1 starts. The game ends as soon as a second heads comes up. The player who flips the second heads wins the game. Consider the event

$$A = \text{“}P_1 \text{ wins the game } G\text{”}.$$

In Section 5.15.3, we used an infinite series to show that

$$\Pr(A) = 4/9. \tag{5.14}$$

Use the Law of Total Probability (Theorem 5.9.1) to give an alternative proof of (5.14). You are allowed to use (5.12) and (5.13).

5.92 Consider two players P_1 and P_2:

- P_1 has one fair coin.
- P_2 has two coins. One of them is fair, whereas the other one is 2-headed (Her Majesty is on both sides of this coin).

The two players P_1 and P_2 play a game in which they alternate making turns: P_1 starts, after which it is P_2's turn, after which it is P_1's turn, after which it is P_2's turn, etc.

- When it is P_1's turn, she flips her coin once.
- When it is P_2's turn, he does the following:
  - P_2 chooses one of his two coins uniformly at random. Then he flips the chosen coin once.
  - If the first flip did not results in heads, then P_2 repeats this process one more time: P_2 again chooses one of his two coins uniformly at random and flips the chosen coin once.

The player who flips heads first is the winner of the game.

- Determine the probability that P_2 wins this game, assuming that all random choices and coin flips made are mutually independent.

5.93 Jennifer loves to drink India Pale Ale (IPA), whereas Connor Hillen prefers Black IPA. Jennifer and Connor decide to go to their favorite pub *Chez Lindsay et Simon*. The beer menu shows that this pub has ten beers on tap:

- Phillips Cabin Fever Imperial Black IPA,
- Big Rig Black IPA,
- Leo's Early Breakfast IPA,
- Goose Island IPA,
- Caboose IPA,
- and five other beers, neither of which is an IPA.

Each of the first five beers is an IPA, whereas each of the first two beers is a Black IPA.

Jennifer and Connor play a game, in which they alternate ordering beer: Connor starts, after which it is Jennifer's turn, after which it is Connor's turn, after which it is Jennifer's turn, etc.

- When it is Connor's turn, he orders two beers; each of these is chosen uniformly at random from the ten beers (thus, these two beers may be equal).
- When it is Jennifer's turn, she orders one of the ten beers, uniformly at random.

The game ends as soon as (i) Connor has ordered at least one Black IPA, in which case he pays the bill, or (ii) Jennifer has ordered at least one IPA, in which case she pays the bill.

- Determine the probability that Connor pays the bill, assuming that all random choices made are mutually independent.

5.94 You would like to generate a uniformly random bit, i.e., with probability 1/2, this bit is 0, and with probability 1/2, it is 1. You find a coin in your pocket, but you are not sure if it is a fair coin: It comes up heads (H) with probability p and tails (T) with probability $1-p$, for some real number p that is unknown to you. In particular, you do not know if $p = 1/2$. In this exercise, you will show that this coin can be used to generate a uniformly random bit.

Consider the following recursive algorithm GetRandomBit, which does not take any input:

```
Algorithm GetRandomBit:

    // all coin flips made are mutually independent
    flip the coin twice;
    if the result is HT
    then return 0
    else if the result is TH
        then return 1
        else GetRandomBit
        endif
    endif
```

- The sample space S is the set of all sequences of coin flips that can occur when running algorithm GetRandomBit. Determine this sample space S.
- Prove that algorithm GetRandomBit returns a uniformly random bit.

5.95 You would like to generate a *biased* random bit: With probability 2/3, this bit is 0, and with probability 1/3, it is 1. You find a *fair* coin in your pocket: This coin comes up heads (H) with probability 1/2 and tails (T) with probability 1/2. In this exercise, you will show that this coin can be used to generate a biased random bit.

Consider the following recursive algorithm GetBiasedBit, which does not take any input:

```
Algorithm GetBiasedBit:

    // all coin flips made are mutually independent
    flip the coin;
    if the result is H
    then return 0
    else b = GetBiasedBit;
         return 1 − b
    endif
```

- The sample space S is the set of all sequences of coin flips that can occur when running algorithm GetBiasedBit. Determine this sample space S.
- Prove that algorithm GetBiasedBit returns 0 with probability 2/3.

5.96 Both Alexa and Shelly have an infinite bitstring. Alexa's bitstring is denoted by $a_1a_2a_3\ldots$, whereas Shelly's bitstring is denoted by $s_1s_2s_3\ldots$. Alexa can see her bitstring, but she cannot see Shelly's bitstring. Similarly, Shelly can see her bitstring, but she cannot see Alexa's bitstring. The bits in both bitstrings are uniformly random and independent.

The ladies play the following game: Alexa chooses a positive integer k and Shelly chooses a positive integer ℓ. The game is a *success* if $s_k = 1$ and $a_\ell = 1$. In words, the game is a success if Alexa chooses a position in Shelly's

bitstring that contains a 1, and Shelly chooses a position in Alexa's bitstring that contains a 1.

- Assume Alexa chooses $k = 4$ and Shelly chooses $\ell = 7$. Determine the probability that the game is a success.
- Assume Alexa chooses the position, say k, of the leftmost 1 in her bitstring, and Shelly chooses the position, say ℓ, of the leftmost 1 in her bitstring.
  - If $k \neq \ell$, is the game a success?
  - Determine the probability that the game is a success.

5.97 Alexa and Shelly take turns flipping, independently, a coin, where Alexa starts. The game ends as soon as heads comes up. The lady who flips heads first is the winner of the game.

Alexa proposes that they both use a fair coin. Of course, Shelly does not agree, because she knows from Section 5.15.2 that this gives Alexa a probability of 2/3 of winning the game.

The ladies agree on the following: Let p and q be real numbers with $0 < p < 1$ and $0 \leq q \leq 1$. Alexa uses a coin that comes up heads with probability p, and Shelly uses a coin that comes up heads with probability q.

- Assume that $p = 1/2$. Determine the value of q for which Alexa and Shelly have the same probability of winning the game.
- From now on, assume that $0 < p < 1$ and $0 < q < 1$.
  - Determine the probability that Alexa wins the game.
  - Assume that $p > 1/2$. Prove that for any q with $0 < q < 1$, the probability that Alexa wins the game is strictly larger than 1/2.
  - Assume that $p < 1/2$. Determine the value of q for which Alexa and Shelly have the same probability of winning the game.

5.98 Let $n \geq 2$ be an integer and consider a uniformly random permutation $(a_1, a_2, \ldots, a_n)$ of the set $\{1, 2, \ldots, n\}$. For each k with $1 \leq k \leq n$, consider the event

$$A_k = \text{“}a_k \text{ is the largest element among the first } k \text{ elements in the permutation”}.$$

- Let k and ℓ be two integers with $1 \leq k < \ell \leq n$. Prove that the events A_k and A_ℓ are independent.

  Hint: Use the Product Rule to determine the number of permutations that define A_k, A_ℓ, and $A_k \cap A_\ell$, respectively.

- Prove that the sequence $A_1, A_2, \ldots, A_n$ of events is mutually independent.

5.99 Let $n \geq 2$ be an integer. We generate a random bitstring $R = r_1 r_2 \cdots r_n$, by setting, for each $i = 1, 2, \ldots, n$, $r_i = 1$ with probability $1/i$ and, thus, $r_i = 0$ with probability $1 - 1/i$. All random choices made when setting these bits are mutually independent.

For each i with $1 \leq i \leq n$, consider the events

$$B_i = \text{“}r_i = 1\text{”}$$

and

$$R_i = \text{“the rightmost 1 in the bitstring } R \text{ is at position } i\text{”}.$$

- Determine $\Pr(R_i)$.

The following algorithm TryToFindRightmostOne(R, n, m) takes as input the bitstring $R = r_1 r_2 \cdots r_n$ of length n and an integer m with $1 \leq m \leq n$. As the name suggests, this algorithm tries to find the position of the rightmost 1 in the string R.

```
Algorithm TryToFindRightmostOne(R, n, m):

    for i = 1 to m
    do if r_i = 1
        then k = i
        endif
    endfor;
    // k is the position of the rightmost 1 in the substring
    // r_1 r_2 ··· r_m.
    // the next while-loop finds the position of the leftmost 1
    // in the substring r_{m+1} r_{m+2} ··· r_n, if this position exists.
    ℓ = m + 1;
    while ℓ ≤ n and r_ℓ = 0
    do ℓ = ℓ + 1
    endwhile;
    // if ℓ ≤ n, then ℓ is the position of the leftmost 1 in the
    // substring r_{m+1} r_{m+2} ··· r_n.
    if ℓ ≤ n
    then return ℓ
    else return k
    endif
```

Consider the event

$$E_m = \text{“there is exactly one 1 in the substring } r_{m+1}r_{m+2}\cdots r_n\text{”}.$$

- Prove that

$$\Pr(E_m) = \frac{m}{n}\left(\frac{1}{m} + \frac{1}{m+1} + \cdots + \frac{1}{n-1}\right).$$

Consider the event

$A =$ “TryToFindRightmostOne(R, n, m) returns the position of the rightmost 1 in the string R”.

- Prove that

$$\Pr(A) = \frac{m}{n}\left(1 + \frac{1}{m} + \frac{1}{m+1} + \cdots + \frac{1}{n-1}\right).$$

5.100 You realize that it is time to buy a pair of shoes. You look up all n shoe stores in Ottawa and visit them in *random* order. While shopping, you create a bitstring $r_1 r_2 \cdots r_n$ of length n: For each i with $1 \leq i \leq n$, you set r_i to 1 if and only if the i-th store has the best pair of shoes, among the first i stores that you have visited.

- Use Exercise 5.98 to prove that this bitstring satisfies the condition in Exercise 5.99.

After you have visited the first m shoe stores, you are bored of shopping. You keep on visiting shoe stores, but as soon as you visit a store that has a pair of shoes that you like more than the previously best pair you have found, you buy the former pair of shoes.

- Use Exercise 5.99 to determine the probability that you buy the best pair of shoes that is available in Ottawa.

Chapter 6

Random Variables and Expectation

> A natural question: What is the definition of random variable? Classically, and in many of today's textbooks, you see definitions such as, a random variable is the observed value of a random quantity. What on earth does that mean? How can any sort of theory be built on such vagueness?
> — Persi Diaconis and Brian Skyrms, *Ten Great Ideas About Chance*, 2018

6.1 Random Variables

We have already seen random variables in Chapter 5, even though we did not use that term there. For example, in Section 5.2.1, we rolled a die twice and were interested in the sum of the results of these two rolls. In other words, we did an "experiment" (rolling a die twice) and asked for a function of the outcome (the sum of the results of the two rolls).

Definition 6.1.1 Let S be a sample space. A *random variable* on the sample space S is a function $X : S \to \mathbb{R}$.

In the example given above, the sample space is

$$S = \{(i, j) : 1 \leq i \leq 6, 1 \leq j \leq 6\}$$

and the random variable is the function $X : S \to \mathbb{R}$ defined by

$$X(i, j) = i + j$$

for all (i, j) in S.

Note that the term "random variable" is misleading: A random variable is *not* random, but a function that assigns, to every outcome ω in the sample space S, a real number $X(\omega)$. Also, a random variable is *not* a variable, but a function.

A random variable is neither random nor variable.

6.1.1 Flipping Three Coins

Assume we flip three coins. The sample space is

$$S = \{HHH, HHT, HTH, HTT, THH, THT, TTH, TTT\},$$

where, e.g., TTH indicates that the first two coins come up tails and the third coin comes up heads.

Let $X : S \to \mathbb{R}$ be the random variable that maps any outcome (i.e., any element of S) to the number of heads in the outcome. Thus,

$$\begin{aligned}
X(HHH) &= 3, \\
X(HHT) &= 2, \\
X(HTH) &= 2, \\
X(HTT) &= 1, \\
X(THH) &= 2, \\
X(THT) &= 1, \\
X(TTH) &= 1, \\
X(TTT) &= 0.
\end{aligned}$$

If we define the random variable Y to be the function $Y : S \to \mathbb{R}$ that

- maps an outcome to 1 if all three coins come up heads or all three coins come up tails, and
- maps an outcome to 0 in all other cases,

then we have

$$\begin{aligned} Y(HHH) &= 1, \\ Y(HHT) &= 0, \\ Y(HTH) &= 0, \\ Y(HTT) &= 0, \\ Y(THH) &= 0, \\ Y(THT) &= 0, \\ Y(TTH) &= 0, \\ Y(TTT) &= 1. \end{aligned}$$

Since a random variable is a function $X : S \to \mathbb{R}$, it maps any outcome ω to a real number $X(\omega)$. Usually, we just write X instead of $X(\omega)$. Thus, for any outcome in the sample space S, we denote the value of the random variable, for this outcome, by X. In the example above, we flip three coins and write

$$X = \text{ the number of heads}$$

and

$$Y = \begin{cases} 1 & \text{if all three coins come up heads or all three coins come up tails,} \\ 0 & \text{otherwise.} \end{cases}$$

6.1.2 Random Variables and Events

Random variables give rise to events in a natural way. In the three-coin example, "$X = 0$" corresponds to the event $\{TTT\}$, whereas "$X = 2$" corresponds to the event $\{HHT, HTH, THH\}$. The table below gives some values of the random variables X and Y, together with the corresponding events.

value	event
$X = 0$	$\{TTT\}$
$X = 1$	$\{HTT, THT, TTH\}$
$X = 2$	$\{HHT, HTH, THH\}$
$X = 3$	$\{HHH\}$
$X = 4$	$\emptyset$
$Y = 0$	$\{HHT, HTH, HTT, THH, THT, TTH\}$
$Y = 1$	$\{HHH, TTT\}$
$Y = 2$	$\emptyset$

Thus, the event "$X = x$" corresponds to the set of all outcomes that are mapped, by the function X, to the value x:

Definition 6.1.2 Let S be a sample space and let $X : S \to \mathbb{R}$ be a random variable. For any real number x, we define "$X = x$" to be the event

$$\{\omega \in S : X(\omega) = x\}.$$

Let us return to the example in which we flip three coins. Assume that the coins are fair and the three flips are mutually independent. Consider again the corresponding random variables X and Y. It should be clear how we determine, for example, the probability that X is equal to 0, which we will write as $\Pr(X = 0)$. Using our interpretation of "$X = 0$" as being the event $\{TTT\}$, we get

$$\begin{aligned} \Pr(X = 0) &= \Pr(TTT) \\ &= 1/8. \end{aligned}$$

Similarly, we get

$$\begin{aligned} \Pr(X = 1) &= \Pr(\{HTT, THT, TTH\}) \\ &= 3/8, \\ \Pr(X = 2) &= \Pr(\{HHT, HTH, THH\}) \\ &= 3/8, \\ \Pr(X = 3) &= \Pr(\{HHH\}) \\ &= 1/8, \\ \Pr(X = 4) &= \Pr(\emptyset) \\ &= 0, \\ \Pr(Y = 0) &= \Pr(\{HHT, HTH, HTT, THH, THT, TTH\}) \\ &= 6/8 \\ &= 3/4, \\ \Pr(Y = 1) &= \Pr(\{HHH, TTT\}) \\ &= 2/8 \\ &= 1/4, \\ \Pr(Y = 2) &= \Pr(\emptyset) \\ &= 0. \end{aligned}$$

Consider an arbitrary probability space $(S, \Pr)$ and let $X : S \to \mathbb{R}$ be a random variable. Using (5.1) and Definition 6.1.2, the probability of the event "$X = x$", i.e., the probability that X is equal to x, is equal to

$$\begin{aligned} \Pr(X = x) &= \Pr(\{\omega \in S : X(\omega) = x\}) \\ &= \sum_{\omega : X(\omega) = x} \Pr(\omega). \end{aligned}$$

We have interpreted "$X = x$" as being an event. We extend this to more general statements involving X. For example, "$X \geq x$" denotes the event

$$\{\omega \in S : X(\omega) \geq x\}.$$

For our three-coin example, the random variable X can take each of the values 0, 1, 2, and 3 with a positive probability. As a result, "$X \geq 2$" denotes the event "$X = 2$ or $X = 3$", and we have

$$\begin{aligned} \Pr(X \geq 2) &= \Pr(X = 2 \vee X = 3) \\ &= \Pr(X = 2) + \Pr(X = 3) \\ &= 3/8 + 1/8 \\ &= 1/2. \end{aligned}$$

6.2 Independent Random Variables

In Section 5.11, we have defined the notion of two events being independent. The following definition extends this to random variables.

Definition 6.2.1 Let $(S, \Pr)$ be a probability space and let X and Y be two random variables on S. We say that X and Y are *independent* if for all real numbers x and y, the events "$X = x$" and "$Y = y$" are independent, i.e.,

$$\Pr(X = x \wedge Y = y) = \Pr(X = x) \cdot \Pr(Y = y).$$

Assume we flip three fair coins independently and, as in Section 6.1.1, consider the random variables

$$X = \text{ the number of heads}$$

and

$$Y = \begin{cases} 1 & \text{if all three coins come up heads or all three coins come up tails,} \\ 0 & \text{otherwise.} \end{cases}$$

Are these two random variables independent? Observe the following: If $Y = 1$, then $X = 0$ or $X = 3$. In other words, if we are given some information about the random variable Y (in this case, $Y = 1$), then the random variable X cannot take, for example, the value 2. Based on this, we take $x = 2$ and $y = 1$ in Definition 6.2.1. Since the event "$X = 2 \wedge Y = 1$" is equal to $\emptyset$, we have

$$\Pr(X = 2 \wedge Y = 1) = \Pr(\emptyset) = 0.$$

On the other hand, we have seen in Section 6.1.2 that $\Pr(X = 2) = 3/8$ and $\Pr(Y = 1) = 1/4$. It follows that

$$\Pr(X = 2 \wedge Y = 1) \neq \Pr(X = 2) \cdot \Pr(Y = 1)$$

and, therefore, the random variables X and Y are not independent.

Now consider the random variable

$$Z = \begin{cases} 1 & \text{if the first coin comes up heads,} \\ 0 & \text{if the first coin comes up tails.} \end{cases}$$

We claim that the random variables Y and Z are independent. To verify this, we have to show that for all real numbers y and z,

$$\Pr(Y = y \wedge Z = z) = \Pr(Y = y) \cdot \Pr(Z = z). \tag{6.1}$$

Recall from Section 6.1.2 that $\Pr(Y = 1) = 1/4$ and $\Pr(Y = 0) = 3/4$. Since the coin flips are independent, we have $\Pr(Z = 1) = 1/2$ and $\Pr(Z = 0) = 1/2$. Furthermore,

$$\begin{aligned}
\Pr(Y = 1 \wedge Z = 1) &= \Pr(HHH) \\
&= 1/8, \\
\Pr(Y = 1 \wedge Z = 0) &= \Pr(TTT) \\
&= 1/8, \\
\Pr(Y = 0 \wedge Z = 1) &= \Pr(HHT, HTH, HTT) \\
&= 3/8, \\
\Pr(Y = 0 \wedge Z = 0) &= \Pr(THH, THT, TTH) \\
&= 3/8.
\end{aligned}$$

It follows that

$$\Pr(Y = 1 \wedge Z = 1) = \Pr(Y = 1) \cdot \Pr(Z = 1),$$

$$\Pr(Y = 1 \wedge Z = 0) = \Pr(Y = 1) \cdot \Pr(Z = 0),$$

$$\Pr(Y = 0 \wedge Z = 1) = \Pr(Y = 0) \cdot \Pr(Z = 1),$$

and

$$\Pr(Y = 0 \wedge Z = 0) = \Pr(Y = 0) \cdot \Pr(Z = 0).$$

Thus, (6.1) holds if $(y, z) \in \{(1, 1), (1, 0), (0, 1), (0, 0)\}$. For any other pair (y, z), such as $(y, z) = (3, 5)$ or $(y, z) = (1, 2)$, at least one of the events "$Y = y$" and "$Z = z$" is the empty set, i.e., cannot occur. Therefore, for such pairs, we have

$$\Pr(Y = y \wedge Z = z) = 0 = \Pr(Y = y) \cdot \Pr(Z = z).$$

Thus, we have indeed verified that (6.1) holds for all real numbers y and z. As a result, we have shown that the random variables Y and Z are independent.

Are the random variables X and Z independent? If $X = 0$, then all three coins come up tails and, therefore, $Z = 0$. Thus,

$$\Pr(X = 0 \wedge Z = 1) = \Pr(\emptyset) = 0,$$

whereas

$$\Pr(X = 0) \cdot \Pr(Z = 1) = 1/8 \cdot 1/2 \neq 0.$$

As a result, the random variables X and Z are not independent.

We have defined the notion of two random variables being independent. As in Definition 5.11.3, there are two ways to generalize this to sequences of random variables:

Definition 6.2.2 Let $(S, \Pr)$ be a probability space, let $n \geq 2$, and let $X_1, X_2, \ldots, X_n$ be a sequence of random variables on S.

1. We say that this sequence is *pairwise independent* if for all real numbers $x_1, x_2, \ldots, x_n$, the sequence "$X_1 = x_1$", "$X_2 = x_2$", ..., "$X_n = x_n$" of events is pairwise independent.

2. We say that this sequence is *mutually independent* if for all real numbers $x_1, x_2, \ldots, x_n$, the sequence "$X_1 = x_1$", "$X_2 = x_2$", ..., "$X_n = x_n$" of events is mutually independent.

6.3 Distribution Functions

Consider a random variable X on a sample space S. In Section 6.1.2, we have defined $\Pr(X = x)$, i.e., the probability of the event "$X = x$", to be

$$\Pr(X = x) = \Pr(\{\omega \in S : X(\omega) = x\}).$$

This defines a function that maps any real number x to the real number $\Pr(X = x)$. This function is called the distribution function of the random variable X:

Definition 6.3.1 Let $(S, \Pr)$ be a probability space and let $X : S \to \mathbb{R}$ be a random variable. The *distribution function* of X is the function $D : \mathbb{R} \to \mathbb{R}$ defined by

$$D(x) = \Pr(X = x)$$

for all $x \in \mathbb{R}$.

For example, consider a fair red die and a fair blue die, and assume we roll them independently. The sample space is

$$S = \{(i, j) : 1 \leq i \leq 6, 1 \leq j \leq 6\},$$

where i is the result of the red die and j is the result of the blue die. Each outcome (i, j) in S has the same probability of $1/36$.

Let X be the random variable whose value is equal to the sum of the results of the two dies. The matrix below gives all possible values of X. The leftmost column gives the result of the red die, the top row gives the result of the blue die, and each other entry is the corresponding value of X.

	1	2	3	4	5	6
1	2	3	4	5	6	7
2	3	4	5	6	7	8
3	4	5	6	7	8	9
4	5	6	7	8	9	10
5	6	7	8	9	10	11
6	7	8	9	10	11	12

As can be seen from this matrix, the random variable X can take any value in $\{2, 3, 4, \ldots, 12\}$. The distribution function D of X is given by

$$\begin{array}{rclcl} D(2) & = & \Pr(X = 2) & = & 1/36, \\ D(3) & = & \Pr(X = 3) & = & 2/36, \\ D(4) & = & \Pr(X = 4) & = & 3/36, \\ D(5) & = & \Pr(X = 5) & = & 4/36, \\ D(6) & = & \Pr(X = 6) & = & 5/36, \\ D(7) & = & \Pr(X = 7) & = & 6/36, \\ D(8) & = & \Pr(X = 8) & = & 5/36, \\ D(9) & = & \Pr(X = 9) & = & 4/36, \\ D(10) & = & \Pr(X = 10) & = & 3/36, \\ D(11) & = & \Pr(X = 11) & = & 2/36, \\ D(12) & = & \Pr(X = 12) & = & 1/36, \end{array}$$

whereas for all $x \notin \{2, 3, 4, \ldots, 12\}$,

$$D(x) = \Pr(X = x) = 0.$$

In Sections 6.6 and 6.7, we will see other examples of distribution functions.

6.4 Expected Values

Consider the probability space $(S, \Pr)$ with sample space $S = \{1, 2, 3\}$ and probability function Pr defined by $\Pr(1) = 4/5$, $\Pr(2) = 1/10$, and $\Pr(3) = 1/10$. Assume we choose an element in S according to this probability function. Let X be the random variable whose value is equal to the element in S that is chosen. Thus, as a function $X : S \to \mathbb{R}$, we have $X(1) = 1$, $X(2) = 2$, and $X(3) = 3$.

The "expected value" of X is the value of X that we observe "on average". How should we define this? Since X has a much higher probability to take the value 1 than the other two values 2 and 3, the value 1 should get a larger "weight" in the expected value of X. Based on this, it is natural to define the expected value of X to be

$$1 \cdot \Pr(1) + 2 \cdot \Pr(2) + 3 \cdot \Pr(3) = 1 \cdot \frac{4}{5} + 2 \cdot \frac{1}{10} + 3 \cdot \frac{1}{10} = \frac{13}{10}.$$

Definition 6.4.1 Let $(S, \Pr)$ be a probability space and let $X : S \to \mathbb{R}$ be a random variable. The *expected value* of X is defined to be

$$\mathbb{E}(X) = \sum_{\omega \in S} X(\omega) \cdot \Pr(\omega),$$

provided this summation converges absolutely[1].

6.4.1 Some Examples

Flipping a coin: Assume we flip a fair coin, in which case the sample space is $S = \{H, T\}$ and $\Pr(H) = \Pr(T) = 1/2$. Define the random variable X to have value

$$X = \begin{cases} 1 & \text{if the coin comes up heads,} \\ 0 & \text{if the coin comes up tails.} \end{cases}$$

Thus, as a function $X : S \to \mathbb{R}$, we have $X(H) = 1$ and $X(T) = 0$. The expected value $\mathbb{E}(X)$ of X is equal to

$$\begin{aligned} \mathbb{E}(X) &= X(H) \cdot \Pr(H) + X(T) \cdot \Pr(T) \\ &= 1 \cdot \frac{1}{2} + 0 \cdot \frac{1}{2} \\ &= \frac{1}{2}. \end{aligned}$$

This example shows that the term "expected value" is a bit misleading: $\mathbb{E}(X)$ is *not* the value that we expect to observe, because the value of X is *never* equal to its expected value.

Rolling a die: Assume we roll a fair die. Define the random variable X to be the value of the result. Then, X takes each of the values in $\{1, 2, 3, 4, 5, 6\}$ with equal probability $1/6$, and we get

$$\begin{aligned} \mathbb{E}(X) &= 1 \cdot \frac{1}{6} + 2 \cdot \frac{1}{6} + 3 \cdot \frac{1}{6} + 4 \cdot \frac{1}{6} + 5 \cdot \frac{1}{6} + 6 \cdot \frac{1}{6} \\ &= \frac{7}{2}. \end{aligned}$$

[1] The series $\sum_{n=0}^{\infty} a_n$ converges absolutely if the series $\sum_{n=0}^{\infty} |a_n|$ converges. If a series converges absolutely, then we can change the order of summation without changing the value of the series.

Now define the random variable Y to be equal to one divided by the result of the die. In other words, $Y = 1/X$. This random variable takes each of the values in $\{1, 1/2, 1/3, 1/4, 1/5, 1/6\}$ with equal probability $1/6$, and we get

$$\begin{aligned}\mathbb{E}(Y) &= 1 \cdot \frac{1}{6} + \frac{1}{2} \cdot \frac{1}{6} + \frac{1}{3} \cdot \frac{1}{6} + \frac{1}{4} \cdot \frac{1}{6} + \frac{1}{5} \cdot \frac{1}{6} + \frac{1}{6} \cdot \frac{1}{6} \\ &= \frac{49}{120}.\end{aligned}$$

Note that $\mathbb{E}(Y) \neq 1/\mathbb{E}(X)$. Thus, this example shows that, in general, $\mathbb{E}(1/X) \neq 1/\mathbb{E}(X)$.

Rolling two dice: Consider a fair red die and a fair blue die, and assume we roll them independently. The sample space is

$$S = \{(i, j) : 1 \leq i \leq 6, 1 \leq j \leq 6\},$$

where i is the result of the red die and j is the result of the blue die. Each outcome (i, j) in S has the same probability of $1/36$.

Let X be the random variable whose value is equal to the sum of the results of the two rolls. As a function $X : S \to \mathbb{R}$, we have $X(i, j) = i+j$. The matrix below gives all possible values of X. The leftmost column indicates the result of the red die, the top row indicates the result of the blue die, and each other entry is the corresponding value of X.

	1	2	3	4	5	6
1	2	3	4	5	6	7
2	3	4	5	6	7	8
3	4	5	6	7	8	9
4	5	6	7	8	9	10
5	6	7	8	9	10	11
6	7	8	9	10	11	12

The expected value $\mathbb{E}(X)$ of X is equal to

$$\begin{aligned}
\mathbb{E}(X) &= \sum_{(i,j)\in S} X(i,j)\cdot \Pr(i,j) \\
&= \sum_{(i,j)\in S} (i+j)\cdot \frac{1}{36} \\
&= \frac{1}{36}\sum_{(i,j)\in S} (i+j) \\
&= \frac{1}{36}\cdot \text{the sum of all 36 entries in the matrix} \\
&= \frac{1}{36}\cdot 252 \\
&= 7.
\end{aligned}$$

6.4.2 Comparing the Expected Values of Comparable Random Variables

Consider a probability space $(S, \Pr)$, and let X and Y be two random variables on S. Recall that X and Y are functions that map elements of S to real numbers. We will write $X \leq Y$, if for each element $\omega \in S$, we have $X(\omega) \leq Y(\omega)$. In other words, the value of X is at most the value of Y, no matter which outcome ω is chosen. The following lemma should not be surprising:

Lemma 6.4.2 *Let $(S, \Pr)$ be a probability space and let X and Y be two random variables on S. If $X \leq Y$, then $\mathbb{E}(X) \leq \mathbb{E}(Y)$.*

Proof. Using Definition 6.4.1 and the assumption that $X \leq Y$, we obtain

$$\begin{aligned}
\mathbb{E}(X) &= \sum_{\omega\in S} X(\omega)\cdot \Pr(\omega) \\
&\leq \sum_{\omega\in S} Y(\omega)\cdot \Pr(\omega) \\
&= \mathbb{E}(Y).
\end{aligned}$$

∎

6.4.3 An Alternative Expression for the Expected Value

In the last example of Section 6.4.1, we used Definition 6.4.1 to compute the expected value $\mathbb{E}(X)$ of the random variable X that was defined to be the sum of the results when rolling two fair and independent dice. This was a painful way to compute $\mathbb{E}(X)$, because we added all 36 entries in the matrix. There is a slightly easier way to determine $\mathbb{E}(X)$: By looking at the matrix, we see that the value 4 occurs three times. Thus, the event "$X = 4$" has size 3, i.e., if we consider the subset of the sample space S that corresponds to this event, then this subset has size 3. Similarly, the event "$X = 7$" has size 6, because the value 7 occurs 6 times in the matrix. The table below lists the sizes of all non-empty events, together with their probabilities.

event	size of event	probability
$X = 2$	1	1/36
$X = 3$	2	2/36
$X = 4$	3	3/36
$X = 5$	4	4/36
$X = 6$	5	5/36
$X = 7$	6	6/36
$X = 8$	5	5/36
$X = 9$	4	4/36
$X = 10$	3	3/36
$X = 11$	2	2/36
$X = 12$	1	1/36

Based on this, we get

$$\begin{aligned}\mathbb{E}(X) &= 2 \cdot \frac{1}{36} + 3 \cdot \frac{2}{36} + 4 \cdot \frac{3}{36} + 5 \cdot \frac{4}{36} + 6 \cdot \frac{5}{36} + 7 \cdot \frac{6}{36} + \\ &\quad 8 \cdot \frac{5}{36} + 9 \cdot \frac{4}{36} + 10 \cdot \frac{3}{36} + 11 \cdot \frac{2}{36} + 12 \cdot \frac{1}{36} \\ &= 7.\end{aligned}$$

Even though this is still quite painful, less computation is needed. What we have done is the following: In the definition of $\mathbb{E}(X)$, i.e.,

$$\mathbb{E}(X) = \sum_{(i,j) \in S} X(i,j) \cdot \Pr(i,j),$$

we rearranged the terms in the summation. That is, instead of taking the sum over all elements (i, j) in S,

- we grouped together all outcomes (i, j) for which $X(i, j) = i + j$ has the same value, say, k,
- we multiplied this common value k by the probability that X is equal to k,
- and we took the sum of the resulting products over all possible values of k.

This resulted in

$$\mathbb{E}(X) = \sum_{k=2}^{12} k \cdot \Pr(X = k).$$

The following lemma states that we can do this for any random variable.

Lemma 6.4.3 *Let $(S, \Pr)$ be a probability space and let $X : S \to \mathbb{R}$ be a random variable. The expected value of X is equal to*

$$\mathbb{E}(X) = \sum_{x} x \cdot \Pr(X = x).$$

Proof. Recall that the event "$X = x$" corresponds to the subset

$$A_x = \{\omega \in S : X(\omega) = x\}$$

of the sample space S. We have

$$\begin{aligned}
\mathbb{E}(X) &= \sum_{\omega \in S} X(\omega) \cdot \Pr(\omega) \\
&= \sum_{x} \sum_{\omega : X(\omega) = x} X(\omega) \cdot \Pr(\omega) \\
&= \sum_{x} \sum_{\omega : X(\omega) = x} x \cdot \Pr(\omega) \\
&= \sum_{x} \sum_{\omega \in A_x} x \cdot \Pr(\omega) \\
&= \sum_{x} x \sum_{\omega \in A_x} \Pr(\omega) \\
&= \sum_{x} x \cdot \Pr\left(A_x\right) \\
&= \sum_{x} x \cdot \Pr(X = x).
\end{aligned}$$

∎

When determining the expected value of a random variable X, it is usually easier to use Lemma 6.4.3 than Definition 6.4.1. To use Lemma 6.4.3, you have to do the following:

- Determine all values x that X can take, i.e., determine the *range* of the function X.
- For each such value x, determine $\Pr(X = x)$.
- Compute the sum of all products $x \cdot \Pr(X = x)$.

Expected value of a random variable $X : S \to \mathbb{R}$:

- Definition 6.4.1: $\mathbb{E}(X) = \sum_{\omega \in S} X(\omega) \cdot \Pr(\omega)$. This is a sum over all elements of the *domain* of X.
- Lemma 6.4.3: $\mathbb{E}(X) = \sum_x x \cdot \Pr(X = x)$. This is a sum over all elements of the *range* of X.

6.5 Linearity of Expectation

In this section, we will present one of the most useful tools for determining expected values. Consider a probability space $(S, \Pr)$, and let X and Y be two random variables on S. Recall that X and Y are functions that map elements of S to real numbers. Let a and b be two real numbers, and let $Z : S \to \mathbb{R}$ be the random variable defined by

$$Z(\omega) = a \cdot X(\omega) + b \cdot Y(\omega)$$

for all elements ω in S. Thus, we combine the random variables X and Y, together with the real numbers a and b, into a new random variable Z on the same sample space S. Usually, we just write this new random variable as $Z = aX + bY$.

The *Linearity of Expectation* tells us how to obtain the expected value of Z from the expected values of X and Y:

Theorem 6.5.1 *Let $(S, \Pr)$ be a probability space. For any two random variables X and Y on S, and for any two real numbers a and b,*

$$\mathbb{E}(aX + bY) = a \cdot \mathbb{E}(X) + b \cdot \mathbb{E}(Y).$$

Proof. We write $Z = aX + bY$. Using Definition 6.4.1, we get

$$\begin{aligned}
\mathbb{E}(Z) &= \sum_{\omega \in S} Z(\omega) \cdot \Pr(\omega) \\
&= \sum_{\omega \in S} (a \cdot X(\omega) + b \cdot Y(\omega)) \cdot \Pr(\omega) \\
&= a \sum_{\omega \in S} X(\omega) \cdot \Pr(\omega) + b \sum_{\omega \in S} Y(\omega) \cdot \Pr(\omega) \\
&= a \cdot \mathbb{E}(X) + b \cdot \mathbb{E}(Y).
\end{aligned}$$

∎

Let us return to the example in which we roll two fair and independent dice, one being red and the other being blue. Define the random variable X to be the sum of the results of the two rolls. We have seen two ways to compute the expected value $\mathbb{E}(X)$ of X. We now present a third way, which is the easiest one: We define two random variables

$$Y = \text{ the result of the red die}$$

and

$$Z = \text{ the result of the blue die.}$$

In Section 6.4.1, we have seen that

$$\mathbb{E}(Y) = 1 \cdot \frac{1}{6} + 2 \cdot \frac{1}{6} + 3 \cdot \frac{1}{6} + 4 \cdot \frac{1}{6} + 5 \cdot \frac{1}{6} + 6 \cdot \frac{1}{6} = \frac{7}{2}.$$

By the same computation, we have

$$\mathbb{E}(Z) = \frac{7}{2}.$$

Observe that

$$X = Y + Z.$$

Then, by the Linearity of Expectation (i.e., Theorem 6.5.1), we have

$$\begin{aligned}\mathbb{E}(X) &= \mathbb{E}(Y+Z)\\ &= \mathbb{E}(Y)+\mathbb{E}(Z)\\ &= \frac{7}{2}+\frac{7}{2}\\ &= 7.\end{aligned}$$

We have stated the Linearity of Expectation for two random variables. The proof of Theorem 6.5.1 can easily be generalized to any finite sequence of random variables:

Theorem 6.5.2 *Let $(S, \Pr)$ be a probability space, let $n \geq 2$ be an integer, let $X_1, X_2, \ldots, X_n$ be a sequence of random variables on S, and let $a_1, a_2, \ldots, a_n$ be a sequence of real numbers. Then,*

$$\mathbb{E}\left(\sum_{i=1}^{n} a_i X_i\right) = \sum_{i=1}^{n} a_i \cdot \mathbb{E}\left(X_i\right).$$

The following theorem states that the Linearity of Expectation also holds for infinite sequences of random variables:

Theorem 6.5.3 *Let $(S, \Pr)$ be a probability space and let $X_1, X_2, \ldots$ be an infinite sequence of random variables on S such that the infinite series*

$$\sum_{i=1}^{\infty} \mathbb{E}\left(|X_i|\right)$$

converges. Then,

$$\mathbb{E}\left(\sum_{i=1}^{\infty} X_i\right) = \sum_{i=1}^{\infty} \mathbb{E}\left(X_i\right).$$

Proof. Define the random variable X to be

$$X = \sum_{i=1}^{\infty} X_i.$$

That is, as a function $X : S \to \mathbb{R}$, we have

$$X(\omega) = \sum_{i=1}^{\infty} X_i(\omega)$$

for all elements ω in S.

The derivation below uses Definition 6.4.1 and the assumption that the infinite series $\sum_{i=1}^{\infty} \mathbb{E}\left(|X_i|\right)$ converges, which allows us to change the order of summation without changing the value of the series:

$$\begin{aligned}
\sum_{i=1}^{\infty} \mathbb{E}\left(X_i\right) &= \sum_{i=1}^{\infty} \sum_{\omega \in S} X_i(\omega) \cdot \Pr(\omega) \\
&= \sum_{\omega \in S} \sum_{i=1}^{\infty} X_i(\omega) \cdot \Pr(\omega) \\
&= \sum_{\omega \in S} \Pr(\omega) \sum_{i=1}^{\infty} X_i(\omega) \\
&= \sum_{\omega \in S} \Pr(\omega) \cdot X(\omega) \\
&= \mathbb{E}(X) \\
&= \mathbb{E}\left(\sum_{i=1}^{\infty} X_i\right).
\end{aligned}$$

∎

6.6 The Geometric Distribution

Let p be a real number with $0 < p < 1$ and consider an experiment that is *successful* with probability p and *fails* with probability $1-p$. We repeat this experiment independently until it is successful for the first time. What is the expected number of times that we perform the experiment?

We model this problem in the following way: Assume we have a coin that comes up heads with probability p and, thus, comes up tails with probability $1-p$. We flip this coin repeatedly and independently until it comes up heads for the first time. (We have seen this process in Section 5.15 for the case when $p = 1/2$.) Define the random variable X to be the number of times that we flip the coin; this includes the last coin flip, which resulted in heads. We want to determine the expected value $\mathbb{E}(X)$ of X.

The sample space is given by

$$S = \{T^{k-1}H : k \geq 1\},$$

where $T^{k-1}H$ denotes the sequence consisting of $k-1$ tails followed by one heads. Since the coin flips are independent, the outcome $T^{k-1}H$ has a probability of $(1-p)^{k-1}p = p(1-p)^{k-1}$, i.e.,

$$\Pr\left(T^{k-1}H\right) = p(1-p)^{k-1}.$$

Let us first verify that all probabilities add up to 1: Using Lemma 5.15.2, we have

$$\begin{aligned}
\sum_{k=1}^{\infty} \Pr\left(T^{k-1}H\right) &= \sum_{k=1}^{\infty} p(1-p)^{k-1} \\
&= p\sum_{k=1}^{\infty}(1-p)^{k-1} \\
&= p\sum_{\ell=0}^{\infty}(1-p)^{\ell} \\
&= p\cdot\frac{1}{1-(1-p)} \\
&= 1.
\end{aligned}$$

6.6.1 Determining the Expected Value

We are going to use Lemma 6.4.3 to determine the expected value $\mathbb{E}(X)$. We first observe that X can take any value in $\{1,2,3,\ldots\}$. For any integer $k \geq 1$, $X = k$ if and only if the coin flips give the sequence $T^{k-1}H$. It follows that

$$\Pr(X=k) = \Pr\left(T^{k-1}H\right) = p(1-p)^{k-1}. \tag{6.2}$$

By Lemma 6.4.3, we have

$$\begin{aligned}
\mathbb{E}(X) &= \sum_{k=1}^{\infty} k\cdot\Pr(X=k) \\
&= \sum_{k=1}^{\infty} kp(1-p)^{k-1} \\
&= p\sum_{k=1}^{\infty} k(1-p)^{k-1}.
\end{aligned}$$

How do we determine the infinite series on the right-hand side?

According to Lemma 5.15.2, we have

$$\sum_{k=0}^{\infty} x^k = \frac{1}{1-x},$$

for any real number x with $-1 < x < 1$. Both sides of this equation are functions of x and these two functions are equal to each other. If we differentiate both sides, we get two derivatives that are also equal to each other:

$$\sum_{k=0}^{\infty} kx^{k-1} = \frac{1}{(1-x)^2}.$$

Since for $k = 0$, the term kx^{k-1} is equal to 0, we have

$$\sum_{k=1}^{\infty} kx^{k-1} = \frac{1}{(1-x)^2}.$$

If we take $x = 1 - p$, we get

$$\begin{aligned}
\mathbb{E}(X) &= p\sum_{k=1}^{\infty} k(1-p)^{k-1} \\
&= p \cdot \frac{1}{(1-(1-p))^2} \\
&= \frac{p}{p^2} \\
&= \frac{1}{p}.
\end{aligned}$$

In Section 6.3, we have defined the distribution function of a random variable. The distribution function of the coin-flipping random variable X is given by (6.2). This function is called a geometric distribution:

Definition 6.6.1 Let p be a real number with $0 < p < 1$. A random variable X has a *geometric distribution with parameter* p, if its distribution function satisfies

$$\Pr(X = k) = p(1-p)^{k-1}$$

for any integer $k \geq 1$.

Our calculation that led to the value of $\mathbb{E}(X)$ proves the following theorem:

Theorem 6.6.2 *Let p be a real number with $0 < p < 1$ and let X be a random variable that has a geometric distribution with parameter p. Then*

$$\mathbb{E}(X) = 1/p.$$

For example, if we flip a fair coin (in which case $p = 1/2$) repeatedly and independently until it comes up heads for the first time, then the expected number of coin flips is equal to 2.

6.7 The Binomial Distribution

As in Section 6.6, we choose a real number p with $0 < p < 1$, and consider an experiment that is successful with probability p and fails with probability $1-p$. For an integer $n \geq 1$, we repeat the experiment, independently, n times. What is the expected number of times that the experiment is successful?

We again model this problem using a coin that comes up heads with probability p and, thus, comes up tails with probability $1-p$. We flip the coin, independently, n times and define the random variable X to be the number of times the coin comes up heads. We want to determine the expected value $\mathbb{E}(X)$ of X.

Since our coin comes up heads with probability p, it is reasonable to guess that $\mathbb{E}(X)$ is equal to pn. For example, if $p = 1/2$, then, on average, $n/2$ of the coin flips should come up heads. We will prove below that $\mathbb{E}(X)$ is indeed equal to pn.

6.7.1 Determining the Expected Value

Since the random variable X can take any value in $\{0, 1, 2, \ldots, n\}$, we have, by Lemma 6.4.3,

$$\mathbb{E}(X) = \sum_{k=0}^{n} k \cdot \Pr(X = k).$$

Thus, we have to determine $\Pr(X = k)$, i.e., the probability that in a sequence of n independent coin flips, the coin comes up heads exactly k times.

To give an example, assume that $n = 4$ and $k = 2$. The table below gives all $\binom{4}{2} = 6$ sequences of 4 coin flips that contain exactly 2 H's, together with their probabilities:

sequence	probability
$HHTT$	$p \cdot p \cdot (1-p) \cdot (1-p) = p^2(1-p)^2$
$HTHT$	$p \cdot (1-p) \cdot p \cdot (1-p) = p^2(1-p)^2$
$HTTH$	$p \cdot (1-p) \cdot (1-p) \cdot p = p^2(1-p)^2$
$THHT$	$(1-p) \cdot p \cdot p \cdot (1-p) = p^2(1-p)^2$
$THTH$	$(1-p) \cdot p \cdot (1-p) \cdot p = p^2(1-p)^2$
$TTHH$	$(1-p) \cdot (1-p) \cdot p \cdot p = p^2(1-p)^2$

As can be seen from this table, each of the $\binom{4}{2}$ sequences has the same probability $p^2(1-p)^2$. It follows that, if $n = 4$,

$$\Pr(X = 2) = \binom{4}{2} p^2(1-p)^2.$$

We now consider the general case. Let $n \geq 1$ and k be integers with $0 \leq k \leq n$. Then, $X = k$ if and only if there are exactly k H's in the sequence of n coin flips. The number of such sequences is equal to $\binom{n}{k}$, and each one of them has probability $p^k(1-p)^{n-k}$. Therefore, we have

$$\Pr(X = k) = \binom{n}{k} p^k(1-p)^{n-k}. \tag{6.3}$$

As a sanity check, let us use Newton's Binomial Theorem (i.e., Theorem 3.6.5) to verify that all probabilities add up to 1:

$$\begin{aligned} \sum_{k=0}^{n} \Pr(X = k) &= \sum_{k=0}^{n} \binom{n}{k} p^k(1-p)^{n-k} \\ &= ((1-p) + p)^n \\ &= 1. \end{aligned}$$

We are now ready to compute the expected value of the random vari-

able X:

$$\begin{aligned}\mathbb{E}(X) &= \sum_{k=0}^{n} k \cdot \Pr(X = k) \\ &= \sum_{k=0}^{n} k \binom{n}{k} p^k (1-p)^{n-k} \\ &= \sum_{k=1}^{n} k \binom{n}{k} p^k (1-p)^{n-k}.\end{aligned}$$

Since

$$\begin{aligned}k\binom{n}{k} &= k \cdot \frac{n!}{k!(n-k)!} \\ &= n \cdot \frac{(n-1)!}{(k-1)!(n-k)!} \\ &= n\binom{n-1}{k-1},\end{aligned}$$

we get

$$\mathbb{E}(X) = \sum_{k=1}^{n} n \binom{n-1}{k-1} p^k (1-p)^{n-k}.$$

By changing the summation variable from k to $\ell + 1$, we get

$$\begin{aligned}\mathbb{E}(X) &= \sum_{\ell=0}^{n-1} n \binom{n-1}{\ell} p^{\ell+1} (1-p)^{n-1-\ell} \\ &= pn \sum_{\ell=0}^{n-1} \binom{n-1}{\ell} p^{\ell} (1-p)^{n-1-\ell}.\end{aligned}$$

By Newton's Binomial Theorem (i.e., Theorem 3.6.5), the summation is equal to

$$((1-p)+p)^{n-1} = 1.$$

Therefore, we get

$$\begin{aligned}\mathbb{E}(X) &= pn \cdot 1 \\ &= pn.\end{aligned}$$

We have done the following: Our intuition told us that $\mathbb{E}(X) = pn$. Then, we went through a painful calculation to show that our intuition was correct. There must be an easier way to show that $\mathbb{E}(X) = pn$. We will show below that there is indeed a much easier way.

6.7.2 Using the Linearity of Expectation

We define a sequence $X_1, X_2, \ldots, X_n$ of random variables as follows: For each i with $1 \leq i \leq n$,

$$X_i = \begin{cases} 1 & \text{if the } i\text{-th coin flip results in heads,} \\ 0 & \text{if the } i\text{-th coin flip results in tails.} \end{cases}$$

Observe that

$$X = X_1 + X_2 + \cdots + X_n,$$

because

- X counts the number of heads in the sequence of n coin flips, and
- the summation on the right-hand side is equal to the number of 1's in the sequence $X_1, X_2, \ldots, X_n$, which, by definition, is equal to the number of heads in the sequence of n coin flips.

Using the Linearity of Expectation (see Theorem 6.5.2), we get

$$\begin{aligned} \mathbb{E}(X) &= \mathbb{E}\left(\sum_{i=1}^{n} X_i\right) \\ &= \sum_{i=1}^{n} \mathbb{E}\left(X_i\right). \end{aligned}$$

Thus, we have to determine the expected value of X_i. Since X_i is either 1 or 0, we have, using Lemma 6.4.3,

$$\begin{aligned} \mathbb{E}\left(X_i\right) &= 1 \cdot \Pr\left(X_i = 1\right) + 0 \cdot \Pr\left(X_i = 0\right) \\ &= \Pr\left(X_i = 1\right) \\ &= \Pr(\text{the } i\text{-th coin flip results in heads}) \\ &= p. \end{aligned}$$

We conclude that

$$\begin{aligned}\mathbb{E}(X) &= \sum_{i=1}^{n} \mathbb{E}\left(X_i\right) \\ &= \sum_{i=1}^{n} p \\ &= pn.\end{aligned}$$

I hope you agree that this is much easier than what we did before.

The distribution function of the random variable X is given by (6.3). This function is called a binomial distribution:

Definition 6.7.1 Let $n \geq 1$ be an integer and let p be a real number with $0 < p < 1$. A random variable X has a *binomial distribution with parameters* n and p, if its distribution function satisfies

$$\Pr(X = k) = \binom{n}{k} p^k (1-p)^{n-k}$$

for any integer k with $0 \leq k \leq n$.

Our calculation that led to the value of $\mathbb{E}(X)$ proves the following theorem:

Theorem 6.7.2 *Let $n \geq 1$ be an integer, let p be a real number with $0 < p < 1$, and let X be a random variable that has a binomial distribution with parameters n and p. Then*

$$\mathbb{E}(X) = pn.$$

6.8 Indicator Random Variables

In Section 6.7, we considered the random variable X whose value is equal to the number of heads in a sequence of n independent coin flips. In Section 6.7.2, we defined a sequence $X_1, X_2, \ldots, X_n$ of random variables, where $X_i = 1$ if the i-th coin flip results in heads and $X_i = 0$ otherwise. This random variable X_i *indicates* whether or not the i-th flip in the sequence is heads. Because of this, we call X_i an indicator random variable.

Definition 6.8.1 A random variable X is an *indicator random variable*, if it can only take values in $\{0, 1\}$.

As we have already seen in Section 6.7.2, the expected value of an indicator random variable is easy to determine:

Lemma 6.8.2 *If X is an indicator random variable, then*

$$\mathbb{E}(X) = \Pr(X = 1).$$

Proof. Since X is either 0 or 1, we have, using Lemma 6.4.3,

$$\begin{aligned} \mathbb{E}(X) &= 0 \cdot \Pr(X = 0) + 1 \cdot \Pr(X = 1) \\ &= \Pr(X = 1). \end{aligned}$$

∎

In the following subsections, we will see some examples of how indicator random variables can be used to compute the expected value of non-trivial random variables.

6.8.1 Runs in Random Bitstrings

Let n be a large integer. We generate a random bitstring

$$R = r_1 r_2 \ldots r_n$$

by flipping a fair coin, independently, n times. Let $k \geq 1$ be an integer. Recall from Section 5.14 that a *run of length k* is a consecutive subsequence of R, all of whose bits are equal. Define the random variable X to be the number of runs of length k.

For example, if R is the bitstring

0	0	1	1	1	1	1	0	0	0	1	1	0	0	0	0
1	2	3	4	5	6	7	8	9	10	11	12	13	14	15	16

and $k = 3$, then $X = 6$, because R contains 6 runs of length 3, starting at positions 3, 4, 5, 8, 13, and 14.

We want to determine the expected value $\mathbb{E}(X)$ of X.

A run of length k can start at any of the positions $1, 2, \ldots, n-k+1$. Our approach will be to define an indicator random variable that tells us whether or not the subsequence of length k that starts at any such position is a run. Thus, for any i with $1 \leq i \leq n-k+1$, we define the indicator random variable

$$X_i = \begin{cases} 1 & \text{if the subsequence } r_i r_{i+1} \ldots r_{i+k-1} \text{ is a run,} \\ 0 & \text{otherwise.} \end{cases}$$

Using Lemma 6.8.2, we get

$$\mathbb{E}\left(X_i\right) = \Pr\left(X_i = 1\right).$$

Since $X_i = 1$ if and only if all bits in the subsequence $r_i r_{i+1} \ldots r_{i+k-1}$ are 0 or all bits in this subsequence are 1, we have

$$\begin{aligned} \mathbb{E}\left(X_i\right) &= \Pr\left(X_i = 1\right) \\ &= (1/2)^k + (1/2)^k \\ &= 1/2^{k-1}. \end{aligned}$$

Since

$$X = \sum_{i=1}^{n-k+1} X_i,$$

the Linearity of Expectation (see Theorem 6.5.2) implies that

$$\begin{aligned} \mathbb{E}(X) &= \mathbb{E}\left(\sum_{i=1}^{n-k+1} X_i\right) \\ &= \sum_{i=1}^{n-k+1} \mathbb{E}\left(X_i\right) \\ &= \sum_{i=1}^{n-k+1} 1/2^{k-1} \\ &= \frac{n-k+1}{2^{k-1}}. \end{aligned}$$

Observe that the random variables $X_1, X_2, \ldots, X_{n+k-1}$ are not mutually independent. (Do you see why?) Nevertheless, our derivation is correct,

because the Linearity of Expectation is valid for *any* sequence of random variables; independence is *not* needed.

For example, if we take $k = 1 + \log n$, then $2^{k-1} = 2^{\log n} = n$, so that

$$\mathbb{E}(X) = \frac{n - \log n}{n} = 1 - \frac{\log n}{n}.$$

Thus, for large values of n, the expected number of runs of length $1 + \log n$ is very close to 1. This is in line with Section 5.14, because we proved there that it is very likely that the sequence contains a run of length about $\log n$.

If we take $k = 1 + \frac{1}{2}\log n$, then

$$2^{k-1} = 2^{(\log n)/2} = 2^{\log \sqrt{n}} = \sqrt{n}$$

and

$$\mathbb{E}(X) = \frac{n - \frac{1}{2}\log n}{\sqrt{n}} = \sqrt{n} - \frac{\log n}{2\sqrt{n}}.$$

Thus, for large values of n, the expected number of runs of length $1 + \frac{1}{2}\log n$ is very close to $\sqrt{n}$.

6.8.2 Largest Elements in Prefixes of Random Permutations

Let $n \geq 1$ be an integer and consider a sequence $s_1, s_2, \ldots, s_n$ of n numbers. The following algorithm computes the largest element in this sequence:

Algorithm FINDMAX$(s_1, s_2, \ldots, s_n)$**:**

```
max = −∞;
for i = 1 to n
do if s_i > max
    then max = s_i        (*)
    endif
endfor;
return max
```

We would like to know the number of times that line (*) is executed, i.e., the number of times that the value of the variable *max* changes. For example, if the input sequence is

$$3, 2, 5, 4, 6, 1,$$

then the value of *max* changes 3 times, namely when we encounter 3, 5, and 6. On the other hand, for the sequence

$$6, 5, 4, 3, 2, 1,$$

the value of *max* changes only once, whereas for

$$1, 2, 3, 4, 5, 6,$$

it changes 6 times.

Assume that the input sequence $s_1, s_2, \ldots, s_n$ is a uniformly random permutation of the set $\{1, 2, \ldots, n\}$. Thus, each permutation has probability $1/n!$ of being the input. We define a random variable X whose value is equal to the number of times that line (*) is executed when running algorithm FindMax$(s_1, s_2, \ldots, s_n)$. We are interested in the expected value $\mathbb{E}(X)$ of this random variable.

The algorithm makes n iterations. In each iteration, line (*) is either executed or not executed. We define, for each iteration, an indicator random variable that tells us whether or not line (*) is executed during that iteration. That is, for any i with $1 \leq i \leq n$, we define

$$X_i = \begin{cases} 1 & \text{if line (*) is executed in the } i\text{-th iteration,} \\ 0 & \text{otherwise.} \end{cases}$$

Since

$$X = \sum_{i=1}^{n} X_i,$$

it follows from the Linearity of Expectation (see Theorem 6.5.2) that

$$\begin{aligned} \mathbb{E}(X) &= \mathbb{E}\left(\sum_{i=1}^{n} X_i\right) \\ &= \sum_{i=1}^{n} \mathbb{E}\left(X_i\right) \\ &= \sum_{i=1}^{n} \Pr\left(X_i = 1\right). \end{aligned}$$

How do we determine $\Pr(X_i = 1)$? Observe that $X_i = 1$ if and only if the maximum of the subsequence $s_1, s_2, \ldots, s_i$ is at the last position in

this subsequence. Since the entire sequence $s_1, s_2, \ldots, s_n$ is a uniformly random permutation of the set $\{1, 2, \ldots, n\}$, the elements in the subsequence $s_1, s_2, \ldots, s_i$ are in a uniformly random order as well. The largest element in this subsequence is in any of the i positions with equal probability $1/i$. In particular, the probability that the largest element is at the last position in this subsequence is equal to $1/i$. It follows that

$$\Pr(X_i = 1) = 1/i.$$

This can be proved in a more formal way as follows: By the Product Rule, the number of permutations $s_1, s_2, \ldots, s_n$ of $\{1, 2, \ldots, n\}$ for which s_i is the largest element among $s_1, s_2, \ldots, s_i$ is equal to

$$\binom{n}{i}(i-1)!(n-i)! = n!/i.$$

(Do you see why?) Therefore,

$$\Pr(X_i = 1) = \frac{n!/i}{n!} = 1/i.$$

Thus,

$$\begin{aligned}
\mathbb{E}(X) &= \sum_{i=1}^{n} \Pr(X_i = 1) \\
&= \sum_{i=1}^{n} 1/i \\
&= 1 + \frac{1}{2} + \frac{1}{3} + \cdots + \frac{1}{n}.
\end{aligned}$$

The number on the right-hand side is called the *harmonic number* and denoted by H_n. In the following subsection, we will show that H_n is approximately equal to $\ln n$. Thus, the expected number of times that line (*) of algorithm FindMax is executed, when given as input a uniformly random permutation of $\{1, 2, \ldots, n\}$, is about $\ln n$.

As a final remark, the indicator random variables $X_1, X_2, \ldots, X_n$ that we have introduced above are mutually independent; see Exercise 5.98. Keep in mind, however, that we do not need this, because the Linearity of Expectation does not require these random variables to be mutually independent.

6.8.3 Estimating the Harmonic Number

Consider a positive real-valued decreasing function $f : [1, \infty) \to \mathbb{R}$. Thus, if $1 \leq x < x'$, then $f(x) \geq f(x') > 0$. For any integer $n \geq 1$, we would like to estimate the summation

$$\sum_{i=1}^{n} f(i).$$

For example, if we take $f(x) = 1/x$, then the summation is the harmonic number H_n of the previous subsection.

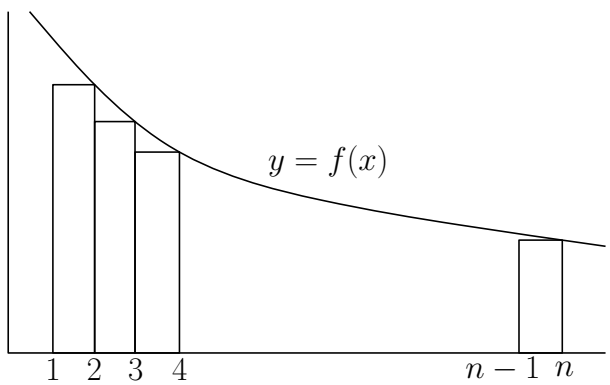

For each i with $2 \leq i \leq n$, draw the rectangle with bottom-left corner at the point $(i-1, 0)$ and top-right corner at the point $(i, f(i))$, as in the figure below.

The area of the i-th rectangle is equal to $f(i)$ and, thus,

$$\sum_{i=1}^{n} f(i)$$

is equal to the sum of

- $f(1)$ and
- the total area of the $n-1$ rectangles.

Since f is decreasing, the rectangles are below the graph $y = f(x)$. It follows that the total area of the $n-1$ rectangles is less than or equal to the area between f and the x-axis, between $x = 1$ and $x = n$. We conclude that

$$\sum_{i=1}^{n} f(i) \leq f(1) + \int_{1}^{n} f(x)\, dx. \tag{6.4}$$

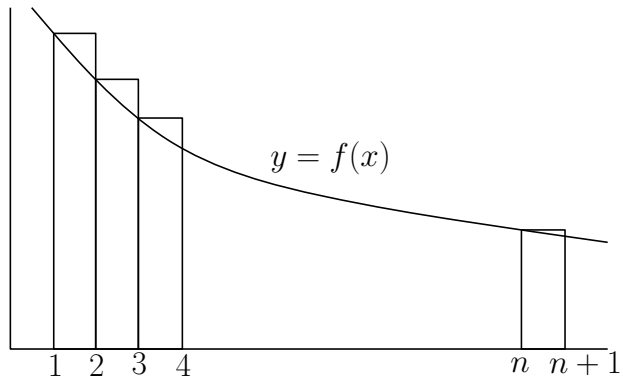

To obtain a lower bound on the summation, we modify the figure as indicated below: For each i with $1 \le i \le n$, draw the rectangle with bottom-left corner at the point $(i, 0)$ and top-right corner at the point $(i+1, f(i))$; see the figure below.

In this case, the graph $y = f(x)$ is below the top sides of the rectangles and, therefore,

$$\sum_{i=1}^{n} f(i) \ge \int_{1}^{n+1} f(x)\,dx. \tag{6.5}$$

If we apply (6.4) and (6.5) to the function $f(x) = 1/x$, then we get

$$\begin{aligned} H_n &= \sum_{i=1}^{n} \frac{1}{i} \\ &\le 1 + \int_{1}^{n} \frac{dx}{x} \\ &= 1 + \ln n \end{aligned}$$

and

$$\begin{aligned} H_n &= \sum_{i=1}^{n} \frac{1}{i} \\ &\ge \int_{1}^{n+1} \frac{dx}{x} \\ &= \ln(n+1) \\ &\ge \ln n. \end{aligned}$$

We have proved the following result:

Lemma 6.8.3 *For any integer $n \geq 1$, the harmonic number $H_n = \sum_{i=1}^{n} 1/i$ satisfies*

$$\ln n \leq H_n \leq 1 + \ln n.$$

6.9 The Insertion-Sort Algorithm

InsertionSort is a simple sorting algorithm that takes as input an array $A[1 \ldots n]$ of numbers. The algorithm uses a for-loop in which a variable i runs from 2 to n. At the start of the i-th iteration,

- the subarray $A[1 \ldots i-1]$ is sorted, whereas
- the algorithm has not yet seen any of the elements in the subarray $A[i \ldots n]$.

In the i-th iteration, the algorithm takes the element $A[i]$ and repeatedly swaps it with its left neighbor until the subarray $A[1 \ldots i]$ is sorted. The pseudocode of this algorithm is given below.

```
Algorithm InsertionSort(A[1...n]):

    for i = 2 to n
    do j = i;
        while j > 1 and A[j] < A[j-1]
        do swap A[j] and A[j-1];
            j = j-1
        endwhile
    endfor
```

We are interested in the total number of swaps that are made by this algorithm. The worst-case happens when the input array is sorted in reverse order, in which case the total number of swaps is equal to

$$1 + 2 + 3 + \cdots + (n-1) = \binom{n}{2}.$$

Thus, in the worst case, each of the $\binom{n}{2}$ pairs of input elements is swapped.

Assume that the input array $A[1 \ldots n]$ contains a uniformly random permutation of the set $\{1, 2, \ldots, n\}$. Thus, each permutation has probability

$1/n!$ of being the input. We define the random variable X to be the total number of swaps made when running algorithm InsertionSort$(A[1 \ldots n])$. We will determine the expected value $\mathbb{E}(X)$ of X.

Since we want to count the number of pairs of input elements that are swapped, we will use, for each pair of input elements, an indicator random variable that indicates whether or not this pair gets swapped by the algorithm. That is, for each a and b with $1 \leq a < b \leq n$, we define

$$X_{ab} = \begin{cases} 1 & \text{if } a \text{ and } b \text{ get swapped by the algorithm,} \\ 0 & \text{otherwise.} \end{cases}$$

We observe that, since $a < b$, these two elements get swapped if and only if in the input array, b is to the left of a. Since the input array contains a uniformly random permutation, the events "b is to the left of a" and "a is to the left of b" are symmetric. Therefore, we have

$$\mathbb{E}\left(X_{ab}\right) = \Pr\left(X_{ab} = 1\right) = 1/2.$$

A formal proof of this is obtained by showing that there are $n!/2$ permutations of $\{1, 2, \ldots, n\}$ in which b appears to the left of a and, thus, $n!/2$ permutations in which a appears to the left of b. (See also Exercise 5.71.)

Since each pair of input elements is swapped at most once, we have

$$X = \sum_{a=1}^{n-1} \sum_{b=a+1}^{n} X_{ab}.$$

It follows from the Linearity of Expectation (see Theorem 6.5.2) that

$$\begin{aligned} \mathbb{E}(X) &= \mathbb{E}\left(\sum_{a=1}^{n-1} \sum_{b=a+1}^{n} X_{ab}\right) \\ &= \sum_{a=1}^{n-1} \sum_{b=a+1}^{n} \mathbb{E}\left(X_{ab}\right) \\ &= \sum_{a=1}^{n-1} \sum_{b=a+1}^{n} \frac{1}{2} \\ &= \frac{1}{2}\binom{n}{2}. \end{aligned}$$

Thus, the expected number of swaps on a uniformly random input array is one half times the worst-case number of swaps.

6.10 The Quick-Sort Algorithm

We have already seen algorithm QUICKSORT in Section 1.3. This algorithm takes as input an array $A[1 \ldots n]$ of numbers, which we assume for simplicity to be pairwise distinct. A generic call QUICKSORT(A, i, j) takes two indices i and j and sorts the subarray $A[i \ldots j]$. Thus, the call QUICKSORT$(A, 1, n)$ sorts the entire array.

Algorithm QUICKSORT(A, i, j)**:**

if $i < j$
then $p =$ uniformly random element in $A[i \ldots j]$;
compare p with all other elements in $A[i \ldots j]$;
rearrange $A[i \ldots j]$ such that it has the following form (this rearranging defines the value of k):

$< p$	p	$> p$
i	k	j

QUICKSORT$(A, i, k-1)$;
QUICKSORT$(A, k+1, j)$
endif

The element p is called the *pivot*. We have seen in Section 1.3 that the worst-case running time of algorithm QUICKSORT$(A, 1, n)$ is $\Theta(n^2)$. In this section, we will prove that the expected running time is only $O(n \log n)$.

We assume for simplicity that the input array is a permutation of the set $\{1, 2, \ldots, n\}$. We do not make any other assumption about the input. In particular, we do not assume that the input is a random permutation. The only place where randomization is used is when the pivot is chosen: It is chosen uniformly at random in the subarray on which QUICKSORT is called.

The quantity that we will analyze is the total number of *comparisons* (between pairs of input elements) that are made during the entire execution of algorithm QUICKSORT$(A, 1, n)$. In such a comparison, the algorithm takes two distinct input elements, say a and b, and decides whether $a < b$ or $a > b$. Observe from the pseudocode that the only comparisons being made are between the pivot and all other elements in the subarray that is the input to the current call to QUICKSORT. Since the operation "compare a to b" is

the same as the operation "compare b to a" (even though the outcomes are opposite), we will assume below that in such a comparison, $a < b$.

We define the random variable X to be the total number of comparisons that are made by algorithm QuickSort$(A, 1, n)$. We will prove that the expected value of X satisfies $\mathbb{E}(X) = O(n \log n)$.

For each a and b with $1 \leq a < b \leq n$, we consider the indicator random variable

$$X_{ab} = \begin{cases} 1 & \text{if } a \text{ and } b \text{ are compared to each other when} \\ & \text{running QuickSort}(A, 1, n), \\ 0 & \text{otherwise.} \end{cases}$$

Since each pair of input elements is compared at most once, we have

$$X = \sum_{a=1}^{n-1} \sum_{b=a+1}^{n} X_{ab}.$$

It follows from the Linearity of Expectation (see Theorem 6.5.2) that

$$\begin{aligned} \mathbb{E}(X) &= \mathbb{E}\left(\sum_{a=1}^{n-1} \sum_{b=a+1}^{n} X_{ab}\right) \\ &= \sum_{a=1}^{n-1} \sum_{b=a+1}^{n} \mathbb{E}\left(X_{ab}\right) \\ &= \sum_{a=1}^{n-1} \sum_{b=a+1}^{n} \Pr\left(X_{ab} = 1\right). \end{aligned}$$

We consider two input elements a and b with $1 \leq a < b \leq n$. We are going to determine $\Pr\left(X_{ab} = 1\right)$, i.e., the probability that the elements a and b are compared to each other when running algorithm QuickSort$(A, 1, n)$. Consider the set

$$S_{ab} = \{a, a+1, \ldots, b\}.$$

At the start of algorithm QuickSort$(A, 1, n)$, all elements of the set S_{ab} are part of the input. Consider the first pivot p that is chosen. We observe the following:

- Assume that $p \notin S_{ab}$.

- If $p < a$, then after the algorithm has rearranged the input array, all elements of the set S_{ab} are to the right of p and, thus, all these elements are part of the input for the recursive call QuickSort$(A, k+1, n)$. During the rearranging, a and b have not been compared to each other. However, they *may* be compared to each other during later recursive calls.
- If $p > b$, then after the algorithm has rearranged the input array, all elements of the set S_{ab} are to the left of p and, thus, all these elements are part of the input for the recursive call QuickSort$(A, 1, k-1)$. During the rearranging, a and b have not been compared to each other. However, they *may* be compared to each other during later recursive calls.

- Assume that $p \in S_{ab}$.
  - If $p \neq a$ and $p \neq b$, then after the algorithm has rearranged the input array, a is to the left of p and b is to the right of p. During the rearranging, a and b have not been compared to each other. Also, since a and b have been "separated", they will not be compared to each other during later recursive calls. Thus, we have $X_{ab} = 0$.
  - If $p = a$ or $p = b$, then during the rearranging, a and b have been compared to each other. Thus, we have $X_{ab} = 1$. (Note that in later recursive calls, a and b will not be compared to each other again.)

We conclude that whether or not a and b are compared to each other is completely determined by the element of the set S_{ab} that is the first element in this set to be chosen as a pivot. If this element is equal to a or b, then $X_{ab} = 1$. On the other hand, if this element belongs to $S_{ab} \setminus \{a, b\}$, then $X_{ab} = 0$. Since

- in any recursive call, the pivot is chosen uniformly at random from the subarray that is the input for this call, and
- at the start of the first recursive call in which the pivot belongs to the set S_{ab}, all elements of this set are part of the input for this call,

each of the $b - a + 1$ elements of S_{ab} has the same probability of being the

first element of S_{ab} that is chosen as a pivot. It follows that

$$\Pr\left(X_{ab} = 1\right) = \frac{2}{b-a+1}.$$

We conclude that

$$\begin{aligned}
\mathbb{E}(X) &= \sum_{a=1}^{n-1} \sum_{b=a+1}^{n} \Pr\left(X_{ab} = 1\right) \\
&= \sum_{a=1}^{n-1} \sum_{b=a+1}^{n} \frac{2}{b-a+1} \\
&= 2\sum_{a=1}^{n-1} \left(\frac{1}{2} + \frac{1}{3} + \cdots + \frac{1}{n-a+1}\right) \\
&\leq 2\sum_{a=1}^{n-1} \left(\frac{1}{2} + \frac{1}{3} + \cdots + \frac{1}{n}\right) \\
&= 2\sum_{a=1}^{n-1} \left(H_n - 1\right) \\
&= 2(n-1)\left(H_n - 1\right) \\
&\leq 2n\left(H_n - 1\right),
\end{aligned}$$

where H_n is the harmonic number that we have seen in Sections 6.8.2 and 6.8.3. Using Lemma 6.8.3, it follows that

$$\mathbb{E}(X) \leq 2n \ln n.$$

6.11 Skip Lists

Consider a set S of n numbers. We would like to store these numbers in a data structure that supports the following operations:

- SEARCH(x): This operation returns the largest element in the set S that is less than or equal to x.
- INSERT(x): This operation inserts the number x into the set S.
- DELETE(x): This operation deletes the number x from the set S.

A standard data structure for this problem is a balanced binary search tree (such as a red-black tree or an AVL-tree), which allows each of these three operations to be performed in $O(\log n)$ time. Searching in a binary search tree is straightforward, but keeping the tree balanced after an insertion or deletion is cumbersome.

In this section, we introduce *skip lists* as an alternative data structure. A skip list is constructed using the outcomes of coin flips, which result in a structure that is balanced in the expected sense. Because of this, the insertion and deletion algorithms become straightforward: We, as a programmer, do not have to take care of rebalancing operations, because the coin flips take care of this.

To define a skip list for the set S of n numbers, we first construct a sequence $S_0, S_1, S_2, \ldots$ of subsets of S:

- Let $S_0 = S$.
- For $i = 0, 1, 2, \ldots$, assume that the set S_i has already been constructed. If S_i is non-empty, we do the following:
  - Initialize an empty set S_{i+1}.
  - For each element y in the set S_i, flip a fair and independent coin. If the coin comes up heads, element y is added to the set S_{i+1}.

The process terminates as soon as the next set S_{i+1} is empty.

Let h be the number of non-empty sets that are constructed by this process, and consider the sequence $S_0, S_1, \ldots, S_h$ of sets. Observe that h is a random variable and each of the sets $S_1, S_2, \ldots, S_h$ is a random subset of S.

The skip list for S consists of the following:

- For each i with $0 \leq i \leq h$, we store the sorted sequence of elements of the set S_i in a linked list L_i.
  - Each node u of L_i stores one element of S_i, which is denoted by $key(u)$.
  - Each node u of L_i stores a pointer to its successor node in L_i, which is denoted by $right(u)$. If u is the rightmost node in L_i, then $right(u) = nil$.
  - We add a *dummy node* at the beginning of L_i. The key of this node is nil and its successor is the node of L_i whose key is the smallest element in S_i.

- For each i with $1 \leq i \leq h$ and each node u of L_i, u stores a pointer to the node u' in L_{i-1} for which $key(u') = key(u)$. The node u' is denoted by $down(u)$.

- There is a pointer to the dummy node in the list L_h. We will refer to this node as the *root* of the skip list.

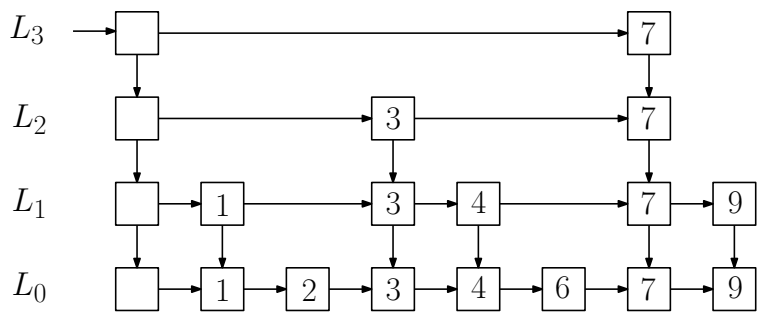

The value of h is called the *height* of the skip list. An example of a skip list of height $h = 3$ for the set $S = \{1, 2, 3, 4, 6, 7, 9\}$ is shown in the figure below.

6.11.1 Algorithm Search

The algorithm that searches for a number x keeps track of the current node u and the index i of the list L_i that contains u. Initially, u is the root of the skip list and $i = h$. At any moment, if $i \geq 1$, the algorithm tests if the key of $right(u)$ is less than x. If this is the case, then u moves one node to the right in the list L_i; otherwise, u moves to the node $down(u)$ in the list L_{i-1}. Once $i = 0$, node u moves to the right in the list L_0 and stops at the last node whose key is at most equal to x. The pseudocode of this algorithm Search(x) is given below.

Algorithm SEARCH(x)**:**

```
// returns the rightmost node u in L_0 such that key(u) ≤ x
u = root of the skip list;
i = h;
while i ≥ 1
do if right(u) ≠ nil and key(right(u)) < x
    then u = right(u)
    else u = down(u);
         i = i − 1
    endif
endwhile;
while right(u) ≠ nil and key(right(u)) ≤ x
do u = right(u)
endwhile;
return u
```

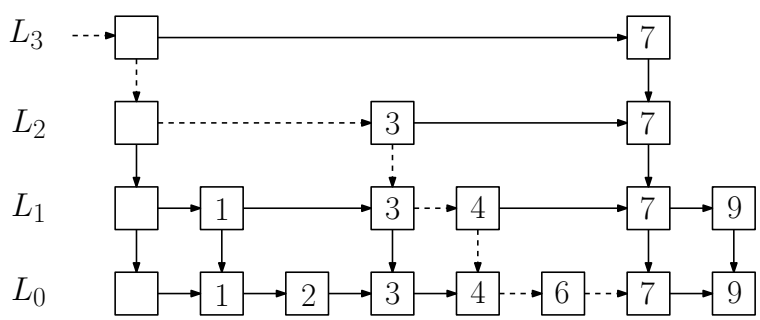

The dashed arrows in the figure below show the path that is followed when running algorithm SEARCH(7). Note that if we replace "$key(right(u)) < x$" in the first while-loop by "$key(right(u)) \leq x$", we obtain a different path that ends in the same node: This path moves from the root to the node in L_3 whose key is 7, and then it moves down to the list L_0. As we will see later, using the condition "$key(right(u)) < x$" simplifies the algorithm for deleting an element from the skip list.

6.11.2 Algorithms INSERT and DELETE

Algorithm INSERT(x) takes as input a number x and inserts it into the skip list. This algorithm works as follows:

- Run algorithm SEARCH(x) and consider the node u that is returned. We assume that $key(u) \neq x$ and, thus, x is not in the skip list yet. Observe that the new number x belongs between the nodes u and $right(u)$.
- Flip a fair and independent coin repeatedly until it comes up tails for the first time. Let k be the number of flips.
- Add the new number x to the lists $L_0, L_1, \ldots, L_{k-1}$. Note that if $k \geq h+2$, we have to add new lists $L_{h+1}, \ldots, L_{k-1}$ to the skip list (each one containing a dummy node and a node storing x), set $h = k-1$, and update the pointer to the root of the new skip list.
- When adding x to a list L_i, we have to know its predecessor in this list.
  - To find these predecessors, we modify algorithm SEARCH(x) as follows: Each time the current node u moves down, we push u onto an initially empty stack. In this way, the predecessors that we need are stored, in the correct order, on the stack.
  - An easier way that avoids using a stack is to flip the coin and, thus, determine k, before running algorithm SEARCH(x). We then modify algorithm SEARCH(x): If $i < k$ and the current node u moves down, we add the new number x to L_i between the nodes u and $right(u)$.

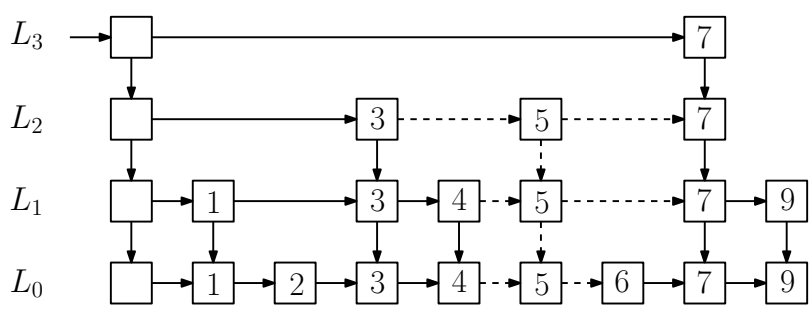

The figure below shows the skip list that results when inserting the number 5 into our example skip list. In this case, $k = 3$ and the new number is added to the lists L_0, L_1, and L_2. The dashed arrows indicate the pointers that are changed during this insertion.

Algorithm DELETE(x) takes as input a number x and deletes it from the skip list. This algorithm does the following:

- Run a modified version of algorithm SEARCH(x): Each time the current node u moves down, test if $key(right(u)) = x$. If this is the case, delete the node $right(u)$ by setting $right(u) = right(right(u))$. Finally, delete the node in L_0 whose key is equal to x.

- At this moment, it may happen that some of the lists $L_h, L_{h-1}, \ldots$ only consist of dummy nodes. If this is the case, delete these lists, and update the height h and the root of the new skip list.

Implementation details of skip lists and algorithms SEARCH, INSERT, and DELETE can be found in Pat Morin's free textbook *Open Data Structures*, which is available at http://opendatastructures.org/

6.11.3 Analysis of Skip Lists

In this subsection, we will prove that the expected size of a skip list is $O(n)$ and the expected running time of algorithm SEARCH is $O(\log n)$. This will imply that the expected running times of algorithms INSERT and DELETE are $O(\log n)$ as well. Throughout this subsection, we assume for simplicity that n is a power of 2, so that $\log n$ is an integer.

Consider again the lists $L_0, L_1, \ldots, L_h$ in the skip list. For the purpose of analysis, we define, for each integer $i > h$, L_i to be an empty list.

For each number x that is stored in the list L_0, we define the random variable $h(x)$ to be the largest value of i such that x is contained in the list L_i. Thus, x occurs in the lists $L_0, L_1, \ldots, L_{h(x)}$, but not in the list $L_{h(x)+1}$.

Lemma 6.11.1 *For any number x that is stored in the list L_0,*

$$\mathbb{E}(h(x)) = 1.$$

Proof. The value of $h(x)$ is determined by the following process: flip a fair coin repeatedly and independently until it comes up tails for the first time. The value of $h(x)$ is then equal to the number of flips minus one. For example, if we flip the coin three times (i.e., obtain the sequence HHT), then x is contained in the lists L_0, L_1, and L_2, but not in L_3; thus, $h(x) = 2$. By Theorem 6.6.2, the expected number of coin flips is equal to two. As a result, the expected value of $h(x)$ is equal to one. ∎

Lemma 6.11.2 *For any number x that is stored in the list L_0 and for any $i \geq 0$,*

$$\Pr(x \in L_i) = 1/2^i.$$

Proof. The claim follows from the fact that x is contained in the list L_i if and only if the first i coin flips for x all result in heads. ∎

Lemma 6.11.3 *Let $i \geq 0$ and let $|L_i|$ denote the number of nodes in the list L_i, ignoring the dummy node. Then,*

$$\mathbb{E}(|L_i|) = n/2^i.$$

Proof. We know from Lemma 6.11.2 that each number x in L_0 is contained in L_i with probability $1/2^i$, independently of the other numbers in L_i. Therefore, $|L_i|$ is a random variable that has a binomial distribution with parameters n and $p = 1/2^i$. The claim then follows from Theorem 6.7.2. ∎

Lemma 6.11.4 *Let X be the random variable whose value is equal to the total number of nodes in all lists $L_0, L_1, L_2, \ldots$, ignoring the dummy nodes. Then,*

$$\mathbb{E}(X) = 2n.$$

Proof. We will give two proofs. In the first proof, we observe that

$$X = \sum_{i=0}^{h} |L_i|$$

and, thus,

$$\mathbb{E}(X) = \mathbb{E}\left(\sum_{i=0}^{h} |L_i|\right).$$

Observe that the number of terms in the summation on the right-hand side is equal to $h + 1$, which is a random variable. In general, the Linearity of Expectation does *not* apply to summations consisting of a *random* number of terms; see Exercise 6.64 for an example. Therefore, we proceed as follows.

Recall that, for the purpose of analysis, we have defined, for each integer $i > h$, L_i to be an empty list. It follows that

$$X = \sum_{i=0}^{\infty} |L_i|.$$

Using the Linearity of Expectation (i.e., Theorem 6.5.3) and Lemmas 6.11.3 and 5.15.2, we get

$$\begin{aligned}
\mathbb{E}(X) &= \mathbb{E}\left(\sum_{i=0}^{\infty} |L_i|\right) \\
&= \sum_{i=0}^{\infty} \mathbb{E}\left(|L_i|\right) \\
&= \sum_{i=0}^{\infty} n/2^i \\
&= n \sum_{i=0}^{\infty} (1/2)^i \\
&= 2n.
\end{aligned}$$

In the second proof, we use the fact that each number x in L_0 occurs in exactly $1 + h(x)$ lists, namely $L_0, L_1, \ldots, L_{h(x)}$. Thus, we have

$$X = \sum_x \left(1 + h(x)\right).$$

Using the Linearity of Expectation (i.e., Theorem 6.5.2) and Lemma 6.11.1, we get

$$\begin{aligned}
\mathbb{E}(X) &= \mathbb{E}\left(\sum_x \left(1 + h(x)\right)\right) \\
&= \sum_x \mathbb{E}\left(1 + h(x)\right) \\
&= \sum_x \left(1 + \mathbb{E}\left(h(x)\right)\right) \\
&= \sum_x 2 \\
&= 2n.
\end{aligned}$$

∎

Lemma 6.11.5 *Recall that h is the random variable whose value is equal to the height of the skip list. We have*

$$\mathbb{E}(h) \leq \log n + 1.$$

Proof. Since

$$h = \max_x h(x),$$

we have

$$\mathbb{E}(h) = \mathbb{E}\left(\max_x h(x)\right).$$

It is tempting, but wrong, to think that this is equal to

$$\max_x \mathbb{E}\left(h(x)\right),$$

which is equal to 1 by Lemma 6.11.1. (In Exercise 6.63, you will find a simple example showing that, in general, the expected value of a maximum is *not* equal to the maximum of the expected values.)

To prove a correct upper bound on $\mathbb{E}(h)$, we introduce, for each integer $i \geq 1$, an indicator random variable

$$X_i = \begin{cases} 1 & \text{if the list } L_i \text{ stores at least one number,} \\ 0 & \text{otherwise.} \end{cases}$$

We observe that

$$h = \sum_{i=1}^{\infty} X_i.$$

Since X_i is either 0 or 1, it is obvious that

$$\mathbb{E}\left(X_i\right) \leq 1. \tag{6.6}$$

We next claim that

$$X_i \leq |L_i|. \tag{6.7}$$

To justify this, if the list L_i does not store any number, then (6.7) becomes $0 \leq 0$, which is a true statement. On the other hand, if the list L_i stores

at least one number, then (6.7) becomes $1 \leq |L_i|$, which is again a true statement. Combining (6.7) with Lemmas 6.4.2 and 6.11.3, we obtain

$$\mathbb{E}\left(X_i\right) \leq \mathbb{E}\left(|L_i|\right) = n/2^i. \tag{6.8}$$

Using the Linearity of Expectation (i.e., Theorem 6.5.3), we get

$$\begin{aligned}
\mathbb{E}(h) &= \mathbb{E}\left(\sum_{i=1}^{\infty} X_i\right) \\
&= \sum_{i=1}^{\infty} \mathbb{E}\left(X_i\right) \\
&= \sum_{i=1}^{\log n} \mathbb{E}\left(X_i\right) + \sum_{i=\log n+1}^{\infty} \mathbb{E}\left(X_i\right).
\end{aligned}$$

If we apply (6.6) to the first summation and (6.8) to the second summation, we get

$$\begin{aligned}
\mathbb{E}(h) &\leq \sum_{i=1}^{\log n} 1 + \sum_{i=\log n+1}^{\infty} \frac{n}{2^i} \\
&= \log n + \sum_{j=0}^{\infty} \frac{n}{2^{\log n+1+j}} \\
&= \log n + \sum_{j=0}^{\infty} \frac{n}{n \cdot 2^{1+j}} \\
&= \log n + \sum_{j=0}^{\infty} \frac{1}{2^{1+j}} \\
&= \log n + \frac{1}{2} \sum_{j=0}^{\infty} \frac{1}{2^j} \\
&= \log n + \frac{1}{2} \cdot 2 \\
&= \log n + 1.
\end{aligned}$$

∎

Lemma 6.11.6 *Let Y be the random variable whose value is equal to the total number of nodes in all lists $L_0, L_1, L_2, \ldots$, including the dummy nodes. Then*

$$\mathbb{E}(Y) \leq 2n + \log n + 2.$$

Proof. The total number of dummy nodes is equal to $h + 1$. Using the notation of Lemma 6.11.4, we have

$$Y = X + h + 1.$$

Thus, using the Linearity of Expectation (i.e., Theorem 6.5.2) and Lemmas 6.11.4 and 6.11.5, we get

$$\begin{aligned} \mathbb{E}(Y) &= \mathbb{E}(X + h + 1) \\ &= \mathbb{E}(X) + \mathbb{E}(h) + 1 \\ &\leq 2n + (\log n + 1) + 1 \\ &= 2n + \log n + 2. \end{aligned}$$

∎

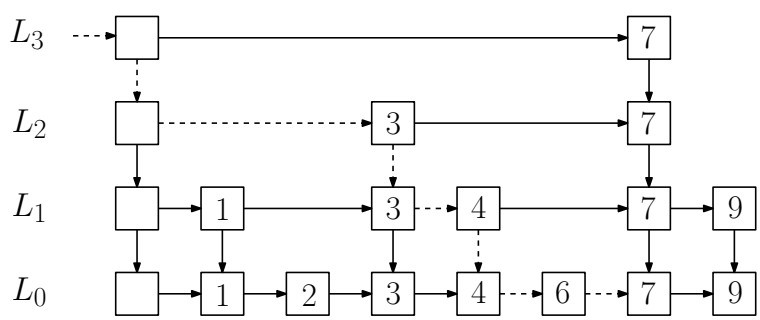

Consider any number x. As we have seen in Section 6.11.1, algorithm SEARCH(x) starts at the root of the skip list and follows a path to the rightmost node u in the bottom list L_0 for which $key(u) \leq x$. We will refer to this path as the *search path* of the algorithm. In the figure below, you see the same skip list as we have seen before. The dashed arrows indicate the search path of algorithm SEARCH(7).

Lemma 6.11.7 *For any number x, let N be the random variable whose value is equal to the number of nodes on the search path of algorithm* SEARCH(x). *Then,*

$$\mathbb{E}(N) \leq 2 \log n + 5.$$

Proof. Consider the node u that is returned by algorithm SEARCH(x), let v be the second last node on the search path, and let P be the part of this search path from the root to v. In the example above, u is the node in L_0 whose key is 7, v is the node in L_0 whose key is 6, and P is the part of the dashed path from the root to v.

Let M be the random variable whose value is equal to the number of nodes on P. Then, $N = M + 1$ and

$$\mathbb{E}(N) = \mathbb{E}(M + 1) = \mathbb{E}(M) + 1.$$

Thus, it suffices to prove that

$$\mathbb{E}(M) \leq 2 \log n + 4.$$

Consider the following path P' in the skip list:

- P' starts at node v.
- At any node on P', the path P' moves up one level if this is possible, and moves one node to the left otherwise.

You should convince yourself that this path P' is the reverse of P and, therefore, M is equal to the number of nodes on P'. You should also convince yourself that this may not be true, if we take for P the path from the root to u.

For each $i \geq 0$, let M_i be the random variable whose value is equal to the number of nodes in the list L_i at which the path P' moves one node to the left. Then, M is the sum of

- h: these are the nodes on P' at which P' moves up one level,
- 1: this accounts for the last node on P', which is the root, and
- $\sum_{i=0}^{h} M_i$.

Thus,

$$\begin{aligned} \mathbb{E}(M) &= \mathbb{E}\left(h + 1 + \sum_{i=0}^{h} M_i\right) \\ &= \mathbb{E}(h) + 1 + \mathbb{E}\left(\sum_{i=0}^{h} M_i\right). \end{aligned}$$

As in the proof of Lemma 6.11.4, the number of terms in the latter summation is equal to $h+1$, which is a random variable. Therefore, we cannot apply the Linearity of Expectation to this sum. As in the proof of Lemma 6.11.4, we proceed as follows. We first observe that

$$M = h + 1 + \sum_{i=0}^{\infty} M_i.$$

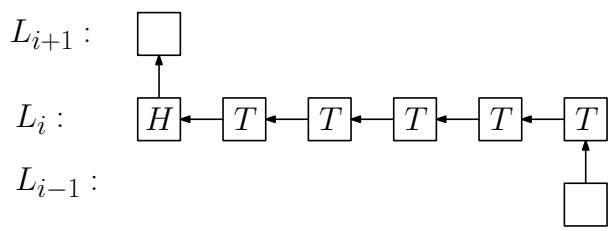

As the figure below indicates, the random variable M_i can be interpreted as being the number of tails obtained when flipping a fair coin until it comes up heads for the first time. Since (i) the list L_i may be empty (in which case $M_i = 0$) or (ii) the portion of the path P' in L_i may terminate because it reaches the dummy node, M_i is in fact less than or equal to the number of tails.

Therefore, by Lemma 6.4.2 and Theorem 6.6.2,

$$\mathbb{E}\left(M_i\right) \leq 1. \tag{6.9}$$

Also, since M_i is less than or equal to the size $|L_i|$ of the list L_i (ignoring the dummy node), we have, using Lemmas 6.4.2 and 6.11.3,

$$\mathbb{E}\left(M_i\right) \leq \mathbb{E}\left(|L_i|\right) = n/2^i. \tag{6.10}$$

Using the Linearity of Expectation (i.e., Theorem 6.5.3), we get

$$\begin{aligned}
\mathbb{E}(M) &= \mathbb{E}\left(h + 1 + \sum_{i=0}^{\infty} M_i\right) \\
&= \mathbb{E}(h) + 1 + \sum_{i=0}^{\infty} \mathbb{E}\left(M_i\right) \\
&= \mathbb{E}(h) + 1 + \sum_{i=0}^{\log n} \mathbb{E}\left(M_i\right) + \sum_{i=\log n+1}^{\infty} \mathbb{E}\left(M_i\right).
\end{aligned}$$

We know from Lemma 6.11.5 that $\mathbb{E}(h) \leq \log n + 1$. If we apply (6.9) to the first summation and (6.10) to the second summation, we get

$$\begin{aligned}\mathbb{E}(M) &\leq (\log n + 1) + 1 + \sum_{i=0}^{\log n} 1 + \sum_{i=\log n+1}^{\infty} n/2^i \\ &= 2\log n + 3 + \sum_{i=\log n+1}^{\infty} n/2^i.\end{aligned}$$

We have seen the infinite series in the proof of Lemma 6.11.5 and showed that it is equal to 1. Thus, we conclude that

$$\mathbb{E}(M) \leq 2\log n + 4.$$

∎

6.12 Exercises

6.1 Consider a fair coin that has 0 on one side and 1 on the other side. We flip this coin once and roll a fair die twice. Consider the following random variables:

$$\begin{aligned}X &= \text{the result of the coin,} \\ Y &= \text{the sum of the two dice,} \\ Z &= X \cdot Y.\end{aligned}$$

- Determine the distribution functions of X, Y, and Z.
- Are X and Y independent random variables?
- Are X and Z independent random variables?
- Are Y and Z independent random variables?
- Are X, Y and Z mutually independent random variables?

6.2 Consider the set $S = \{2, 3, 5, 30\}$. We choose a uniformly random element x from this set. Consider the random variables

$$\begin{aligned} X &= \begin{cases} 1 & \text{if } x \text{ is divisible by 2,} \\ 0 & \text{otherwise,} \end{cases} \\ Y &= \begin{cases} 1 & \text{if } x \text{ is divisible by 3,} \\ 0 & \text{otherwise,} \end{cases} \\ Z &= \begin{cases} 1 & \text{if } x \text{ is divisible by 5,} \\ 0 & \text{otherwise.} \end{cases} \end{aligned}$$

- Is the sequence X, Y, Z of random variables pairwise independent?
- Is the sequence X, Y, Z of random variables mutually independent?

6.3 Let a and b be real numbers. You flip a fair and independent coin three times. For $i = 1, 2, 3$, let

$$f_i = \begin{cases} a & \text{if the } i\text{-th coin flip results in heads,} \\ b & \text{if the } i\text{-th coin flip results in tails.} \end{cases}$$

Consider the random variables

$$\begin{aligned} X &= f_1 \cdot f_2, \\ Y &= f_2 \cdot f_3. \end{aligned}$$

- Assume that $a = b$. Are the random variables X and Y independent?
- Assume that $a = 0$ and $b \neq a$. Are the random variables X and Y independent?
- Assume that $a \neq 0$ and $b = -a$. Are the random variables X and Y independent?
- Assume that $a \neq 0$, $b \neq 0$, $a \neq b$, and $b \neq -a$. Are the random variables X and Y independent?

6.4 Lindsay and Simon want to play a game in which the expected amount of money that each of them wins is equal to zero. After having chosen a number x, the game is played as follows: Lindsay rolls a fair die, independently, three times.

- If none of the three rolls results in 6, then Lindsay pays one dollar to Simon.
- If exactly one of the rolls results in 6, then Simon pays one dollar to Lindsay.
- If exactly two rolls result in 6, then Simon pays two dollars to Lindsay.
- If all three rolls result in 6, then Simon pays x dollars to Lindsay.

Determine the value of x.

6.5 You are given a fair coin.

- You flip this coin twice; the two flips are independent. For each heads, you win 3 dollars, whereas for each tails, you lose 2 dollars. Consider the random variable

$$X = \text{ the amount of money that you win.}$$

  - Use the definition of expected value to determine $\mathbb{E}(X)$.
  - Use the linearity of expectation to determine $\mathbb{E}(X)$.

- You flip this coin 99 times; these flips are mutually independent. For each heads, you win 3 dollars, whereas for each tails, you lose 2 dollars. Consider the random variable

$$Y = \text{ the amount of money that you win.}$$

  Determine the expected value $\mathbb{E}(Y)$ of Y.

6.6 Let r and b be positive integers and define $\alpha = \frac{r}{r+b}$. A bowl contains r red balls and b blue balls; thus, α is the fraction of the balls that are red. Consider the following experiment:

- Choose one ball uniformly at random.
  - If the chosen ball is red, then put it back, together with an additional red ball.
  - If the chosen ball is blue, then put it back, together with an additional blue ball.

Define the random variable X to be the fraction of the balls that are red, after this experiment. Prove that $\mathbb{E}(X) = \alpha$.

6.7 The Ontario Lottery and Gaming Corporation (OLG) offers the following lottery game:

- OLG chooses a winning number w in the set $S = \{0, 1, 2, \ldots, 999\}$.
- If John wants to play, he pays \$1 and chooses a number x in S.
  - If $x = w$, then John receives \$700 from OLG. In this case, John wins \$699.
  - Otherwise, $x \neq w$ and John does not receive anything. In this case, John loses \$1.

Assume that

- John plays this game once per day for one year (i.e., for 365 days),
- each day, OLG chooses a new winning number,
- each day, John chooses x uniformly at random from the set S, independently from previous choices.

Define the random variable X to be the total amount of dollars that John wins during one year. Determine the expected value $\mathbb{E}(X)$.
Hint: Use the Linearity of Expectation.

6.8 Assume we flip a fair coin twice, independently of each other. Consider the following random variables:

$$\begin{aligned} X &= \text{the number of heads,} \\ Y &= \text{the number of tails,} \\ Z &= \text{the number of heads times the number of tails.} \end{aligned}$$

- Determine the expected values of these three random variables.
- Are X and Y independent random variables?
- Are X and Z independent random variables?
- Are Y and Z independent random variables?

6.9 As of this writing[2], Ma Long is the number 1 ranked ping pong player in the world. Simon Bose[3] also plays ping pong, but he is not at Ma's level yet. If you play a game of ping pong against Ma, then you win with probability p. If you play a game against Simon, you win with probability q. Here, p and q are real numbers such that $0 < p < q < 1$. (Of course, p is much smaller than q.) If you play several games against Ma and Simon, then the results are mutually independent.

You have the choice between the following two series of games:

1. *MSM*: First, play against Ma, then against Simon, then against Ma.
2. *SMS*: First, play against Simon, then against Ma, then against Simon.

For each $s \in \{MSM, SMS\}$, consider the event

$$A_s = \text{"you play series } s \text{ and beat Ma at least once and beat Simon at least once"}$$

and the random variable

$$X_s = \text{the number of games you win when playing series } s.$$

- Determine $\Pr(A_{MSM})$ and $\Pr(A_{SMS})$. Which of these two probabilities is larger?
- Determine $\mathbb{E}(X_{MSM})$ and $\mathbb{E}(X_{SMS})$. Which of these two expected values is larger?

6.10 In order to attract more customers, the Hyacintho Cactus Bar and Grill in downtown Ottawa organizes a game night, hosted by their star employee Tan Tran.

After paying \$26, a player gets two questions P and Q. If the player gives the correct answer to question P, this player wins \$30; if the player gives the correct answer to question Q, this player wins \$60. A player can choose between the following two options:

1. Start with question P. In this case, the player is allowed to answer question Q only if the answer to question P is correct.

[2] November 2016
[3] Jit's son

2. Start with question Q. In this case, the player is allowed to answer question P only if the answer to question Q is correct.

Elisa decides to play this game. The probability that Elisa correctly answers question P is equal to $1/2$, whereas she correctly answers question Q with probability $1/3$. The events of correctly answering are independent.

- Assume Elisa chooses the first option. Define the random variable X to be the amount of money that Elisa wins (this includes the \$26 that she has to pay in order to play the game). Determine the expected value $\mathbb{E}(X)$.

- Assume Elisa chooses the second option. Define the random variable Y to be the amount of money that Elisa wins (this includes the \$26 that she has to pay in order to play the game). Determine the expected value $\mathbb{E}(Y)$.

6.11 Assume we roll two fair and independent dice, where one die is red and the other die is blue. Let (i, j) be the outcome, where i is the result of the red die and j is the result of the blue die. Consider the random variables

$$X = i + j$$

and

$$Y = i - j.$$

Are X and Y independent random variables?

6.12 Assume we roll two fair and independent dice, where one die is red and the other die is blue. Let (i, j) be the outcome, where i is the result of the red die and j is the result of the blue die. Consider the random variables

$$X = |i - j|$$

and

$$Y = \max(i, j).$$

Are X and Y independent random variables?

6.13 Consider the sample space $S = \{1, 2, 3 \ldots, 10\}$. We choose a uniformly random element x in S. Consider the following random variables:

$$X = \begin{cases} 0 & \text{if } x \in \{1, 2\}, \\ 1 & \text{if } x \in \{3, 4, 5, 6\}, \\ 2 & \text{if } x \in \{7, 8, 9, 10\} \end{cases}$$

and

$$Y = \begin{cases} 0 & \text{if } x \text{ is even}, \\ 1 & \text{if } x \text{ is odd}. \end{cases}$$

Are X and Y independent random variables?

6.14 Consider the 8-element set $A = \{a, b, c, d, e, f, g, h\}$. We choose a uniformly random 5-element subset B of A. Consider the following random variables:

$$\begin{aligned} X &= |B \cap \{a, b, c, d\}|, \\ Y &= |B \cap \{e, f, g, h\}|. \end{aligned}$$

- Determine the expected value $\mathbb{E}(X)$ of the random variable X.
- Are X and Y independent random variables?

6.15 You roll a fair die repeatedly and independently until the result is an even number. Consider the random variables

$$X = \text{ the number of times you roll the die}$$

and

$$Y = \text{ the result of the last roll.}$$

For example, if the results of the rolls are $5, 1, 3, 3, 5, 2$, then $X = 6$ and $Y = 2$.

Prove that the random variables X and Y are independent.

6.16 Consider two random variables X and Y. If X and Y are independent, then it can be shown that

$$\mathbb{E}(XY) = \mathbb{E}(X) \cdot \mathbb{E}(Y).$$

In this exercise, you will show that the converse of this statement is, in general, not true.

Let X be the random variable that takes each of the values -1, 0, and 1 with probability $1/3$. Let Y be the random variable with value $Y = X^2$.

- Prove that X and Y are not independent.
- Prove that $\mathbb{E}(XY) = \mathbb{E}(X) \cdot \mathbb{E}(Y)$.

6.17 You are given two independent random variables X and Y, where

$$\Pr(X = 1) = \Pr(X = -1) = \Pr(Y = 1) = \Pr(Y = -1) = 1/2.$$

Consider the random variable

$$Z = X \cdot Y.$$

Are X and Z independent random variables?

6.18 Jennifer loves to drink India Pale Ale (IPA), whereas Lindsay Bangs prefers wheat beer. Jennifer and Lindsay decide to go to their favorite pub *Chez Connor et Simon*. The beer menu shows that this pub has ten beers on tap:

- Five of these beers are of the IPA style.
- Three of these beers are of the wheat beer style.
- Two of these beers are of the pilsner style.

Jennifer and Lindsay order a uniformly random subset of seven beers (thus, there are no duplicates). Consider the following random variables:

$$\begin{aligned} J &= \text{the number of IPAs in this order,} \\ L &= \text{the number of wheat beers in this order.} \end{aligned}$$

- Determine the expected value $\mathbb{E}(L)$ of the random variable L.
- Are J and L independent random variables?

6.19 You roll a fair die five times, where all rolls are independent of each other. Consider the random variable

$$X = \text{ the largest value in these five rolls.}$$

Prove that the expected value $\mathbb{E}(X)$ of the random variable X is equal to

$$\mathbb{E}(X) = \frac{14077}{2592}.$$

Hint: What are the possible value for X? What is $\Pr(X = k)$?

6.20 Consider the following algorithm, which takes as input a large integer n and returns a random subset A of the set $\{1, 2, \ldots, n\}$:

```
Algorithm RandomSubset(n):

    // all coin flips are mutually independent
    A = ∅;
    for i = 1 to n
    do flip a fair coin;
        if the result of the coin flip is heads
        then A = A ∪ {i}
        endif
    endfor;
    return A
```

Define

$$\max(A) = \begin{cases} \text{the largest element in } A & \text{if } A \neq \emptyset, \\ 0 & \text{if } A = \emptyset, \end{cases}$$

$$\min(A) = \begin{cases} \text{the smallest element in } A & \text{if } A \neq \emptyset, \\ 0 & \text{if } A = \emptyset, \end{cases}$$

and the random variable

$$X = \max(A) - \min(A).$$

- Prove that the expected value $\mathbb{E}(X)$ of the random variable X satisfies

  $$\mathbb{E}(X) = n - 3 + f(n),$$

  where $f(n)$ is some function that converges to 0 when $n \to \infty$.

  Hint: Introduce random variables $Y = \min(A)$ and $Z = \max(A)$ and compute their expected values. You may use

  $$\sum_{k=1}^{n} k \cdot x^k = \frac{x\,(n \cdot x^{n+1} - (n+1) \cdot x^n + 1)}{(x-1)^2}.$$

- Give an intuitive explanation why $\mathbb{E}(X)$ is approximately equal to $n-3$.

6.21 Let $n \geq 1$ be an integer and let $A[1 \ldots n]$ be an array that stores a permutation of the set $\{1, 2, \ldots, n\}$. If the array A is sorted, then $A[k] = k$ for $k = 1, 2, \ldots, n$ and, thus,

$$\sum_{k=1}^{n} |A[k] - k| = 0. \tag{6.11}$$

If the array A is not sorted and $A[k] = i$, where $i \neq k$, then $|A[k] - k|$ is equal to the "distance" between the position of the value i in A and the position of i in case the array were sorted. Thus, the summation in (6.11) is a measure for the "sortedness" of the array A: If the summation is small, then A is "close" to being sorted. On the other hand, if the summation is large, then A is "far away" from being sorted. In this exercise, you will determine the expected value of the summation in (6.11).

Assume that the array stores a uniformly random permutation of the set $\{1, 2, \ldots, n\}$. For each $k = 1, 2, \ldots, n$, consider the random variable

$$X_k = |A[k] - k|,$$

and let

$$X = \sum_{k=1}^{n} X_k.$$

- Assume that $n = 1$. Determine the expected value $\mathbb{E}(X)$.

- Assume that $n \geq 2$. Is the sequence $X_1, X_2, \ldots, X_n$ of random variables pairwise independent?

- Assume that $n \geq 1$. Let k be an integer with $1 \leq k \leq n$. Prove that

$$\mathbb{E}\left(X_k\right) = \frac{n+1}{2} + \frac{k^2 - k - kn}{n}.$$

  Hint: Assume $A[k] = i$. If $1 \leq i \leq k$, then $|A[k] - k| = k - i$. If $k + 1 \leq i \leq n$, then $|A[k] - k| = i - k$. For any integer $m \geq 1$,

$$1 + 2 + 3 + \cdots + m = \frac{m(m+1)}{2}.$$

- Assume that $n \geq 1$. Prove that

$$\mathbb{E}(X) = \frac{n^2 - 1}{3}.$$

Hint:

$$1^2 + 2^2 + 3^2 + \cdots + n^2 = \frac{n(n+1)(2n+1)}{6}.$$

6.22 Let $n \geq 2$ be an integer. You are given n cider bottles $C_1, C_2, \ldots, C_n$ and two beer bottles B_1 and B_2. Consider a uniformly random permutation of these $n+2$ bottles. The positions in this permutation are numbered $1, 2, \ldots, n+2$. Consider the following two random variables:

$$\begin{aligned} X &= \text{the position of the first cider bottle,} \\ Y &= \text{the position of the first bottle having index 1.} \end{aligned}$$

For example, if $n = 5$ and the permutation is

$$B_2, C_5, C_2, C_4, B_1, C_3, C_1,$$

then $X = 2$ and $Y = 5$.

- Determine the expected value $\mathbb{E}(X)$ of the random variable X.

- Determine the expected value $\mathbb{E}(Y)$ of the random variable Y.

  Hint: $\sum_{k=1}^{n+1} k = (n+1)(n+2)/2$ and $\sum_{k=1}^{n+1} k^2 = (n+1)(n+2)(2n+3)/6$.

- Are X and Y independent random variables?

6.23 Let $m \geq 1$ and $n \geq 1$ be integers. You are given m cider bottles $C_1, C_2, \ldots, C_m$ and n beer bottles $B_1, B_2, \ldots, B_n$. Consider a uniformly random permutation of these $m+n$ bottles. The positions in this permutation are numbered $1, 2, \ldots, m+n$. Consider the random variable

$$X = \text{the position of the leftmost cider bottle.}$$

- Determine the possible values for X.

- For any value k that X can take, prove that

$$\Pr(X = k) = \frac{m}{k} \cdot \frac{\binom{n}{k-1}}{\binom{m+n}{k}}.$$

Hint: Use the Product Rule to determine the number of permutations for which $X = k$. Rewrite your answer using basic properties of binomial coefficients.

- For each $i = 1, 2, \ldots, n$, consider the indicator random variable

$$X_i = \begin{cases} 1 & \text{if } B_i \text{ is to the left of all cider bottles,} \\ 0 & \text{otherwise.} \end{cases}$$

Prove that

$$\mathbb{E}\left(X_i\right) = \frac{1}{m+1}.$$

- Express X in terms of $X_1, X_2, \ldots, X_n$.
- Use the expression from the previous part to determine $\mathbb{E}(X)$.
- Prove that

$$\sum_{k=1}^{n+1} \frac{\binom{n}{k-1}}{\binom{m+n}{k}} = \frac{m+n+1}{m(m+1)}.$$

6.24 Let $b \geq 1$, $c \geq 1$, and $w \geq 1$ be integers, and let $n = b+c+w$. You are given b beer bottles $B_1, B_2, \ldots, B_b$, c cider bottles $C_1, C_2, \ldots, C_c$, and w wine bottles $W_1, W_2, \ldots, W_w$. Let $m \geq 1$ be an integer with $m \leq b$ and $m \leq n-b$.

All n bottles are in a box. From this box, you choose a uniformly random subset consisting of m bottles. Consider the random variables

$$\begin{aligned} X &= \text{the number of beer bottles in the chosen subset,} \\ Y &= \text{the number of cider bottles in the chosen subset,} \\ Z &= \text{the number of wine bottles in the chosen subset.} \end{aligned}$$

- Determine the expected value $\mathbb{E}(X+Y+Z)$.
- Let k be an integer with $0 \leq k \leq m$. Prove that

$$\Pr(X = k) = \frac{\binom{b}{k}\binom{n-b}{m-k}}{\binom{n}{m}}.$$

- For each $i = 1, 2, \ldots, b$ and $j = 1, 2, \ldots, c$, consider the indicator random variables

$$X_i = \begin{cases} 1 & \text{if } B_i \text{ is in the chosen subset,} \\ 0 & \text{otherwise.} \end{cases}$$

and

$$Y_j = \begin{cases} 1 & \text{if } C_j \text{ is in the chosen subset,} \\ 0 & \text{otherwise.} \end{cases}$$

Prove that

$$\mathbb{E}\left(X_i\right) = \mathbb{E}\left(Y_j\right) = \frac{m}{n}.$$

- Prove that

$$\sum_{k=0}^{m} k \binom{b}{k} \binom{n-b}{m-k} = \frac{bm}{n} \binom{n}{m}.$$

- Let i and j be integers with $1 \leq i \leq b$ and $1 \leq j \leq c$. Are the random variables X_i and Y_j independent?

- Let i and j be integers with $1 \leq i \leq b$ and $1 \leq j \leq c$. Determine $\mathbb{E}\left(X_i \cdot Y_j\right)$.

- Let i and j be integers with $1 \leq i \leq b$ and $1 \leq j \leq c$. Is the following true or false?

$$\mathbb{E}\left(X_i \cdot Y_j\right) = \mathbb{E}\left(X_i\right) \cdot \mathbb{E}\left(Y_j\right).$$

6.25 Let $m \geq 1$, $n \geq 1$, and $k \geq 1$ be integers with $k \leq m + n$. Consider a set P consisting of m men and n women. We choose a uniformly random k-element subset Q of P. Consider the random variables

$$\begin{aligned} X &= \text{the number of men in the chosen subset } Q, \\ Y &= \text{the number of women in the chosen subset } Q, \\ Z &= X - Y. \end{aligned}$$

- Prove that

$$\mathbb{E}(Z) = 2 \cdot \mathbb{E}(X) - k.$$

- Determine the expected value $\mathbb{E}(X)$.

  Hint: Denote the men as $M_1, M_2, \ldots, M_m$. Use indicator random variables.

- Prove that
$$\mathbb{E}(Z) = k \cdot \frac{m-n}{m+n}.$$

6.26 You are given four fair and independent dice, each one having six faces:

1. One die is red and has the numbers $7, 7, 7, 7, 1, 1$ on its faces.
2. One die is blue and has the numbers $5, 5, 5, 5, 5, 5$ on its faces.
3. One die is green and has the numbers $9, 9, 3, 3, 3, 3$ on its faces.
4. One die is yellow and has the numbers $8, 8, 8, 2, 2, 2$ on its faces.

Let c be a color in the set $\{\text{red}, \text{blue}, \text{green}, \text{yellow}\}$. You roll the die of color c. Define the random variable X_c to be the result of this roll.

- For each $c \in \{\text{red}, \text{blue}, \text{green}, \text{yellow}\}$, determine the expected value $\mathbb{E}(X_c)$ of the random variable X_c.
- Let c and c' be two distinct colors in the set $\{\text{red}, \text{blue}, \text{green}, \text{yellow}\}$. Determine
$$\Pr(X_c < X_{c'}) + \Pr(X_c > X_{c'}).$$
- Let c and c' be two distinct colors in the set $\{\text{red}, \text{blue}, \text{green}, \text{yellow}\}$. We say that the die of color c is *better* than the die of color c', if
$$\Pr(X_c > X_{c'}) > 1/2.$$
  - Is the red die better than the blue die?
  - Is the blue die better than the green die?
  - Is the green die better than the yellow die?
  - Is the yellow die better than the red die?
  - Explain why these dice are called *non-transitive dice*.

6.27 In this exercise, you are given a fair and independent coin. Let $n \geq 1$ be an integer. Farah flips the coin n times, whereas May flips the coin $n+1$ times. Consider the following two random variables:

$$\begin{aligned} X &= \text{the number of heads in Farah's sequence of coin flips,} \\ Y &= \text{the number of heads in May's sequence of coin flips.} \end{aligned}$$

Let A be the event
$$A = \text{“}X < Y\text{”}.$$

- Prove that

$$\Pr(A) = \frac{1}{2^{2n+1}} \sum_{k=0}^{n} \sum_{\ell=k+1}^{n+1} \binom{n}{k} \cdot \binom{n+1}{\ell}.$$

- Consider the following two random variables:

$$\begin{aligned} X' &= \text{the number of tails in Farah's sequence of coin flips,} \\ Y' &= \text{the number of tails in May's sequence of coin flips.} \end{aligned}$$

  - What is $X + X'$?
  - What is $Y + Y'$?
  - Let B be the event

$$B = \text{“ } X' < Y' \text{ ”}.$$

    Explain in plain English why

$$\Pr(A) = \Pr(B).$$

  - Express the event B in terms of the event A.
  - Use the results of the previous parts to determine $\Pr(A)$.

- Prove that

$$\sum_{k=0}^{n} \sum_{\ell=k+1}^{n+1} \binom{n}{k} \cdot \binom{n+1}{\ell} = 2^{2n}.$$

6.28 Elisa Kazan's neighborhood pub serves three types of drinks: cider, wine, and beer. Elisa likes cider and wine, but does not like beer.

After a week of hard work, Elisa goes to this pub and repeatedly orders a random drink (the results of the orders are mutually independent). If she gets a glass of cider or a glass of wine, then she drinks it and places another order. As soon as she gets a pint of beer, she drinks it and takes a taxi home.

When Elisa orders one drink, she gets a glass of cider with probability 2/5, a glass of wine with probability 2/5, and a pint of beer with probability 1/5.

Consider the random variables

$$\begin{aligned} X &= \text{the number of drinks that Elisa orders,} \\ Y &= \text{the number of different types that Elisa drinks.} \end{aligned}$$

If we denote cider by C, wine by W, and beer by B, then a possible sequence of drinks is $CCWCB$; for this case $X = 5$ and $Y = 3$. For the sequence $WWWB$, we have $X = 4$ and $Y = 2$.

- Determine the expected value $\mathbb{E}(X)$.
- Describe the sample space in terms of strings consisting of characters C, W, and B.
- Describe the event "$Y = 1$" in terms of a subset of the sample space.
- Use the result of the previous part to determine $\Pr(Y = 1)$.
- Describe the event "$Y = 2$" in terms of a subset of the sample space.
- Use the result of the previous part to determine $\Pr(Y = 2)$.
- Determine $\Pr(Y = 3)$.
- Use the results of the previous five parts to determine the expected value $\mathbb{E}(Y)$.
- Consider the random variable

  $$Y_c = \begin{cases} 1 & \text{if Elisa drinks at least one glass of cider,} \\ 0 & \text{otherwise.} \end{cases}$$

  Determine the expected value $\mathbb{E}\left(Y_c\right)$.
- Consider the random variable

  $$Y_w = \begin{cases} 1 & \text{if Elisa drinks at least one glass of wine,} \\ 0 & \text{otherwise.} \end{cases}$$

  Determine the expected value $\mathbb{E}\left(Y_w\right)$.
- Express Y in terms of Y_c and Y_w.
- Use the results of the previous three parts to determine the expected value $\mathbb{E}(Y)$.

6.29 You repeatedly flip a fair coin and stop as soon as you get tails followed by heads. (All coin flips are mutually independent.) Consider the random variable

$$X = \text{ the total number of coin flips.}$$

For example, if the sequence of coin flips is $HHHTTTTH$, then $X = 8$.

- Determine the expected value $\mathbb{E}(X)$ of X.

  Hint: Use the linearity of expectation.

6.30 In Section 6.6, we have shown that for $-1 < x < 1$,

$$\sum_{k=1}^{\infty} kx^k = \frac{x}{(1-x)^2}.$$

In this exercise, you will prove this identity in a different way.

Consider the following infinite matrix:

$$\begin{pmatrix} x & 0 & 0 & 0 & 0 & 0 & \dots \\ x^2 & x^2 & 0 & 0 & 0 & 0 & \dots \\ x^3 & x^3 & x^3 & 0 & 0 & 0 & \dots \\ x^4 & x^4 & x^4 & x^4 & 0 & 0 & \dots \\ x^5 & x^5 & x^5 & x^5 & x^5 & 0 & \dots \\ \vdots & \vdots & \vdots & \vdots & \vdots & \vdots & \ddots \end{pmatrix}$$

We are going to add all elements in this matrix in two different ways. A *row-sum* is the sum of all elements in one row, whereas a *column-sum* is the sum of all elements in one column.

Note that the sum of all row-sums is equal to

$$x + 2x^2 + 3x^3 + 4x^4 + 5x^5 + \cdots = \sum_{k=1}^{\infty} kx^k.$$

- Using only the identity $\sum_{k=0}^{\infty} x^k = \frac{1}{1-x}$ and algebraic manipulation, prove that the sum of all column-sums is equal to

$$\frac{x}{(1-x)^2}.$$

6.31 Let X be a random variable that takes values in $\{0, 1, 2, 3, \ldots\}$. By Lemma 6.4.3, we have

$$\mathbb{E}(X) = \sum_{k=1}^{\infty} k \cdot \Pr(X = k).$$

As in Exercise 6.30, define an infinite matrix and use it to prove that

$$\mathbb{E}(X) = \sum_{k=1}^{\infty} \Pr(X \geq k).$$

6.32 Let $0 < p < 1$ and consider a coin that comes up heads with probability p and tails with probability $1 - p$. We flip the coin independently until it comes up heads for the first time. Define the random variable X to be the number of times that we flip the coin. In Section 6.6, we have shown that $\mathbb{E}(X) = 1/p$. Below, you will prove this in a different way.

- Let $k \geq 1$ be an integer. Determine $\Pr(X \geq k)$.
- Using only the identity $\sum_{k=0}^{\infty} x^k = \frac{1}{1-x}$, the expression for $\mathbb{E}(X)$ from Exercise 6.31, and your answer for $\Pr(X \geq k)$, prove that $\mathbb{E}(X) = 1/p$.

6.33 By flipping a fair coin repeatedly and independently, we obtain a sequence of H's and T's. We stop flipping the coin as soon as the sequence contains either HH or TT. Define the random variable X to be the number of times that we flip the coin. For example, if the sequence of coin flips is $HTHTT$, then $X = 5$.

- Let $k \geq 2$ be an integer. Determine $\Pr(X = k)$.
- Determine the expected value $\mathbb{E}(X)$ of X using the expression

$$\mathbb{E}(X) = \sum_{k} k \cdot \Pr(X = k).$$

  Hint: Recall that, for $-1 < x < 1$, $\sum_{k=1}^{\infty} kx^k = \frac{x}{(1-x)^2}$.

- Determine $\Pr(X \geq 1)$.
- Let $k \geq 2$ be an integer. Determine $\Pr(X \geq k)$.

- According to Exercise 6.31, we have

$$\mathbb{E}(X) = \sum_{k=1}^{\infty} \Pr(X \geq k).$$

Use this expression to determine the expected value $\mathbb{E}(X)$ of X.

6.34 Consider an experiment that is successful with probability 0.8. We repeat this experiment (independently) until it is successful for the first time. The first 5 times we do the experiment, we have to pay \$10 per experiment. After this, we have to pay \$5 per experiment. Define the random variable X to be the total amount of money that we have to pay during all experiments. Determine the expected value $\mathbb{E}(X)$.
Hint: Recall that $\sum_{k=1}^{\infty} kx^{k-1} = 1/(1-x)^2$.

6.35 When Lindsay and Simon have a child, this child is a boy with probability 1/2 and a girl with probability 1/2, independently of the gender of previous children. Lindsay and Simon stop having children as soon as they have a girl. Consider the random variables

$$B = \text{the number of boys that Lindsay and Simon have}$$

and

$$G = \text{the number of girls that Lindsay and Simon have.}$$

Determine the expected values $\mathbb{E}(B)$ and $\mathbb{E}(G)$.

6.36 Let p be a real number with $0 < p < 1$. When Lindsay and Simon have a child, this child is a boy with probability p and a girl with probability $1-p$, independently of the gender of previous children. Lindsay and Simon stop having children as soon as they have a child that has the same gender as their first child. Define the random variable X to be the number of children that Lindsay and Simon have. Determine the expected value $\mathbb{E}(X)$.
Hint: Recall that $\sum_{k=1}^{\infty} kx^{k-1} = 1/(1-x)^2$.

6.37 Let $X_1, X_2, \ldots, X_n$ be a sequence of mutually independent random variables. For each i with $1 \leq i \leq n$, assume that

- the variable X_i is either equal to 0 or equal to $n+1$, and

- $\mathbb{E}(X_i) = 1$.

Determine

$$\Pr(X_1 + X_2 + \cdots + X_n \leq n).$$

6.38 The Ottawa Senators and the Toronto Maple Leafs play a best-of-seven series: These two hockey teams play games against each other, and the first team to win four games wins the series. Assume that

- each game has a winner (thus, no game ends in a tie),
- in any game, the Sens have a probability of 3/4 of defeating the Leafs,
- the results of the games are mutually independent.

Determine the probability that seven games are played in this series.

6.39 Let $n \geq 1$ be an integer, let p be a real number with $0 < p < 1$, and let X be a random variable that has a binomial distribution with parameters n and p. In Section 6.7.1, we have seen that the expected value $\mathbb{E}(X)$ of X satisfies

$$\mathbb{E}(X) = \sum_{k=1}^{n} k \binom{n}{k} p^k (1-p)^{n-k}. \tag{6.12}$$

Recall Newton's Binomial Theorem (i.e., Theorem 3.6.5):

$$(x+y)^n = \sum_{k=0}^{n} \binom{n}{k} x^{n-k} y^k.$$

- Use (6.12) to prove that $\mathbb{E}(X) = pn$, by taking the derivative, with respect to y, in Newton's Binomial Theorem.

6.40 A *block* in a bitstring is a maximal consecutive substring of 1's. For example, the bitstring 1000111110100111 has four blocks: 1, 11111, 1, and 111.

Let $n \geq 1$ be an integer and consider a random bitstring of length n that is obtained by flipping a fair coin, independently, n times. Define the random variable X to be the number of blocks in this bitstring.

- Use Exercise 4.43 to determine the expected value $\mathbb{E}(X)$ of X.

- Use indicator random variables to determine the expected value $\mathbb{E}(X)$ of X.

6.41 Let $n \geq 1$ be an integer and consider a uniformly random permutation $a_1, a_2, \ldots, a_n$ of the set $\{1, 2, \ldots, n\}$. Define the random variable X to be the number of indices i for which $1 \leq i < n$ and $a_i < a_{i+1}$.

Determine the expected value $\mathbb{E}(X)$ of X.
Hint: Use indicator random variables.

6.42 Let $n \geq 2$ be an integer and let $a_1, a_2, \ldots, a_n$ be a permutation of the set $\{1, 2, \ldots, n\}$. Define $a_0 = 0$ and $a_{n+1} = 0$, and consider the sequence

$$a_0, a_1, a_2, a_3, \ldots, a_n, a_{n+1}.$$

A position i with $1 \leq i \leq n$ is called *awesome*, if $a_i > a_{i-1}$ and $a_i > a_{i+1}$. In words, i is awesome if the value at position i is larger than both its neighboring values.

For example, if $n = 6$ and the permutation is $2, 5, 4, 3, 1, 6$, we get the sequence

value	0	2	5	4	3	1	6	0
position	0	1	2	3	4	5	6	7

In this case, the positions 2 and 6 are awesome, whereas the positions 1, 3, 4, and 5 are not awesome.

Consider a uniformly random permutation of the set $\{1, 2, \ldots, n\}$ and define the random variable X to be the number of awesome positions. Determine the expected value $\mathbb{E}(X)$ of the random variable X.
Hint: Use indicator random variables.

6.43 Let $n \geq 1$ be an integer and consider a permutation $a_1, a_2, \ldots, a_n$ of the set $\{1, 2, \ldots, n\}$. We partition this permutation into *increasing subsequences*. For example, for $n = 10$, the permutation

$$3, 5, 8, 1, 2, 4, 10, 7, 6, 9$$

is partitioned into four increasing subsequences: (i) $3, 5, 8$, (ii) $1, 2, 4, 10$, (iii) 7, and (iv) $6, 9$.

Let $a_1, a_2, \ldots, a_n$ be a uniformly random permutation of $\{1, 2, \ldots, n\}$. Define the random variable X to be the number of increasing subsequences in the partition of this permutation. For the example above, we have $X = 4$. In this exercise, you will determine the expected value $\mathbb{E}(X)$ of X in two different ways.

- For each i with $1 \leq i \leq n$, let

$$X_i = \begin{cases} 1 & \text{if an increasing subsequence starts at } \textit{position } i, \\ 0 & \text{otherwise.} \end{cases}$$

  For the example above, we have $X_1 = 1$, $X_2 = 0$, $X_3 = 0$, and $X_8 = 1$.

  - Determine $\mathbb{E}(X_1)$.
  - Let i be an integer with $2 \leq i \leq n$. Use the Product Rule to determine the number of permutations of $\{1, 2, \ldots, n\}$ for which $X_i = 1$.
  - Use these indicator random variables to determine $\mathbb{E}(X)$.

- For each i with $1 \leq i \leq n$, let

$$Y_i = \begin{cases} 1 & \text{if the } \textit{value } i \text{ is the leftmost element of an increasing} \\ & \text{subsequence,} \\ 0 & \text{otherwise.} \end{cases}$$

  For the example above, we have $Y_1 = 1$, $Y_3 = 1$, $Y_5 = 0$, and $Y_7 = 1$.

  - Determine $\mathbb{E}(Y_1)$.
  - Let i be an integer with $2 \leq i \leq n$. Use the Product Rule to determine the number of permutations of $\{1, 2, \ldots, n\}$ for which $Y_i = 1$.
  - Use these indicator random variables to determine $\mathbb{E}(X)$.

6.44 Lindsay Bangs and Simon Pratt visit their favorite pub that has 10 different beers on tap. Both Lindsay and Simon order, independently of each other, a uniformly random subset of 5 beers.

- One of the beers available is *Leo's Early Breakfast IPA*. Determine the probability that this is one of the beers that Lindsay orders.

- Let X be the random variable whose value is the number of beers that are ordered by both Lindsay and Simon. Determine the expected value $\mathbb{E}(X)$ of X.

  Hint: Use indicator random variables.

6.45 Lindsay and Simon have discovered a new pub that has n different beers $B_1, B_2, \ldots, B_n$ on tap, where $n \geq 1$ is an integer. They want to try all different beers in this pub and agree on the following approach: During a period of n days, they visit the pub every day. On each day, they drink one of the beers. Lindsay drinks the beers in order, i.e., on the i-th day, she drinks beer B_i. Simon takes a uniformly random permutation $a_1, a_2, \ldots, a_n$ of the set $\{1, 2, \ldots, n\}$ and drinks beer B_{a_i} on the i-th day.

Let X be the random variable whose value is the number of days during which Lindsay and Simon drink the same beer. Determine the expected value $\mathbb{E}(X)$ of X.
Hint: Use indicator random variables.

6.46 Consider the following recursive algorithm TwoTails, which takes as input a positive integer n:

Algorithm TwoTails(n)**:**

```
// all coin flips are mutually independent
flip a fair coin twice;
if the coin came up tails exactly twice
then return 2^n
else TwoTails(n + 1)
endif
```

- You run algorithm TwoTails(1), i.e., with $n = 1$. Define the random variable X to be the value of the output of this algorithm. Let $k \geq 1$ be an integer. Determine $\Pr\left(X = 2^k\right)$.

- Is the expected value $\mathbb{E}(X)$ of the random variable X finite or infinite?

6.47 Let $A[1 \ldots n]$ be an array of n numbers. Consider the following two algorithms, which take as input the array A and a number x. If x is not present in A, then these algorithms return the message "not present". Otherwise, they return an index i such that $A[i] = x$. The first algorithm runs linear search from left to right, whereas the second algorithm runs linear search from right to left.

Algorithm LinearSearchLeftToRight(A, x)**:**

$i := 1$;
while $i \leq n$ and $A[i] \neq x$ **do** $i := i + 1$ **endwhile**;
if $i = n + 1$ **then** return "not present" **else** return i **endif**

Algorithm LinearSearchRightToLeft(A, x)**:**

$i := n$;
while $i \geq 1$ and $A[i] \neq x$ **do** $i := i - 1$ **endwhile**;
if $i = 0$ **then** return "not present" **else** return i **endif**

Consider the following algorithm, which again take as input the array A and a number x. If x is not present in A, then it returns the message "not present". Otherwise, it returns an index i such that $A[i] = x$.

Algorithm RandomLinearSearch(A, x)**:**

flip a fair coin;
if the coin comes up heads
then LinearSearchLeftToRight(A, x)
else LinearSearchRightToLeft(A, x)
endif

Assume that the number x occurs exactly once in the array A and let k be the index such that $A[k] = x$. Let X be the random variable whose value is the number of times the test "$A[i] \neq x$" is made in algorithm RandomLinearSearch(A, x). (In words, X is the number of comparisons made by algorithm RandomLinearSearch(A, x).) Determine the expected value $\mathbb{E}(X)$ of X.

6.48 Let $n \geq 3$ be an integer and let p be a real number with $0 < p < 1$. Consider the set $V = \{1, 2, \ldots, n\}$. We construct a graph $G = (V, E)$ with vertex set V, whose edge set E is determined by the following random process: Each unordered pair $\{i, j\}$ of vertices, where $i \neq j$, occurs as an edge in E with probability p, independently of the other unordered pairs.

A *triangle* in G is an unordered triple $\{i, j, k\}$ of distinct vertices, such that $\{i, j\}$, $\{j, k\}$, and $\{k, i\}$ are edges in G.

Define the random variable X to be the total number of triangles in the graph G. Determine the expected value $\mathbb{E}(X)$.
Hint: Use indicator random variables.

6.49 In Section 6.9, we have seen the following algorithm InsertionSort, which sorts any input array $A[1 \ldots n]$:

```
Algorithm InsertionSort(A[1...n]):

    for i = 2 to n
    do j = i;
        while j > 1 and A[j] < A[j − 1]
        do swap A[j] and A[j − 1];
            j = j − 1
        endwhile
    endfor
```

Consider an input array $A[1 \ldots n]$, where each element $A[i]$ is chosen independently and uniformly at random from the set $\{1, 2, \ldots, m\}$.

- Let i and j be two indices with $1 \leq i < j \leq n$, and consider the values $A[i]$ and $A[j]$ (just before the algorithm starts). Prove that

$$\Pr(A[i] > A[j]) = \frac{1}{2} - \frac{1}{2m}.$$

- Let X be the random variable that is equal to the number of times the swap-operation is performed when running InsertionSort$(A[1 \ldots n])$. Determine the expected value $\mathbb{E}(X)$ of X.

6.50 Let $n \geq 2$ be an integer. Consider the following random process that divides the integers $1, 2, \ldots, n$ into two sorted lists L_1 and L_2:

1. Initialize both L_1 and L_2 to be empty.

2. For each $i = 1, 2, \ldots, n$, flip a fair coin. If the coin comes up heads, then add i at the end of list L_1. Otherwise, add i at the end of the list L_2. (All coin flips during this process are mutually independent.)

We now run algorithm MERGE(L_1, L_2) of Section 4.6. Define the random variable X to be the total number of comparisons made when running this algorithm: As in Section 4.6, X counts the number of times the line "**if** $x \leq y$" in algorithm MERGE(L_1, L_2) is executed. In this exercise, you will determine the expected value $\mathbb{E}(X)$ of the random variable X.

- Prove that $\mathbb{E}(X) = 1/2$ for the case when $n = 2$.
- Prove that $\mathbb{E}(X) = 5/4$ for the case when $n = 3$.
- Assume that $n \geq 2$. For each i and j with $1 \leq i < j \leq n$, consider the indicator random variable

$$X_{ij} = \begin{cases} 1 & \text{if } i \text{ and } j \text{ are compared,} \\ 0 & \text{otherwise.} \end{cases}$$

  Prove that $\mathbb{E}\left(X_{ij}\right) = (1/2)^{j-i}$.

  Hint: Assume that i and j are compared. Can i and j be in the same list? What about the elements $i, i+1, \ldots, j-1$ and the element j?

- Determine $\mathbb{E}(X)$.

  Hint: $1 + x + x^2 + x^3 + \cdots + x^k = \frac{1-x^{k+1}}{1-x}$.

6.51 Assume we have n balls and m boxes. We throw the balls independently and uniformly at random in the boxes. Thus, for each k and i with $1 \leq k \leq n$ and $1 \leq i \leq m$,

$$\Pr(\text{ the } k\text{-th ball falls in the } i\text{-th box }) = 1/m.$$

Consider the following three random variables:

$$\begin{aligned} X &= \text{the number of boxes that do not contain any ball,} \\ Y &= \text{the number of boxes that contain at least one ball,} \\ Z &= \text{the number of boxes that contain exactly one ball.} \end{aligned}$$

- Determine the expected values $\mathbb{E}(X)$, $\mathbb{E}(Y)$, and $\mathbb{E}(Z)$.
- Assuming that $m = n$, determine the limits

  1. $\lim_{n\to\infty} \mathbb{E}(X)/n$,

2. $\lim_{n\to\infty} \mathbb{E}(Y)/n$,
3. $\lim_{n\to\infty} \mathbb{E}(Z)/n$.

Hint: $\lim_{n\to\infty}(1-1/n)^n = 1/e$.

6.52

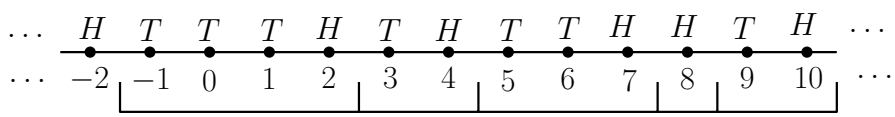

Let $0 < p < 1$ and consider a coin that comes up heads with probability p and tails with probability $1-p$. For each integer n, let b_n be the outcome when flipping this coin; thus, $b_n \in \{H, T\}$. The values b_n partition the set of integers into intervals, where each interval is a maximal consecutive sequence of zero or more T's followed by one H:

- Consider the interval that contains the integer 0, and let X be its length. (In the example above, $X = 4$.) Determine the expected value $\mathbb{E}(X)$ of X.

  Hint: Use the Linearity of Expectation. The answer is not $1/p$, which is the expected number of coin flips until the first H.

6.53 Your friend Mick takes a permutation of $1, 2, \ldots, n$, stores it in boxes $B_1, B_2, \ldots, B_n$ (so that each box stores exactly one number), and then closes all boxes. You have no idea what the permutation is.

Mick opens the boxes $B_1, B_2, \ldots, B_n$, one after another. For each i with $1 \le i \le n$, just before opening box B_i, you have to guess which number is stored in it.

- Assume that, when you guess the number in box B_i, you do not remember the numbers stored in $B_1, B_2, \ldots, B_{i-1}$. Then, the only reasonable thing you can do is to take a random element in $\{1, 2, \ldots, n\}$ and guess that this random element is stored in B_i.

  Assume that you do this for each i with $1 \le i \le n$. Let X be the random variable whose value is equal to the number of times that your guess is correct. Compute the expected value $\mathbb{E}(X)$ of X.

- Now assume that your memory is perfect, so that, when you guess the number in box B_i, you know the numbers stored in $B_1, B_2, \ldots, B_{i-1}$.

How would you make the n guesses such that the following is true: If Y is the random variable whose value is equal to the number of times that your guess is correct, then the expected value $\mathbb{E}(Y)$ of Y satisfies $\mathbb{E}(Y) = \Omega(\log n)$.

6.54 Let $n \geq 1$ be an integer.

- Consider a fixed integer i with $1 \leq i \leq n$. How many permutations $a_1, a_2, \ldots, a_n$ of the set $\{1, 2, \ldots, n\}$ have the property that $a_i = i$?
- We choose a permutation $a_1, a_2, \ldots, a_n$ of the set $\{1, 2, \ldots, n\}$ uniformly at random. Consider the random variable

$$X = |\{i : 1 \leq i \leq n \text{ and } a_i = i\}|.$$

Determine the expected value $\mathbb{E}(X)$.

Hint: Use indicator random variables.

6.55 Let $n \geq 2$ be an integer. Consider a uniformly random permutation $a_1, a_2, \ldots, a_n$ of the set $\{1, 2, \ldots, n\}$. Define the random variable X to be the number of ordered pairs (i, j) with $1 \leq i < j \leq n$ for which $a_i = j$ and $a_j = i$. Determine the expected value $\mathbb{E}(X)$ of X.
Hint: Use indicator random variables.

6.56 Let $n \geq 2$ be an integer and consider n people $P_1, P_2, \ldots, P_n$. Each of these people has a uniformly random birthday, and all birthdays are mutually independent. (We ignore leap years.) Consider the random variable

$X =$ the number of indices i such that P_i and P_{i+1} have the same birthday.

Determine the expected value $\mathbb{E}(X)$.
Hint: Use indicator random variables.

6.57 Let $d \geq 1$ be the number of days in one year, let $n \geq 2$ be an integer, and consider a group $P_1, P_2, \ldots, P_n$ of n people. Assume that each person has a uniformly random and independent birthday. Define the random variable X to be the number of pairs $\{P_i, P_j\}$ of people that have the same birthday. Prove that

$$\mathbb{E}(X) = \frac{1}{d}\binom{n}{2}.$$

Hint: Use indicator random variables.

6.58 Nick wants to know how many students cheat on the assignments. One approach is to ask every student "Did you cheat?". This obviously does not work, because every student will answer "I did not cheat". Instead, Nick uses the following ingenious scheme, which gives a reasonable estimate of the number of cheaters, without identifying them.

We denote the students by $S_1, S_2, \ldots, S_n$. Let k denote the number of cheaters. Nick knows the value of n, but he does not know the value of k.

For each i with $1 \leq i \leq n$, Nick does the following:

1. Nick meets student S_i and asks "Did you cheat?".
2. Student S_i flips a fair coin twice, independently of each other; S_i does not show the results of the coin flips to Nick.
   (a) If the coin flips are HH or HT, then S_i is honest in answering the question: If S_i is a cheater, then he answers "I cheated"; otherwise, he answers "I did not cheat".
   (b) If the coin flips are TH, then S_i answers "I cheated".
   (c) If the coin flips are TT, then S_i answers "I did not cheat".

- Define the random variable X to be the number of students who answer "I cheated". Determine the expected value $\mathbb{E}(X)$ of X.

  Hint: For each i, use an indicator random variable X_i which indicates whether or not S_i answers "I cheated". If S_i is a cheater, what is $\mathbb{E}(X_i)$? If S_i is not a cheater, what is $\mathbb{E}(X_i)$?

- Consider the random variable

$$Y = 2X - n/2.$$

  Prove that $\mathbb{E}(Y) = k$. In words, the expected value of Y is equal to the number of cheaters.

6.59 You roll a fair die repeatedly, and independently, until you have seen all of the numbers $1, 2, 3, 4, 5, 6$ at least once. Consider the random variable

$$X = \text{ the number of times you roll the die.}$$

For example, if you roll the sequence

$$5, 5, 3, 5, 1, 3, 4, 2, 5, 2, 1, 3, 6,$$

then $X = 13$.

Determine the expected value $\mathbb{E}(X)$ of the random variable X.

Hint: Use the Linearity of Expectation. If you have seen exactly i different elements from the set $\{1, 2, 3, 4, 5, 6\}$, how many times do you expect to roll the die until you see a new element from this set?

6.60 Michiel's Craft Beer Company (MCBC) sells n different brands of India Pale Ale (IPA). When you place an order, MCBC sends you one bottle of IPA, chosen uniformly at random from the n different brands, independently of previous orders.

Simon Pratt wants to try all different brands of IPA. He repeatedly places orders at MCBC (one bottle per order) until he has received at least one bottle of each brand.

Define the random variable X to be the total number of orders that Simon places. Determine the expected value $\mathbb{E}(X)$ of the random variable X.

Hint: Use the Linearity of Expectation. If Simon has received exactly i different brands of IPA, how many orders does he expect to place until he receives a new brand?

6.61 MCBC still sells n different brands of IPA. As in Exercise 6.60, when you place an order, MCBC sends you one bottle of IPA, chosen uniformly at random from the n different brands, independently of previous orders.

Simon Pratt places m orders at MCBC. Define the random variable X to be the total number of distinct brands that Simon receives. Determine the expected value $\mathbb{E}(X)$ of X.

Hint: Use indicator random variables.

6.62 You are given an array $A[0 \ldots n-1]$ of n numbers. Let D be the number of *distinct* numbers that occur in this array. For each i with $0 \leq i \leq n-1$, let N_i be the number of elements in the array that are equal to $A[i]$.

- Show that $D = \sum_{i=0}^{n-1} 1/N_i$.

Consider the following algorithm:

Algorithm ESTIMATED($A[1 \ldots n]$)**:**

Step 1: Choose an integer k in $\{0, 1, 2, \ldots, n-1\}$ uniformly at random, and let $a = A[k]$.
Step 2: Traverse the array and compute the number N_k of times that a occurs.
Step 3: Return the value $X = n/N_k$.

- Determine the expected value $\mathbb{E}(X)$ of the random variable X.

  Hint: Use the definition of expected value, i.e., Definition 6.4.1.

6.63 One of Jennifer and Thomas is chosen uniformly at random. The person who is chosen wins \$100. Consider the random variables

$$\begin{aligned} J &= \text{the amount that Jennifer wins,} \\ T &= \text{the amount that Thomas wins.} \end{aligned}$$

Prove that

$$\mathbb{E}\left(\max(J, T)\right) \neq \max\left(\mathbb{E}(J), \mathbb{E}(T)\right).$$

6.64 Consider the sample space

$$S = \{(123), (132), (213), (231), (312), (321), (111), (222), (333)\}.$$

We choose an element u from S uniformly at random. For each $i = 1, 2, 3$, let X_i be the random variable whose value is the i-th number in u. (For example, if $u = (312)$, then $X_1 = 3$, $X_2 = 1$, and $X_3 = 2$.) Let N be the random variable whose value is equal to that of X_2.

- Verify that $\Pr(X_i = k) = 1/3$ for any i and k with $1 \leq i \leq 3$ and $1 \leq k \leq 3$.
- Verify that X_1, X_2 and X_3 are pairwise independent.
- Verify that X_1, X_2 and X_3 are not mutually independent.
- Verify that $\sum_{i=1}^{\mathbb{E}(N)} \mathbb{E}(X_i) = 4$.
- Verify that $\mathbb{E}\left(\sum_{i=1}^{N} X_i\right) \neq \sum_{i=1}^{\mathbb{E}(N)} \mathbb{E}(X_i)$.

6.65

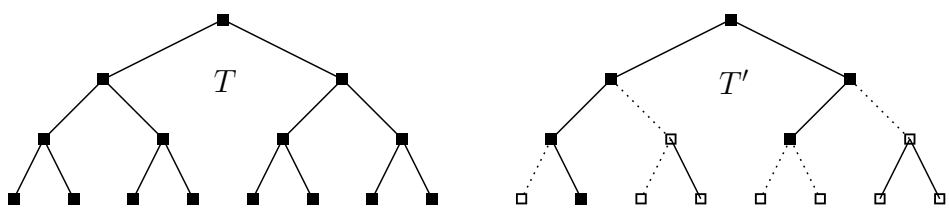

Let $k \geq 0$ be an integer and let T be a full binary tree, whose levels are numbered $0, 1, 2, \ldots, k$. (The root is at level 0, whereas the leaves are at level k.) Assume that each edge of T is removed with probability $1/2$, independently of other edges. Denote the resulting graph by T'.

Define the random variable X to be the number of nodes that are connected to the root by a path in T'; the root itself is included in X.

In the left figure below, the tree T is shown for the case when $k = 3$. The right figure shows the tree T': The dotted edges are those that have been removed from T, the black nodes are connected to the root by a path in T', whereas the white nodes are not connected to the root by a path in T'. For this case, $X = 6$.

- Let n be the number of nodes in the tree T. Express n in terms of k.

- Prove that the expected value $\mathbb{E}(X)$ of the random variable X is equal to

$$\mathbb{E}(X) = \log(n + 1).$$

  Hint: For any ℓ with $0 \leq \ell \leq k$, how many nodes of T are at level ℓ? Use indicator random variables to determine the expected number of level-ℓ nodes of T that are connected to the root by a path in T'.

6.66

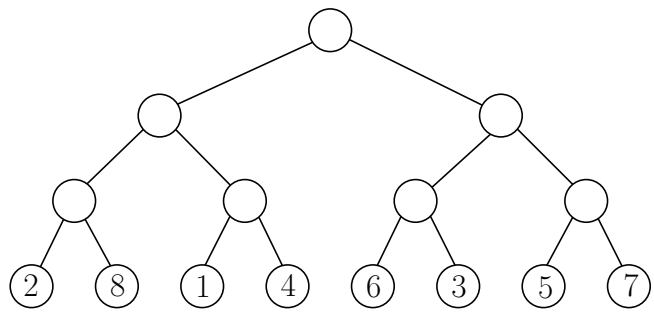

Let $n \geq 2$ be a power of two and consider a full binary tree with n leaves. Let $a_1, a_2, \ldots, a_n$ be a random permutation of the numbers $1, 2, \ldots, n$. Store this permutation at the leaves of the tree, in the order $a_1, a_2, \ldots, a_n$, from left to right. For example, if $n = 8$ and the permutation is $2, 8, 1, 4, 6, 3, 5, 7$, then we obtain the following tree:

Perform the following process on the tree:

- Visit the levels of the tree from bottom to top.
- At each level, take all pairs of consecutive nodes that have the same parent. For each such pair, compare the numbers stored at the two nodes, and store the smaller of these two numbers at the common parent.

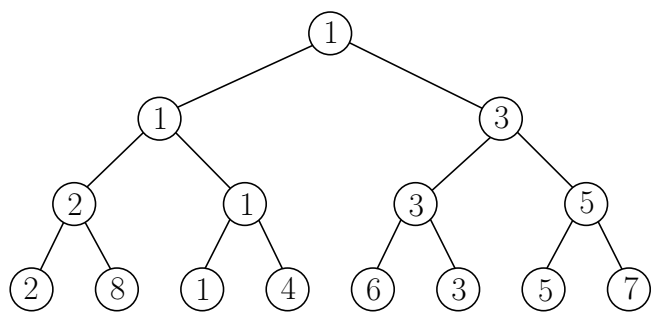

For our example tree, we obtain the following tree:

It is clear that at the end of this process, the root stores the number 1. Define the random variable X to be the number that is not equal to 1 and that is stored at a child of the root; think of X being the "loser of the final game". For our example tree, $X = 3$.

In this exercise, you will determine the expected value $\mathbb{E}(X)$ of the random variable X.

- Prove that $2 \leq X \leq 1 + n/2$.
- Prove that the following is true for each k with $1 \leq k \leq n/2$: $X \geq k+1$ if and only if

  - all numbers $1, 2, \ldots, k$ are stored in the left subtree of the root
  - or all numbers $1, 2, \ldots, k$ are stored in the right subtree of the root.

- Prove that for each k with $1 \leq k \leq n/2$,

$$\Pr(X \geq k+1) = 2 \cdot \frac{\binom{n/2}{k} k!(n-k)!}{n!} = 2 \cdot \frac{\binom{n/2}{k}}{\binom{n}{k}}.$$

- According to Exercise 6.31, we have

$$\mathbb{E}(X) = \sum_{k=1}^{\infty} \Pr(X \geq k).$$

  Prove that

$$\mathbb{E}(X) = \Pr(X \geq 1) + \sum_{k=1}^{n/2} \Pr(X \geq k+1).$$

- Use Exercise 3.67 to prove that

$$\mathbb{E}(X) = 3 - \frac{4}{n+2}.$$

6.67 If X is a random variable that can take any value in $\{1, 2, 3, \ldots\}$, and A is an event, then the *conditional expected value* $\mathbb{E}(X \mid A)$ is given by

$$\mathbb{E}(X \mid A) = \sum_{k=1}^{\infty} k \cdot \Pr(X = k \mid A).$$

In words, $\mathbb{E}(X \mid A)$ is the expected value of X, when you are given that the event A occurs.

You roll a fair die repeatedly, and independently, until you see the number 6. Define the random variable X to be the number of times you roll the die (this includes the last roll, in which you see the number 6). It follows from Theorem 6.6.2 that $\mathbb{E}(X) = 6$. Let A be the event

$$A = \text{“the results of all rolls are even numbers”}.$$

Determine the conditional expected value $\mathbb{E}(X \mid A)$.
Hint: $\mathbb{E}(X \mid A) \neq 3$. Recall that $\sum_{k=1}^{\infty} k \cdot x^{k-1} = 1/(1-x)^2$.

6.68 For any integer $n \geq 0$ and any real number x with $0 < x < 1$, define the function

$$F_n(x) = \sum_{k=n}^{\infty} \binom{k}{n} x^k.$$

(Using the *ratio test* from calculus, it can be shown that this infinite series converges for any fixed integer n.)

- Determine a closed form expression for $F_0(x)$.
- Let $n \geq 1$ be an integer and let x be a real number with $0 < x < 1$. Prove that

  $$F_n(x) = \frac{x}{n} \cdot F_{n-1}(x) + \frac{x^2}{n} \cdot F'_{n-1}(x),$$

  where F'_{n-1} denotes the derivative of F_{n-1}.

  Hint: If $k \geq n \geq 1$, then $\binom{k}{n} = \frac{k}{n}\binom{k-1}{n-1}$.
- Prove that for any integer $n \geq 0$ and any real number x with $0 < x < 1$,

  $$F_n(x) = \frac{x^n}{(1-x)^{n+1}},$$

  and

  $$F'_n(x) = \frac{x^n + n \cdot x^{n-1}}{(1-x)^{n+2}}.$$
- Let $n \geq 0$ and m be integers with $m \geq n+1$. Prove that

  $$\sum_{\ell=0}^{\min(n+1,m-n)} (-1)^\ell \binom{n+1}{\ell} \binom{m-\ell}{n} = 0.$$

  Hint: You have shown above that

  $$(1-x)^{n+1} \sum_{k=n}^{\infty} \binom{k}{n} x^k = (1-x)^{n+1} \cdot F_n(x) = x^n. \tag{6.13}$$

  Use Newton's Binomial Theorem to expand $(1-x)^{n+1}$. Then consider the expansion of the left-hand side in (6.13). What is the coefficient of x^m in this expansion?

6.69 Consider a fair red coin and a fair blue coin. We repeatedly flip both coins, and keep track of the number of times that the red coin comes up heads. As soon as the blue coin comes up tails, the process terminates.

A formal description of this process is given in the pseudocode below. The value of the variable i is equal to the number of iterations performed so far, the value of the variable h is equal to the number of times that the red coin came up heads so far, whereas the Boolean variable *stop* is used to decide when the while-loop terminates.

```
Algorithm RandomCoinFlips:

    // both the red coin and the blue coin are fair
    // all coin flips are mutually independent
    i = 0;
    h = 0;
    stop = false;
    while stop = false
    do i = i + 1;
        flip the red coin;
        if the result of the red coin is heads
        then h = h + 1
        endif;
        flip the blue coin;
        if the result of the blue coin is tails
        then stop = true
        endif
    endwhile;
    return i and h
```

Consider the random variables

$$\begin{aligned} X &= \text{the value of } i \text{ that is returned by algorithm RandomCoinFlips,} \\ Y &= \text{the value of } h \text{ that is returned by algorithm RandomCoinFlips.} \end{aligned}$$

Assume that the value of the random variable Y is equal to some integer $n \geq 0$. In this exercise, you will determine the expected value of the random variable X.

Thus, we are interested in the *conditional expected value* $\mathbb{E}(X \mid Y = n)$, which is the expected value of X (i.e., the number of iterations of the while-

loop), when you are given that the event "$Y = n$" (i.e., during the while-loop, the red coin comes up heads n times) occurs. Formally, we have

$$\mathbb{E}(X \mid Y = n) = \sum_k k \cdot \Pr(X = k \mid Y = n),$$

where the summation ranges over all values of k that X can take.

The functions F_n and F'_n that are used below are the same as those in Exercise 6.68.

- Let $n \geq 1$ be an integer. Prove that

$$\Pr(Y = n) = \sum_{k=n}^{\infty} \Pr(Y = n \mid X = k) \cdot \Pr(X = k).$$

- Prove that

$$\Pr(Y = 0) = \sum_{k=1}^{\infty} \Pr(Y = 0 \mid X = k) \cdot \Pr(X = k).$$

- Let $n \geq 1$ be an integer. Prove that

$$\Pr(Y = n) = F_n(1/4).$$

- Prove that

$$\Pr(Y = 0) = \frac{1}{3}.$$

- Let $n \geq 1$ be an integer. Prove that

$$\mathbb{E}(X \mid Y = n) = \frac{F'_n(1/4)}{4 \cdot F_n(1/4)}.$$

- Let $n \geq 1$ be an integer. Prove that

$$\mathbb{E}(X \mid Y = n) = \frac{4n + 1}{3}.$$

- Prove that

$$\mathbb{E}(X \mid Y = 0) = \frac{4}{3}.$$

6.70 Let $(S, \Pr)$ be a probability space, and let X and Y be two identical non-negative random variables on S. Thus, for all ω in S, $X(\omega) = Y(\omega) \geq 0$.

Consider the new probability space $(S^2, \Pr)$, where S^2 is the Cartesian product $S \times S$ and

$$\Pr(\omega_1, \omega_2) = \Pr(\omega_1) \cdot \Pr(\omega_2)$$

for all elements (ω_1, ω_2) in S^2. (In words, we choose two elements ω_1 and ω_2 in S, independently of each other.)

Consider the random variable Z on S^2 defined by

$$Z(\omega_1, \omega_2) = \min\left((X(\omega_1))^2, (Y(\omega_2))^2\right)$$

for all (ω_1, ω_2) in S^2. Observe that the expected value of Z is equal to

$$\mathbb{E}(Z) = \sum_{\omega_1 \in S} \sum_{\omega_2 \in S} Z(\omega_1, \omega_2) \cdot \Pr(\omega_1, \omega_2).$$

- Let a and b be two non-negative real numbers. Prove that

$$\min\left(a^2, b^2\right) \leq ab.$$

- Prove that

$$\mathbb{E}(Z) \leq (\mathbb{E}(X))^2.$$

6.71 Carleton University has implemented a new policy for students who cheat on assignments:

1. When a student is caught cheating, the student meets with the Dean.

2. The Dean has a box that contains n coins. One of these coins has the number n written on it, whereas each of the other $n-1$ coins has the number 1 written on it. Here, n is a very large integer.

3. The student chooses a uniformly random coin from the box.

4. If x is the number written on the chosen coin, then the student gives x^2 bottles of cider to Elisa Kazan.

Consider the random variables

$$\begin{aligned} X &= \text{the number written on the chosen coin,} \\ Z &= \text{the number of bottles of cider that Elisa gets.} \end{aligned}$$

(Note that $Z = X^2$.)

- Prove that
$$\mathbb{E}(X) = 2 - 1/n \leq 2.$$
- Prove that
$$\mathbb{E}(Z) = n + 1 - 1/n \geq n.$$
- Prove that
$$\mathbb{E}\left(X^2\right) \neq O\left((\mathbb{E}(X))^2\right).$$
- By the arguments above, Elisa gets, on average, a very large amount of cider. Since she cannot drink all these bottles, Carleton University changes their policy:

  1. The student chooses a uniformly random coin from the box (and puts it back in the box).
  2. Again, the student chooses a uniformly random coin from the box (and puts it back in the box).
  3. If x is the number written on the first chosen coin, and y is the number written on the second chosen coin, then the student gives $\min(x^2, y^2)$ bottles of cider to Elisa.

  Consider the random variables

$$\begin{aligned} U &= \text{the number written on the first chosen coin,} \\ V &= \text{the number written on the second chosen coin,} \\ W &= \text{the number of bottles of cider that Elisa gets.} \end{aligned}$$

Use Exercise 6.70 to prove that

$$\mathbb{E}(W) \leq 4.$$

Chapter 7

The Probabilistic Method

The Probabilistic Method is a very powerful and surprising tool that uses probability theory to prove results in discrete mathematics. In this chapter, we will illustrate this method using several examples.

7.1 Large Bipartite Subgraphs

Recall that a *graph* is a pair $G = (V, E)$, where V is a finite set whose elements are called *vertices* and E is a set whose elements are unordered pairs of distinct vertices. The elements of E are called *edges*. Assume we partition the vertex set V of G into two subsets A and B (thus, $A \cap B = \emptyset$ and $A \cup B = V$). We say that an edge of E is *between* A and B, if one vertex of this edge is in A and the other vertex is in B.

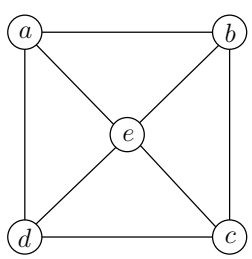

For example, in the graph above, let $A = \{a, d\}$ and $B = \{b, c, e\}$. Then four of the eight edges are between A and B, namely $\{a, b\}$, $\{a, e\}$, $\{d, c\}$, and $\{d, e\}$. Thus, the vertex set of this graph can be partitioned into two subsets A and B, such that at least half of G's edges are between A and B. The following theorem states that this is true for any graph.

Theorem 7.1.1 *Let $G = (V, E)$ be a graph with m edges. The vertex set V of G can be partitioned into two subsets A and B such that the number of edges between A and B is at least $m/2$.*

Proof. Consider the following random process: Initialize $A = \emptyset$ and $B = \emptyset$. For each vertex u of G, flip a fair and independent coin. If the coin comes up heads, add u to A; otherwise, add u to B.

Define the random variable X to be the number of edges of G that are between A and B. We will determine the expected value $\mathbb{E}(X)$ of X.

Number the edges of G arbitrarily as $e_1, e_2, \ldots, e_m$. For each i with $1 \leq i \leq m$, consider the indicator random variable

$$X_i = \begin{cases} 1 & \text{if } e \text{ is an edge between } A \text{ and } B, \\ 0 & \text{otherwise.} \end{cases}$$

Then

$$X = \sum_{i=1}^{m} X_i$$

and

$$\begin{aligned} \mathbb{E}(X) &= \mathbb{E}\left(\sum_{i=1}^{m} X_i\right) \\ &= \sum_{i=1}^{m} \mathbb{E}\left(X_i\right) \\ &= \sum_{i=1}^{m} \Pr\left(X_i = 1\right). \end{aligned}$$

To determine $\Pr\left(X_i = 1\right)$, let e_i have vertices a and b. The following table shows the four possibilities for a and b; each one of them occurs with probability $1/4$.

$a \in A$, $b \in A$	$X_i = 0$
$a \in A$, $b \in B$	$X_i = 1$
$a \in B$, $b \in A$	$X_i = 1$
$a \in B$, $b \in B$	$X_i = 0$

Since $X_i = 1$ in two out of the four cases, we have

$$\Pr(X_i = 1) = 2/4 = 1/2,$$

and it follows that

$$\mathbb{E}(X) = \sum_{i=1}^{m} 1/2 = m/2.$$

Assume the claim in the theorem does not hold. Then, no matter how we partition the vertex set V into A and B, the number of edges between A and B will be less than $m/2$. In particular, the random variable X will always be less than $m/2$. But then, $\mathbb{E}(X) < m/2$ as well, contradicting that $\mathbb{E}(X) = m/2$. ∎

7.2 Ramsey Theory

We return to a problem that we have seen in Section 1.1. Consider a complete graph with n vertices, in which each vertex represents a person. Any pair of distinct vertices is connected by an edge. Such an edge is *solid* if the two persons representing the vertices of this edge are friends. If these persons are strangers, the edge is *dashed*. Consider a subset S of k vertices. We say that S is a *solid k-clique*, if any two distinct vertices in S are connected by a solid edge. Thus, a solid k-clique represents a group of k mutual friends. If any two distinct vertices of S are connected by a dashed edge, then we say that S is a *dashed k-clique*; this represents a group of k mutual strangers.

In Section 1.1, we stated, without proof, Theorem 1.1.3. We repeat the statement of this theorem and use the Probabilistic Method to prove it.

Theorem 7.2.1 *Let $k \geq 3$ and $n \geq 3$ be integers with $n \leq \lfloor 2^{k/2} \rfloor$. There exists a complete graph with n vertices, in which each edge is either solid or dashed, such that this graph does not contain a solid k-clique and does not contain a dashed k-clique.*

Proof. We denote the complete graph with n vertices by K_n. Consider the following random process: For each edge e of K_n, flip a fair and independent coin. If the coin comes up heads, make e a solid edge; otherwise, make e a dashed edge.

Consider the event

$$A = \text{ “there is a solid } k\text{-clique or there is a dashed } k\text{-clique”}.$$

We will prove below that $\Pr(A) < 1$. This will imply that $\Pr\left(\overline{A}\right) > 0$, i.e., the event

$$\overline{A} = \text{ “there is no solid } k\text{-clique and there is no dashed } k\text{-clique”}$$

has a positive probability. This, in turn, will imply that the statement in the theorem holds: If the statement would not hold, then $\Pr\left(\overline{A}\right)$ would be zero.

Thus, it remains to prove that $\Pr(A) < 1$. The vertex set of K_n has exactly $\binom{n}{k}$ many subsets of size k. We denote these subsets by V_i, $i = 1, 2, \ldots, \binom{n}{k}$. For each i with $1 \leq i \leq \binom{n}{k}$, consider the event

$$A_i = \text{ “}V_i \text{ is a solid } k\text{-clique or a dashed } k\text{-clique”}.$$

Since the event A_i occurs if and only if the edges joining the $\binom{k}{2}$ pairs of vertices of V_i are either all solid or all dashed, we have

$$\Pr\left(A_i\right) = \frac{2}{2^{\binom{k}{2}}};$$

note that the denominator is equal to 2 to the power $\binom{k}{2}$.

Since A occurs if and only if $A_1 \vee A_2 \vee \cdots \vee A_{\binom{n}{k}}$ occurs, the Union Bound (i.e., Lemma 5.3.5) implies that

$$\begin{aligned}
\Pr(A) &= \Pr\left(A_1 \vee A_2 \vee \cdots \vee A_{\binom{n}{k}}\right) \\
&\leq \sum_{i=1}^{\binom{n}{k}} \Pr\left(A_i\right) \\
&= \sum_{i=1}^{\binom{n}{k}} \frac{2}{2^{\binom{k}{2}}} \\
&= \frac{2\binom{n}{k}}{2^{\binom{k}{2}}}.
\end{aligned}$$

If we can show that the quantity in the last line is less than one, then the proof is complete. We have

$$\begin{aligned}\frac{2\binom{n}{k}}{2^{\binom{k}{2}}} &= \frac{n(n-1)(n-2)\cdots(n-k+1)}{k!}\cdot\frac{2}{2^{(k^2-k)/2}}\\ &\le \frac{n^k}{k!}\cdot\frac{2^{1+k/2}}{2^{k^2/2}}.\end{aligned}$$

Since $n \le \lfloor 2^{k/2}\rfloor \le 2^{k/2}$, we get

$$\begin{aligned}\frac{2\binom{n}{k}}{2^{\binom{k}{2}}} &\le \frac{(2^{k/2})^k}{k!}\cdot\frac{2^{1+k/2}}{2^{k^2/2}}\\ &= \frac{2^{1+k/2}}{k!}.\end{aligned}$$

By Exercise 2.8, we have $k! > 2^{1+k/2}$ for $k \ge 3$. Thus, we conclude that

$$\frac{2\binom{n}{k}}{2^{\binom{k}{2}}} < 1.$$

∎

Take, for example, $k = 20$ and $n = 1024$. Theorem 7.2.1 states that there exists a group of 1024 people that does not contain a subgroup of 20 mutual friends and does not contain a subgroup of 20 mutual strangers. In fact, the proof shows more: Consider a group of 1024 people such that any two are friends with probability 1/2, and strangers with probability 1/2. The above proof shows that $\Pr(A)$, i.e., the probability that there is a subgroup of 20 mutual friends or there is a subgroup of 20 mutual strangers, satisfies

$$\Pr(A) \le \frac{2^{1+k/2}}{k!} = \frac{2^{11}}{20!}.$$

Therefore, with probability at least

$$1 - \frac{2^{11}}{20!} = 0.999999999999999158,$$

(there are 15 nines) this group does not contain a subgroup of 20 mutual friends and does not contain a subgroup of 20 mutual strangers.

7.3 Sperner's Theorem

In Section 1.2, we considered the following problem. Let S be a set of size n and consider a sequence $S_1, S_2, \ldots, S_m$ of m subsets of S, such that for all i and j with $i \neq j$,

$$S_i \not\subseteq S_j \text{ and } S_j \not\subseteq S_i. \tag{7.1}$$

What is the largest possible value of m for which such a sequence exists?

The sequence consisting of all subsets of S having size $\lfloor n/2 \rfloor$ satisfies (7.1). This sequence has length $m = \binom{n}{\lfloor n/2 \rfloor}$. In Section 1.2, we stated, without proof, that this is the largest possible value of m; see Theorem 1.2.1. After stating this theorem again, we will prove it using the Probabilistic Method.

Theorem 7.3.1 (Sperner) *Let $n \geq 1$ be an integer and let S be a set with n elements. Let $S_1, S_2, \ldots, S_m$ be a sequence of m subsets of S, such that for all i and j with $i \neq j$,*

$$S_i \not\subseteq S_j \text{ and } S_j \not\subseteq S_i.$$

Then

$$m \leq \binom{n}{\lfloor n/2 \rfloor}.$$

Proof. We assume that none of the subsets in the sequence $S_1, S_2, \ldots, S_m$ is empty, because otherwise, m must be equal to 1, in which case the theorem clearly holds.

We assume that $S = \{1, 2, \ldots, n\}$. We choose a uniformly random permutation $a_1, a_2, \ldots, a_n$ of the elements of S; thus, each permutation has probability $1/n!$ of being chosen. Consider the following sequence of subsets $A_1, A_2, \ldots, A_n$ of S: For $j = 1, 2, \ldots, n$,

$$A_j = \{a_1, a_2, \ldots, a_j\}.$$

For example, if $n = 4$ and the permutation is $3, 1, 4, 2$, then

$$\begin{aligned} A_1 &= \{3\}, \\ A_2 &= \{1, 3\}, \\ A_3 &= \{1, 3, 4\}, \\ A_4 &= \{1, 2, 3, 4\}. \end{aligned}$$

Observe that the subsets $A_1, A_2, \ldots, A_n$ are random subsets of S, because the permutation was randomly chosen.

Consider a subset S_i in the statement of the theorem. We say that S_i *occurs* in the sequence $A_1, A_2, \ldots, A_n$ if there is an index j such that $S_i = A_j$.

Define the random variable X to be the number of subsets in the sequence $S_1, S_2, \ldots, S_m$ that occur in $A_1, A_2, \ldots, A_n$. Since the subsets $A_1, A_2, \ldots, A_n$ are properly nested, i.e.,

$$A_1 \subset A_2 \subset \cdots \subset A_n,$$

the assumption in the theorem implies that X is either 0 or 1. It follows that the expected value of X satisfies

$$\mathbb{E}(X) \leq 1.$$

We now derive an exact expression for the value of $\mathbb{E}(X)$. For each i with $1 \leq i \leq m$, consider the indicator random variable

$$X_i = \begin{cases} 1 & \text{if } S_i \text{ occurs in the sequence } A_1, A_2, \ldots, A_n, \\ 0 & \text{otherwise.} \end{cases}$$

Let k denote the size of the subset S_i, i.e., $k = |S_i|$. Then

$$X_i = 1 \text{ if and only if } S_i = A_k.$$

Since $A_k = \{a_1, a_2, \ldots, a_k\}$, $X_i = 1$ if and only if the first k values in the permutation form a permutation of the subset S_i:

$$\underbrace{\boxed{a_1, a_2, \ldots, a_k}}_{\text{permutation of } S_i}\boxed{a_{k+1}, a_{k+2}, \ldots, a_n}$$

The Product Rule of Section 3.1 shows that there are $k!(n-k)!$ many permutations of S that have this property. Therefore, since we chose a random permutation of S, we have

$$\begin{aligned} \mathbb{E}(X_i) &= \Pr(X_i = 1) \\ &= \frac{k!(n-k)!}{n!} \\ &= \frac{1}{\binom{n}{k}} \\ &= \frac{1}{\binom{n}{|S_i|}}. \end{aligned}$$

Thus, since

$$X = \sum_{i=1}^{m} X_i,$$

we get

$$\begin{aligned}
\mathbb{E}(X) &= \mathbb{E}\left(\sum_{i=1}^{m} X_i\right) \\
&= \sum_{i=1}^{m} \mathbb{E}\left(X_i\right) \\
&= \sum_{i=1}^{m} \frac{1}{\binom{n}{|S_i|}}.
\end{aligned}$$

If we combine this with our upper bound $\mathbb{E}(X) \leq 1$, we get

$$\sum_{i=1}^{m} \frac{1}{\binom{n}{|S_i|}} \leq 1.$$

For a fixed value of n, the binomial coefficient $\binom{n}{k}$ is maximized when $k = \lfloor n/2 \rfloor$; i.e., the largest value in the n-th row of Pascal's Triangle (see Section 3.8) is in the middle. Thus,

$$\binom{n}{|S_i|} \leq \binom{n}{\lfloor n/2 \rfloor},$$

implying that

$$\begin{aligned}
1 &\geq \sum_{i=1}^{m} \frac{1}{\binom{n}{|S_i|}} \\
&\geq \sum_{i=1}^{m} \frac{1}{\binom{n}{\lfloor n/2 \rfloor}} \\
&= \frac{m}{\binom{n}{\lfloor n/2 \rfloor}}.
\end{aligned}$$

We conclude that

$$m \leq \binom{n}{\lfloor n/2 \rfloor}.$$

∎

7.4 The Jaccard Distance between Finite Sets

Let X and Y be two finite and non-empty sets. We want to define a measure that indicates how "close together" these two sets are. This measure should be equal to 0 if the two sets are the same (i.e., $X = Y$), it should be equal to 1 if the two sets are disjoint (i.e., $X \cap Y = \emptyset$), and it should be in the open interval $(0, 1)$ in all other cases.

The *symmetric difference* $X \ominus Y$ is defined to be the "union minus the intersection", i.e.,

$$X \ominus Y = (X \cup Y) \setminus (X \cap Y).$$

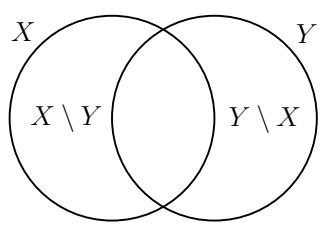

From the Venn diagram below, it should be clear that

$$X \ominus Y = (X \setminus Y) \cup (Y \setminus X),$$

i.e., the set consisting of all elements in X that are not in Y and all elements in Y that are not in X.

If the symmetric difference $X \ominus Y$ is "small" compared to the union $X \cup Y$, then the two sets X and Y are "pretty much the same". On the other hand, it $X \ominus Y$ is "large" compared to $X \cup Y$, then the sets X and Y are "very different".

Based on this, the *Jaccard distance* $d_J(X, Y)$ between the two finite and non-empty sets X and Y is defined as

$$d_J(X, Y) = \frac{|X \ominus Y|}{|X \cup Y|}. \tag{7.2}$$

Since

$$|X \ominus Y| = |X \cup Y| - |X \cap Y|,$$

we have

$$d_J(X, Y) = 1 - \frac{|X \cap Y|}{|X \cup Y|}. \tag{7.3}$$

The following claims are easy to verify:

- $0 \leq d_J(X, Y) \leq 1$.
- $d_J(X, Y) = d_J(Y, X)$.
- $d_J(X, X) = 0$.
- If $X \cap Y = \emptyset$, then $d_J(X, Y) = 1$.
- If $X \neq Y$ and $X \cap Y \neq \emptyset$, then $0 < d_J(X, Y) < 1$.

In the rest of this section, we will prove that the Jaccard distance satisfies the *triangle inequality*:

Theorem 7.4.1 *Let X, Y, and Z be finite and non-empty sets. Then*

$$d_J(X, Z) \leq d_J(X, Y) + d_J(Y, Z).$$

We will present two proofs of this result. The first proof uses "brute force": We consider the Venn diagram for the sets X, Y, and Z. Based on this diagram, we transform the inequality in Theorem 7.4.1 into an equivalent algebraic inequality. We then argue that the algebraic inequality is valid. In the second proof, we show that the inequality in Theorem 7.4.1 can be rephrased as an inequality involving probabilities. The result then follows by straightforward applications of Lemma 5.3.6 and the Union Bound (Lemma 5.3.5).

7.4.1 The First Proof

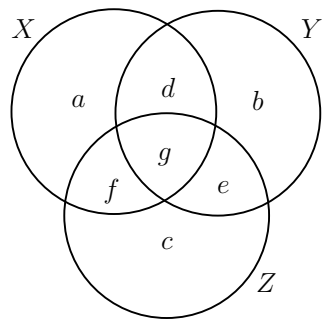

In the figure below, you see the Venn diagram for the three sets X, Y, and Z. The variables $a, b, \ldots, g$ denote the number of elements in the different parts of this diagram. For example, d denotes the number of elements that are in X and in Y, but not in Z, whereas g denotes the number of elements that are in all three sets. Note that some of these variables may be equal to 0. However, since none of the three sets X, Y, and Z is empty, we have $a + d + f + g > 0$, $b + d + e + g > 0$, and $c + e + f + g > 0$.

Using the definition of Jaccard distance in (7.2), the inequality in Theorem 7.4.1 is equivalent to

$$\frac{a+c+d+e}{a+c+d+e+f+g} \leq \frac{a+b+e+f}{a+b+d+e+f+g} + \frac{b+c+d+f}{b+c+d+e+f+g},$$

which we rewrite as

$$\frac{a+b+e+f}{a+b+d+e+f+g} + \frac{b+c+d+f}{b+c+d+e+f+g} - \frac{a+c+d+e}{a+c+d+e+f+g} \geq 0.$$

After combining the three fractions into one fraction, and expanding the three products in the numerator of the resulting fraction, we get[1]

$$\frac{N}{D} \geq 0,$$

where

$$\begin{aligned} N \;=\; & a^2b + ab^2 + a^2c + 2abc + b^2c + ac^2 + bc^2 + a^2d + 2abd + b^2d + \\ & 2acd + 2bcd + ad^2 + bd^2 + 2abe + b^2e + 2ace + 2bce + c^2e + \\ & ade + 2bde + cde + be^2 + ce^2 + a^2f + 4abf + 2b^2f + 4acf + \\ & 4bcf + c^2f + 4adf + 5bdf + 3cdf + 2d^2f + 3aef + 5bef + 4cef + \\ & 4def + 2e^2f + 3af^2 + 4bf^2 + 3cf^2 + 4df^2 + 4ef^2 + 2f^3 + 2abg + \\ & 2b^2g + 2acg + 2bcg + adg + 3bdg + 3beg + ceg + 3afg + 6bfg + \\ & 3cfg + 4dfg + 4efg + 4f^2g + 2bg^2 + 2fg^2 \end{aligned}$$

and

$$D = (a+b+d+e+f+g)(b+c+d+e+f+g)(a+c+d+e+f+g).$$

Observe that $D > 0$. Moreover, all terms in the equation for N are non-negative and they are connected by plus signs. It follows that $N \geq 0$ and, therefore, $N/D \geq 0$. Thus, we have proved Theorem 7.4.1.

[1] with some help from Wolfram Alpha

7.4.2 The Second Proof

Consider the set $X \cup Y \cup Z$. Note that this is a set, so that there are no duplicates. Let $n = |X \cup Y \cup Z|$ and consider a uniformly random permutation

$$x_1, x_2, x_3, \ldots, x_n$$

of the elements of $X \cup Y \cup Z$. Consider the random variables

$$\begin{aligned} i &= \min\{\ell : x_\ell \in X\}, \\ j &= \min\{\ell : x_\ell \in Y\}, \\ k &= \min\{\ell : x_\ell \in Z\}. \end{aligned}$$

In words, i is determined by walking along the sequence $x_1, x_2, x_3, \ldots, x_n$, from left to right. The value of i is the index of the first element that belongs to the set X.

Consider the event

$$A_{XY} = \text{“}i \neq j\text{”}.$$

We are going to determine the probability $\Pr(A_{XY})$ that this event occurs. Observe that

$$\Pr(A_{XY}) = 1 - \Pr\left(\overline{A}_{XY}\right),$$

where $\overline{A}_{XY}$ is the event

$$\overline{A}_{XY} = \text{“}i = j\text{”}.$$

To determine $\Pr\left(\overline{A}_{XY}\right)$, we do the following. Remove from the sequence $x_1, x_2, \ldots, x_n$ all elements that do not belong to X and do not belong to Y. Then we are left with a uniformly random permutation of the set $X \cup Y$. The event $\overline{A}_{XY}$ occurs if and only if the first element of this new sequence belongs to both X and Y. Since each element of $X \cup Y$ has the same probability of being the first element in this new sequence, it follows that

$$\Pr\left(\overline{A}_{XY}\right) = \frac{|X \cap Y|}{|X \cup Y|}$$

and, thus, using (7.3),

$$\Pr(A_{XY}) = 1 - \frac{|X \cap Y|}{|X \cup Y|} = d_J(X, Y).$$

If we consider the events

$$A_{XZ} = \text{“}i \neq k\text{”}$$

and

$$A_{YZ} = \text{“}j \neq k\text{”},$$

then we have, by the same arguments,

$$\Pr(A_{XZ}) = d_J(X, Z)$$

and

$$\Pr(A_{YZ}) = d_J(Y, Z).$$

Thus, the inequality in Theorem 7.4.1 is equivalent to

$$\Pr(A_{XZ}) \leq \Pr(A_{XY}) + \Pr(A_{YZ}).$$

Since

$$i \neq k \Rightarrow i \neq j \vee j \neq k,$$

Lemma 5.3.6 implies that

$$\Pr(A_{XZ}) \leq \Pr(A_{XY} \vee A_{YZ}).$$

By applying the Union Bound (Lemma 5.3.5), we conclude that

$$\Pr(A_{XZ}) \leq \Pr(A_{XY}) + \Pr(A_{YZ}).$$

Thus, we have completed our second proof of Theorem 7.4.1.

7.5 Planar Graphs and the Crossing Lemma

Consider a graph $G = (V, E)$. Any one-to-one function $f : V \to \mathbb{R}^2$ gives an *embedding* of G:

1. Each vertex a of V is drawn as the point $f(a)$ in the plane.
2. Each edge $\{a, b\}$ of E is drawn as the straight-line segment $f(a)f(b)$ between the points $f(a)$ and $f(b)$.

Besides the function f being one-to-one, we assume that it satisfies the following three properties:

1. For any two edges $\{a, b\}$ and $\{a', b'\}$ of E, the intersection of the line segments $f(a)f(b)$ and $f(a')f(b')$ is empty or consists of exactly one point.

2. For any edge $\{a, b\}$ in E and any vertex c in V, the point $f(c)$ is not in the interior of the line segment $f(a)f(b)$.

3. For any three edges $\{a, b\}$, $\{a', b'\}$, and $\{a'', b''\}$ of E, the line segments $f(a)f(b)$, $f(a')f(b')$, and $f(a'')f(b'')$ do not have a point in common that is in the interior of any of these line segments.

For simplicity, we do not distinguish any more between a graph and its embedding. That is, a vertex a refers to both an element of V and the point in the plane that represents a. Similarly, an edge refers to both an element of E and the line segment that represents it.

7.5.1 Planar Graphs

Definition 7.5.1 An embedding of a graph $G = (V, E)$ is called *plane*, if no two edges of E intersect, except possibly at their endpoints. A graph G is called *planar* if there is a plane embedding of G.

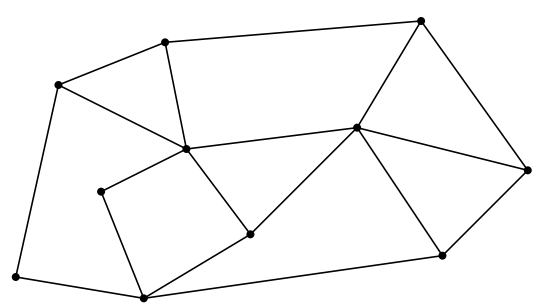

Consider a plane embedding of a planar graph G. Again for simplicity, we denote this embedding by G. This embedding consists of vertices, edges, and faces (one of them being the unbounded face). For example, in the following plane embedding, there are 11 vertices, 18 edges, and 9 faces.

In the rest of this section, we will use the following notation:

- G denotes a plane embedding of a planar graph.
- v denotes the number of vertices of G.

- e denotes the number of edges of G.
- f denotes the number of faces in the embedding of G.

How many edges can G have? Since G has v vertices, we obviously have $e \leq \binom{v}{2} = \Theta(v^2)$, an upper bound which holds for any graph with v vertices. Since our graph G is planar, we expect a much smaller upper bound on e: If G has $\Theta(v^2)$ edges, then it seems to be impossible to draw G without edge crossings. Below, we will prove that e is, in fact, at most linear in v. The proof will use Euler's Theorem for planar graphs:

Theorem 7.5.2 (Euler) *Consider any plane embedding of a planar graph G. Let v, e, and f be the number of vertices, edges, and faces of this embedding, respectively. Moreover, let c be the number of connected components of G. Then*

$$v - e + f = c + 1. \tag{7.4}$$

Proof. The idea of the proof is as follows. We start by removing all edges from G (but keep all vertices), and show that (7.4) holds. Then we add back the edges of G, one by one, and show that (7.4) remains valid throughout this process.

After having removed all edges, we have $e = 0$ and the embedding consists of a collection of v points. Since $f = 1$ and $c = v$, the relation $v - e + f = c + 1$ holds.

Assume the relation $v - e + f = c + 1$ holds and consider what happens when we add an edge ab. There are two possible cases.

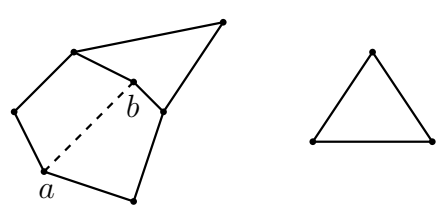

Case 1: Before adding the edge ab, the vertices a and b belong to the same connected component.

When adding the edge ab,

- the number v of vertices does not change,

- the number e of edges increases by one,
- the number f of faces increases by one (because the edge ab splits one face into two),
- the number c of connected components does not change.

It follows that the relation $v - e + f = c + 1$ still holds after ab has been added.

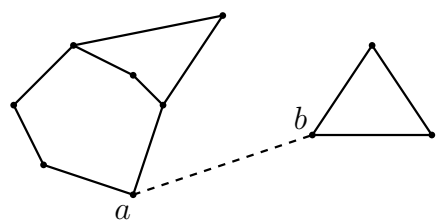

Case 2: Before adding the edge ab, the vertices a and b belong to different connected components.

When adding the edge ab,

- the number v of vertices does not change,
- the number e of edges increases by one,
- the number f of faces does not change,
- the number c of connected components decreases by one.

It again follows that the relation $v - e + f = c + 1$ still holds after ab has been added. ∎

Usually, Euler's Theorem is stated for connected planar graphs, i.e., planar graphs for which $c = 1$:

Theorem 7.5.3 (Euler) *Consider any plane embedding of a connected planar graph G. If v, e, and f denote the number of vertices, edges, and faces of this embedding, respectively, then*

$$v - e + f = 2.$$

We now show how to use Euler's Theorem to prove an upper bound on the number of edges and faces of any connected planar graph:

Theorem 7.5.4 *Let G be any plane embedding of a connected planar graph with $v \geq 3$ vertices. Then*

1. *G has at most $3v - 6$ edges and*
2. *this embedding has at most $2v - 4$ faces.*

Proof. As before, let e and f denote the number of edges and faces of G, respectively. If $v = 3$, then $e \leq 3$ and $f \leq 2$. Hence, in this case, we have $e \leq 3v - 6$ and $f \leq 2v - 4$.

Assume that $v \geq 4$. We number the faces of G arbitrarily from 1 to f. For each i with $1 \leq i \leq f$, let m_i denote the number of edges on the i-th face of G. Since each edge lies on the boundary of at most two faces, the summation $\sum_{i=1}^{f} m_i$ counts each edge at most twice. Thus,

$$\sum_{i=1}^{f} m_i \leq 2e.$$

On the other hand, since G is connected and $v \geq 4$, each face has at least three edges on its boundary, i.e., $m_i \geq 3$. It follows that

$$\sum_{i=1}^{f} m_i \geq 3f.$$

Combining these two inequalities implies that $3f \leq 2e$, which we rewrite as

$$f \leq 2e/3.$$

Using Euler's formula (with $c = 1$, because G is connected), we obtain

$$e = v + f - 2 \leq v + 2e/3 - 2,$$

which is equivalent to

$$e \leq 3v - 6.$$

We also obtain

$$f \leq 2e/3 \leq 2(3v - 6)/3 = 2v - 4.$$

This completes the proof. ∎

7.5.2 The Crossing Number of a Graph

Consider an embedding of a graph $G = (V, E)$. We say that two distinct edges of E *cross*, if their interiors have a point in common. In this case, we call this common point a *crossing*.

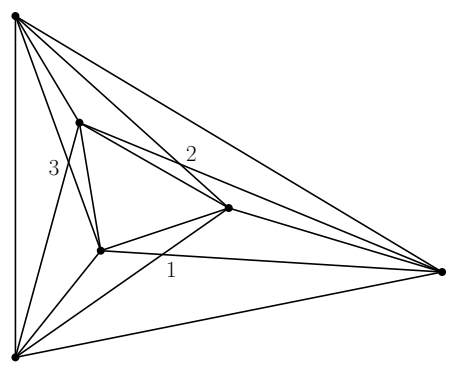

The example below shows an embedding of the complete graph K_6 on six vertices, which are denoted by black dots. In this embedding, there are three crossings, which are numbered 1, 2, and 3.

Definition 7.5.5 The *crossing number* $cr(G)$ of a graph G is defined to be the minimum number of crossings in any embedding of G.

Thus, a graph G is planar if and only if $cr(G) = 0$. The example above shows that $cr(K_6) \leq 3$.

In the rest of this section, we consider the following problem: Given a graph G with v vertices and e edges, can we prove good bounds, in terms of v and e, on the crossing number $cr(G)$ of G?

A simple lower bound on the crossing number

Let G be any graph with $v \geq 3$ vertices and e edges. Consider an embedding of G having $cr(G)$ crossings; hence, this embedding is the "best" one.

We "make" G planar, by defining all crossings to be vertices. That is, let H be the graph whose vertex set is the union of the vertex set of G and the set of all crossings in the embedding. Edges of G are cut by the crossings into smaller edges, which are edges in the graph H.

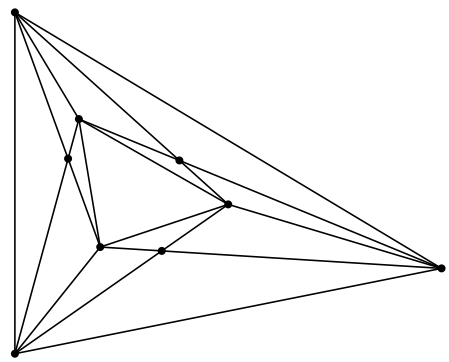

The figure below shows the planar version of the embedding of K_6 that we saw before. This new graph has 9 vertices and 21 edges.

We make the following observations:

- The graph H is planar, because it is embedded without any crossings.
- The graph H has $v + cr(G)$ vertices.
- How many edges does H have? Any crossing in G is the intersection of exactly two edges of G; these two edges contribute four edges to H. Hence, for any crossing in G, the number of edges in H increases by two. It follows that H has $e + 2 \cdot cr(G)$ edges.

Since H is planar, we know from Theorem 7.5.4 that the number of its edges is bounded from above by three times the number of its vertices minus six, i.e.,

$$e + 2 \cdot cr(G) \leq 3(v + cr(G)) - 6.$$

By rewriting this inequality, we obtain the following result:

Theorem 7.5.6 *For any graph G with $v \geq 3$ vertices and e edges, we have*

$$cr(G) \geq e - 3v + 6.$$

For example, consider the complete graph K_n on n vertices, where $n \geq 3$. Since this graph has $\binom{n}{2}$ edges, we obtain

$$cr\left(K_n\right) \geq \binom{n}{2} - 3n + 6 = \frac{1}{2}n^2 - \frac{7}{2}n + 6. \tag{7.5}$$

For $n = 6$, we get $cr(K_6) \geq 3$. Since we have seen before that $cr(K_6) \leq 3$, it follows that $cr(K_6) = 3$.

Since K_n has $\binom{n}{2}$ edges and any two of them cross at most once, we have the following obvious upper bound on the crossing number of K_n:

$$cr\,(K_n) \leq \binom{\binom{n}{2}}{2} = O(n^4). \tag{7.6}$$

(Of course (7.6) holds for any graph with n vertices.)

To conclude this subsection, (7.5) gives an n^2-lower bound, whereas (7.6) gives an n^4-upper bound on the crossing number of K_n. In the next section, we will determine the true asymptotic behavior of $cr(K_n)$.

A better lower bound on the crossing number

As before, let G be any graph with $v \geq 3$ vertices and e edges. Again we consider an embedding of G having $cr(G)$ crossings. In the rest of this subsection, we will use the Probabilistic Method to prove a lower bound on the crossing number of G.

We choose a real number p such that $0 < p \leq 1$. Consider a coin that comes up heads with probability p and comes up tails with probability $1-p$. Let G_p be the random subgraph of G, that is obtained as follows.

- For each vertex a of G, flip the coin (independently of the other coin flips) and add a as a vertex to G_p if and only if the coin comes up heads.
- Each edge ab of G appears as an edge in G_p if and only if both a and b are vertices of G_p.

Recall that we fixed the embedding of G. As a result, this random process gives us an embedding of G_p (which may not be the best one in terms of the number of crossings.)

We denote the number of vertices, edges, and crossings in the embedding of G_p by v_p, e_p, and x_p, respectively. Observe that these three quantities are random variables.

It follows from Theorem 7.5.6 that

$$cr(G_p) - e_p + 3v_p \geq 6,$$

provided that $v_p \geq 3$. This implies that

$$cr(G_p) - e_p + 3v_p \geq 0,$$

for any value of v_p that results from our random choices.

Since $cr(G_p) \leq x_p$, it follows that

$$x_p - e_p + 3v_p \geq 0.$$

The left-hand side is a random variable, which is always non-negative, no matter what graph G_p results from our random choices. Therefore, its expected value is also non-negative, i.e.,

$$\mathbb{E}\left(x_p - e_p + 3v_p\right) \geq 0.$$

Using the Linearity of Expectation (i.e., Theorem 6.5.2), we get

$$\mathbb{E}(x_p) - \mathbb{E}(e_p) + 3 \cdot \mathbb{E}(v_p) \geq 0. \tag{7.7}$$

We are now going to compute these three expected values separately.

The random variable v_p is equal to the number of successes in v independent trials, each one having success probability p. In other words, v_p has a binomial distribution with parameters v and p, and, therefore, by Theorem 6.7.2,

$$\mathbb{E}(v_p) = pv.$$

To compute $\mathbb{E}(e_p)$, we number the edges of G arbitrarily from 1 to e. For each i with $1 \leq i \leq e$, define X_i to be the indicator random variable with value

$$X_i = \begin{cases} 1 & \text{if the } i\text{-th edge is an edge in } G_p, \\ 0 & \text{otherwise.} \end{cases}$$

Since an edge of G is in G_p if and only if both its vertices are in G_p, it follows that

$$\mathbb{E}(X_i) = \Pr(X_i = 1) = p^2.$$

Then, since $e_p = \sum_{i=1}^{e} X_i$, we get

$$\mathbb{E}(e_p) = \mathbb{E}\left(\sum_{i=1}^{e} X_i\right) = \sum_{i=1}^{e} \mathbb{E}(X_i) = \sum_{i=1}^{e} p^2 = p^2 e.$$

Finally, we compute the expected value of the random variable x_p. Number the crossings in the embedding of G arbitrarily from 1 to $cr(G)$. For each i with $1 \leq i \leq cr(G)$, define Y_i to be the indicator random variable with value

$$Y_i = \begin{cases} 1 & \text{if the } i\text{-th crossing is a crossing in } G_p, \\ 0 & \text{otherwise.} \end{cases}$$

Let ab and cd be the edges of G that cross in the i-th crossing[2]. This crossing appears as a crossing in G_p if and only if both ab and cd are edges in G_p. Since the points a, b, c, and d are pairwise distinct, it follows that the i-th crossing of G appears as a crossing in G_p with probability p^4. Thus,

$$\mathbb{E}(Y_i) = \Pr(Y_i = 1) = p^4.$$

Since $x_p = \sum_{i=1}^{cr(G)} Y_i$, it follows that

$$\mathbb{E}(x_p) = \mathbb{E}\left(\sum_{i=1}^{cr(G)} Y_i\right) = \sum_{i=1}^{cr(G)} \mathbb{E}(Y_i) = \sum_{i=1}^{cr(G)} p^4 = p^4 \cdot cr(G).$$

Substituting the three expected values into (7.7), we get

$$p^4 \cdot cr(G) - p^2 e + 3 \cdot pv \geq 0,$$

which we rewrite as

$$cr(G) \geq \frac{p^2 e - 3pv}{p^4}. \tag{7.8}$$

Observe that this inequality holds for *any* real number p with $0 < p \leq 1$.

If we assume that $e \geq 4v$, and take $p = 4v/e$ (so that $0 < p \leq 1$), then we obtain a new lower bound on the crossing number:

Theorem 7.5.7 (Crossing Lemma) *Let G be any graph with v vertices and e edges. If $e \geq 4v$, then*

$$cr(G) \geq \frac{1}{64}\frac{e^3}{v^2}.$$

Applying this lower bound to the complete graph K_n gives $cr(K_n) = \Omega(n^4)$. This lower bound is much better than the quadratic lower bound in (7.5) and it matches the upper bound in (7.6). Hence, we have shown that $cr(K_n) = \Theta(n^4)$.

Remark 7.5.8 Let n be a very large integer and consider the complete graph K_n with $v = n$ vertices and $e = \binom{n}{2}$ edges. Let us see what happens if we repeat the proof for this graph. We choose a random subgraph G_p of

[2]By our definition of embedding, see Section 7.5.1, there are exactly two edges that determine the i-th crossing.

K_n, where $p = 4v/e = 8/(n-1)$. The expected number of vertices in G_p is equal to pn, which is approximately equal to 8. Thus, the random graph G_p is, expected, extremely small. Then we apply the *weak* lower bound of Theorem 7.5.6 to this, again expected, *extremely small* graph. The result is a proof that in any embedding of the *huge* graph K_n, there are $\Omega(n^4)$ crossings!

7.6 Exercises

7.1 Prove that, for any graph G with m edges, the sequence $X_1, X_2, \ldots, X_m$ of random variables in the proof of Theorem 7.1.1 is pairwise independent.

Give an example of a graph for which this sequence is not mutually independent.

7.2 Prove that Theorem 7.5.4 also holds if G is not connected.

7.3 Let K_5 be the complete graph on 5 vertices. In this graph, each pair of vertices is connected by an edge. Prove that K_5 is not planar.

7.4 Let G be any embedding of a connected planar graph with $v \geq 4$ vertices. Assume that this embedding has no triangles, i.e., there are no three vertices a, b, and c, such that ab, bc, and ac are edges of G.

- Prove that G has at most $2v - 4$ edges.
- Let $K_{3,3}$ be the complete bipartite graph on 6 vertices. The vertex set of this graph consists of two sets A and B, both of size three, and each vertex of A is connected by an edge to each vertex of B. Prove that $K_{3,3}$ is not planar.

7.5 Consider the numbers R_n that were defined in Section 4.8. In Section 4.8.1, we proved that $R_n = O(n^8)$. Prove that $R_n = O(n^4)$.

7.6 Let n be a sufficiently large positive integer and consider the complete graph K_n. This graph has vertex set $V = \{1, 2, \ldots, n\}$, and each pair of distinct vertices is connected by an undirected edge. (Thus, K_n has $\binom{n}{2}$ edges.)

Let $\vec{K}_n$ be the directed graph obtained by making each edge $\{i, j\}$ of K_n a directed edge; thus, in $\vec{K}_n$, this edge either occurs as the directed edge (i, j) from i to j or as the directed edge (j, i) from j to i.

We say that three pairwise distinct vertices i, j, and k define a *directed triangle* in $\vec{K}_n$, if

- (i, j), (j, k), and (k, i) are edges in $\vec{K}_n$ or
- (i, k), (k, j), and (j, i) are edges in $\vec{K}_n$.

Prove that there exists a way to direct the edges of K_n, such that the number of directed triangles in $\vec{K}_n$ is at least $\frac{1}{4}\binom{n}{3}$.

7.7

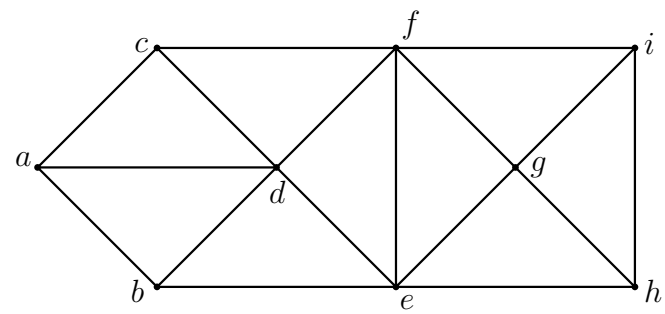

Let $G = (V, E)$ be a graph with vertex set V and edge set E. A subset I of V is called an *independent set* if for any two distinct vertices u and v in I, (u, v) is not an edge in E. For example, in the following graph, $I = \{a, e, i\}$ is an independent set.

Let n and m denote the number of vertices and edges in G, respectively, and assume that $m \geq n/2$. This exercise will lead you through a proof of the fact that G contains an independent set of size at least $n^2/(4m)$.

Consider the following algorithm, in which all random choices made are mutually independent:

Algorithm IndepSet(G)**:**

Step 1: Set $H = G$.

Step 2: Let $d = 2m/n$. For each vertex v of H, with probability $1 - 1/d$, delete the vertex v, together with its incident edges, from H.

Step 3: As long as the graph H contains edges, do the following: Pick an arbitrary edge (u, v) in H, and remove the vertex u, together with its incident edges, from H.

Step 4: Let I be the vertex set of the graph H. Return I.

- Argue that the set I that is returned by this algorithm is an independent set in G.
- Let X and Y be the random variables whose values are the number of vertices and edges in the graph H after Step 2, respectively. Prove that
$$\mathbb{E}(X) = n^2/(2m)$$
and
$$\mathbb{E}(Y) = n^2/(4m).$$
- Let Z be the random variable whose value is the size of the independent set I that is returned by the algorithm. Argue that
$$Z \geq X - Y.$$
- Prove that
$$\mathbb{E}(Z) \geq n^2/(4m).$$
- Argue that this implies that the graph G contains an independent set of size at least $n^2/(4m)$.

7.8 Elisa Kazan is having a party at her home. Elisa has a round table that has 52 seats numbered $0, 1, 2, \ldots, 51$ in clockwise order. Elisa invites 51 friends, so that the total number of people at the party is 52. Of these 52 people, 15 drink cider, whereas the other 37 drink beer.

In this exercise, you will prove the following claim: No matter how the 52 people sit at the table, there is always a consecutive group of 7 people such that at least 3 of them drink cider.

From now on, we consider an arbitrary (which is not random) arrangement of the 52 people sitting at the table.

- Let k be a uniformly random element of the set $\{0, 1, 2, \ldots, 51\}$. Consider the consecutive group of 7 people that sit in seats $k, k+1, k+2, \ldots, k+6$; these seat numbers are to be read modulo 52. Define the random variable X to be the number of people in this group that drink cider. Prove that $\mathbb{E}(X) > 2$.

  Hint: Number the 15 cider drinkers arbitrarily as $P_1, P_2, \ldots, P_{15}$. For each i with $1 \leq i \leq 15$, consider the indicator random variable
$$X_i = \begin{cases} 1 & \text{if } P_i \text{ sits in one of the seats } k, k+1, k+2, \ldots, k+6, \\ 0 & \text{otherwise.} \end{cases}$$

- For the given arrangement of the 52 people sitting at the table, prove that there is a consecutive group of 7 people such that at least 3 of them drink cider.

  Hint: Assume the claim is false. What is an upper bound on $\mathbb{E}(X)$?